Third Edition

100 STATISTICAL TESTS

Gopal K Kanji

100 STATISTICAL TESTS

100 STATISTICAL TESTS

3rd Edition

Gopal K. Kanji

SAGE Publications
London • Thousand Oaks • New Delhi

© Gopal K. Kanji 2006

First edition published 1993, reprinted 1993
Reprinted with corrections 1994
Reprinted 1995, 1997
New edition published 1999
Reprinted 2000, 2001, 2003 and 2005
Third edition published 2006

All rights reserved. No part of this publication may be reproduced, stored in a retrieval system, transmitted or utilized in any form or by any means, electronic, mechanical, photocopying, recording or otherwise, without permission in writing from the Publishers.

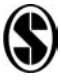

SAGE Publications Ltd
1 Oliver's Yard
55 City Road
London
ECIY ISP

SAGE Publications Inc
2455 Teller Road
Thousand Oaks, California 91320

SAGE Publications India Pvt Ltd
B-42 Panchsheel Enclave
PO Box 4190
New Delhi 110 017

British Library Cataloguing in Publication Data

A catalogue record for this book is available from the British Library

ISBN-10 1 4129 2375 1 ISBN-13 978 1 4129 2375 0
ISBN-10 1 4129 2376 X ISBN-13 978 1 4129 2376 7 (Pbk)

Library of Congress catalog card number 98-61738: **2005910188**

Typeset by Newgen Imaging Systems (P) Ltd, Chennai, India.
Printed in Great Britain by The Cromwell Press Ltd, Trowbridge, Wiltshire

CONTENTS

Acknowledgements	vi
Preface	vii
List of Common Symbols	viii
Introduction to the Book	1
Introduction to Statistical Testing	2
Examples of Test Procedures	5
List of Tests	14
Classification of Tests	19
The Tests	21
List of Tables	185
Tables	186
References	240
Index	241

ACKNOWLEDGEMENTS

The author and publishers wish to thank the following for permission to use copyright material:

The American Statistical Association for Table 16 adapted from Massey. F.J. Jr (1951) 'The Kolmogorov–Smirnov test for goodness of fit', *Journal of the American Statistical Association*, 4(6). Copyright © 1951 by the American Statistical Association; the Biometrika Trustees for Table 33 from Durbin, J. and Watson, G.S. (1951) 'Testing for serial correlation in least squares regression II', *Biometrika*. 38, pp. 173–5; for Table 36 from Stephens, M.A. (1964) 'The distribution of the goodness of fit statistic, U_n^2 II', *Biometrika*, 51, pp. 393–7; for Table 3 from Pearson, E.S. and Hartley, H.O. (1970) *Biometrika Tables for Statisticians*, Vol. I, Cambridge University Press; for Table 12 from Merrington, M. and Thompson, CM. (1946) 'Tables for testing the homogeneity of a set of estimated variances', *Biometrika*, 33, pp. 296–304; and for Table 7 from Geary, R.E. and Pearson, E.S. (n.d.) 'Tests of normality'; Harcourt Brace Jovanovich Ltd for Tables 38 and 39 from Mardia, K.V. (1972) *Statistics of Directional Data*, Academic Press; and Tables 35, 36 and 37 from Batschelet, E. (1981) *Circular Statistics in Biology*, Academic Press; the Institute of Mathematical Statistics for Table 28 from Hart, B.I. (1942) 'Significance levels for the ratio of the mean square successive difference to the variance', *Annals of Mathematical Statistics*, 13, pp. 445–7; and for Table 29 from Anderson, R.L. (1942) 'Distribution of the serial correlation coefficient', *Annals of Mathematical Statistics*, 13, pp. 1–13; Longman Group UK Ltd on behalf of the Literary Executor of the late Sir Ronald A. Fisher, FRS and Dr Frank Yates FRS for Table 2 from *Statistical Tables for Biological, Agricultural and Medical Research* (6th edition, 1974) Table IV; McGraw-Hill, Inc. for Tables 8, 15, 18 and 31 from Dixon, W.J. and Massey, F.J. Jr (1957) *Introduction to Statistical Analysis*; Macmillan Publishing Company for Table l(a) from Walpole, R.E. and Myers, R.H. (1989) *Probability and Statistics for Engineers and Scientists*, 4th edition, Table A.3. Copyright © 1989 by Macmillan Publishing Company; Routledge for Tables 4 and 22 from Neave, H.R. (1978) *Statistical Tables*, Allen & Unwin; Springer-Verlag GmbH & Co. KG for Tables 9, 10, 14, 19, 23, 26 and 32 from Sachs, L. (1972) *Statistiche Auswertungsmethoden*, 3rd edition; TNO Institute of Preventive Health Care, Leiden, for Tables 6, 11, 13, 25, 27 and 30 from De Jonge, H. (1963–4) *Inleiding tot de Medische Statistiek*, 2 vols, 3rd edition, TNO Health Research.

Every effort has been made to trace all the copyright holders, but if any have been inadvertently overlooked the publishers will be pleased to make the necessary arrangement at the first opportunity.

PREFACE

Some twenty years ago, it was only necessary to know about a dozen statistical tests in order to be a practising statistician, and these were all available in the few statistical textbooks that existed at that time. In recent years the number of tests has grown tremendously and, while modern books carry the more common tests, it is often quite difficult for a practising statistician quickly to turn up a reference to some of the less used but none the less important tests which are now in the literature. Accordingly, we have attempted to collect together information on most commonly used tests which are currently available and present it, together with a guide to further reading, to make a useful reference book for both the applied statistician and the everyday user of statistics. Naturally, any such compilation must omit some tests through oversight, and the author would be very pleased to hear from any reader about tests which they feel ought to have been included.

The work is divided into several sections. In the first we define a number of terms used in carrying out statistical tests, we define the thinking behind statistical testing and indicate how some of the tests can be linked together in an investigation. In the second section we give examples of test procedures and in the third we provide a list of all the 100 statistical tests. The fourth section classifies the tests under a variety of headings. This became necessary when we tried to arrange the tests in some logical sequence. Many such logical sequences are available and, to meet the possible needs of the reader, these cross-reference lists have been provided. The main part of the work describes most commonly used tests currently available to the working statistician. No attempts at proof are given, but an elementary knowledge of statistics should be sufficient to allow the reader to carry out the test. In every case the appropriate formulae are given and where possible we have used schematic diagrams to preclude any ambiguities in notation. Where there has been a conflict of notation between existing textbooks, we have endeavoured to use the most commonly accepted symbols. The next section provides a list of the statistical tables required for the tests followed by the tables themselves, and the last section provides references for further information.

Because we have brought together material which is spread over a large number of sources, we feel that this work will provide a handy reference source, not only for practising statisticians but also for teachers and students of statistics. We feel that no one can remember details of all the tests described here. We have tried to provide not only a memory jogger but also a first reference point for anyone coming across a particular test with which he or she is unfamiliar.

Lucidity of style and simplicity of expression have been our twin objectives, and every effort has been made to avoid errors. Constructive criticism and suggestions will help us in improving the book.

COMMON SYMBOLS

Each test or method may have its own terminology and symbols but the following are commonly used by all statisticians.

n number of observations (sample size)
K number of samples (each having n elements)

α level of significance
v degrees of freedom
σ standard deviation (population)
s standard deviation (sample)

μ population mean
$\bar{x}$ sample mean
ρ population correlation coefficient
r sample correlation coefficient

Z standard normal deviate

INTRODUCTION TO THE BOOK

This book presents a collection of statistical tests which can help experimenters and researchers draw conclusions from a series of observational data. The main part of the book provides a one/two page summary of each of the most common statistical tests, complete with details of each test objective, the limitations (or assumptions) involved, a brief outline of the method, a worked example and the numerical calculation. At the start of the book there are more, detailed, worked examples of the nine most common tests. The information provides an ideal "memory jog" for statisticians, practitioners and other regular users of statistics who are competent statisticians but who need a sourcebook for precise details of some or all the various tests.

100 Statistical Tests lists 100 different inferential tests used to solve a variety of statistical problems. Each test is presented in an accurate, succinct format with a suitable formula. The reader can follow an example using the numerical calculation provided (without the arithmetic steps), refer to the needed table and review the statistical conclusion.

After a first introduction to statistical testing the second section of the book provides examples of the test procedures which are laid out clearly while the graphical display of critical regions are presented in a standard way.

The third section lists the objective of each of the tests described in the text. The next section gives a useful classification of the tests presented by the type of the tests: (a) for linear data: parametric classical tests, parametric tests, distribution free tests, sequential tests and (b) for circular data: parametric tests. This invaluable table also gives a concise summary of common statistical problem types and a list of tests which may be appropriate. The problem types are classified by the number of samples (1, 2 or k samples), whether parametric or non-parametric tests are required, and the area of interest (e.g. central tendency, distribution function, association).

The pages of the next section are devoted to the description of the 100 tests. Under each test, the object, limitation and the method of testing are presented followed by an example and the numerical calculation. The listings of limitations add to the comprehensive picture of each test. The descriptions of the methods are explained clearly. The examples cited in the tests help the reader grasp a clear understanding of the methods of testing.

The first of the following two sections gives the list of tables while second section displays 39 statistical tables many of which have accompanying diagrams illustrated in a standard way. This comprehensive list covers all the commonly used standard tables.

The book is concluded with references and index.

INTRODUCTION TO STATISTICAL TESTING

Having collected together a number of tests, it is necessary to consider what can be tested, and we include here some very general remarks about the general problem of hypothesis testing. Students regard this topic as one full of pitfalls for the unwary, and even teachers and experienced statisticians have been known to misinterpret the conclusions of their analysis.

Broadly speaking there are two basic concepts to grasp before commencing. First, the tests are designed neither to prove nor to disprove hypotheses. We never set out to prove anything; our aim is to show that an idea is untenable as it leads to an unsatisfactorily small probability. Second, the hypothesis we are trying to disprove is always chosen to be the one in which there is no change; for example, there is no difference between the two population means, between the two samples, etc. This is why it is usually referred to as the null hypothesis, H_0. If these concepts were firmly held in mind, we believe that the subject of hypothesis testing would lose a lot of its mystique. (However, it is only fair to point out that some hypotheses are not concerned with such matters.)

To describe the process of hypothesis testing we feel that we cannot do better than follow the five-step method introduced by Neave (1976a):

Step 1 Formulate the practical problem in terms of hypotheses. This can be difficult in some cases. We should first concentrate on what is called the alternative hypothesis, H_1, since this is the more important from the practical point of view. This should express the range of situations that we wish the test to be able to diagnose. In this sense, a positive test can indicate that we should take action of some kind. In fact, a better name for the alternative hypothesis would be the action hypothesis. Once this is fixed it should be obvious whether we carry out a one- or two-tailed test.

The null hypothesis needs to be very simple and represents the status quo, i.e. there is no difference between the processes being tested. It is basically a standard or control with which the evidence pointing to the alternative can be compared.

Step 2 Calculate a statistic (T), a function purely of the data. All good test statistics should have two properties: (a) they should tend to behave differently when H_0 is true from when H_1 is true; and (b) their probability distribution should be calculable under the assumption that H_0 is true. It is also desirable that tables of this probability distribution should exist.

Step 3 Choose a critical region. We must be able to decide on the kind of values of T which will most strongly point to H_1 being true rather than H_0 being true. Critical regions can be of three types: right-sided, so that we reject H_0 if the test statistic is greater than or equal to some (right) critical value; left-sided, so that we reject H_0 if the test statistic is less than or equal to some (left) critical value; both-sided, so that we reject H_0 if the test statistic is *either* greater than or equal to the right critical value *or* less than or equal to the left critical value. A value of T lying in a suitably defined critical region will lead us to reject H_0 in favour of H_1; if T lies outside the critical region we do not reject H_0. We should never conclude by accepting H_0.

Step 4 Decide the size of the critical region. This involves specifying how great a risk we are prepared to run of coming to an incorrect conclusion. We define the significance level or size of the test, which we denote by α, as the risk we are prepared to take in rejecting H_0 when it is in fact true. We refer to this as an error of the first

type or a Type I error. We usually set α to between 1 and 10 per cent, depending on the severity of the consequences of making such an error.

We also have to contend with the possibility of not rejecting H_0 when it is in fact false and H_1 is true. This is an error of the second type or Type II error, and the probability of this occurring is denoted by β.

Thus in testing any statistical hypothesis, there are four possible situations which determine whether our decision is correct or in error. These situations are illustrated as follows:

		Situation	
		H_0 is true	H_0 is false
Conclusion	H_0 is not rejected	Correct decision	Type II error
	H_0 is rejected	Type I error	Correct decision

Step 5 Many textbooks stop after step 4, but it is instructive to consider just where in the critical region the calculated value of T lies. If it lies close to the boundary of the critical region we may say that there is some evidence that H_0 should be rejected, whereas if it is at the other end of the region we would conclude there was considerable evidence. In other words, the actual significance level of T can provide useful information beyond the fact that T lies in the critical region.

In general, the statistical test provides information from which we can judge the significance of the increase (or decrease) in any result. If our conclusion shows that the increase is not significant then it will be necessary to confirm that the experiment had a fair chance of establishing an increase had there been one present to establish.

In order to do this we generally turn to the power function of the test, which is usually computed before the experiment is performed, so that if it is insufficiently powerful then the design can be changed. The power function is the probability of detecting a genuine increase underlying the observed increase in the result, plotted as a function of the genuine increase, and therefore the experimental design must be chosen so that the probability of detecting the increase is high. Also the choice among several possible designs should be made in favour of the experiment with the highest power. For a given experiment testing a specific hypothesis, the power of the test is given by $1 - \beta$.

Having discussed the importance of the power function in statistical tests we would now like to introduce the concept of robustness. The term 'robust' was first introduced in 1953 to denote a statistical procedure which is insensitive to departures from the assumptions underlying the model on which it is based. Such procedures are in common use, and several studies of robustness have been carried out in the field of 'analysis of variance'. The assumptions usually associated with analysis of variance are that the errors in the measurements (a) are normally distributed, (b) are statistically independent and (c) have equal variances.

Most of the parametric tests considered in this book have made the assumption that the populations involved have normal distributions. Therefore a test should only be carried out when the normality assumption is not violated. It is also a necessary part of

the test to check the effect of applying these tests when the assumption of normality is violated.

In parametric tests the probability distribution of the test statistic under the null hypothesis can only be calculated by an additional assumption on the frequency distribution of the population. If this assumption is not true then the test loses its validity. However, in some cases the deviation of the assumption has only a minor influence on the statistical test, indicating a robust procedure. A parametric test also offers greater discrimination than the corresponding distribution-free test.

For the non-parametric test no assumption has to be made regarding the frequency distribution and therefore one can use estimates for the probability that any observation is greater than a predetermined value.

Neave (1976b) points out that it was the second constraint in step 2, namely that the probability distribution of the test statistic should be calculable, which led to the growth of the number of non-parametric tests. An inappropriate assumption of normality had often to be built into the tests. In fact, when comparing two samples, we need only look at the relative ranking of the sample members. In this way under H_0 all the rank sequences are equally likely to occur, and so it became possible to generate any required significance level comparatively easily.

Two simple tests based on this procedure are the Wald–Wolfowitz number of runs test and the median test proposed by Mood, but these are both low in power. The Kolmogorov–Smirnov test has higher power but is more difficult to execute. A test which is extremely powerful and yet still comparatively easy to use is the Wilcoxon–Mann–Whitney test. Many others are described in later pages of this book.

EXAMPLES OF TEST PROCEDURES

Test 1 *Z*-test for a population mean (variance known)

Hypotheses and alternatives

1. H_0: $\mu = \mu_0$
   H_1: $\mu \neq \mu_0$
2. H_0: $\mu = \mu_0$
   H_1: $\mu > \mu_0$

Test statistics

$$Z = \frac{\bar{x} - \mu_0}{\sigma/\sqrt{n}}$$

n is sample size
$\bar{x}$ is sample mean
σ is population standard deviation

When used

When the population variance σ^2 is known and the population distribution is normal.

Critical region

Using $\alpha = 0.05$ [see Table 1]

1.

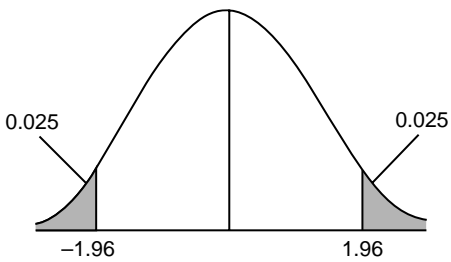

2.

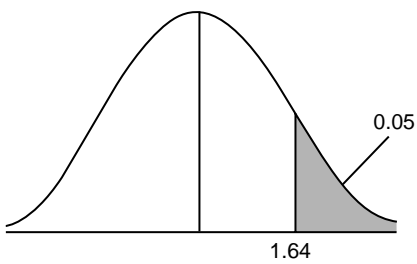

Data

H_0: $\mu_0 = 4.0$
$n = 9, \bar{x} = 4.6$
$\sigma = 1.0$
$\therefore\ Z = 1.8$

Conclusion

1. Do not reject H_0 [see Table 1].
2. Reject H_0

Test 3 *Z*-test for two population means (variances known and unequal)

Hypotheses and alternatives

1. H_0: $\mu_1 - \mu_2 = \mu_0$
   H_1: $\mu_1 - \mu_2 \neq \mu_0$
2. H_0: $\mu_1 - \mu_2 = \mu_0$
   H_1: $\mu_1 - \mu_2 > \mu_0$

Test statistics

$$Z = \frac{(\bar{x}_1 - \bar{x}_2) - \mu_0}{\left(\dfrac{\sigma_1^2}{n_1} + \dfrac{\sigma_2^2}{n_2}\right)^{\frac{1}{2}}}$$

When used

When the variances of both populations, σ_1^2 and σ_2^2, are known. Populations are normally distributed.

Critical region

Using $\alpha = 0.05$ [see Table 1]

1.

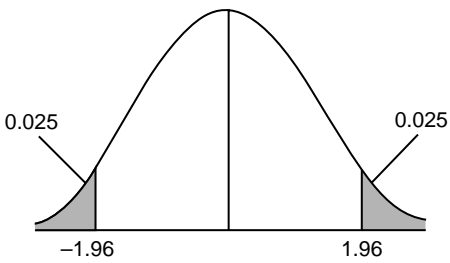

2.

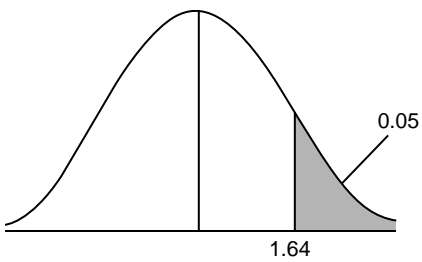

Data

H_0: $\mu_1 - \mu_2 = 0$
$n_1 = 9, n_2 = 16$
$\bar{x}_1 = 1.2, \bar{x}_2 = 1.7$
$\sigma_1^2 = 1, \sigma_2^2 = 4$
$\therefore\ Z = -0.832$

Conclusion

1. Do not reject H_0.
2. Do not reject H_0.

Test 7 *t*-test for a population mean (variance unknown)

Hypotheses and alternatives

1. H_0: $\mu = \mu_0$
   H_1: $\mu \neq \mu_0$
2. H_0: $\mu = \mu_0$
   H_1: $\mu > \mu_0$

Test statistics

$$t = \frac{\bar{x} - \mu_0}{s/\sqrt{n}}$$

where

$$s^2 = \frac{\sum(x - \bar{x})^2}{n - 1}.$$

When used

If σ^2 is not known and the estimate s^2 of σ^2 is based on a small sample (i.e. $n < 20$) and a normal population.

Critical region and degrees of freedom

1.

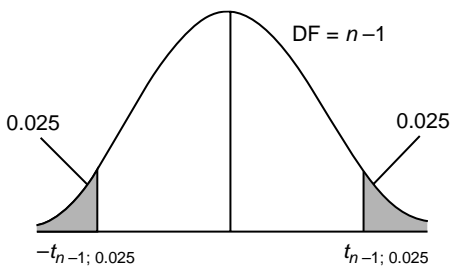

2.

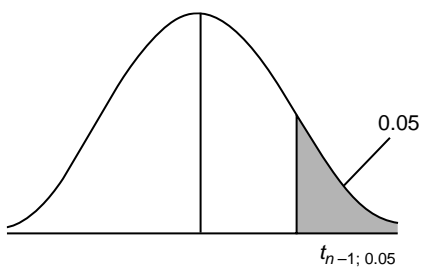

Data

H_0: $\mu_0 = 4.0$
$n = 9, \bar{x} = 3.1$
$s = 1.0$
$\therefore\ t = -2.7$

Conclusion

1. $t_{8;\,0.025} = \pm 2.306$ [see Table 2].
   Reject H_0.
2. $t_{8;\,0.05} = -1.860$ (left-hand side) [see Table 2].
   Reject H_0.

Test 8 *t*-test for two population means (variance unknown but equal)

Htypotheses and alternative

1. H_0: $\mu_1 - \mu_2 = \mu_0$
   H_1: $\mu_1 - \mu_2 \neq \mu_0$
2. H_0: $\mu_1 - \mu_2 = \mu_0$
   H_1: $\mu_1 - \mu_2 > \mu_0$

Test statistics

$$t = \frac{(\bar{x}_1 - \bar{x}_2) - (\mu_1 - \mu_2)}{s\left(\dfrac{1}{n_1} + \dfrac{1}{n_2}\right)^{\frac{1}{2}}}$$

where

$$s^2 = \frac{(n_1 - 1)s_1^2 + (n_2 - 1)s_2^2}{n_1 + n_2 - 2}.$$

When used

Given two samples from normal populations with equal variances σ^2.

Critical region and degrees of freedom

1.

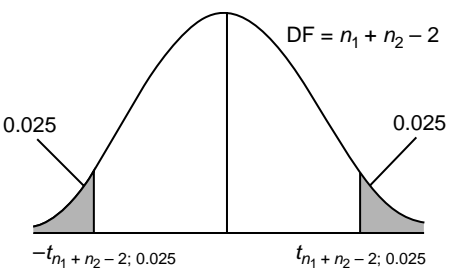

2.

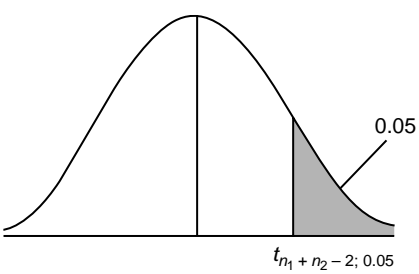

Data

H_0: $\mu_1 - \mu_2 = 0$
$n_1 = 16, n_2 = 16$
$\bar{x}_1 = 5.0, \bar{x}_2 = 4$
$s = 2.0$
$\therefore\ t = 1.414$

Conclusion

1. $t_{30;\,0.025} = \pm 2.042$ [see Table 2].
   Do not reject H_0.
2. $t_{30;\,0.05} = 1.697$ [see Table 2].
   Do not reject H_0.

Test 10 Method of paired comparisons

Hypotheses and alternatives

1. H_0: $\mu_d = 0$
   H_1: $\mu_d \neq 0$
2. H_0: $\mu_d = 0$
   H_1: $\mu_d > 0$

Test statistics

$$t = \frac{\overline{d} - \mu_d}{s/\sqrt{n}}$$

where $d_i = x_i - y_i$, the difference in the n paired observations.

When used

When an experiment is arranged so that each observation in one sample can be 'paired' with a value from the second sample and the populations are normally distributed.

Critical region and degrees of freedom

1.

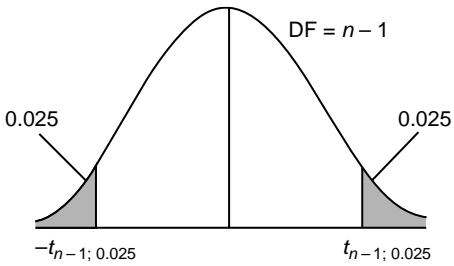

2.

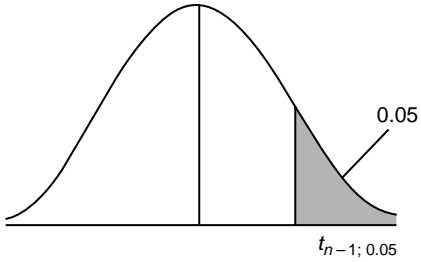

Data

$n_1 = 16, \overline{d} = 1.0$
$s = 1.0$
$\therefore\ t = 4.0$

Conclusion

1. $t_{15;\,0.025} = \pm 2.131$ [see Table 2].
   Reject H_0.
2. $t_{15;\,0.05} = 1.753$ [see Table 2].
   Raject H_0.

Test 15 χ^2-test for a population variance

Hypotheses and alternatives

1. $H_0: \sigma^2 = \sigma_0^2$
   $H_1: \sigma^2 \neq \sigma_0^2$
2. $H_0: \sigma^2 = \sigma_0^2$
   $H_1: \sigma^2 > \sigma_0^2$

Test statistics

$$\chi^2 = \frac{(n-1)s^2}{\sigma_0^2}$$

When used

Given a sample from a normal population with unknown variance.

Critical region and degrees of freedom

1.

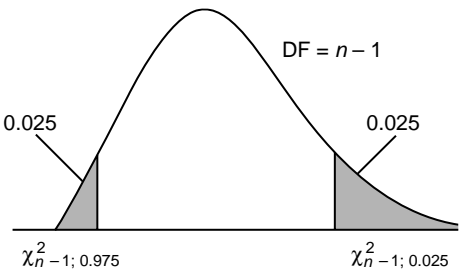

2.

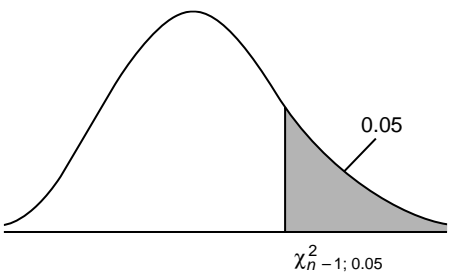

Data

$H_0: \sigma^2 = 4.0$
$n_1 = 17, s^2 = 7.0$
$\therefore\ \chi^2 = 28.0$

Conclusion

1. $\chi^2_{16;\,0.025} = 28.85$ [see Table 5].
   $\therefore$ Do not reject H_0.
2. $\chi^2_{16;\,0.05} = 26.30$ [see Table 5].
   $\therefore$ Reject H_0.

Test 16 *F*-test for two population variances

Hypotheses and alternatives

1. H_0: $\sigma_1^2 = \sigma_2^2$
   H_1: $\sigma_1^2 \neq \sigma_2^2$
2. H_0: $\sigma_1^2 = \sigma_2^2$
   H_1: $\sigma_1^2 > \sigma_2^2$

Test statistics

$$F = \frac{s_1^2}{s_2^2}, \quad (s_1^2 > s_2^2)$$

where s_1^2 and s_2^2 are sample variances.
(If, in 2, $s_1^2 < s_2^2$, do not reject H_0.)

When used

Given two sample with unknown variances σ_1^2 and σ_2^2 and normal populations.

Critical region and degrees of freedom

1.

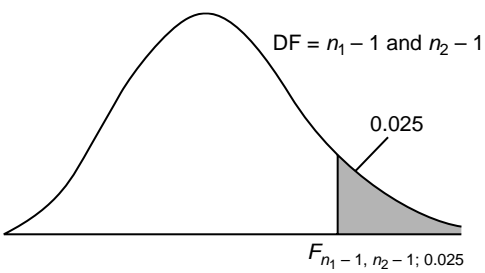

2.

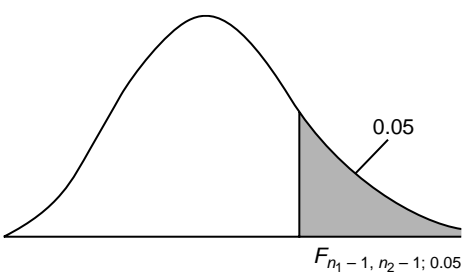

Data

H_0: $\sigma_1^2 = \sigma_2^2$
$n_1 = 11, n_2 = 16$
$s_1^2 = 6.0, s_2^2 = 3.0$
$\therefore\ F = 2.0$

Conclusion

1. $F_{10,\,15;\,0.025} = 3.06$.
   Do not reject H_0.
2. $F_{10,\,15;\,0.05} = 2.54$. [see Table 3].
   Do not reject H_0.

Test 37 χ^2-test for goodness of fit

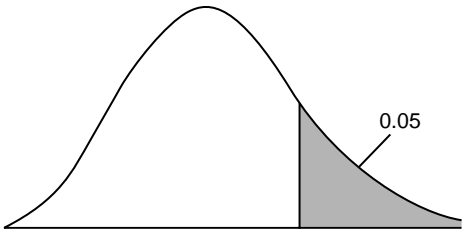

Hypotheses and alternatives

Goodness of fit for Poisson distribution with known mean λ

Test statistics

$$\chi^2 = \sum \frac{(O_i - E_i)^2}{E_i}$$

O_i is the ith observed frequency, $i = 1$ to k;
E_i is expected frequency,
where E_i must be >5.

When used

To compare observed frequencies against those obtained under assumptions about the parent populations.

Critical region and degrees of freedom

Using $\alpha = 0.05$ [see Table 5]
DF: variable, normally one less than the number of frequency comparisons (k) in the summation in the test statistic.

Data

H_0: Distribution.
Poisson with $\lambda = 2$.

x_i	O_i	E_i
0	10	13.5
1	27	27.0
2	30	27.0
3	19	18.0
4	8	9.0
≥ 5	6	5.5

$\therefore\ \chi^2 = 1.45$

Conclusion

$\nu = 5$.
$\chi^2_{5;0.05} = 11.07$ [see Table 5].
Do not reject H_0.

Test 44 χ^2-test for independence

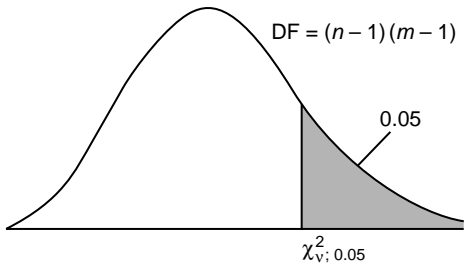

Hypotheses and alternatives

Contingency table

Test statistics

$$\chi^2 = \sum \frac{(O_i - E_i)^2}{E_i} \text{ [see Table 5]}$$

When used

Given a bivariate frequency table for attributes with m and n levels.

Critical region and degrees of freedom

Using $\alpha = 0.05$ [see Table 5]

Data

	Machine				
	I		II		
Grade	O_i	E_i	O_i	E_i	Total
A	3	4	7	6	10
B	9	8	11	12	20
C	8	8	12	12	20
Total	20	20	30	30	50

$$\chi^2 = 0.625$$

Conclusion

$\chi^2_{2;\,0.05} = 5.99$ [see Table 5].
Do not reject H_0. The grades are independent of the machine.

LIST OF TESTS

Test 1 To investigate the significance of the difference between an assumed population mean and sample mean when the population variance is known. 21

Test 2 To investigate the significance of the difference between the means of two samples when the variances are known and equal. 23

Test 3 To investigate the significance of the difference between the means of two samples when the variances are known and unequal. 25

Test 4 To investigate the significance of the difference between an assumed proportion and an observed proportion. 26

Test 5 To investigate the assumption that the proportions of elements from two populations are equal, based on two samples, one from each population. 27

Test 6 To investigate the significance of the difference between two counts. 28

Test 7 To investigate the significance of the difference between an assumed population mean and a sample mean when the population variance is unknown. 29

Test 8 To investigate the significance of the difference between the means of two populations when the population variances are unknown but equal. 31

Test 9 To investigate the significance of the difference between the means of two populations when the population variances are unknown and unequal. 33

Test 10 To investigate the significance of the difference between two population means when no assumption is made about the population variances. 35

Test 11 To investigate the significance of the regression coefficient. 37

Test 12 To investigate whether the difference between the sample correlation coefficient and zero is statistically significant. 39

Test 13 To investigate the significance of the difference between a correlation coefficient and a specified value. 40

Test 14 To investigate the significance of the difference between the correlation coefficients for a pair of variables occurring from two different populations. 42

Test 15 To investigate the difference between a sample variance and an assumed population variance. 44

Test 16 To investigate the significance of the difference between two population variances. 45

Test 17 To investigate the difference between two population variances when there is correlation between the pairs of observations. 46

Test 18 To compare the results of two experiments, each of which yields a multivariate result. In other words, we wish to know if the mean pattern obtained from the first experiment agrees with the mean pattern obtained for the second. 48

Test 19 To investigate the origin of one series of values for random variates, when one of two markedly different populations may have produced that particular series. 50

Test 20 To investigate the significance of the difference between a frequency distribution based on a given sample and a normal frequency distribution with the same mean and the same variance. 51

Test 21 To investigate the significance of the difference between a suspicious extreme value and other values in the sample. 54

Test 22 To test the null hypothesis that the K samples came from K populations with the same mean. 55

Test 23 To investigate the significance of the difference between two correlated proportions. 57

Test 24 To investigate the significance of the difference between population variance and an assumed value. 59

Test 25 To investigate the significance of the difference between two counted results. 60

Test 26 To investigate the significance of the difference between the overall mean of K subpopulations and an assumed value for the population mean. 61

Test 27 To investigate which particular set of mean values or linear combination of mean values shows differences with the other mean values. 63

Test 28 To investigate the significance of all possible differences between population means when the sample sizes are unequal. 65

Test 29 To investigate the significance of all possible differences between population means when the sample sizes are equal. 67

Test 30 To investigate the significance of the differences when several treatments are compared with a control. 69

Test 31 To investigate the significance of the differences between the variances of samples drawn from normally distributed populations. 71

Test 32 To investigate the significance of the differences between the variances of normally distributed populations when the sample sizes are equal. 73

Test 33 To investigate the significance of the difference between a frequency distribution based on a given sample and a normal frequency distribution. 74

Test 34 To investigate the significance of the difference between one rather large variance and other variances. 75

Test 35 To investigate the significance of the difference between an observed distribution and specified population distribution. 76

Test 36 To investigate the significance of the difference between two population distributions, based on two sample distributions. 78

Test 37 To investigate the significance of the differences between observed frequencies and theoretically expected frequencies. 79

Test 38 To investigate the significance of the differences between counts. 81

Test 39 To investigate the significance of the differences between observed frequencies for two dichotomous distributions. 83

Test 40 To investigate the significance of the differences between observed frequencies for two dichotomous distributions when the sample sizes are large. 85

Test 41 To investigate the significance of the differences between observed frequency distributions with a dichotomous classification. 86

Test 42 To investigate the significance of the differences between distributions of alternative data. 88

Test 43 To investigate the significance of the differences between two distributions based on two samples spread over some classes. 89

Test 44 To investigate the difference in frequency when classified by one attribute after classification by a second attribute. 91

Test 45 To investigate the significance of the difference between the population median and a specified value. 93

Test 46 To investigate the significance of the difference between the medians of two distributions when the observations are paired. 94

Test 47 To investigate the significance of the difference between a population mean and a specified value. 95

Test 48 To investigate the significance of the difference between the means of two similarly shaped distributions. 96

Test 49 To test if two random samples could have come from two populations with the same frequency distribution. 97

Test 50 To test if two random samples could have come from two populations with the same frequency distribution. 98

Test 51 To test if K random samples could have come from K populations with the same frequency distribution. 99

Test 52 To test if two random samples could have come from two populations with the same means. 101

Test 53 To test if two random samples could have come from two populations with the same variance. 102

Test 54 To test if K random samples could have come from K populations with the same mean. 104

Test 55 To test if K random samples came from populations with the same mean. 106

Test 56 To investigate the difference between the largest mean and $K - 1$ other population means. 107

Test 57 To test the null hypothesis that all treatments have the same effect as the control treatment. 108

Test 58 To investigate the significance of the correlation between two series of observations obtained in pairs. 109

Test 59 To investigate the significance of the correlation between two series of observations obtained in pairs. 110

Test 60 To test the null hypothesis that the mean μ of a population with known variance has the value μ_0 rather than the value μ_1. 112

Test 61 To test the null hypothesis that the standard deviation σ of a population with a known mean has the value σ_0 rather than the value σ_1. 114

Test 62 To test the null hypothesis that the parameter of a population has the value p_0 rather than p_1. 116

Test 63 To test the null hypothesis that the fluctuations in a series have a random nature. 118

Test 64 To test the null hypothesis that the fluctuations in a series have a random nature. Series could be serially correlated. 120

Test 65 To test the null hypothesis that the variations in a series are independent of the order of the observations. 121

Test 66 To test the null hypothesis that the fluctuations of a sample are independent of the order in the sequence. 122

Test 67 To test the null hypothesis that observations in a sample are independent of the order in the sequence. 123

Test 68 To test the null hypothesis that two samples have been randomly selected from the same population. 124

Test 69 To test the significance of the order of the observations in a sample. 126

Test 70 To test the random occurrence of plus and minus signs in a sequence of observations. 128

Test 71 To test that the fluctuations in a sample have a random nature. 129

Test 72 To compare the significance of the differences in response for K treatments applied to n subjects. 130

Test 73 To investigate the significance of the differences in response for K treatments applied to n subjects. 131

Test 74 To investigate the significance of the correlation between n series of rank numbers, assigned by n numbers of a committee to K subjects. 133

Test 75 To test a model for the distribution of a random variable of the continuous type. 135

Test 76 To test the equality of h independent multinomial distributions. 137

Test 77 To test for non-additivity in a two-way classification. 139

Test 78 To test the various effects for a two-way classification with an equal number of observations per cell. 142

Test 79 To test the main effects in the case of a two-way classification with unequal numbers of observations per cell. 145

Test 80 To test for nestedness in the case of a nested or hierarchical classification. 148

Test 81 To test the presence of regression of variable Y on the observed value X. 151

Test 82 To test the linearity of regression between the X variable and the Y variable. 153

Test 83 To test the significance of the reduction of uncertainty of past events. 155

Test 84 To test the significance of the difference in sequential connections across groups. 156

Test 85 To test whether the population value of each regression coefficient is zero in a multiple regression model. 158

Test 86 To test the variances in a balanced random effects model of random variables. 160

Test 87 To test the interaction effects in a two-way classification random effects model with equal number of observations per cell. 161

Test 88 To test a parameter of a rectangular population using the likelihood ratio method. 164

Test 89 To test a parameter of an exponential population using the uniformly most powerful test method. 165

Test 90 To test the parameter of a Bernoulli population using the sequential test method. 166

Test 91 To test the ratio between the mean and the standard deviation of a normal population where both are unknown, using the sequential method. 168

Test 92 To test whether the error terms in a regression model are autocorrelated. 169

Test 93 To test the medians of two populations. 171

Test 94 To test whether a proposed distribution is a suitable probabilistic model for the sample data. 172

Test 95 To test whether the observed angles have a tendency to cluster around a given angle, indicating a lack of randomness in the distribution. 174

Test 96 To test whether the given distribution fits a random sample of angular values. 176

Test 97 To test whether two samples from circular observations differ significantly from each other with respect to mean direction or angular variance. 177

Test 98 To test whether the mean angles of two independent circular observations differ significantly from each other. 178

Test 99 To test whether two independent random samples from circular observations differ significantly from each other with respect to mean angle, angular variance or both. 180

Test 100 To test whether the treatment effects of independent samples from von Mises populations differ significantly from each other. 182

CLASSIFICATION OF TESTS

For linear data	Test numbers: 1 sample	2 samples	K samples
Parametric classical tests			
for central tendency	1, 7, 19	2, 3, 8, 9, 10, 18	22, 26, 27, 28, 29, 30, 77, 78, 79, 80, 87
for proportion	4	5, 6, 25	–
for variability	15, 21, 24, 34	16, 17	31, 32, 86
for distribution functions	20, 33, 75, 88, 89, 94	–	76
for association	11, 12, 13, 81, 82	14, 23, 84, 92	85
for probability	83	–	–
Parametric tests			
for distribution function	35, 37	36, 39, 40	38, 41, 42, 43, 44
Distribution-free tests			
for central tendency	45, 47	46, 48, 50, 52, 93	51, 54, 55, 56, 57
for variability	–	53	–
for distribution functions	–	49	–
for association	58, 59	–	72, 73, 74
for randomness	63, 64, 65, 66, 67, 69, 70, 71	68	–
Sequential tests			
central tendency	60, 90	–	–
variability	61	–	–
for proportion	62	–	–
for ratio	91	–	–

For circular data	Test numbers: 1 sample	2 samples	K samples
Parametric tests			
for randomness	95	–	–
for distribution function	96	–	–
for central tendency	–	97, 98	–
for variability	–	99	100

THE TESTS

Test 1 *Z*-test for a population mean (variance known)

Object

To investigate the significance of the difference between an assumed population mean μ_0 and a sample mean $\bar{x}$.

Limitations

1. It is necessary that the population variance σ^2 is known. (If σ^2 is not known, see the *t*-test for a population mean (Test 7).)
2. The test is accurate if the population is normally distributed. If the population is not normal, the test will still give an approximate guide.

Method

From a population with assumed mean μ_0 and known variance σ^2, a random sample of size n is taken and the sample mean $\bar{x}$ calculated. The test statistic

$$Z = \frac{\bar{x} - \mu_0}{\sigma/\sqrt{n}}$$

may be compared with the standard normal distribution using either a one- or two-tailed test, with critical region of size α.

Example

For a particular range of cosmetics a filling process is set to fill tubs of face powder with 4 gm on average and standard deviation 1 gm. A quality inspector takes a random sample of nine tubs and weighs the powder in each. The average weight of powder is 4.6 gm. What can be said about the filling process?

A two-tailed test is used if we are concerned about over- and under-filling.

In this $Z = 1.8$ and our acceptance range is $-1.96 < Z < 1.96$, so we do not reject the null hypothesis. That is, there is no reason to suggest, for this sample, that the filling process is not running on target.

On the other hand if we are only concerned about over-filling of the cosmetic then a one-tailed test is appropriate. The acceptance region is now $Z < 1.645$. Notice that we have fixed our probability, which determines our acceptance or rejection of the null hypothesis, at 0.05 (or 10 per cent) whether the test is one- or two-tailed. So now we reject the null hypothesis and can reasonably suspect that we are over-filling the tubs with cosmetic.

Quality control inspectors would normally take regular small samples to detect the departure of a process from its target, but the basis of this process is essentially that suggested above.

Numerical calculation

$\mu_0 = 4.0, n = 9, \bar{x} = 4.6, \sigma = 1.0$

$Z = 1.8$

Critical value $Z_{0.05} = 1.96$ [Table 1].

H_0: $\mu = \mu_0, H_1$: $\mu \neq \mu_0$. (Do not reject the null hypothesis H_0.)

H_0: $\mu = \mu_0, H_1$: $\mu > \mu_0$. (Reject H_0.)

Test 2 *Z*-test for two population means (variances known and equal)

Object

To investigate the significance of the difference between the means of two populations.

Limitations

1. Both populations must have equal variances and this variance σ^2 must be known. (If σ^2 is not known, see the *t*-test for two population means (Test 8).)
2. The test is accurate if the populations are normally distributed. If not normal, the test may be regarded as approximate.

Method

Consider two populations with means μ_1 and μ_2. Independent random samples of size n_1 and n_2 are taken which give sample means $\bar{x}_1$ and $\bar{x}_2$. The test statistic

$$Z = \frac{(\bar{x}_1 - \bar{x}_2) - (\mu_1 - \mu_2)}{\sigma \left(\dfrac{1}{n_1} + \dfrac{1}{n_2} \right)^{\frac{1}{2}}}$$

may be compared with the standard normal distribution using either a one- or two-tailed test.

Example

Two teams of financial sales persons are compared to see if it is likely that the instruction each has received could have led to differing success rates. A sample of nine transactions (which involves the whole team) yields an average success rate of 1.2. Similarly a sample of 16 transactions for the second team yields a success rate of 1.7. The variances for both teams are equal to 2.0750 (standard deviation 1.4405). The success rate is calculated using a range of output measures for a transaction.

If we are only interested to know of a difference between the two teams then a two-tailed test is appropriate. In this case we accept the null hypothesis and can assume that both teams are equally successful. This is because our acceptance region is $-1.96 < Z < 1.96$ and we have computed a Z value, for this sample, of -0.833.

On the other hand, if we suspect that the first team had received better training than the second team we would use a one-tailed test.

For our example, here, this is certainly not the case since our Z value is negative. Our acceptance region is $Z < 1.645$. Since the performance is in the wrong direction we don't even need to perform a calculation. Notice that we are not doing all possible combination of tests so that we can find a significant result. Our test is based on our design of the 'experiment' or survey planned before we collect any data. Our data do not have a bearing on the form of the testing.

Numerical calculation

$n_1 = 9, n_2 = 16, \bar{x}_1 = 1.2, \bar{x}_2 = 1.7, \sigma = 1.4405, \sigma^2 = 2.0750$

$Z = -0.833$

Critical value $Z_{0.05} = 1.96$ [Table 1].

H_0: $\mu_1 - \mu_2 = 0, H_1$: $\mu_1 - \mu_2 \neq 0$. (Do not reject H_0.)

H_1: $\mu_1 - \mu_2 = 0, H_1$: $\mu_1 - \mu_2 > 0$. (Do not reject H_0.)

Test 3 *Z*-test for two population means (variances known and unequal)

Object

To investigate the significance of the difference between the means of two populations.

Limitations

1. It is necessary that the two population variances be known. (If they are not known, see the *t*-test for two population means (Test 9).)
2. The test is accurate if the populations are normally distributed. If not normal, the test may be regarded as approximate.

Method

Consider two populations with means μ_1 and μ_2 and variances σ_1^2 and σ_2^2. Independent random samples of size n_1 and n_2 are taken and sample means $\bar{x}_1$ and $\bar{x}_2$ are calculated. The test statistic

$$Z = \frac{(\bar{x}_1 - \bar{x}_2) - (\mu_1 - \mu_2)}{\left(\dfrac{\sigma_1^2}{n_1} + \dfrac{\sigma_2^2}{n_2}\right)^{\frac{1}{2}}}$$

may be compared with the standard normal distribution using either a one- or two-tailed test.

Example

Brand *A* of a jumbo-sized pack of potato crisp is known to have a more variable weight than brand *B* of potato crisp. Population variances are 0.000576 gm^2 and 0.001089 gm^2, respectively. The respective means for samples of size 13 and 8 are 80.02 gm and 79.98 gm.

Is there a difference between the two brands in terms of the weights of the jumbo packs? We do not have any pre-conceived notion of which brand might be 'heavier' so we use a two-tailed test. Our acceptance region is $-1.96 < Z < 1.96$ and our calculated Z value of 2.98. We therefore reject our null hypothesis and can conclude that there is a difference with brand *B* yielding a heavier pack of crisps.

Numerical calculation

$n_1 = 13, n_2 = 8, \bar{x}_1 = 80.02, \bar{x}_2 = 79.98, \sigma_1^2 = 0.000576, \sigma_2^2 = 0.001089$

$Z = 2.98$

Critical value $Z_{0.05} = 1.96$ [Table 1].

Reject the null hypothesis of no difference between means.

Test 4 *Z*-test for a proportion (binomial distribution)

Object

To investigate the significance of the difference between an assumed proportion p_0 and an observed proportion p.

Limitations

The test is approximate and assumes that the number of observations in the sample is sufficiently large (i.e. $n \geqslant 30$) to justify the normal approximation to the binomial.

Method

A random sample of n elements is taken from a population in which it is assumed that a proportion p_0 belongs to a specified class. The proportion p of elements in the sample belonging to this class is calculated. The test statistic is

$$Z = \frac{|p - p_0| - 1/2n}{\left\{\dfrac{p_0(1 - p_0)}{n}\right\}^{\frac{1}{2}}}.$$

This may be compared with a standard normal distribution using either a one- or two-tailed test.

Example

The pass rate for a national statistics test has been 0.5, or 50 per cent for some years. A random sample of 100 papers from independent (or non-college based) students yields a pass rate of 40 per cent. Does this show a significant difference? Our computed Z is -2.0 and our acceptance region is $-1.96 < Z < 1.96$. So we reject the null hypothesis and conclude that there is a difference in pass rates. In this case, the independent students fare worse than those attending college. While we might have expected this, there are other possible factors that could point to either an increase or decrease in the pass rate. Our two-tailed test affirms our ignorance of the possible direction of a difference, if one exists.

Numerical calculation

$n = 100, p = 0.4, p_0 = 0.5$

$Z = -2.1$

Critical value $Z_{0.05} = \pm 1.96$ [Table 1].

Reject the null hypothesis of no difference in proportions.

Test 5 *Z*-test for the equality of two proportions (binomial distribution)

Object

To investigate the assumption that the proportions π_1 and π_2 of elements from two populations are equal, based on two samples, one from each population.

Limitations

The test is approximate and assumes that the number of observations in the two samples is sufficiently large (i.e. $n_1, n_2 \geqslant 30$) to justify the normal approximation to the binomial.

Method

It is assumed that the populations have proportions π_1 and π_2 with the same characteristic. Random samples of size n_1 and n_2 are taken and respective proportions p_1 and p_2 calculated. The test statistic is

$$Z = \frac{(p_1 - p_2)}{\left\{P(1-P)\left(\frac{1}{n_1} + \frac{1}{n_2}\right)\right\}^{\frac{1}{2}}}$$

where

$$P = \frac{p_1 n_1 + p_2 n_2}{n_1 + n_2}.$$

Under the null hypothesis that $\pi_1 = \pi_2, Z$ is approximately distributed as a standard normal deviate and the resulting test may be either one- or two-tailed.

Example

Two random samples are taken from two populations, which are two makes of clock mechanism produced in different factories. The first sample of size 952 yielded the proportion of clock mechanisms, giving accuracy not within fixed acceptable limits over a period of time, to be 0.325 per cent. The second sample of size 1168 yielded 5.73 per cent. What can be said about the two populations of clock mechanisms, are they significantly different? Again, we do not have any pre-conceived notion of whether one mechanism is better than the other, so a two-tailed test is employed.

With a Z value of -6.93 and an acceptance region of $-1.96 < Z < 1.96$, we reject the null hypothesis and conclude that there is significant difference between the mechanisms in terms of accuracy. The second mechanism is significantly less accurate than the first.

Numerical calculation

$n_1 = 952, n_2 = 1168, p_1 = 0.00325, p_2 = 0.0573$

$Z = -6.93$

Critical value $Z_{0.05} = \pm 1.96$ [Table 1].

Reject the null hypothesis.

Test 6 *Z*-test for comparing two counts (Poisson distribution)

Object

To investigate the significance of the difference between two counts.

Limitations

The test is approximate and assumes that the counts are large enough for the normal approximation to the Poisson to apply.

Method

Let n_1 and n_2 be the two counts taken over times t_1 and t_2, respectively. Then the two average frequencies are $R_1 = n_1/t_1$ and $R_2 = n_2/t_2$. To test the assumption of equal average frequencies we use the test statistic

$$Z = \frac{(R_1 - R_2)}{\left(\dfrac{R_1}{t_1} + \dfrac{R_2}{t_2}\right)^{\frac{1}{2}}}.$$

This may be compared with a standard normal distribution using either a one-tailed or two-tailed test.

Example

Two traffic roundabouts are compared for intensity of traffic at non-peak times with steady conditions. Roundabout one has 952/2 arrivals over 11 minutes and roundabout two has 1168/2 arrivals over 15 minutes. The arrival rates, per minute, are therefore 476/11 (43.27) and 584/15 (38.93) respectively.

What do these results say about the two arrival rates or frequency taken over the two time intervals? We calculate a Z value of 2.4 and have an acceptance region of $-1.96 < Z < 1.96$. So we reject the null hypothesis of no difference between the two rates. Roundabout one has an intensity of arrival significantly higher than roundabout two.

Numerical calculation

$n_1 = 952, n_2 = 1168, R_1 = \dfrac{n_1}{t_1} = 43.27, R_2 = \dfrac{n_2}{t_2} = 38.93$

$t_1 = 22, t_2 = 30$

$$Z = \frac{(R_1 - R_2)}{\left(\dfrac{R_1}{t_1} + \dfrac{R_2}{t_2}\right)^{\frac{1}{2}}} = \frac{4.34}{(3.26)^{\frac{1}{2}}} = \frac{4.34}{1.81} = 2.40$$

Critical value $Z_{0.05} = 1.96$ [Table 1].

Reject the null hypothesis of no difference between the counts.

Test 7 *t*-test for a population mean (variance unknown)

Object

To investigate the significance of the difference between an assumed population mean μ_0 and a sample mean $\bar{x}$.

Limitations

1. If the variance of the population σ^2 is known, a more powerful test is available: the Z-test for a population mean (Test 1).
2. The test is accurate if the population is normally distributed. If the population is not normal, the test will give an approximate guide.

Method

From a population with assumed mean μ_0 and unknown variance, a random sample of size n is taken and the sample mean $\bar{x}$ calculated as well as the sample standard deviation using the formula

$$s = \left\{ \frac{\sum_{i=1}^{n} (x_i - \bar{x})}{n-1} \right\}^{\frac{1}{2}} .$$

The test statistic is

$$t = \frac{\bar{x} - \mu_0}{s/\sqrt{n}}$$

which may be compared with Student's t-distribution with $n - 1$ degrees of freedom. The test may be either one-tailed or two-tailed.

Example

A sample of nine plastic nuts yielded an average diameter of 3.1 cm with estimated standard deviation of 1.0 cm. It is assumed from design and manufacturing requirements that the population mean of nuts is 4.0 cm. What does this say about the mean diameter of plastic nuts being produced? Since we are concerned about both under- and over-sized nuts (for different reasons) a two-tailed test is appropriate.

Our computed t value is -2.7 and acceptance region $-2.3 < t < 2.3$. We reject the null hypothesis and accept the alternative hypothesis of a difference between the sample and population means. There is a significant difference (a drop in fact) in the mean diameters of plastic nuts (i.e. between the sample and population).

Numerical calculation

$\mu_0 = 4, n = 9, \bar{x} = 3.1, s = 1.0, \nu = n - 1$

$t = -2.7$

Critical value $t_{8;\,0.025} = \pm 2.3$ [Table 2].

H_0: $\mu = \mu_0, H_1$: $\mu \neq \mu_0$. (Reject H_0.)

Test 8 *t*-test for two population means (variances unknown but equal)

Object

To investigate the significance of the difference between the means of two populations.

Limitations

1. If the variance of the populations is known, a more powerful test is available: the Z-test for two population means (Test 2).
2. The test is accurate if the populations are normally distributed. If the populations are not normal, the test will give an approximate guide.

Method

Consider two populations with means μ_1 and μ_2. Independent random samples of size n_1 and n_2 are taken from which sample means $\bar{x}_1$ and $\bar{x}_2$ together with sums of squares

$$s_1^2 = \sum_{i=1}^{n_1} (x_i - \bar{x}_1)^2$$

and

$$s_2^2 = \sum_{i=1}^{n_2} (x_i - \bar{x}_2)^2$$

are calculated. The best estimate of the population variance is found as $s^2 = [(n_1 - 1)s_1^2 + (n_2 - 1)s_2^2]/(n_1 + n_2 - 2)$. The test statistic is

$$t = \frac{(\bar{x}_1 - \bar{x}_2) - (\mu_1 - \mu_2)}{s\left(\dfrac{1}{n_1} + \dfrac{1}{n_2}\right)^{\frac{1}{2}}}$$

which may be compared with Student's t-distribution with $n_1 + n_2 - 2$ degrees of freedom. The test may be either one-tailed or two-tailed.

Example

Two snack foods are made and sold in 30 gm packets. Random samples of size 12 are taken from the production line of each snack food and means and variances obtained viz.: mean1 31.75 gm, variance1 112.25 gm^2; mean2 28.67 gm, variance2 66.64 gm^2. What can be said about the two production processes in relation to the weight of packets?

We use a two-tailed test and find that t is 0.798. Our acceptance region is $-2.07 < t < 2.07$ and so we accept our null hypothesis. So we can conclude that the mean weight of packs from the two production lines is the same.

Numerical calculation

$n_1 = 12, n_2 = 12, \bar{x}_1 = 31.75, \bar{x}_2 = 28.67, \nu = n_1 + n_2 - 2$

$s_1^2 = 112.25, s_2^2 = 66.64$

$s^2 = 89.445$

$t = 0.798, \nu = 12 + 12 - 2 = 22$

Critical value $t_{22;\,0.025} = 2.07$ [Table 2].

Reject the alternative hypothesis.

Test 9 *t*-test for two population means (variances unknown and unequal)

Object

To investigate the significance of the difference between the means of two populations.

Limitations

1. If the variances of the populations are known, a more powerful test is available: the Z-test for two population means (Test 3).
2. The test is approximate if the populations are normally distributed or if the sample sizes are sufficiently large.
3. The test should only be used to test the hypothesis $\mu_1 = \mu_2$.

Method

Consider two populations with means μ_1 and μ_2. Independent random samples of size n_1 and n_2 are taken from which sample means $\bar{x}_1$ and $\bar{x}_2$ and variances

$$s_1^2 = \frac{\sum_{i=1}^{n_1}(x_i - \bar{x}_1)^2}{n_1 - 1} \quad \text{and} \quad s_2^2 = \frac{\sum_{i=1}^{n_2}(x_i - \bar{x}_2)^2}{n_2 - 1}$$

are calculated. The test statistic is

$$t = \frac{(\bar{x}_1 - \bar{x}_2) - (\mu_1 - \mu_2)}{\left(\dfrac{s_1^2}{n_1} + \dfrac{s_2^2}{n_2}\right)^{\frac{1}{2}}}$$

which may be compared with Student's t-distribution with degrees of freedom given by

$$\nu = \left\{ \frac{\left\{\dfrac{s_1^2}{n_1} + \dfrac{s_2^2}{n_2}\right\}^2}{\dfrac{s_1^4}{n_1^2(n_1 - 1)} + \dfrac{s_2^4}{n_2^2(n_2 - 1)}} \right\}.$$

Example

Two financial organizations are about to merge and, as part of the rationalization process, some consideration is to be made of service duplication. Two sales teams responsible for essentially identical products are compared by selecting samples from each and reviewing their respective profit contribution levels per employee over a period of two weeks. These are found to be 3166.00 and 2240.40 with estimated

variance of 6328.27 and 221 661.3 respectively. How do the two teams compare on performance?

We compute a t value of 5.72. Our acceptance region is $-2.26 < t < 2.26$ so we reject the null hypothesis and accept the alternative. There is a significant difference between the two teams. Team 1 is more productive than team 2.

Numerical calculation

$n_1 = 4, n_2 = 9, \bar{x}_1 = 3166.0, \bar{x}_2 = 2240.4, s_1^2 = 6328.67, s_2^2 = 221\,661.3$

$t = 5.72, \nu = 9$ (rounded)

Critical value $t_{9;\,0.025} = 2.26$ [Table 2].

Reject the null hypothesis.

Test 10 *t*-test for two population means (method of paired comparisons)

Object

To investigate the significance of the difference between two population means, μ_1 and μ_2. No assumption is made about the population variances.

Limitations

1. The observations for the two samples must be obtained in pairs. Apart from population differences, the observations in each pair should be carried out under identical, or almost identical, conditions.
2. The test is accurate if the populations are normally distributed. If not normal, the test may be regarded as approximate.

Method

The differences d_i are formed for each pair of observations. If there are n such pairs of observations, we can calculate the variance of the differences by

$$s^2 = \sum_{i=1}^{n} \frac{(d_i - \bar{d})^2}{n-1}$$

Let the means of the samples from the two populations be denoted by $\bar{x}_1$ and $\bar{x}_2$. Then the test statistic becomes

$$t = \frac{(\bar{x}_1 - \bar{x}_2) - 0}{s/n^{\frac{1}{2}}}$$

which follows Student's t-distribution with $n - 1$ degrees of freedom. The test may be either one-tailed or two-tailed.

Example

To compare the efficacy of two treatments for a respiratory condition, ten patients are selected at random and the treatments are administered using an oral spray. The patients then perform a treadmill exercise until a maximum exercise rate is reached. The times for these are compared. A suitable period of time is ensured between treatments to prevent the effect of treatments to interact. Do the two treatments differ? In this case we do not expect one particular treatment to be superior to the other so a two-tailed test is used. We compute a t value of -0.11 and have an acceptance region of $-2.26 < t < 2.26$. So we accept the null hypothesis of no difference between the two treatments. However, in such situations it is often the case that an improvement over an existing or original treatment is expected. Then a one-tailed test would be appropriate.

Numerical calculation

$\bar{d} = \bar{x}_1 - \bar{x}_2 = -0.1, n = 10, \nu = n - 1, s = 2.9$

$t = -0.11, \nu = 9$

Critical value $t_{9;\,0.025} = 2.26$ [Table 2].

Do not reject the null hypothesis of no difference between means.

Test 11 *t*-test of a regression coefficient

Object

To investigate the significance of the regression coefficient of y on x.

Limitations

The usual assumptions for regression should apply, namely:

1. the variable y follows a normal distribution for each value of x;
2. the variance among the y values remains constant for any given values of x.

Method

In order to estimate a linear regression of the form $y = A + B(x - \bar{x})$, a sample of n pairs of points (x_i, y_i) is required. B is called the regression coefficient, and to test the null hypothesis that this is equal to zero we first calculate the sample estimate

$$b = \frac{\sum x_i y_i - \frac{1}{n}\sum x_i \sum y_i}{\sum x_i^2 - \frac{1}{n}\left(\sum x_i\right)^2}.$$

The variance of the xs and the variance of the ys about the regression line are calculated as follows:

$$s_x^2 = \frac{\sum (x_i - \bar{x})^2}{n-1} \quad \text{and} \quad s_{y\cdot x}^2 = \frac{\sum \{y_i - \bar{y} - b(x_i - \bar{x})\}^2}{n-2}$$

where $\bar{x}$ and $\bar{y}$ are the means of the xs and ys, respectively. The test statistic becomes

$$t = \frac{bs_x}{s_{y\cdot x}}(n-1)^{-\frac{1}{2}}$$

which follows Student's t-distribution with $n - 2$ degrees of freedom. The test must be two-tailed since b may be positive or negative. However, the test may be one-tailed if the alternative hypothesis is directional.

Example

In an investigation of the relationship between a reaction test, on a vehicle simulator, and a composite test a sample of 12 male subjects is selected. The composite test of reactions is a much cheaper alternative to a vehicle simulator test. A regression relationship is computed with regression coefficient 5.029 and t value 6.86. The acceptance region for the null hypothesis is $-2.23 < t < 2.23$. Since the computed t value lies outside the acceptance region we conclude that slope (b coefficient) is significantly greater than zero and a significant regression exists.

Notice that the test does not tell us how good a predictor x is of y, only that the regression is significant.

Numerical calculation

$\sum x_i = 766, \sum y_i = 1700, \sum x_i^2 = 49\,068,$

$\sum y_i^2 = 246\,100, \sum x_i y_i = 109\,380$

$n = 12, \bar{x} = 68.83, \bar{y} = 141.67, \nu = n - 2$

$s_x^2 = 15.61, s_y^2 = 478.8, b = 5.029$

$s_{y \cdot x}^2 = 92.4$

$t = 6.86, \nu = 10$

Critical value $t_{10;\,0.025} = \pm 2.23$ [Table 2].

Reject the null hypothesis.

Test 12 *t*-test of a correlation coefficient

Object

To investigate whether the difference between the sample correlation coefficient and zero is statistically significant.

Limitations

It is assumed that the x and y values originate from a bivariate normal distribution, and that the relationship is linear. To test an assumed value of the population coefficient other than zero, refer to the Z-test for a correlation coefficient (Test 13).

Method

Given a sample of n points (x_i, y_i) the correlation coefficient r is calculated from the formula

$$r = \frac{\sum (x_i - \bar{x})(y_i - \bar{y})}{\left[\sum (x_i - \bar{x})^2 \sum (y_i - \bar{y})^2\right]^{\frac{1}{2}}}.$$

To test the null hypothesis that the population value of r is zero, the test statistic

$$t = \frac{r}{\sqrt{1 - r^2}} \cdot \sqrt{n - 2}$$

is calculated and this follows Student's t-distribution with $n - 2$ degrees of freedom. The test will normally be two-tailed but in certain cases could be one-tailed.

Example

In a study of the possible relationship between advertising on television and product preferences a panel of television viewers is selected. For two brands of toothpaste, one supermarket own brand and one popular brand, panel members were asked to score (on a scale from 1 to 20) their preference for each product. The correlation coefficient between brands was 0.32, which is modest but is it significantly greater than zero? The calculated t value is 1.35. Our acceptance region is $-1.35 < t < 1.35$ so we accept the null hypothesis. So there is no association between the brands compared, which would suggest a clear preference for popular brand or own brand. Consumers are less likely to substitute own brand for popular brand when preferences appear not to be associated.

Numerical calculation

$n = 18, r = 0.32, \nu = n - 2$

$$t = \frac{r\sqrt{n-2}}{\sqrt{1-r^2}} = \frac{0.32\sqrt{16}}{\sqrt{1-(0.32)^2}} = 1.35$$

Critical value $t_{16;\,0.05} = 1.75$ [Table 2].

Do not reject the null hypothesis. *NB*: In this case the x and y variables are independent.

Test 13 *Z*-test of a correlation coefficient

Object

To investigate the significance of the difference between a correlation coefficient and a specified value ρ_0.

Limitations

1. The x and y values originate from normal distributions.
2. The variance in the y values is independent of the x values.
3. The relationship is linear.

When these conditions cannot be met, the user should turn to the Kendall rank correlation test (Test 59).

Method

With r as defined in the t-test of a correlation coefficient (Test 12), using the Fisher Z-transformation we have

$$Z_1 = \frac{1}{2}\log_e\left(\frac{1+r}{1-r}\right) = 1.1513\log_{10}\left(\frac{1+r}{1-r}\right).$$

The distribution of Z_1 is approximately normal with mean μ_{Z_1} and standard deviation σ_{Z_1} where

$$\mu_{Z_1} = \frac{1}{2}\log_e\left(\frac{1+\rho_0}{1-\rho_0}\right) = 1.1513\log_{10}\left(\frac{1+r}{1-r}\right)$$

$$\sigma_{Z_1} = \frac{1}{\sqrt{n-3}}.$$

The test statistic is now

$$Z = \frac{Z_1 - \mu_{Z_1}}{\sigma_{Z_1}}.$$

Example

A market research company has assumed from previous research that the correlation between two brands in terms of consumer preference is 0.50. This value has a bearing on stocking levels in supermarkets since one brand will often substitute for another when the number on the shelves of one product runs out. A panel of 24 consumers produces a correlation on preference scores (based on a scale of 1 to 20) for the two brands of 0.75. Can we say that the correlation coefficient is at least 0.50? The Fisher Z-transformation value, calculated as 0.973, yields a test statistic of 1.94. The acceptance region is $Z < 1.64$. Since the calculated value is greater than the critical value we reject the null hypothesis. This means that the correlation coefficient is at least 0.50 and there is no need to re-evaluate supermarket stocking policy for these two products.

Numerical calculation

$r = 0.75, \rho_0 = 0.50, n = 24$

$$\mu_{Z_1} = 1.1513 \log_{10} 3 = 0.5493, Z_1 = 1.1513 \log_{10} \left(\frac{1 + 0.75}{1 - 0.75} \right)$$

$$= 0.9730 \text{ [Table 4]}$$

$$\sigma_{Z_1} = 0.2182$$

$$Z = \frac{Z_1 - \mu_{Z_1}}{\sigma_{Z_1}} = 1.94.$$

The critical value at $\alpha = 0.10$ is 1.64 [Table 1].
The calculated value is greater than the critical value.
Reject the null hypothesis of no difference.

Test 14 *Z*-test for two correlation coefficients

Object

To investigate the significance of the difference between the correlation coefficients for a pair of variables occurring from two different samples and the difference between two specified values ρ_1 and ρ_2.

Limitations

1. The x and y values originate from normal distributions.
2. The variance in the y values is independent of the x values.
3. The relationships are linear.

Method

Using the notation of the Z-test of a correlation coefficient, we form for the first sample

$$Z_1 = \frac{1}{2}\log_e\left(\frac{1+r_1}{1-r_1}\right) = 1.1513\log_{10}\left(\frac{1+r_1}{1-r_1}\right)$$

which has mean $\mu_{Z_1} = \frac{1}{2}\log_e[(1+\rho_1)/(1-\rho_1)]$ and variance $\sigma_{Z_1} = 1/\sqrt{n_1-3}$, where n_1 is the size of the first sample; Z_2 is determined in a similar manner. The test statistic is now

$$Z = \frac{(Z_1 - Z_2) - (\mu_{Z_1} - \mu_{Z_2})}{\sigma}$$

where $\sigma = (\sigma_{Z_1}^2 + \sigma_{Z_2}^2)^{\frac{1}{2}}$. Z is normally distributed with mean 0 and with variance 1.

Example

A market research company is keen to categorize a variety of brands of potato crisp based on the correlation coefficients of consumer preferences. The market research company has found that if consumers' preferences for brands are similar then marketing programmes can be merged. Two brands of potato crisp are compared for two advertising regions. Panels are selected of sizes 28 and 35 for the two regions and correlation coefficients for brand preferences are 0.50 and 0.30 respectively. Are the two associations statistically different or can marketing programmes be merged? The calculated Z value is 0.8985 and the acceptance region for the null hypothesis is $-1.96 < Z < 1.96$. So we accept the null hypothesis and conclude that we can go ahead and merge the marketing programmes. This, of course, assumes that the correlation coefficient is a good measure to use for grouping market research programmes.

Numerical calculation

$n_1 = 28, n_2 = 35, r_1 = 0.50, r_2 = 0.30, \alpha = 0.05$

$$Z_1 = 1.1513\log_{10}\left(\frac{1+r_1}{1-r_1}\right) = 0.5493 \text{ [Table 4]}$$

$$Z_2 = 1.1513 \log_{10}\left(\frac{1+r_2}{1-r_2}\right) = 0.3095 \text{ [Table 4]}$$

$$\sigma = \left(\frac{1}{n_1-3} + \frac{1}{n_2-3}\right)^{\frac{1}{2}} = 0.2669$$

$$Z = \frac{0.5493 - 0.3095}{0.2669} = 0.8985$$

The critical value at $\alpha = 0.05$ is 1.96 [Table 1].
Do not reject the null hypothesis.

Test 15 χ^2-test for a population variance

Object

To investigate the difference between a sample variance s^2 and an assumed population variance σ_0^2.

Limitations

It is assumed that the population from which the sample is drawn follows a normal distribution.

Method

Given a sample of n values $x_1, x_2, \ldots, x_n$, the values of

$$\bar{x} = \frac{\sum x_i}{n} \quad \text{and} \quad s^2 = \frac{\sum (x_i - \bar{x})^2}{n-1}$$

are calculated. To test the null hypothesis that the population variance is equal to σ_0^2 the test statistic $(n-1)s^2/\sigma_0^2$ will follow a χ^2-distributkm with $n-1$ degrees of freedom. The test may be either one-tailed or two-tailed.

Example

A manufacturing process produces a fixed fluid injection into micro-hydraulic systems. The variability of the volume of injected fluid is critical and is set at 9 sq ml. A sample of 25 hydraulic systems yields a sample variance of 12 sq ml. Has the variability of the volume of fluid injected changed? The calculated chi-squared value is 32.0 and the 5 per cent critical value is 36.42. So we do not reject the null hypothesis of no difference. This means that we can still consider the variability to be set as required.

Numerical calculation

$\bar{x} = 70, \sigma_0^2 = 9, n = 25, s^2 = 12, \nu = 24$

$$\chi^2 = (n-1)s^2/\sigma_0^2 = \frac{24 \times 12}{9} = 32.0$$

Critical value $x^2_{24;\,0.05} = 36.42$ [Table 5].

Do not reject the null hypothesis. The difference between the variances is not significant.

Test 16 *F*-test for two population variances (variance ratio test)

Object

To investigate the significance of the difference between two population variances.

Limitations

The two populations should both follow normal distributions. (It is not necessary that they should have the same means.)

Method

Given samples of size n_1 with values $x_1, x_2, \ldots, x_{n_1}$ and size n_2 with values $y_1, y_2, \ldots, y_{n_2}$ from the two populations, the values of

$$\bar{x} = \frac{\sum x_i}{n_1}, \quad \bar{y} = \frac{\sum y_i}{n_2}$$

and

$$s_1^2 = \frac{\sum (x_i - \bar{x})^2}{n_1 - 1}, \quad s_2^2 = \frac{\sum (y_i - \bar{y})^2}{n_2 - 1}$$

can be calculated. Under the null hypothesis that the variances of the two populations are equal the test statistic $F = s_1^2/s_2^2$ follows the F-distribution with $(n_1 - 1, n_2 - 1)$ degrees of freedom. The test may be either one-tailed or two-tailed.

Example

Two production lines for the manufacture of springs are compared. It is important that the variances of the compression resistance (in standard units) for the two production lines are the same. Two samples are taken, one from each production line and variances are calculated. What can be said about the two population variances from which the two samples have been taken? Is it likely that they differ? The variance ratio statistic F is calculated as the ratio of the two variances and yields a value of $0.36/0.087 = 4.14$. The 5 per cent critical value for F is 5.41. We do not reject our null hypothesis of no difference between the two population variances. There is no significant difference between population variances.

Numerical calculation

$n_1 = 4, n_2 = 6, \sum x = 0.4, \sum x^2 = 0.30, s_1^2 = 0.087$

$\sum y = 0.06, \sum y^2 = 1.78, s_2^2 = 0.36$

$$F_{3;5} = \frac{0.36}{0.087} = 4.14$$

Critical value $F_{3.5;0.05} = 5.41$ [Table 3].

Do not reject the null hypothesis. The two population variances are not significantly different from each other.

Test 17 *F*-test for two population variances (with correlated observations)

Object

To investigate the difference between two population variances when there is correlation between the pairs of observations.

Limitations

It is assumed that the observations have been performed in pairs and that correlation exists between the paired observations. The populations are normally distributed.

Method

A random sample of size n yields the following pairs of observations $(x_1, y_1), (x_2, y_2), \ldots, (x_n, y_n)$. The variance ratio F is calculated as in Test 16. Also the sample correlation r is found from

$$r = \frac{\sum (x_i - \bar{x})(y_i - \bar{y})}{\left[\sum (x_i - \bar{x})^2 \sum (y_i - \bar{y})^2\right]^{\frac{1}{2}}}.$$

The quotient

$$\gamma_F = \frac{F - 1}{[(F + 1)^2 - 4r^2F]^{\frac{1}{2}}}$$

provides a test statistic with degrees of freedom $\nu = n - 2$. The critical values for this test can be found in Table 6. Here the null hypothesis is $\sigma_1^2 = \sigma_2^2$, when the population correlation is not zero. Here F is greater than 1.

Example

A researcher tests a sample panel of television viewers on their support for a particular issue prior to a focus group, during which the issue is discussed in some detail. The panel members are then asked the same questions after the discussion. The pre-discussion view is x and the post-discussion view is y. The question, here, is 'has the focus group altered the variability of responses?'

We find the test statistic, F, is 0.796. Table 6 gives us a 5 per cent critical value of 0.811. For this test, since the calculated value is greater than the critical value, we do not reject the null hypothesis of no difference between variances. Hence the focus group has not altered the variability of responses.

Numerical calculation

$n_1 = n_2 = 6, \sum x = 0.4, \sum x^2 = 0.30, s_1^2 = 0.087$

$\sum y = 0.06, \sum y^2 = 1.78, s_2^2 = 0.36, F = \dfrac{s_2^2}{s_1^2} = 4.14, r = 0.811$

$$\gamma_F = \frac{F-1}{[(F+1)^2 - 4r^2F]^{\frac{1}{2}}} = \frac{4.14-1}{[(5.14)^2 - 4r^2.4.14]^{\frac{1}{2}}}$$

$$= \frac{3.14}{[26.42 - 16.56 \times 0.658]^{\frac{1}{2}}} = 0.796$$

$\alpha = 0.05, \nu = n - 2 = 4, r = 0.811$ [Table 6].

Hence do not reject the hypothesis of no difference between variances.
The null hypothesis $\sigma_1^2 = \sigma_2^2$ has to be reflected when the value of the test-statistic equals or exceeds the critical value.

Test 18 Hotelling's T^2-test for two series of population means

Object

To compare the results of two experiments, each of which yields a multivariate result. In other words, we wish to know if the mean pattern obtained from the first experiment agrees with the mean pattern obtained for the second.

Limitations

All the variables can be assumed to be independent of each other and all variables follow a multivariate normal distribution. (The variables are usually correlated.)

Method

Denote the results of the two experiments by subscripts A and B. For ease of description we shall limit the number of variables to three and we shall call these x, y and z. The number of observations is denoted by n_A and n_B for the two experiments. It is necessary to solve the following three equations to find the statistics a, b and c:

$$\begin{aligned}
&a[(xx)_A + (xx)_B] + b[(xy)_A + (xy)_B] + c[(xz)_A + (xz)_B] \\
&\quad = (n_A + n_B - 2)(\bar{x}_A - \bar{x}_B) \\
&a[(xy)_A + (xy)_B] + b[(yy)_A + (yy)_B] + c[(yz)_A + (yz)_B] \\
&\quad = (n_A + n_B - 2)(\bar{y}_A - \bar{y}_B) \\
&a[(xz)_A + (xz)_B] + b[(yz)_A + (yz)_B] + c[(zz)_A + (zz)_B] \\
&\quad = (n_A + n_B - 2)(\bar{z}_A - \bar{z}_B)
\end{aligned}$$

where $(xx)_A = \sum (x_A - \bar{x}_A)^2$, $(xy)_A = \sum (x_A - \bar{x}_A)(y_A - \bar{y}_A)$, and similar definitions exist for other terms.

Hotelling's T^2 is defined as

$$T^2 = \frac{n_A n_B}{n_A + n_B} \cdot \{a(\bar{x}_A - \bar{x}_B) + b(\bar{y}_A - \bar{y}_B) + c(\bar{z}_A - \bar{z}_B)\}$$

and the test statistic is

$$F = \frac{n_A + n_B - p - 1}{p(n_A + n_B - 2)} T^2$$

which follows an F-distribution with $(p, n_A + n_B - p - 1)$ degrees of freedom. Here p is the number of variables.

Example

Two batteries of visual stimulus are applied in two experiments on young male and female volunteer students. A researcher wishes to know if the multivariate pattern of

responses is the same for males and females. The appropriate F statistic is computed as 3.60 and compared with the tabulated value of 4.76 [Table 3]. Since the computed F value is less than the critical F value the null hypothesis is of no difference between the two multivariate patterns of stimulus. So the males and females do not differ in their responses on the stimuli.

Numerical calculation

$n_A = 6, n_B = 4, DF = \nu = 6 + 4 - 4 = 6, \alpha = 0.05$

$(xx) = (xx)_A + (xx)_B = 19, (yy) = 30, (zz) = 18, (xy) = -6, \nu_1 = p = 3$

$(xz) = 1, (yz) = -7, \bar{x}_A = +7, \bar{x}_B = 4.5, \bar{y}_A = 8, \bar{y}_B = 6, \bar{z}_A = 6, \bar{z}_B = 5$

The equations

$$\begin{aligned} 19a - 6b + c &= 20 \\ -6a + 30b - 7c &= 16 \\ a - 7b + 18c &= 8 \end{aligned}$$

are satisfied by $a = 1.320$, $b = 0.972$, $c = 0.749$. Thus

$$T^2 = \frac{6 \times 4}{10} \cdot (1.320 \times 2.5 + 0.972 \times 2 + 0.749 \times 1) = 14.38$$

$$F = \frac{6}{3 \times 8} \times 14.38 = 3.60$$

Critical value $F_{3.6;0.0} = 4.76$ [Table 3].
Do not reject the null hypothesis.

Test 19 Discriminant test for the origin of a *p*-fold sample

Object

To investigate the origin of one series of values for p random variates, when one of two markedly different populations may have produced that particular series.

Limitations

This test provides a decision rule which is closely related to Hotelling's T^2-test (Test 18), hence is subject to the same limitations.

Method

Using the notation of Hotelling's T^2-test, we may take samples from the two populations and obtain two quantities

$$D_A = a\bar{x}_A + b\bar{y}_A + c\bar{z}_A$$
$$D_B = a\bar{x}_B + b\bar{y}_B + c\bar{z}_B$$

for the two populations. From the series for which the origin has to be traced we can obtain a third quantity

$$D_S = a\bar{x}_S + b\bar{y}_S + c\bar{z}_S.$$

If $D_A - D_S < D_B - D_S$ we say that the series belongs to population A, but if $D_A - D_S > D_B - D_S$ we conclude that population B produced the series under consideration.

Example

A discriminant function is produced for a collection of pre-historic dog bones. A new relic is found and the appropriate measurements are taken. There are two ancient populations of dog A or B to which the new bones could belong. To which population do the new bones belong? This procedure is normally performed by statistical computer software. The D_A and D_B values as well as the D_S value are computed. The D_S value is closer to D_A and so the new dog bone relic belongs to population A.

Numerical calculation

$a = 1.320, b = 0.972, c = 0.749$

$\bar{x}_A = 7, \bar{y}_A = 8, \bar{z}_A = 6, \bar{x}_B = 4.5, \bar{y}_B = 6, \bar{z}_B = 5$

$D_A = 1.320 \times 7 + 0.972 \times 8 + 0.749 \times 6 = 21.510$

$D_B = 1.320 \times 4.5 + 0.972 \times 6 + 0.749 \times 5 = 15.517$

If $\bar{x}_S = 6$, $\bar{y}_S = 6$ and $\bar{z}_S = 7$, then

$D_S = 1.320 \times 6 + 0.972 \times 6 + 0.749 \times 7 = 18.995$

$D_A - D_S = 21.510 - 18.995 = 2.515$

$D_B - D_S = 15.517 - 18.995 = -3.478$

D_S lies closer to D_A. D_S belongs to population A.

Test 20 Fisher's cumulant test for normality of a population

Object

To investigate the significance of the difference between a frequency distribution based on a given sample and a normal frequency distribution with the same mean and the same variance.

Limitations

The sample size should be large, say $n > 50$. If the two distributions do not have the same mean and the same variance then the w/s-test (Test 33) can be used.

Method

Sample moments can be calculated by

$$M_r = \sum_{i=1}^{n} x_i^r \quad \text{or} \quad M_r = \sum_{i=1}^{n} x_i^n f_i$$

where the x_i are the interval midpoints in the case of grouped data and f_i is the frequency. The first four sample cumulants (Fisher's K-statistics) are

$$K_1 = \frac{M_1}{n}$$

$$K_2 = \frac{nM_2 - M_1^2}{n(n-1)}$$

$$K_3 = \frac{n^2M_3 - 3nM_2M_1 + 2M_1^3}{n(n-1)(n-2)}$$

$$K_4 = \frac{(n^3+n^2)M_4 - 4(n^2+n)M_3M_1 - 3(n^2-n)M_2^2 + 12M_2M_1^2 - 6M_1^4}{n(n-1)(n-2)(n-3)}$$

To test for skewness the test statistic is

$$u_1 = \frac{K_3}{(K_2)^{\frac{3}{2}}} \times \left(\frac{n}{6}\right)^{\frac{1}{2}}$$

which should follow a standard normal distribution.

To test for kurtosis the test statistic is

$$u_2 = \frac{K_4}{(K_2)^2} \times \left(\frac{n}{24}\right)^{\frac{1}{2}}$$

which should follow a standard normal distribution.

A combined test can be obtained using the test statistic

$$\chi^2 = \left[\frac{K_3}{(K_2)^{\frac{3}{2}}} \times \left(\frac{n}{6}\right)^{\frac{1}{2}}\right]^2 + \left[\frac{K_4}{(K_2)^2} \times \left(\frac{n}{24}\right)^{\frac{1}{2}}\right]^2$$

which will approximately follow a χ^2-distribution with two degrees of freedom.

Example

Example A

A large sample of 190 component measurements yields the following calculations (see table). Do the sample data follow a normal distribution? The test for skewness is a u_1 statistic of 0.473 and the critical value of the normal test statistic is 1.96. Since u_1 is less than this critical value we do not reject the null hypothesis of no difference. So for skewness the data are similar to a normal distribution. For kurtosis we have u_2 statistic of 0.474 and, again, a critical value of 1.96. So, again, we accept the null hypothesis; kurtosis is not significantly different from that of a normal distribution with the same mean and variance. The combined test gives a calculated chi-squared value 0.449 which is smaller than the 5 per cent critical value of 5.99. So we conclude that the data follow a normal distribution.

Example B

We calculate the values of skewness and kurtosis together with their respective standard deviations and produce:

$$u_1 = \text{skewness/s d} = 0.477$$

$$u_2 = \text{kurtosis/s d} = 0.480$$

Table 7 gives (for sample sizes 200 and 175) critical values for u_1 of 0.282 to 0.301 and for u_2 of 0.62 to 0.66. So, again, we accept the null hypothesis.

Numerical calculation

Example A

$$\sum f = n = 190, \sum fx = 151, \sum fx^2 = 805,$$

$$\sum fx^3 = 1837, \sum fx^4 = 10\,753$$

i.e. $M_1 = 151, M_2 = 805, M_3 = 1837, M_4 = 10\,753$

$$K_2 = \frac{(190 \times 805) - (151)^2}{190 \times 189} = 3.624310$$

$$K_3 = \frac{(190)^2 \times 1837 - 3 \times 190 \times 805 \times 151 + 2(151)^3}{190 \times 189 \times 188} = 0.5799445$$

$$K_4 = \frac{2\,795\,421\,924}{190 \times 189 \times 188 \times 187} = 2.214280$$

Test for skewness

$$u_1 = \frac{0.579945}{3.62431\sqrt{3.624310}} \times 5.6273 = 0.08405 \times 5.6273 = 0.473$$

The critical value at $\alpha = 0.05$ is 1.96.
Do not reject the null hypothesis [Table 1].

Test for kurtosis

$$u_2 = \frac{2.214279}{(3.62431)^2} \times \left(\frac{190}{24}\right)^{\frac{1}{2}} = 0.1686 \times 2.813657 = 0.474$$

The critical value at $\alpha = 0.05$ is 1.96.
Do not reject the null hypothesis [Table 1].

Combined test

$$\chi^2 = (0.473)^2 + (0.474)^2 = 0.2237 + 0.2250 = 0.449$$

which is smaller than the critical value 5.99 [Table 5].

Example B

$$\text{Let skewness} = g_1 = \frac{K_3}{K_2\sqrt{K_2}} = \frac{0.579945}{3.624310\sqrt{3.624310}}$$
$$= 0.084052$$

$$\text{kurtosis} = g_2 = \frac{K_4}{K_2^2} = \frac{2.214279}{(3.624310)^2} = 0.168570$$

$$\text{standard deviation } \sigma(g_1) = \sqrt{\frac{6n(n-1)}{(n-2)(n+1)(n+3)}}$$
$$= \sqrt{\frac{6 \times 190 \times 189}{188 \times 191 \times 193}} = \sqrt{0.0310898} = 0.176323$$

$$\text{standard deviation } \sigma(g_2) = \sqrt{\frac{24n(n-1)^2}{(n-3)(n-2)(n+3)(n+5)}}$$
$$= \sqrt{\frac{24 \times 190 \times 189^2}{187 \times 188 \times 193 \times 195}} = 0.350872$$

Here $u_1 = \dfrac{0.084052}{0.176323} = 0.477$, $u_2 = \dfrac{0.168570}{0.350872} = 0.480$.

Critical values for g_1 lie between 0.282 (for 200) and 0.301 (for 175) [Table 7].
The right-side critical value for g_2 lies between 0.62 and 0.66 [Table 7].
Hence the null hypothesis should not be rejected.

Test 21 Dixon's test for outliers

Object

To investigate the significance of the difference between a suspicious extreme value and other values in the sample.

Limitations

1. The sample size should be greater than 3.
2. The population which is being sampled is assumed normal.

Method

Consider a sample of size n, where the sample is arranged with the suspect value in front, its nearest neighbour next and then the following values arranged in ascending (or descending) order. The order is determined by whether the suspect value is the largest or the smallest. Denoting the ordered series by $x_1, x_2, \ldots, x_n$, the test statistic r where

$$\begin{aligned} r &= (x_2 - x_1)/(x_n - x_1) && \text{if } 3 < n \leqslant 7, \\ r &= (x_2 - x_1)/(x_{n-1} - x_1) && \text{if } 8 \leqslant n \leqslant 10, \\ r &= (x_3 - x_1)/(x_{n-1} - x_1) && \text{if } 11 \leqslant n \leqslant 13, \\ r &= (x_3 - x_1)/(x_{n-2} - x_1) && \text{if } 14 \leqslant n \leqslant 25. \end{aligned}$$

Critical values for r can be obtained from Table 8. The null hypothesis that the outlier belongs to the sample is rejected if the observed value of r exceeds the critical value.

Example

As part of a quality control programmed/implementation small samples are taken, at regular intervals, for a number of processes. On several of these processes there is the potential for inaccuracies occurring in the measurements that are taken due to the complexity of the measuring process and the inexperience of the process workers. One such sample of size 4 is tested for potential outliers and the following are produced: $x_1 = 326, x_2 = 177, x_3 = 176, x_4 = 157$.

Dixon's ratio yields $r = 0.882$.

The critical value at the 5 per cent level from Table 8 is 0.765, so the calculated value exceeds the critical value. We thus reject the null hypothesis that the outlier belongs to the sample. Thus we need to re-sample and measure again or only use three sample values in this case.

Numerical calculation

$x_1, = 326,\ x_2 = 177,\ x_3 = 176,\ x_4 = 157,\ n = 4$

Here $r = \dfrac{x_2 - x_1}{x_n - x_1} = \dfrac{177 - 326}{157 - 326} = 0.882$

The critical value at $\alpha = 0.05$ is 0.765 [Table 8].
The calculated value exceeds the critical value.
Hence reject the null hypothesis that the value x_1 comes from the same population.

Test 22 *F*-test for *K* population means (analysis of variance)

Object

To test the null hypothesis that K samples are from K populations with the same mean.

Limitations

It is assumed that the populations are normally distributed and have equal variances. It is also assumed that the samples are independent of each other.

Method

Let the jth sample contain n_j elements ($j = 1, \ldots, K$). Then the total number of elements is

$$N = \sum_{j=1}^{K} n_j$$

The ith element of the jth sample can be denoted by x_{ij} ($i = 1, \ldots, n_j$), and the mean of the jth sample becomes

$$x_{.j} = \sum_{j=1}^{n} x_{ij}/n_j$$

The variance of the observations with respect to their own sample means becomes

$$s_1^2 = \frac{\sum_j \sum_i (x_{ij} - x_{.j})^2}{N - K}$$

or equivalently, denoting the total sum of squares of all the observations as s_{T}^2,

$$(s_{\mathrm{T}}^2 - s_2^2)/(N - K)$$

with $N - K$ degrees of freedom. Similarly, the variance of the sample means with respect to the grand mean becomes

$$s_2^2 = \frac{\sum_j n_j (x_{.j} - x_{..})^2}{K - 1}$$

where

$$x_{..} = \frac{1}{K} \sum_i \sum_j x_{ij}$$

and s_2^2 has $K - 1$ degrees of freedom.

The test statistic is $F = s_2^2/s_1^2$, which follows the F-distribution with $(K-1, N-K)$ degrees of freedom. A one-tailed test is carried out as it is necessary to ascertain whether s_2^2 is larger than s_1^2.

Example

A petroleum company tests three additives on its premium unleaded petrol to assess their effect on petrol consumption. The company uses a basic car of a particular make and model with cars randomly allocated to treatments (additives). An analysis of variance compares the effect of the additives on petrol consumption. Since the calculated F statistic at 37 is greater than the tabulated value of 4.26 the variance between additives is greater than the variance within additives. The additives have an effect on petrol consumption.

Numerical calculation

$$K = 3, N = 12, n_1 = 3, n_2 = 5, n_3 = 4, \alpha = 0.05$$

$$\sum_{i=1}^{n_1} x_{i1} = 53.5, \sum_{i=1}^{n_2} x_{i2} = 102.5, \sum_{i=1}^{n_3} x_{i3} = 64.4$$

$$T = 53.5 + 102.5 + 64.4 = 220.4$$

$$x_1 = 17.83, x_2 = 20.50, x_3 = 16.10, x_{..} = T/N = 18.37$$

$$T^2/N = 4048.01$$

$$\begin{aligned} s_{\mathrm{T}}^2 &= \left[\left(\sum_{i=1}^{n_1} x_{i1}^2 + \sum_{i=1}^{n_2} x_{i2}^2 + \sum_{i=1}^{n_3} x_{i3}^2\right) - \frac{T^2}{N}\right] \\ &= [(954.43 + 2105.13 + 1037.98) - 4048.01] \\ &= 4097.54 - 4048.01 \\ &= 49.53 \end{aligned}$$

$$s_2^2 = 44.17$$

$$\begin{aligned} F_{2,9} &= \frac{s_2^2/(K-1)}{s_1^2/(N-K)} = \frac{s_2^2/(K-1)}{(s_{\mathrm{T}}^2 - s_2^2)/(N-K)} \\ &= \frac{44.17/2}{(49.53 - 44.17)/9} \simeq 37 \end{aligned}$$

Critical value $F_{2,9;\,0.05} = 4.26$ [Table 3].
The calculated value is greater than the critical value.
The variance between the samples is significantly larger than the variance within the samples.

Test 23 The *Z*-test for correlated proportions

Object

To investigate the significance of the difference between two correlated proportions in opinion surveys. It can also be used for more general applications.

Limitations

1. The same people are questioned both times on a yes–no basis.
2. The sample size must be quite large.

Method

N people respond to a yes–no question both before and after a certain stimulus. The following two-way table can then be built up:

		First poll		
		Yes	No	
Second poll	Yes	a	b	
	No	c	d	
				N

To decide whether the stimulus has produced a significant change in the proportion answering 'yes', we calculate the test statistic

$$Z = \frac{b - c}{N\sigma}$$

where

$$\sigma = \sqrt{\frac{(b + c) - (b - c)^2/N}{N(N - 1)}}.$$

Example

Sampled panels of potential buyers of a financial product are asked if they might buy the product. They are then shown a product advertisement of 30 seconds duration and asked again if they would buy the product. Has the advertising stimulus produced a significant change in the proportion of the panel responding 'yes'?

We have

		First poll	
		Yes	No
Second poll	Yes	30	15
	No	9	51

which yields the test statistic $Z = 1.23$. The 5 per cent critical value from the normal distribution is 1.96. Since 1.23 is less than 1.96 we do not reject the null hypothesis of no difference. The advertisement does not increase the proportion saying 'yes'. Notice that we have used a one-tailed test, here, because we are only interested in an increase, i.e. a positive effect of advertising.

Numerical calculation

$a = 30, b = 15, c = 9, d = 51, N = 105$

The null hypothesis is that there is no apparent change due to the stimulus. The difference in proportion is

$$\frac{b-c}{N} = \frac{15}{105} - \frac{9}{105} = \frac{6}{105} = 0.0571$$

$$\sigma = \sqrt{\frac{(15+9) - (15-9)^2/105}{105 \times 104}} = 0.0465$$

$$Z = \frac{0.0571}{0.0465} = 1.23$$

The critical value at $\alpha = 0.05$ is 1.96 [Table 1].
The calculated value is less than the critical value.
Do not reject the null hypothesis.

Test 24 χ^2-test for an assumed population variance

Object

To investigate the significance of the difference between a population variance σ^2 and an assumed value σ_0^2.

Limitations

It is assumed that the sample is taken from a normal population.

Method

The sample variance

$$s^2 = \frac{\sum_{i=1}^{n}(x_i - \bar{x})^2}{n-1}$$

is calculated. The test statistic is then

$$\chi^2 = \frac{s^2}{\sigma_0^2}(n-1)$$

which follows a χ^2-distribution with $n-1$ degrees of freedom.

Example

An engineering process has specified variance for a machined component of 9 square cm. A sample of 25 components is selected at random from the production and the mean value for a critical dimension on the component is measured at 71 cm with sample variance of 12 square cm. Is there a difference between variances? A calculated chi-squared value of 32 is less than the tabulated value of 36.4 suggesting no difference between variances.

Numerical calculation

$n = 25, \bar{x} = 71, s^2 = 12, \sigma_0^2 = 9$

$H_0\colon \sigma^2 = \sigma_0^2, H_1\colon \sigma^2 \neq \sigma_0^2$

$\chi^2 = 24 \times \frac{12}{9} = 32$

Critical value $\chi^2_{24;\,0.05} = 36.4$ [Table 5].

Do not reject the null hypothesis. The difference between the variances is not significant.

Test 25 *F*-test for two counts (Poisson distribution)

Object

To investigate the significance of the difference between two counted results (based on a Poisson distribution).

Limitations

It is assumed that the counts satisfy a Poisson distribution and that the two samples were obtained under similar conditions.

Method

Let μ_1 and μ_2 denote the means of the two populations and N_1 and N_2 the two counts. To test the hypothesis $\mu_1 = \mu_2$ we calculate the test statistic

$$F = \frac{N_1}{N_2 + 1}$$

which follows the F-distribution with $(2(N_2 + 1), 2N_1)$ degrees of freedom. When the counts are obtained over different periods of time t_1 and t_2, it is necessary to compare the counting rates N_1/t_1 and N_2/t_2. Hence the appropriate test statistic is

$$F = \frac{\frac{1}{t_1}(N_1 + 0.5)}{\frac{1}{t_2}(N_1 + 0.5)}$$

which follows the F-distribution with $(2N_1 + 1, 2N_2 + 1)$ degrees of freedom.

Example

Two automated kiln processes (producing baked plant pots) are compared over their standard cycle times, i.e. 4 hours. Kiln 1 produced 13 triggered process corrections and kiln 2 produced 3 corrections. What can we say about the two kiln mean correction rates, are they the same? The calculated F statistic is 3.25 and the critical value from Table 3 is 2.32. Since the calculated value exceeds the critical value we conclude that there is a statistical difference between the two counts. Kiln 1 has a higher error rate than kiln 2.

Numerical calculation

$N_1 = 13, N_2 = 3, t_1 = t_2$

$f_1 = 2(N_2 + 1) = 2(3 + 1) = 8, f_2 = 2N_1 = 2 \times 13 = 26$

$$F = \frac{N_1}{N_2 + 1} = \frac{13}{3 + 1} = 3.25$$

Critical value $F_{8,26;\,0.05} = 2.32$ [Table 3].
The calculated value exceeds the table value.
Hence reject the null hypothesis.

Test 26 *F*-test for the overall mean of *K* subpopulations (analysis of variance)

Object

To investigate the significance of the difference between the overall mean of K subpopulations and an assumed value μ_0 for the population mean. Two different null hypotheses are tested; the first being that the K subpopulations have the same mean ($\mu_1 = \mu_2 = \cdots = \mu_K$) and the second that the overall mean is equal to the assumed value ($\mu = \mu_0$).

Limitations

The K samples from the subpopulations are independent of each other. The subpopulations should also be normally distributed and have the same variance.

Methods

Method A

To test $H_0 : \mu_1 = \mu_2 = \cdots = \mu_K$, we calculate the test statistic

$$F = \frac{s_1^2/(K-1)}{s_2^2/(N-K)}$$

where N is the total number of observations in the K samples, n_j is the number of observations in the jth sample,

$$\left.\begin{aligned} s_1^2 &= \sum_j n_j (x_{.j} - x_{..})^2 \\ s_2^2 &= \sum_i \sum_j (x_{ij} - x_{.j})^2 \end{aligned}\right\} \quad i = 1, \ldots, n_j, \quad j = 1, \ldots, K,$$

and x_{ij} is the ith observation in the jth sample

$$x_{.j} = \frac{1}{n_j} \sum_i x_{ij}$$

$$x_{..} = \frac{1}{N} \sum_i \sum_j x_{ij}$$

The value of F should follow the F-distribution with $(K-1, N-K)$ degrees of freedom.

Method B

To test H_0: $\mu = \mu_0$, we calculate the test statistic

$$F = \frac{N(x_{..} - \mu_0)^2}{s_1^2/(K-1)}$$

which should follow the F-distribution with $(1, K-1)$ degrees of freedom.

Example

A nutritional researcher wishes to test the palatability of six different formulations of vitamin/mineral supplement which are added to children's food. They differ only in their taste. Are they equally palatable? Do they, overall, produce a given average consumption of food? In a trial, six groups each of five children are given the different formulations. The first calculated F value of 4.60 tests for equality of palatability. Since this exceeds the tabulated value of 2.62 the null hypothesis of no difference is rejected. The formulations do affect the palatability of the food eaten since different quantities are eaten. The second F value of 2.01, since it is less than the tabulated value of 6.61, suggests that the formulations, if used together over a period of time, will not affect consumption.

Numerical calculation

$n_1 = n_2 = n_3 = n_4 = n_5 = n_6 = 5, K = 6, N = 30, \mu_0 = 1500$

$x_{.1} = 1505, x_{.2} = 1528, x_{.3} = 1564, x_{.4} = 1498, x_{.5} = 1600, x_{.6} = 1470$

$\bar{x}_{..} = 9165/6 = 1527.5$

$s_1^2/5 = 11\,272, s_2^2/24 = 2451, s_T^2 = 3972$

$N(x_{..} - \mu_0)^2 = 22\,687.5$

(a) $F = 11\,272/2451 = 4.60$.
Critical value $F_{5,24;0.05} = 2.62$ [Table 3].
Reject the null hypothesis.

(b) $F = 22\,687.5/11\,272 = 2.01$.
Critical value $F_{1,5;0.05} = 6.61$ [Table 3].
Do not reject the null hypothesis.

Test 27 *F*-test for multiple comparison of contrasts between *K* population means

Object

This test is an extension of the preceding one, to investigate which particular set of mean values or linear combination of mean values shows differences with the other mean values.

Limitations

As for the preceding test, with the addition that the comparisons to be examined should be decided on at or before the start of the analysis.

Method

With the notation as before, we must define a contrast as a linear function of the means

$$\lambda = \sum_{j=1}^{K} a_j \mu_j$$

under the condition that $\sum_{j=1}^{K} a_j = 0$.

The test statistic becomes

$$F = \frac{1}{s^2} \frac{\left(\sum_{j=1}^{K} a_j x_{\cdot j} \right)^2}{\sum_{j=1}^{K} a_j^2 / n_j}$$

(see Test 26) which should follow the F-distribution with $(1, N-K)$ degrees of freedom. Here,

$$s^2 = \frac{\sum_{j=1}^{K} \sum_{i=1}^{n_j} (x_{ij})^2 - \sum_{j=1}^{K} n_j \bar{x}_j^2}{N-K}.$$

For simple differences of the type $\bar{x}_{\cdot i} - \bar{x}_{\cdot j}$ the test statistic becomes

$$F = \frac{(\bar{x}_{\cdot i} - \bar{x}_{\cdot j}) \Big/ \left(\frac{1}{n_i} + \frac{1}{n_j} \right)}{s^2}$$

Example

Three different filters are used on an artificial lighting system for plant production. An agricultural researcher wishes to test whether any filter is better than the others in terms of the yield of a crop. He designs and conducts his experiment and performs the F test. He compares each plant yield with the others.

For comparing filter 1 with filter 2 his calculated F value is 0.646; for comparing filter 1 with filter 3 his F value is 36.78 and for comparing filter 2 with filter 3 his F value is 39.90. So it appears that filter 1 and filter 2 are similar in relation to plant growth but there is a difference between filter 1 and filter 3 and filter 2 and filter 3.

Numerical calculation

$n_1 = 6, n_2 = 4, n_3 = 2, N = 12, K = 3, \nu_1 = 1, \nu_2 = 9$

$\bar{x}_{.1} = 2.070, \bar{x}_{.2} = 2.015, \bar{x}_{.3} = 2.595, \bar{x} = 2.139$

$$\sum_i \sum_j x_{ij}^2 = 55.5195, \qquad \sum n_j \bar{x}_j^2 = 55.41835$$

$\lambda_1 = \mu_1 - \mu_2, \lambda_2 = \mu_1 - \mu_3, \lambda_3 = \mu_2 - \mu_3$ (contrasts)

$\bar{x}_{.1} - \bar{x}_{.2} = 0.055$

$\bar{x}_{.1} - \bar{x}_{.3} = -0.525$

$\bar{x}_{.2} - \bar{x}_{.3} = -0.580$

$$\frac{(x_{.1} - x_{.2})^2}{\left(\frac{1}{n_1} + \frac{1}{n_2}\right)} = \frac{(0.055)^2}{\left(\frac{1}{6} + \frac{1}{4}\right)} = 0.00726$$

$$\frac{(x_{.1} - x_{.3})^2}{\left(\frac{1}{n_1} + \frac{1}{n_3}\right)} = \frac{(-0.525)^2}{\left(\frac{1}{6} + \frac{1}{2}\right)} = 0.4134$$

$$\frac{(x_{.2} - x_{.3})^2}{\left(\frac{1}{n_2} + \frac{1}{n_3}\right)} = \frac{(-0.580)^2}{\left(\frac{1}{4} + \frac{1}{2}\right)} = 0.4485$$

$$s^2 = \frac{55.5195 - 55.41835}{9} = \frac{0.10115}{9} = 0.01124$$

$$F_1 = \frac{0.00726}{0.01124} = 0.646, F_2 = \frac{0.4134}{0.01124} = 36.78, F_3 = \frac{0.4485}{0.01124} = 39.90$$

Critical value $F_{1,9;0.05} = 5.12$ [Table 3]. Both F_2 and F_3 are larger than 5.12. There is no significant difference between the means for group 1 and group 2, but there is a significant difference between group 3 and groups 1 and 2.

Test 28 Tukey test for multiple comparison of *K* population means (unequal sample sizes)

Object

To investigate the significance of all possible differences between K population means.

Limitations

The K populations are normally distributed with equal variances.

Method

Consider samples of size $n_1, n_2, \ldots, n_K$ from the K populations. From Table 9 the critical values of q can be found using degrees of freedom

$$\nu = \left(\sum_{j=1}^{K} n_j \right) - K.$$

The total variance of the samples is now calculated from

$$s^2 = \frac{\sum_{j=1}^{K} (n_j - 1) \cdot s_j^2}{N - K}$$

where s_j^2 is the variance of the jth sample and N is the total sample size. Finally, a limit W is calculated

$$W = \frac{qs}{n^{\frac{1}{2}}}$$

where q $(= w/s)$ is the Studentized range and

$$n = \frac{K}{\left(\frac{1}{n_1} + \frac{1}{n_2} + \cdots + \frac{1}{n_K} \right)}.$$

If this limit W is exceeded by the absolute difference between any two sample means, then the corresponding population means differ significantly.

Example

Five different grades of grit used for agricultural purposes are produced. A filling machine fills small sacks with a nominal 500 gm weight, although more is usually dispensed. An agricultural merchant is concerned that the weight does not differ between grades. He uses Tukey's test to compare all five grades and produces a critical limit of W at 55.3. Since the largest difference grades is 35.8 and is less than 55.17 he concludes that the grades do not differ with respect to weight.

Numerical calculation

$n_1 = n_2 = n_3 = n_4 = n_5 = 5, K = 5, N = 25$

$s_1^2 = 406.0, s_2^2 = 574.8, s_3^2 = 636.8, s_4^2 = 159.3, s_5^2 = 943.2$

$\bar{x}_1 = 534.0, \bar{x}_2 = 536.4, \bar{x}_3 = 562.6, \bar{x}_4 = 549.4, \bar{x}_5 = 526.8$

$$s^2 = \frac{2720.1}{5} = 544.02, s = 23.32, \nu = 25 - 5 = 20$$

Critical value for q for $K = 5$, and $\nu = 20$ at $\alpha = 0.05$ is 5.29 [Table 9].

$$W = \frac{5.29 \times 23.32}{\sqrt{5}} = 55.17$$

The largest difference between the sample means is $562.6 - 526.8 = 35.8$ which is less than 55.17. Hence the population means do not differ significantly.

Test 29 The Link–Wallace test for multiple comparison of *K* population means (equal sample sizes)

Object

To investigate the significance of all possible differences between K population means.

Limitations

1. The K populations are normally distributed with equal variances.
2. The K samples each contain n observations.

Method

The test statistic is

$$K_L = \frac{nw(\bar{x})}{\sum_{i=1}^{k} w_i(x)}$$

where $w_i(x)$ is the range of the x values for the ith sample
$w(\bar{x})$ is the range of the sample means
n is the sample size.

The null hypothesis $\mu_1 = \mu_2 = \cdots = \mu_K$ is rejected if the observed value of K_L is larger than the critical value obtained from Table 10.

Example

Three advertising theme tunes are compared using three panels to assess their pleasure, using a set of scales. The test statistic D is computed as 2.51, and then the three differences between the ranges of means are also calculated. Tunes 3 and 2 differ as do tunes 3 and 1, but tunes 1 and 2 do not.

Numerical calculation

$n = 8, w_1(x) = 7, w_2(x) = 6, w_3(x) = 4, K = 3$

$w_1(\bar{x}) = 4.750, w_2(\bar{x}) = 4.625, w_3(\bar{x}) = 7.750$

$$K_L = \frac{nw(\bar{x})}{\sum_{i=1}^{k} w_i(x)} = \frac{8(7.750 - 4.625)}{7 + 6 + 4} = 1.47$$

Critical value $K_{8,3;0.05} = 1.18$ [Table 10].
Reject the null hypothesis of equal means.

Using $K_{8,3;0.05} = 1.18$, the critical value for the sample mean differences is

$$D = \frac{1.18 \sum w_i(x)}{n} = \frac{1.18 \times 17}{8} = 2.51$$

Since $w_1(\bar{x}) - w_2(\bar{x}) = 0.125$ (less than D)
$w_3(\bar{w}) - w_2(\bar{x}) = 3.125$ (greater than D)
$w_3(\bar{x}) - w_1(\bar{x}) = 3.00$ (greater than D)

reject the null hypothesis $\mu_1 = \mu_3$ and $\mu_2 = \mu_3$.

Test 30 Dunnett's test for comparing *K* treatments with a control

Object

To investigate the significance of the differences, when several treatments are compared with a control.

Limitations

1. The $K + 1$ samples, consisting of K treatments and one control, all have the same size n.
2. The samples are drawn independently from normally distributed populations with equal variances.

Method

The variance within the $K + 1$ groups is calculated from

$$S_W^2 = \frac{S_0^2 + S_1^2 + \cdots + S_K^2}{(K-1)(n-1)}$$

where S_0^2 is the sum of squares of deviations from the group mean for the control group and S_j^2 is a similar expression for the jth treatment group. The standard deviation of the differences between treatment means and control means is then

$$S(\bar{d}) = \sqrt{2S_W^2/n}$$

The quotients

$$D_j = \frac{\bar{x}_j - \bar{x}_0}{S(\bar{d})} \qquad (j = 1, 2, \ldots, K)$$

are found and compared with the critical values of $|D_j|$ found from Table 11. If an observed value is larger than the tabulated value, one may conclude that the corresponding difference in means between treatment j and the control is significant.

Example

Four new topical treatments for athlete's foot are compared with a control, which is the current accepted treatment. Patients are randomly allocated to each treatment and the number of days to clear up of the condition is the treatment outcome. Do the new treatments differ from the control? The critical value, D, from Table 11 is 2.23 and all standardized differences are compared. Treatment 1 shows a difference from control which is significant. This treatment results in a longer time to clear up.

Numerical calculation

$K = 4, n = 10,\ \bar{x}_0 = 14.5,\ \bar{x}_1 = 25.0,\ \bar{x}_2 = 15.7,\ \bar{x}_3 = 18.1,\ \bar{x}_4 = 21.9$

$S_0^2 = 261.0, S_1^2 = 586.0, S_2^2 = 292.6, S_3^2 = 320.4, S_4^2 = 556.4$

$$S_W^2 = \frac{261 + 586 + 292.6 + 320.4 + 556.4}{(4-1)(10-1)} = 74.681$$

$$S(\bar{d}) = \sqrt{2S_W^2/n} = \left(\frac{2 \times 74.681}{10}\right)^{\frac{1}{2}} = 3.865$$

Critical value $D_{4,45;0.05} = 2.23$ [Table 11].

$D_1 = 2.72, D_2 = 0.31, D_3 = 0.93, D_4 = 1.91$

The value of D_1 is larger than the critical value. Hence D_1 is significantly different from the control value.

Test 31 Bartlett's test for equality of K variances

Object

To investigate the significance of the differences between the variances of K normally distributed populations.

Limitations

It is assumed that all the populations follow a normal distribution.

Method

Samples are drawn from each of the populations. Let s_j^2 denote the variance of a sample of n_j items from the jth population ($j = 1, \ldots, K$). The overall variance is defined by

$$s^2 = \frac{\sum_{j=1}^{K}(n_j - 1) \cdot s_j^2}{\sum_{j=1}^{K}(n_j - 1)}.$$

The test statistic is

$$B = \frac{2.30259}{C}\left\{\sum(n_j - 1)\log s^2 - \sum(n_j - 1)\log s_j^2\right\}$$

where

$$C = 1 + \frac{1}{3(K+1)}\left\{\sum\frac{1}{(n_j - 1)} - \frac{1}{\sum(n_j - 1)}\right\}$$

and $\log_e 10 = 2.30259$.

Case A ($n_j > 6$)

B will approximate to a χ^2-distribution with $K - 1$ degrees of freedom. The null hypothesis of equal variances is rejected if B is larger than the critical value.

Case B ($n_j \leqslant 6$)

The test statistic becomes $BC = M$ and this should be referred to Table 12. When the value of M exceeds the tabulated value, the null hypothesis can be rejected.

Example

A bank of four machining heads is compared in relation to the variability of the end machined components. A quality engineer has collected a randomized sequence of components and measured the relevant component dimensions. In his first test he has large samples and computes the test statistic B, which is 7.31. This is less than the critical value of 7.81 from Table 5. He so concludes that the variabilities for the four machine heads are the same.

In a subsequent test of equality of variances the engineer takes smaller samples which necessitate his use of tables for comparison. In this case his sample values produce an M value which is less than the tabulated value of 9.21 from Table 12. So again he concludes that the variances are the same.

Numerical calculation

Example A

$n_1 = 31, n_2 = 15, n_3 = 20, n_4 = 42, K = 4$

$s_1^2 = 5.47, s_2^2 = 4.64, s_3^2 = 11.47, s_4^2 = 11.29$

$$s^2 = \frac{910}{104} = 8.75, \log s^2 = 0.94201, C = 1.01$$

$$\sum (n_j - 1) \log s^2 = 97.9690, \sum (n_j - 1) \log s_j^2 = 94.7630$$

$$B = \frac{1}{1.01}\,[2.30259(97.9690 - 94.7630)] = \frac{7.38}{1.01} = 7.31$$

Critical value $\chi^2_{3;0.05} = 7.81$ [Table 5].
Hence the null hypothesis is not rejected.

Example B

$n_1 = 3, n_2 = 3, n_3 = 3, n_4 = 4$

$s_1^2 = 6.33, s_2^2 = 1.33, s_3^2 = 4.33, s_4^2 = 4.33$

$$\text{Pooled variance } s^2 = \frac{(12.66 + 2.66 + 8.66 + 12.99)}{2 + 2 + 2 + 3} = 4.11$$

Further

$$\begin{aligned} M &= 2.30259\{9 \log 4.11 - 2 \log 6.33 - 2 \log 1.33 - 2 \log 4.33 - 3 \log 4.33\} \\ &= 2.30259\{9 \times 0.6138 - 2 \times 0.8014 - 2 \times 0.1239 - 2 \times 0.6365 \\ &\quad - 3 \times 0.6365\} = 1.131 \end{aligned}$$

$$C = \left\{\tfrac{1}{2} + \tfrac{1}{2} + \tfrac{1}{2} + \tfrac{1}{3} - \tfrac{1}{9}\right\} = 1.7222$$

The critical value of M for $\alpha = 0.05$, $K = 4$ is 9.21 [Table 12]; even for $C = 2.0$. Do not reject the null hypothesis.

Test 32 Hartley's test for equality of *K* variances

Object

To investigate the significance of the differences between the variances of K normally distributed populations.

Limitations

1. The populations should be normally distributed.
2. The sizes of the K samples should be (approximately) equal.

Method

Samples are drawn from each of the populations. The test statistic is $F_{\max} = s^2_{\max}/s^2_{\min}$ where $s^2_{\max}$ is the largest of the K sample variances and $s^2_{\min}$ is the smallest of the K sample variances.

Critical values of $F_{\max}$ can be obtained from Table 13. If the observed ratio exceeds this critical value, the null hypothesis of equal variances should be rejected.

Example

Four types of spring are tested for their response to a fixed weight since they are used to calibrate a safety shut-off device. It is important that the variability of responses is equal. Samples of responses to a weight on each spring are taken. The Hartley F statistic is calculated to be 2.59 and is compared with the critical tabulated value of 2.61 [Table 13]. Since the calculated statistic is less than the tabulated value the null hypothesis of equal variances is accepted.

Numerical calculation

$n_1 = n_2 = n_3 = n_4 = 30, K = 4$
$s_1^2 = 16.72, s_2^2 = 36.27, s_3^2 = 14.0, s_4^2 = 15.91$

$$F = \frac{36.27}{14.0} = 2.59$$

The critical value of $F_{\max}$, at a 5 per cent level of significance, for $n = 30$, $K = 4$ is 2.61 [Table 13].
Hence do not reject the null hypothesis.

Test 33 The w/s-test for normality of a population

Object

To investigate the significance of the difference between a frequency distribution based on a given sample and a normal frequency distribution.

Limitations

This test is applicable if the sample is taken from a population with continuous distribution.

Method

This is a much simpler test than Fisher's cumulant test (Test 20). The sample standard deviation (s) and the range (w) are first determined. Then the Studentized range $q = w/s$ is found.

The test statistic is q and critical values are available for q from Table 14. If the observed value of q lies outside the two critical values, the sample distribution cannot be considered as a normal distribution.

Example

For this test of normality we produce the ratio of sample range divided by sample standard deviation and compare with critical values from Table 14.

We have two samples for consideration. They are taken from two fluid injection processes. The two test statistics, q_1 and q_2, are both within their critical values. Hence we accept the null hypothesis that both samples could have been taken from normal distributions. Such tests are particularly relevant to quality control situations.

Numerical calculation

$n_1 = 4,\ n_2 = 9,\ \bar{x}_1 = 3166,\ \bar{x}_2 = 2240.4,\ \alpha = 0.025$

$s_1^2 = 6328.67,\ s_2^2 = 221\,661.3,\ s_1 = 79.6,\ s_2 = 471$

$w_1 = 171,\ w_2 = 1333$

$$q_1 = \frac{w_1}{s_1} = 2.15,\ q_2 = \frac{w_2}{s_2} = 2.83$$

Critical values for this test are:
for $n_1 = 4$, 1.93 and 2.44 [Table 14];
for $n_2 = 9$, 2.51 and 3.63 [Table 14].
Hence the null hypothesis cannot be rejected.

Test 34 Cochran's test for variance outliers

Object

To investigate the significance of the difference between one rather large variance and $K - 1$ other variances.

Limitations

1. It is assumed that the K samples are taken from normally distributed populations.
2. Each sample is of equal size.

Method

The test statistic is

$$C = \frac{\text{largest of the } s_i^2}{\text{sum of all } s_i^2}$$

where s_i^2 denotes the variance of the ith sample. Critical values of C are available from Table 15. The null hypothesis that the large variance does not differ significantly from the others is rejected if the observed value of C exceeds the critical value.

Example

In a test for the equality of k means (analysis of variance) it is assumed that the k populations have equal variances. In this situation a quality control inspector suspects that errors in data recording have led to one variance being larger than expected. She performs this test to see if her suspicions are well founded and, therefore, if she needs to repeat sampling for this population (a machine process line). Her test statistic, $C = 0.302$ and the 5 per cent critical value from Table 15 is 0.4241. Since the test statistic is less than the critical value she has no need to suspect data collection error since the largest variance is not statistically different from the others.

Numerical calculation

$s_1^2 = 26,\ s_2^2 = 51,\ s_3^2 = 40,\ s_4^2 = 24,\ s_5^2 = 28$

$n_1 = n_2 = n_3 = n_4 = n_5 = 10,\ K = 5, \nu = n - 1 = 9$

$$C = \frac{51}{26 + 51 + 40 + 24 + 28} = 0.302$$

Critical value $C_{9;0.05} = 0.4241$ [Table 15].
The calculated value is less than the critical value.
Do not reject the null hypothesis.

Test 35 The Kolmogorov–Smirnov test for goodness of fit

Object

To investigate the significance of the difference between an observed distribution and a specified population distribution.

Limitations

This test is applicable when the population distribution function is continuous.

Method

From the sample, the cumulative distribution $S_n(x)$ is determined and plotted as a step function. The cumulative distribution $F(x)$ of the assumed population is also plotted on the same diagram.

The maximum difference between these two distributions

$$D = |F - S_n|$$

provides the test statistic and this is compared with the value $D(\alpha)$ obtained from Table 16.

If $D > D_\alpha$ the null hypothesis that the sample came from the assumed population is rejected.

Example

As part of the calibration of a traffic flow model, a traffic engineer has collected a large amount of data. In one part of his model he wishes to test an assumption that traffic arrival at a particular road intersection follows a Poisson model, with mean 7.6 arrivals per unit time interval. Can he reasonably assume that this assumption is true?

His test statistic, maximum D is 0.332 and the 5 per cent critical value from Table 16 is 0.028. So he cannot assume such an arrival distribution and must seek another to use in his traffic model. Without a good distributional fit his traffic model would not produce robust predictions of flow.

Numerical calculation

To test the hypothesis that the data constitute a random sample from a Poisson population with mean 7.6.

$$F(x) = \frac{e^{-\lambda}\lambda^x}{x!},\ \lambda = 7.6,\ n = 3366$$

$$S_n(x_i) = \frac{\mathrm{cu}(x_i)}{3366},\ F(x_i) = \frac{e^{-7.6}7.6^6}{6!} = 0.3646 \text{ etc.}$$

No.	1	2	3	4	5	6	7	8	9	10	11	12	13	14
x_i	5	14	24	57	111	197	278	378	418	461	433	413	358	219
$\mathrm{cu}(x_i)$	5	19	43	100	211	408	686	1064	1482	1943	2376	2789	3147	3366
$S_n(x_i)$	0.001	0.005	0.012	0.029	0.062	0.121	0.204	0.316	0.440	0.577	0.705	0.828	0.935	1.0
$F(x_i)$	0.004	0.009	0.055	0.125	0.231	0.365	0.510	0.648	0.765	0.854	0.915	0.954	0.976	0.989
D	0.003	0.014	0.043	0.096	0.169	0.244	0.306	0.332	0.325	0.277	0.210	0.126	0.041	0.011

$\max D = 0.332$, $D_{14;0.01} = \dfrac{1.63}{\sqrt{3366}} = \dfrac{1.63}{58.01} = 0.028$ where $D > D_\alpha$ [Table 16]. The hypothesis may be rejected.

Test 36 The Kolmogorov–Smirnov test for comparing two populations

Object

To investigate the significance of the difference between two population distributions, based on two sample distributions.

Limitations

The best results are obtained when the samples are sufficiently large – say, 15 or over.

Method

Given samples of size n_1 and n_2 from the two populations, the cumulative distribution functions $S_{n_1}(x)$ and $S_{n_2}(y)$ can be determined and plotted. Hence the maximum value of the difference between the plots can be found and compared with a critical value obtained from Table 16. If the observed value exceeds the critical value the null hypothesis that the two population distributions are identical is rejected.

Example

A quality control engineer uses an empirical distribution as a calibration for a particular machining process. He finds that he has better results using this than any other theoretical model. He compares his sample via the Kolmogorov–Smirnov test statistic $d = 0.053$. Since this is less than the 5 per cent critical value of Table 16 he can assume that both samples came from the same population.

Numerical calculation

$n_1 - n_2 = n = 10$

Sample x	0.6	1.2	1.6	1.7	1.7	2.1	2.8	2.9	3.0	3.2
cu(x)	0.6	1.8	3.4	5.1	6.8	8.9	11.7	14.6	17.6	20.8
Sample y	2.1	2.3	3.0	3.1	3.2	3.2	3.5	3.8	4.6	7.2
cu(y)	2.1	4.4	7.4	10.5	13.7	16.9	20.4	24.2	28.8	36.0
$S_{n_1}(x)$	0.029	0.086	0.163	0.245	0.327	0.428	0.562	0.702	0.846	1.0
$S_{n_2}(y)$	0.058	0.122	0.205	0.291	0.380	0.469	0.566	0.672	0.800	1.00
Difference D	0.029	0.036	0.042	0.046	0.053	0.041	0.004	0.03	0.046	0

max $D = 0.053$
Critical value $D_{20;0.01} = 0.356$ [Table 16].
Do not reject the hypothesis. Both samples come from the same population.

Test 37 The χ^2-test for goodness of fit

Object

To investigate the significance of the differences between observed data arranged in K classes, and the theoretically expected frequencies in the K classes.

Limitations

1. The observed and theoretical distributions should contain the same number of elements.
2. The division into classes must be the same for both distributions.
3. The expected frequency in each class should be at least 5.
4. The observed frequencies are assumed to be obtained by random sampling.

Method

The test statistic is

$$\chi^2 = \sum_{i=1}^{K} \frac{(O_i - E_i)^2}{E_i}$$

where O_i and E_i represent the observed and theoretical frequencies respectively for each of the K classes. This statistic is compared with a value obtained from χ^2 tables with ν degrees of freedom. In general, $\nu = K - 1$. However, if the theoretical distribution contains m parameters to be estimated from the observed data, then ν becomes $K-1-m$. For example, to fit data to a normal distribution may require the estimation of the mean and variance from the observed data. In this case ν would become $K - 1 - 2$.

If χ^2 is greater than the critical value we reject the null hypothesis that the observed and theoretical distributions agree.

Example

The experiment of throwing a die can be regarded as a general application and numerous specific situations can be postulated. In this case we have six classes or outcomes, each of which is equally likely to occur. The outcomes could be time (10 minute intervals) of the hour for an event to occur, e.g. failure of a component, choice of supermarket checkout by customers, consumer preferences for one of six types of beer, etc. Since the calculated value is less than the critical value from the table it can be reasonably assumed that the die is not biased towards any side or number. That is, it is a fair die. The outcomes are equally likely.

Numerical calculation

A die is thrown 120 times. Denote the observed number of occurrences of i by O_i, $i = 1, \ldots, 6$. Can we consider the die to be fair at the 5 per cent level of significance?

$K = 6, \nu = 6 - 1$

$O_1 = 25, O_2 = 17, O_3 = 15, O_4 = 23, O_5 = 24, O_6 = 16$

$E_1 = 20,\ E_2 = 20,\ E_3 = 20,\ E_4 = 20,\ E_5 = 20,\ E_6 = 20$

$$\chi^2 = \frac{25}{20} + \frac{9}{20} + \frac{25}{20} + \frac{9}{20} + \frac{16}{20} + \frac{16}{20} = 5.0$$

Critical value $\chi^2_{5;0.05} = 11.1$ [Table 5].
The calculated value is less than the critical value.
Hence there are no indications that the die is not fair.

Test 38 The χ^2-test for compatibility of K counts

Object

To investigate the significance of the differences between K counts.

Limitations

The counts must be obtained under comparable conditions.

Method

Method (a) Times for counts are all equal

Let the ith count be denoted by N_i. Then the null hypothesis is that $N_i =$ constant, for $i = 1, \ldots, K$. The test statistic is

$$\chi^2 = \sum_{i=1}^{K} \frac{(N_i - \bar{N})^2}{\bar{N}}$$

where $\bar{N}$ is the mean of the K counts $\sum_{i=1}^{K} N_i/K$. This is compared with a value obtained from χ^2 tables with $K - 1$ degrees of freedom. If χ^2 exceeds this value the null hypothesis is rejected.

Method (b) Times for counts are not all equal

Let the time to obtain the ith count be t_i. The test statistic becomes

$$\chi^2 = \sum_{i=1}^{K} \frac{(N_i - t_i\bar{R})^2}{t_i\bar{R}}$$

where $\bar{R} = \sum N_i / \sum t_i$. This is compared with Table 5 as above.

Example

A lime producing rotary kiln is operated on a shift-based regime with four shift workers. A training system is to be adopted and it is desired to have some idea about how the workers operate in terms of out-of-control warning alerts. Do all the four shift workers operate the kiln in a similar way? The number of alerts over a full shift is recorded and the test statistic is calculated. Do the four workers operate the kiln in a similar way? The answer to this question has bearing on the sort of training that could be implemented for the workers.

The chi-squared test statistic is 13.6 and the 5 per cent critical value of the chi-squared distribution from Table 5 is 7.81. Since the calculated chi-squared value exceeds the 5 per cent critical value we reject the null hypothesis that the counts are effectively the same and conclude that the four counts are not consistent with each other. The four workers operate the kiln differently. Hence different training schemes may be appropriate.

Numerical calculation

$N_1 = 5, N_2 = 12, N_3 = 18, N_4 = 19, \bar{N} = 11, \nu = K - 1 = 4 - 1 = 3$
Using method (a), $\chi^2 = 13.6$.
The critical value $\chi^2_{3;0.05} = 7.81$ [Table 5].
Hence reject the null hypothesis. The four counts are not consistent with each other.

Test 39 Fisher's exact test for consistency in a 2 × 2 table

Object

To investigate the significance of the differences between observed frequencies for two dichotomous distributions.

Limitations

This test is applicable if the classification is dichotomous and the elements originate from two sources. It is usually applied when the number of elements is small or the expected frequencies are less than 5.

Method

A 2 × 2 contingency table is built up as follows:

	Class 1	Class 2	Total
Sample 1	a	b	$a+b$
Sample 2	c	d	$c+d$
Total	$a+c$	$b+d$	$n=a+b+c+d$

The test statistic is

$$\sum p = \frac{(a+b)!(c+d)!(a+c)!(b+d)!}{n!} \sum_i \frac{1}{a_i!b_i!c_i!d_i!}$$

where the summation is over all possible 2 × 2 schemes with a cell frequency equal to or smaller than the smallest experimental frequency (keeping the row and column totals fixed as above).

If $\sum p$ is less than the significance level chosen, we may reject the null hypothesis of independence between samples and classes, i.e. that the two samples have been drawn from one common population.

Example

A medical officer has data from two groups of potential airline pilot recruits. Two different reaction tests have been used in selection of the potential recruits. He uses a more sophisticated test and finds the results given for the two samples. Class 1 represents quick reactions and class 2 represents less speedy reactions. Is there a difference between the two selection tests?

Since some cell frequencies are less than 5 the medical officer uses Fisher's exact test, which produces a probability of 0.156. This is greater than 0.05 (our usual level) so the medical officer does not reject the null hypothesis of no difference between the selection tests.

Numerical calculation

class 1 = accepted, class 2 = rejected, significance level $\alpha = 0.05$
$a = 9$, $b = 2$, $c = 7$, $d = 6$, $a + b = 11$, $c + d = 13$, $a + c = 16$, $b + d = 8$
Two possible sets of data which deviate more from the null hypothesis are $a = 10$, $b = 1$, $c = 6$, $d = 7$ and $a = 11$, $b = 0$, $c = 5$, $d = 8$.

We add the three probabilities of the three schemes according to hyper-geometric distributions. This gives

$$\sum p = \frac{11!\,13!\,16!\,8!}{24!}\left\{\frac{1}{2!\,6!\,7!\,9!} + \frac{1}{1!\,6!\,7!\,10!} + \frac{1}{0!\,5!\,8!\,11!}\right\} = 0.156.$$

This is greater than 0.05. Do not reject the null hypothesis.

Test 40 The χ^2-test for consistency in a 2 × 2 table

Object

To investigate the significance of the differences between observed frequencies for two dichotomous distributions.

Limitations

It is necessary that the two sample sizes are large enough. This condition is assumed to be satisfied if the total frequency is $n > 20$ and if all the cell frequencies are greater than 3. When continuous distributions are applied to discrete values one has to apply Yates' correction for small sample sizes.

Method

When two samples are each divided into two classes the following 2×2 table can be built up:

	Class 1	Class 2	Total
Sample 1	a	b	$a+b$
Sample 2	c	d	$c+d$
Total	$a+c$	$b+d$	$n=a+b+c+d$

The test statistic is

$$\chi^2 = \frac{(n-1)(ad-bc)^2}{(a+b)(a+c)(b+d)(c+d)}.$$

This is compared with a value obtained from χ^2 tables with 1 degree of freedom. If χ^2 exceeds the critical value the null hypothesis of independence between samples and classes is rejected. In other words, the two samples were not drawn from one common population.

Example

In this case the medical officer (in Test 39) has a larger sample and can use the chi-squared test.

He obtains a chi-squared value of 4.79 which is greater than the tabulated value of 2.7 from Table 5. Hence he rejects the null hypothesis and now concludes that the two selection methods do produce when compared with the sophisticated reaction test.

Numerical calculation

$a = 15, b = 85, c = 4, d = 77$
$a + b = 100, c + d = 81, a + c = 19, b + d = 162$
$\alpha = 0.10, \nu = 1, \chi^2_{1;0.10} = 2.7, n = 181$ [Table 5]

$$\chi^2 = \frac{180(15 \times 77 - 4 \times 85)^2}{100 \times 81 \times 19 \times 162} = 4.79$$

Hence reject the null hypothesis, H_0.

Test 41 The χ^2-test for consistency in a $K \times 2$ table

Object

To investigate the significance of the differences between K observed frequency distributions with a dichotomous classification.

Limitations

It is necessary that the K sample sizes are large enough. This is usually assumed to be satisfied if the cell frequencies are equal to 5.

Method

When the observations in K samples are divided into two classes the following $K \times 2$ table can be built up:

	Class 1	Class 2	Total
Sample 1	x_1	$n_1 - x_1$	n_1
$\vdots$	$\vdots$	$\vdots$	$\vdots$
Sample i	x_i	$n_i - x_i$	n_i
$\vdots$	$\vdots$	$\vdots$	$\vdots$
Sample K	x_K	$n_K - x_K$	n_K
Total	$x = \sum_{i=1}^{K} x_i$	$n - x$	$n = \sum_{i=1}^{K} n_i$

The test statistic is

$$\chi^2 = \frac{n^2}{x(n-x)} \left\{ \left(\sum_{i=1}^{K} \frac{x_i^2}{n_i} \right) - \left(\frac{x^2}{n} \right) \right\}.$$

This is compared with a value obtained from χ^2 tables with $K - 1$ degrees of freedom. The null hypothesis of independence between samples and classes is rejected if χ^2 exceeds the critical value.

Example

Our medical officer (as in Test 39) now has four different colour-blindness selection tests and wishes to see if they produce differences when compared with the recruitment standards. Her data produce a chi-squared value of 5.495 compared with the tabulated value of 5.99. She does not rejects the null hypothesis and concludes that the colour blindness tests do not differ in their outcome.

Numerical calculation

$x_{11} = 14, x_{12} = 22, x_{21} = 18, x_{22} = 16, x_{31} = 8, x_{32} = 2$
(Here $x_{i_1} = x_1$ and $x_{i_2} = n_1 - x_1$.)
$n_1 = 36, n_2 = 34, n_3 = 10, n = \sum n_i = 80$
$\alpha = 0.05, \nu = 2, \chi^2_{2;0.05} = 5.99, n = 80, x = 40$ [Table 5]

$$\chi^2 = \frac{80^2}{40 \times 40}\left[\frac{14^2}{36} + \frac{18^2}{34} + \frac{8^2}{10}\right] - \frac{40^2}{80} = 5.495$$

Hence do not reject the null hypothesis.

Test 42 The Cochran test for consistency in an $n \times K$ table of dichotomous data

Object

To investigate the significance of the differences between K treatments on the same n elements with a binomial distribution.

Limitations

1. It is assumed that there are K series of observations on the same n elements.
2. The observations are dichotomous and the observations in the two classes are represented by 0 or 1.
3. The number of elements must be sufficiently large – say, greater than 10.

Method

From the $n \times K$ table, let R_i denote the row totals ($i = 1, \ldots, n$) and C_j denote the column totals ($j = 1, \ldots, K$). Let S denote the total score, i.e. $S = \sum_i R_i = \sum_j C_j$. The test statistic is

$$Q = \frac{K(K-1)\sum_j (C_j - \bar{C})^2}{KS - \sum_i R_i^2} \quad \text{where } \bar{C} = \frac{\sum_j C_j}{K}.$$

This approximately follows a χ^2-distribution with $K - 1$ degrees of freedom.

The null hypothesis that the K samples come from one common dichotomous distribution is rejected if Q is larger than the tabulated value.

Example

A panel of expert judges assess whether each of four book cover formats is acceptable or not. Each book cover format, therefore, receives an acceptability score. The Cochran Q statistic is calculated as 12.51, which is larger than the tabulated chi-squared value of 7.81 [Table 5]. It seems that the book covers are not equally acceptable to the judges.

Numerical calculation

$K = 4$, $C_1 = 12$, $C_2 = 8$, $C_3 = 6$, $C_4 = 3$, $\sum C_i^2 = 253$
$\sum R_i = 29$, $\bar{C} = 7.25$, $\sum R_i^2 = 75$
$\alpha = 0.05$, $\nu = 3$, $\chi^2_{3;0.05} = 7.81$ [Table 5]

$$Q = \frac{4(3 \times 253 - 29^2)}{4 \times 29 - 75} = \frac{513}{41} = 12.51$$

Hence reject the null hypothesis.

Test 43 The χ^2-test for consistency in a $2 \times K$ table

Object

To investigate the significance of the differences between two distributions based on two samples spread over K classes.

Limitations

1. The two samples are sufficiently large.
2. The K classes when put together form a complete series.

Method

The $2 \times K$ table can be described symbolically by the following table:

	Class						
	1	2	...	j	...	K	Total
Sample 1	n_{11}	n_{12}	...	n_{1j}	...	n_{1K}	N_1
Sample 2	n_{21}	n_{22}	...	n_{2j}	...	n_{2K}	N_2
Total	$n_{\cdot 1}$	$n_{\cdot 2}$	...	$n_{\cdot j}$	...	$n_{\cdot K}$	$N_1 + N_2$

where n_{ij} represents the frequency of individuals in the ith sample in the jth class ($i = 1, 2$ and $j = 1, \ldots, K$). Another table of expected frequencies is now calculated where the value in the ith row and jth column is

$$e_{ij} = \frac{N_i n_{\cdot j}}{N_1 + N_2}.$$

The test statistic is

$$\chi^2 = \sum_{j=1}^{K} \frac{(n_{1_j} - e_{1_j})^2}{e_{1_j}} + \sum_{j=1}^{K} \frac{(n_{2_j} - e_{2_j})^2}{e_{2_j}}.$$

This is compared with the value obtained from a χ^2 table with $K-1$ degrees of freedom. If χ^2 exceeds this critical value, the null hypothesis that the two samples originate from two populations with the same distribution is rejected.

Example

Our medical officer from Tests 39 and 40 now wishes to have a third (or middle) class which represents a reserve list of potential recruits who do not quite satisfy the stringent class1 requirements. She can still use the chi-squared test to compare the reaction selection tests. Her data produce a chi-squared value of 4.84, which is less than the tabulated critical value of 5.99. She concludes that the reaction tests do not differ when a third classification of an intermediate reaction is introduced.

Numerical calculation

$n_{11} = 50$, $n_{12} = 47$, $n_{13} = 56$, $n_{21} = 5$, $n_{22} = 14$, $n_{23} = 8$
$n_{.1} = 55$, $n_{.2} = 61$, $n_{.3} = 64$, $N_1 = 153$, $N_2 = 27$, $N = 180$
$e_{11} = 46.75$, $e_{12} = 51.85$, $e_{13} = 54.40$, $e_{21} = 8.25$, $e_{22} = 9.15$, $e_{23} = 9.60$
$\alpha = 0.05$, $\nu = (3-1)(2-1) = 2$, $\chi^2_{2;0.05} = 5.99$ [Table 5]

$$\chi^2 = \frac{3.25^2}{46.75} + \frac{(-4.85)^2}{51.85} + \frac{1.6^2}{54.40} + \frac{(-3.25)^2}{8.25} + \frac{4.85^2}{9.15} + \frac{(-1.6)^2}{9.60} = 4.84$$

Do not reject the null hypothesis.

Test 44 The χ^2-test for independence in a $p \times q$ table

Object

To investigate the difference in frequency when classified by one attribute after classification by a second attribute.

Limitations

The sample should be sufficiently large. This condition will be satisfied if each cell frequency is greater than 5.

Method

The sample, of size N, can be categorized into p classes by the first attribute and into q classes by the second. The frequencies of individuals in each classification can be shown symbolically by the table:

		First attribute						
		1	2	...	i	...	p	Total
Second attribute	1	n_{11}	n_{21}	...	n_{i1}	...	n_{p1}	$n_{\cdot 1}$
	2	n_{12}	n_{22}	...	n_{i2}	...	n_{p2}	$n_{\cdot 2}$
	$\vdots$	$\vdots$	$\vdots$		$\vdots$		$\vdots$	$\vdots$
	j	n_{1j}	n_{2j}	...	n_{ij}	...	n_{pj}	$n_{\cdot j}$
	$\vdots$	$\vdots$	$\vdots$		$\vdots$		$\vdots$	$\vdots$
	q	n_{1q}	n_{2q}	...	n_{iq}	...	n_{pq}	$n_{\cdot q}$
	Total	$n_{1\cdot}$	$n_{2\cdot}$	...	$n_{i\cdot}$	...	$n_{p\cdot}$	N

The test statistic is

$$\chi^2 = \sum_{i=1}^{p} \sum_{j=1}^{q} \frac{(n_{ij} - n_{i\cdot} n_{\cdot j}/N)^2}{n_{i\cdot} n_{\cdot j}/N}$$

which follows a χ^2 distribution with $(p-1)(q-1)$ degrees of freedom. If χ^2 exceeds the critical value then the null hypothesis that the two attributes are independent of each other is rejected.

Example

An educational researcher has collected data on parents' preferences for their children's education. There are three categories of parents' educational achievement level (1, low; 2, medium; 3, high) and two levels for preferences (1, yes; 2, no). She calculates a chi-squared value of 10.67 and compares this with a value of 5.99 from the table. She, therefore, rejects the null hypothesis and concludes that parents' preferences vary with their own educational achievement.

Numerical calculation

$n_{11} = 32, n_{21} = 12, n_{12} = 14, n_{22} = 22, n_{13} = 6, n_{23} = 9$
$n_{1\cdot} = 52, n_{2\cdot} = 43, n_{\cdot 1} = 44, n_{\cdot 2} = 36, n_{\cdot 3} = 15, N = 95$
$\alpha = 0.05, \nu = (3-1)(2-1) = 2, \chi^2_{2;0.05} = 5.99$ [Table 5]

$$\chi^2 = \frac{7.9^2}{24.1} + \frac{(-7.9)^2}{19.9} + \frac{(-5.7)^2}{19.7} + \frac{(5.7)^2}{16.3} + \frac{(-2.2)^2}{8.2} + \frac{2.2^2}{6.8} = 10.67$$

Hence reject the null hypothesis.

Test 45 The sign test for a median

Object

To investigate the significance of the difference between a population median and a specified value M_0.

Limitations

It is assumed that the observations in the sample are independent of each other. Any sample values equal to M_0 should be discarded from the sample.

Method

A count is made of the number n_1 of sample values exceeding M_0, and also of the number n_2 below M_0. The null hypothesis is that the population median equals M_0. If the alternative hypothesis is that the population median does not equal M_0 then the test statistic, T, is the smaller of n_1 and n_2 with n taken as the sum of n_1 and n_2.

If the alternative hypothesis is that the population median is greater than M_0, then $T = n_1$. If the alternative hypothesis is that the population median is greater than M_0, then $T = n_2$. The null hypothesis is rejected if T is greater than the critical value obtained from Table 17.

Example

It is assumed that the median value of a financial ratio is 0.28; this being the recycled material cost for new build domestic constructions. A random sample of ten new builds is taken and the ratios computed. Can it be assumed that the sample has been taken from a population of ratios with median 0.28? Since the calculated T value of 4 is less than the critical value of 7 (from Table 17) this assumption is accepted.

Numerical calculation

Sample values $x_1 = 0.28$, $x_2 = 0.18$, $x_3 = 0.24$, $x_4 = 0.30$, $x_5 = 0.40$
$x_6 = 0.36$, $x_7 = 0.15$, $x_8 = 0.42$, $x_9 = 0.23$, $x_{10} = 0.48$
Null hypothesis: $H_0 = 0.28$
$n_1 = 5$, $n_2 = 4$, $T = 4$, $n = 5 + 4 = 9$
The critical value at $\alpha = 0.05$ is 7 [Table 17].
Hence do not reject the null hypothesis.

Test 46 The sign test for two medians (paired observations)

Object

To investigate the significance of the difference between the medians of two distributions.

Limitations

The observations in the two samples should be taken in pairs, one from each distribution. Each one of a pair of observations should be taken under the same conditions, but it is not necessary that different pairs should be taken under similar conditions.

It is not necessary to take readings provided the sign of the difference between two observations of a pair can be determined.

Method

The signs of the differences between each pair of observations are recorded. The test statistic, r, is the number of times that the least frequent sign occurs. If this is less than the critical value obtained from Table 18 the null hypothesis that the two population medians are equal is rejected.

Example

A quality engineer takes two samples from a production line, one before a maintenance modification and one after. Has the modification altered the median value of a critical measurement (standard units) from the production items? For each pair of values the production machine settings are the same. He obtains a value of $r = 3$ and compares this with a value of 1 from Table 18. The maintenance has altered the median value since the critical value is less than the calculated value.

Numerical calculation

x_i	0.19	0.22	0.18	0.17	1.20	0.14	0.09	0.13	0.26	0.66
y_i	0.21	0.27	0.15	0.18	0.40	0.08	0.14	0.28	0.30	0.68
Sign	−	−	+	−	+	+	−	−	−	−

There are 3 plus signs. 7 minus signs, $r = 3$
$n = 10$, $r_{10;0.10} = 1$ [Table 18].
Do not reject the null hypothesis.

Test 47 The signed rank test for a mean

Object

To investigate the significance of the difference between a population mean and a specified value μ_0.

Limitations

This is a distribution-free test and requires a symmetrical population. The observations must be obtained randomly and independently from a continuous distribution.

Method

From the sample values x_i determine the differences $x_i - \mu_0$ and arrange them in ascending order irrespective of sign. Sample values equal to $x_i - \mu_0 = 0$ are not included in the analysis.

Rank numbers are now assigned to the differences. Where ties occur among differences, the ranks are averaged among them. Then each rank number is given the sign of the corresponding difference $x_i - \mu_0$.

The sum of the ranks with a positive sign and the sum of the ranks with a negative sign are calculated. The test statistic T is the smaller of these two sums. Critical values of this statistic can be found from Table 17. When the value of T falls in the critical region, i.e. less than the tabulated values the null hypothesis that the population mean is equal to μ_0 is rejected.

Example

The mean deposit rate (GBP per savings level) for a sample of ten investors is examined to see if mail advertising has altered this from a value of 0.28. The signed rank test is used and produces a T value of 17. Since this calculated value is greater than the tabulated value we do not reject the null hypotheses. It would appear that the advertising has not altered the mean deposit level.

Numerical calculation

$\mu_0 = 0.28$, $n = 10$, $\alpha = 0.05$, $T_{9;\alpha} = 7$
Here $n = 10 - 1 = 9$ (one zero).

x_i	0.28	0.18	0.24	0.30	0.40	0.36	0.15	0.42	0.23	0.48
$x_i - \mu_0$	0	−0.10	−0.04	+0.02	+0.12	+0.08	−0.13	+0.14	−0.05	+0.20
Signed rank	–	−5	−2	+1	+6	+4	−7	+8	−3	+9

Sum of plus ranks = 28, sum of minus ranks = 17, $T = 17$
$T > T_{9;\alpha}$ [Table 17].
Hence do not reject the null hypothesis.

Test 48 The signed rank test for two means (paired observations)

Object

To investigate the significance of the difference between the means of two similarly shaped distributions.

Limitations

The observations in the two samples should be taken in pairs, one from each distribution. Each one of a pair of observations should be taken under the same conditions, but it is not necessary that different pairs should be taken under similar conditions. Any pair of observations giving equal values will be ignored in the analysis.

Method

The differences between pairs of observations are formed and these are ranked, irrespective of sign. Where ties occur, the average of the corresponding ranks is used. Then each rank is allocated the sign from the corresponding difference.

The sum of the ranks with a positive sign and the sum of the ranks with a negative sign are calculated. The test statistic T is the smaller of these two sums. Critical values of this statistic can be found from Table 19. When the value of T is less than the critical value, the null hypothesis of equal population means is rejected.

Example

A manually operated component punch produces two springs at each operation. It is desired to test if the mean component specification differs between the two springs. The sample of pairs of springs produces a signed rank test statistic, T, of 11, which is less than the tabulated value of 17. Hence the null hypothesis of no difference is rejected. The punch needs re-setting.

Numerical calculation

x_i	1.38	9.69	0.39	1.42	0.54	5.94	0.59	2.67	2.44	0.56	0.69	0.71	0.95	0.50
y_i	1.42	10.37	0.39	1.46	0.55	6.15	0.61	2.69	2.68	0.53	0.72	0.72	0.93	0.53
$x_i - y_i$	−0.04	−0.68	0	−0.04	−0.01	−0.21	−0.02	−0.02	−0.24	+0.03	−0.03	−0.01	+0.02	−0.03
Rank	−9.5	−13	0	−9.5	−1.5	−11	−4	−4	−12	+7	−7	−1.5	+4	−7

Minus signs = 11, plus signs = 2, rank for plus sign = 4 + 7 = 11
$T_{13;0.05} = 17$ [Table 19]
Reject the null hypothesis.

Test 49 The Wilcoxon inversion test (*U*-test)

Object

To test if two random samples could have come from two populations with the same frequency distribution.

Limitations

It is assumed that the two frequency distributions are continuous and that the two samples are random and independent.

Method

Samples of size n_1 and n_2 are taken from the two populations. When the two samples are merged and arranged in ascending order, there will be a number of jumps (or inversions) from one series to the other. The smaller of the number of inversions and the number of non-inversions forms the test statistic, U. The null hypothesis of the same frequency distribution is rejected if U exceeds the critical value obtained from Table 20.

Example

An educational researcher has two sets of adjusted reading scores for two sets of five pupils who have been taught by different methods. It is possible that the two samples could have come from the same population frequency distribution.

The collected data produce a calculated U value of 4. Since the sample U value equals the tabulated critical value the educational researcher rejects the null hypothesis of no difference. The data suggest that the two reading teaching methods produce different results.

Numerical calculation

$n_1 = 5, n_2 = 5, \alpha = 0.05$

x_i	11.79	11.21	13.20	12.66	13.37
y_i	10.34	11.40	10.19	12.10	11.46

Rearrangement gives the following series

$$10.19,\ 10.34,\ \frac{11.21}{(2)},\ 11.40,\ 11.46,\ \frac{11.79}{(4)},\ 12.10,\ \frac{12.66}{(5)},\ \frac{13.20}{(5)},\ \frac{13.37}{(5)}$$

where underlined values come from the first row (x_i). Below these underlines, the corresponding number of inversions, i.e. the number of times a y-value comes after an x-value, is given in parentheses.

The number of inversions is $2 + 4 + 5 + 5 + 5 = 21$.

The number of non-inversions is $n_1 n_2 - 21 = 25 - 21 = 4$.

The critical value at $\alpha = 0.05$ is 4 [Table 20].

The sample value of U is equal to the critical value.

The null hypothesis may be rejected; alternatively, the experiment could be repeated by collecting a second set of data.

Test 50 The median test of two populations

Object

To test if two random samples could have come from two populations with the same frequency distribution.

Limitations

The two samples are assumed to be reasonably large.

Method

The median of the combined sample of $n_1 + n_2$ elements is found. Then, for each series in turn, the number of elements above and below this median can be found and entered in a 2×2 table of the form:

	Sample 1	Sample 2	Total
Left of median	a	b	$a+b$
Right of median	c	d	$c+d$
Total	$n_1 = a+c$	$n_2 = b+d$	$N = n_1 + n_2$

The test statistic is

$$\chi^2 = \frac{\{|ad - bc| - \frac{1}{2}N\}^2 N}{(a+b)(a+c)(b+d)(c+d)}.$$

If this value exceeds the critical value obtained from χ^2 tables with one degree of freedom, the null hypothesis of the same frequency distribution is rejected.

Example

A housing officer has data relating to residents' assessment of their housing conditions in a small, isolated estate. Half of the houses in the estate are maintained by one maintenance company and the other half by another company. Do the repair regimes of the two companies produce similar results from the residents? Samples of 15 residents are taken from each half. The calculated chi-squared value is 0.53, which is less than the tabulated value of 3.84. The housing officer does not reject the null hypothesis and concludes that the two maintenance companies produce similar results from their repair regimes.

Numerical calculation

$a = 9, b = 6, c = 6, d = 9$
$a + b = a + c = b + d = c + d = 15$
$n_1 = 15, n_2 = 15, N = 30$

$$\chi^2 = \frac{\{|9^2 - 6^2| - 15\}^2 \times 30}{15 \times 15 \times 15 \times 15} = \frac{8}{15} = 0.53$$

$\chi^2_{1;0.05} = 3.84$ [Table 5]
Do not reject the null hypothesis.

Test 51 The median test of *K* populations

Object

To test if K random samples could have come from K populations with the same frequency distribution.

Limitations

The K samples are assumed to be reasonably large – say, greater than 5.

Method

The K samples are first amalgamated and treated as a single grand sample, of which the median is found. Then, for each of the K samples, the number of elements above and below this median can be found. These can be arranged in the form of a $2 \times K$ table and then a χ^2-test can be carried out.

	Sample						
	1	2	...	j	...	K	Total
Above median	a_{11}	a_{12}	...	a_{1j}	...	a_{1K}	A
Below median	a_{21}	a_{22}	...	a_{2j}	...	a_{2K}	B
Total	a_1	a_2	...	a_j	...	a_K	N

In this table, a_{1j} represents the number of elements above the median and a_{2j} the number of elements below the median in the jth sample ($j = 1, 2, \ldots, K$). Expected frequencies are calculated from

$$e_{1j} = \frac{Aa_j}{N} \quad \text{and} \quad e_{2j} = \frac{Ba_j}{N}.$$

The test statistic is

$$\chi^2 = \sum_{j=1}^{K} \frac{(a_{1j} - e_{1j})^2}{e_{1j}} + \sum_{j=1}^{K} \frac{(a_{2j} - e_{2j})^2}{e_{2j}}.$$

This is compared with a critical value from Table 5 with $K - 1$ degrees of freedom. The null hypothesis that the K populations have the same frequency distribution is rejected if χ^2 exceeds the critical value.

Example

The housing officer in test 50 has a larger estate which is maintained by five maintenance companies. He has sampled the residents receiving maintenance from each company in proportion to the number of houses each company maintains. The officer now produces a chi-squared value of 0.2041. Do the five maintenance companies differ in their effect on resident's assessment? The tabulated chi-squared value is 9.49, so the officer concludes that the standards of maintenance are the same.

Numerical calculation

	Sample					
	1	2	3	4	5	Total
Above median	20	30	25	40	30	145
Below median	25	35	30	45	32	167
Total	45	65	55	85	62	312

$$e_{11} = \frac{145 \times 45}{312} = 20.91 \qquad e_{21} = \frac{167 \times 45}{312} = 24.08$$

$e_{12} = 30.21$ $\qquad e_{22} = 34.79$
$e_{13} = 25.56$ $\qquad e_{23} = 29.44$
$e_{14} = 39.50$ $\qquad e_{24} = 45.50$
$e_{15} = 28.81$ $\qquad e_{25} = 33.19$

$$\begin{aligned}\chi^2 &= 0.0396 + 0.0015 + 0.0123 + 0.0063 + 0.0491 \\ &\quad + 0.0351 + 0.0013 + 0.0107 + 0.0055 + 0.0427 \\ &= 0.2041\end{aligned}$$

$\chi^2_{4;\,0.05} = 9.49$ [Table 5].
Hence do not reject the null hypothesis.

Test 52 The Wilcoxon–Mann–Whitney rank sum test of two populations

Object

To test if two random samples could have come from two populations with the same mean.

Limitations

It is assumed that the two populations have continuous frequency distributions with the same shape and spread.

Method

The results of the two samples x and y are combined and arranged in order of increasing size and given a rank number. In cases where equal results occur the mean of the available rank numbers is assigned. The rank sum R of the smaller sample is now found. Let N denote the size of the combined samples and n denote the size of the smaller sample.

A second quantity

$$R^1 = n(N + 1) - R$$

is now calculated. The values R and R^1 are compared with critical values obtained from Table 21. If either R or R^1 is less than the critical value the null hypothesis of equal means would be rejected.

Note If the samples are of equal size, then the rank sum R is taken as the smaller of the two rank sums which occur.

Example

A tax inspector wishes to compare the means of two samples of expenses claims taken from the same company but separated by a period of time (the values have been adjusted to account for inflation). Are the mean expenses for the two periods the same? He calculates a test statistic, R^1 of 103 and compares this with the tabulated value of 69. Since the calculated value is greater than the tabulated critical value he concludes that the mean expenses have not changed.

Numerical calculation

											Total
x	50.5	37.5	49.8	56.0	42.0	56.0	50.0	54.0	48.0		
Rank	9	1	7	15.5	2	15.5	8	13	6		77
y	57.0	52.0	51.0	44.2	55.0	62.0	59.0	45.2	53.5	44.4	
Rank	17	11	10	3	14	19	18	5	12	4	113

$R = 77, n_1 = 9, n_2 = 10, N = 19, R^1 = 9 \times 20 - 77 = 103$
The critical value at $\alpha = 0.05$ is 69 [Table 21].
Hence there is no difference between the two means.

Test 53 The Siegel–Tukey rank sum dispersion test of two variances

Object

To test if two random samples could have come from two populations with the same variance.

Limitations

It is assumed that the two populations have continuous frequency distributions and that the sample sizes are not too small, e.g. $n_1 + n_2 > 20$.

Method

The results of the two samples are combined and arranged in order of increasing size. Ranks are allocated according to the following scheme:

- The lowest value is ranked 1.
- The highest two values are ranked 2 and 3 (the largest value is given the value 2).
- The lowest two unranked values are ranked 4 and 5 (the smallest value is given the value 4).
- The highest two unranked values are ranked 6 and 7 (the largest value is given the value 6).

This procedure continues, working from the ends towards the centre, until no more than one unranked value remains. That is to say, if the number of values is odd, the middle value has no rank assigned to it.

Let n_1 and n_2 denote the sizes of the two samples and let $n_1 \leqslant n_2$. Let R_1 be the rank sum of the series of size n_1. The test statistic is

$$Z = \frac{R_1 - n_1(n_1 + n_2 + 1)/2 + \frac{1}{2}}{\sqrt{n_1 n_2 (n_1 + n_2 + 1)/12}}.$$

This will approximately follow a standard normal distribution. The null hypothesis of equal variance is rejected if Z falls in the critical region.

Example

A catering manager wants to know if two types of pre-prepared sauce give the same spread or variability of values. This is because he has to set his dispensers to a fixed value and an unusually large value will cause problems. He takes a sample of ten sauces of each type and compares them using the Siegel–Tukey rank sum dispersion test. He produces a Z value of -2.154 which is outside the acceptance region [Table 1] of ± 1.96. He rejects the null hypothesis of no difference and concludes, in this case, that sauce type y has greater dispersion than type x.

Numerical calculation

Combined rank assignment of two sample data x, y:

Sample	x	y	y	y	y	y	x	x	y	x
Value	2.4	2.9	3.3	3.6	4.2	4.9	6.1	7.3	7.3	8.5
Rank	1	4	5	8	9	12	13	16	17	20

Sample	x	x	x	x	x	y	x	y	y	y
Value	8.8	9.4	9.8	10.1	10.1	11.7	12.6	13.1	15.3	16.5
Rank	19	18	15	14	11	10	7	6	3	2

$n_1 = n_2 = 10$
$R_x = 1 + 13 + 16 + 20 + 19 + 18 + 15 + 14 + 11 + 7 = 134$
$R_y = 4 + 5 + 8 + 9 + 12 + 17 + 10 + 6 + 3 + 2 = 76$
Hence $R_1 = 76$

$$Z = \frac{76 - 10(10 + 10 + 1)/2 + \frac{1}{2}}{\sqrt{10 \cdot 10(10 + 10 + 1)/12}} = \frac{-28.5}{\sqrt{175}} = \frac{-28.5}{13.23} = -2.154$$

The critical values at $\alpha = 0.05$ are -1.96 and $+1.96$ [Table 1].
Hence reject the null hypothesis.

Test 54 The Kruskall–Wallis rank sum test of *K* populations (*H*-test)

Object

To test if K random samples could have come from K populations with the same mean.

Limitations

Each sample size should be at least 5 in order for χ^2 to be used, though sample sizes need not be equal. The K frequency distributions should be continuous.

Method

The K samples are combined and arranged in order of increasing size and given a rank number. Where ties occur the mean of the available rank numbers is used. The rank sum for each of the K samples is calculated.

Let R_j be the rank sum of the jth sample, n_j be the size of the jth sample, and N be the size of the combined sample. The test statistic is

$$H = \left\{ \frac{12}{N(N+1)} \sum_{j=1}^{K} \frac{R_i^2}{n_j} \right\} - 3(N+1).$$

This follows a χ^2-distribution with $K - 1$ degrees of freedom. The null hypothesis of equal means is rejected when H exceeds the critical value. Critical values of H for small sample sizes and $K = 3, 4, 5$ are given in Table 22.

Example

A cake preference score is a combination of four components, viz. tastes, appearance, smell and texture. The minimum score is 0 and the maximum 100. Three cake formulations are compared using these scores by three panels of accredited tasters. The results produce an H test statistic of 2.15. This is less than the tabulated value of 4.61 [Table 5]. The catering manager concludes the three cake formulations are equally preferred.

Numerical calculation

Combined rank assignment of three sample data x_1, x_2, x_3:

Sample	x_1	x_1	x_1	x_1	x_1	x_1	x_1	x_1	x_1	x_2
Value	1.7	1.9	6.1	12.5	16.5	25.1	30.5	42.1	82.5	13.6
Rank	1	2	3	4	7	10.5	14	15	20	6

Sample	x_2	x_2	x_2	x_2	x_2	x_3	x_3	x_3	x_3	x_3
Value	19.8	25.2	46.2	46.2	61.1	13.4	20.9	25.1	29.7	46.9
Rank	8	12	16.5	16.5	19	5	9	10.5	13	18

$R_1 = 76.5, R_2 = 78.0, R_3 = 55.5$

$H = \dfrac{12}{420}\,(2280.30) - 63 = 2.15,\ \chi^2_{2;\,0.10} = 4.61$ [Table 5].

Do not reject the hypothesis.

Test 55 The rank sum difference test for the multiple comparison of *K* population means

Object

To test if K random samples came from populations with the same mean.

Limitations

The K samples must have the same size, and the frequency distributions of the population are assumed continuous.

Method

The K samples are combined and arranged in order of increasing size and then given a rank number. The highest raw value is assigned rank 1. For each sample the rank sum is determined.

To compare two population means the rank sums of the corresponding samples, R_i and R_j, are taken and the test statistic is $R_i - R_j$. Critical values of this test statistic can be obtained from Table 23. When $R_i - R_j$ exceeds the critical value the null hypothesis of equal means is rejected.

Example

A perfume manufacturer has four floral fragrances and wishes to compare each one against the others in a preference test. Selected perfume testers can give a perfume a score between 1 and 100. For each of these four fragrances four testers are used and the results are shown. The critical value from Table 23 is 34.6. Fragrances 1 and 2 and 1 and 3 are viewed as different, with fragrance 1 generally preferred.

Numerical calculation

Sample			
1	2	3	4
70 (16)	12 (2)	10 (1)	29 (6)
52 (14)	18 (3)	43 (11)	31 (7)
51 (13)	35 (8)	28 (5)	41 (10)
67 (15)	36 (9)	26 (4)	44 (12)
$R_1 = 58$	$R_2 = 22$	$R_3 = 21$	$R_4 = 35$

$n = 4, K = 4$

The values in the brackets are the assigned rank numbers.

Here $R_1 - R_2 = 58 - 22 = 36$ $R_2 - R_3 = 22 - 21 = 1$

$R_1 - R_3 = 58 - 21 = 37$ $R_2 - R_4 = 22 - 35 = -13$

$R_1 - R_4 = 58 - 35 = 23$ $R_3 - R_4 = 21 - 35 = -14$

The critical value at $\alpha = 0.05$ is 34.6 [Table 23].

Hence samples 1 and 2 and samples 1 and 3 are significantly different.

Test 56 The rank sum maximum test for the largest *K* population means

Object

To investigate the difference between the largest mean and the $K - 1$ other population means.

Limitations

It is assumed that the populations have continuous frequency distributions and that the K samples are of equal size n.

Method

The K samples are merged together and rank numbers allocated to the K_n observations. The sum of the rank numbers of the observations belonging to a particular sample is formed. This is repeated for each sample and the test statistic is the largest of these rank sums. When the test statistic exceeds the critical value obtained from Table 24 the mean of the population generating the maximum rank sum is said to be significantly large.

Example

As an alternative to Test 55 the perfume manufacturer uses the rank sum maximum test for the largest 4 population means. The largest R value is R_1 at 58 which is greater than the tabulated value of 52. Hence fragrance 1 is significantly greater (in preference) than the other fragrances. This is a similar result to that found with Test 55.

Numerical calculation

Combined rank assignment of four samples, i.e. $K = 4$, $n = 4$.

Sample	x_1	x_1	x_1	x_1	x_2	x_2	x_2	x_2	x_3	x_3	x_3	x_3	x_4	x_4	x_4	x_4
Value	70	52	51	67	12	18	35	36	10	43	28	26	29	31	41	44
Rank	16	14	13	15	2	3	8	9	1	11	5	4	6	7	10	12

$R_1 = 58, R_2 = 22, R_3 = 21, R_4 = 35$
The critical value at $\alpha = 0.05$ is 52 [Table 24].
The calculated value of R_1 is greater than the critical value.
Hence the sample 1 is statistically significantly greater than the others.

Test 57 The Steel test for comparing *K* treatments with a control

Object

To test the null hypothesis that all treatments have the same effect as the control treatment.

Limitations

The K samples, one from each treatment and one from the control, should all be of the same size.

Method

Each of the treatment samples is compared with the control sample in turn. To test the jth sample, it is merged with the control sample and rank numbers are allocated to the $2n$ observations. This provides two rank sums and the smallest of these is used as the test statistic if a two-tailed test is desired. To test the alternative hypothesis that treatment j has a smaller effect than the control treatment, the rank sum for the jth control sample forms the test statistic. In both cases, the null hypothesis that there is no difference between the jth treatment and the control is rejected if the test statistic is less than the critical value obtained from Table 25.

Example

Four different sprain relief creams are compared with controls. Treatments are allocated at random and each is compared with its control. The results show that rank sums for controls 1 and 4 are less than the critical tabulated value of 76 (Table 25). Hence treatment creams 1 and 4 are significant and hence more effective than placebo in relieving sprain effects.

Numerical calculation

$n = 10, K = 4$
Rank assignment and rank sums are as follows:

											Total
Control 1	1.5	1.5	3	4	6	7	8	11	13	14.5	69.5
Treatment1	5	9	10	12	14.5	16	17	18	19	20	140.5
Control 2	2.5	2.5	5	7	8	9	12	15	18	19	98
Treatment 2	1	4	6	10.5	10.5	13	15	15	17	20	112
Control 3	1.5	1.5	3	5	8	9	10.5	14	15	18	85.5
Treatment 3	4	6.5	6.5	10.5	12	13	16.5	16.5	19	20	124.5
Control 4	1.5	1.5	3	5	6	7	9	12	15	16	76
Treatment 4	4	8	10	12	13	14	17	18	19	20	135

The critical value at $\alpha = 0.05$ is 76 [Table 25].
Since control 1 and control 4 are less than or equal to the critical value, treatments 1 and 4 are significant.

Test 58 The Spearman rank correlation test (paired observations)

Object

To investigate the significance of the correlation between two series of observations obtained in pairs.

Limitations

It is assumed that the two population distributions are continuous and that the observations x_i and y_i have been obtained in pairs.

Method

The x_i observations are assigned the rank numbers $1, 2, \ldots, n$ in order of increasing magnitude. A similar procedure is carried out for all the y_i observations. For each pair of observations, the difference in the ranks, d_i, can be determined. The quantity $R = \sum_{i=1}^{n} d_i^2$ is now calculated.

For large samples ($n > 10$) the test statistic is

$$Z = \frac{6R - n(n^2 - 1)}{n(n+1)\sqrt{(n-1)}}$$

which may be compared with tables of the standard normal distribution. For small samples, the test statistic

$$r_S = 1 - \frac{6R}{n(n^2 - 1)}$$

must be compared with critical values obtained from Table 26. In both cases, if the experimental value lies in the critical region one has to reject the null hypothesis of no correlation between the two series.

Example

A panel of consumers is asked to rate two brands of vegetarian sausage. It is hoped that advertising can be combined in a mail out to potential consumers. A small sample is taken and panel members are asked to rate each brand. The results produce a Z value of -2.82. The critical value for Z is 1.64 so the null hypothesis of zero correlation is rejected. Consumers tend to report similar preferences for the two brands of sausage.

Numerical calculation

d_i: $0, -1, -2, 0, +3, -1, -1, +2, 0, 0, 2$
Hence $R = 24$, $n = 11$

$$Z = \frac{6 \times 24 - 11(11^2 - 1)}{11 \times 12\sqrt{10}} = \frac{144 - 1320}{132 \times 3.1623} = \frac{-1176}{417.42} = -2.82$$

The critical value of Z at $\alpha = 0.05$ is 1.64 [Table 1].
Hence reject the null hypothesis.

Test 59 The Kendall rank correlation test (paired observations)

Object

To investigate the significance of the correlation between two series of observations obtained in pairs.

Limitations

It is assumed that the two population distributions are continuous and that the observations x_i, and y_i, have been obtained in pairs.

Method

The x_i observations are assigned the rank numbers $1, 2, \ldots, n$ in order of increasing magnitude. A similar procedure is carried out for all the y_i observations. Each of the possible pairs of rank numbers (there will be $\frac{1}{2}n(n-1)$ of these) is now examined. Each pair (x_i, y_i) will be compared successively and systematically with each other pair (x_j, y_j). When $x_i - x_j$ and $y_i - y_j$ have the same sign a score of $+1$ is obtained. When they have opposite signs a score of -1 is obtained. When there is a difference of zero, no score is obtained. These scores are summed together and this sum is denoted S. In this manner we can work with observational results without having determined the rank numbers.

For large n ($n > 10$), Z follows a normal distribution and hence the test statistic

$$Z = \frac{S}{\{n(n-1)(2n+5)/18\}^{\frac{1}{2}}}$$

may be compared with tables of the standard normal distribution. For small samples, critical values of S may be obtained from Table 27.

In both cases, if the experimental value lies in the critical region one has to reject the null hypothesis of no correlation between the two series.

Example

A tax inspector wishes to investigate whether there is any correlation between total investment incomes (£00's), obs1 and total additional income (£00's), obs 2. He has collected a sample of 10 tax forms and calculates an S value of 33. He compares this with the critical value of 21 obtained from Table 27. Since the calculated value is greater than the tabulated value he concludes that there is a significant correlation.

Numerical calculation

Observation 1	7.1	8.3	10.7	9.4	12.6	11.1	10.3	13.1	9.6	12.4
Observation 2	62	66	74	74	82	76	72	79	68	74
Plus scores	9	8	5	3	4	3	3	2	1	0
Minus scores	0	0	0	2	1	1	1	0	0	0

Total plus scores = 38, total minus scores = 5
$S = 38 - 5 = 33$, $n = 10$
Critical value $S_{10;005} = 21$ [Table 27].
The calculated value is greater than the critical value.
Reject the null hypothesis.

Test 60 The sequential test for a population mean (variance known)

Object

To test the null hypothesis that the mean μ of a population with known variance has the value μ_0 rather than the value μ_1.

Limitations

1. The observations can be obtained sequentially as necessary.
2. The observations are independent and follow a normal distribution with known variance σ^2.

Method

First the Type I and Type II errors for the test must be fixed, say, α and β. The test consists of plotting a sequential analysis chart. In this case, as the observations are obtained the cumulative value $\sum_{i=1}^{m}(x_i - c)$ is plotted against the sample size to date, m. The constant c is chosen as a convenient value close to $\frac{1}{2}(\mu_0 + \mu_1)$

On the chart are two boundary lines:

$$\sum_{i=1}^{m}(x_i - c) = \frac{\sigma^2}{\mu_1 - \mu_0}\log\left(\frac{1-\beta}{\alpha}\right) + m\left(\frac{\mu_0 + \mu_1}{2} - c\right),$$

$$\sum_{i=1}^{m}(x_i - c) = \frac{\sigma^2}{\mu_1 - \mu_0}\log\left(\frac{\beta}{1-\alpha}\right) + m\left(\frac{\mu_0 + \mu_1}{2} - c\right).$$

If the plot crosses the upper boundary the null hypothesis is rejected, and it will not be rejected if the plot crosses the lower boundary.

Example

As part of a quality monitoring programme, measurements of a critical dimension of an automotive component are taken at regular intervals. The quality engineer uses a cu-sum and a sequential test for the process mean. His test is that the mean is constant at 8.30 units, i.e. the specified value rather than 8.33 units, when problems would occur. He produces a cu-sum chart and plots the sequential values upon it. What does he conclude about the process? He has three options, viz. reject the null hypothesis that the mean is 8.30, do not reject the null hypothesis that the mean is 8.30 or continue testing.

Since the lower boundary is crossed at observation 7 he accepts the null hypothesis and stops testing.

Numerical calculation

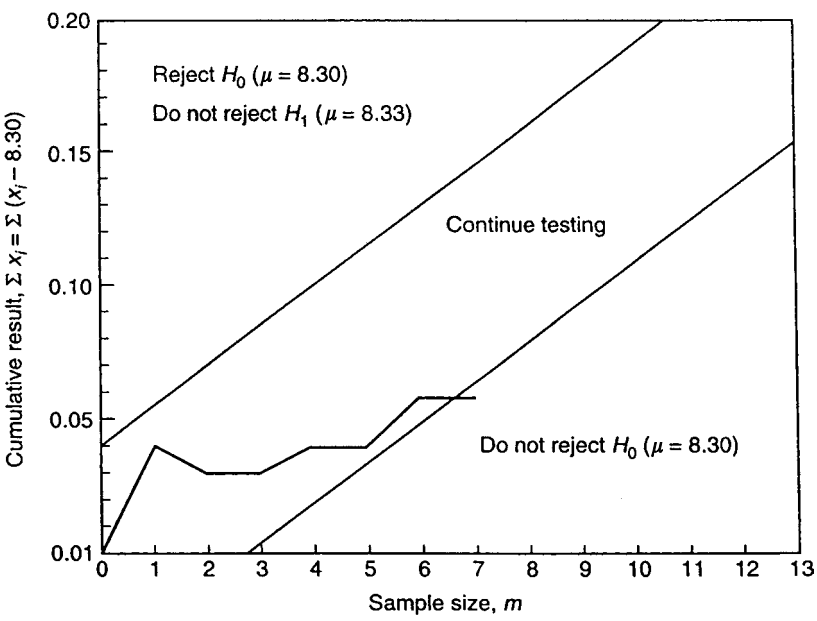

Successive observations: 8.34, 8.29, 8.30, 8.31, 8.30, 8.32, 8.30
$\mu_0 = 8.30$, $\mu_1 = 8.33$, $\alpha = 0.05$, $\beta = 0.05$
$\mu_1 - \mu_0 = 8.33 - 8.30 = 0.03$, $\bar{\mu} = 8.315$

Let the standard deviation be 0.02.

$$\frac{\sigma^2}{\mu_1 - \mu_0} \log\left(\frac{\beta}{1-\alpha}\right) = \frac{0.02^2}{0.03} \times \log\left(\frac{0.05}{0.95}\right) = -0.039$$

$$\frac{\sigma^2}{\mu_1 - \mu_0} \log\left(\frac{1-\beta}{\alpha}\right) = +0.039$$

Critical boundary lines are

$$\sum x_i = -0.039 - 8.315m \quad \text{or} \quad \sum x_i' = -0.039 + 0.015m$$

and

$$\sum x_i = 0.039 - 8.315m \quad \text{or} \quad \sum x_i' = 0.039 + 0.015m$$

m	1	2	3	4	5	6	7	8	9	10
x_i'	0.04	−0.01	0.00	0.01	0.00	+0.02	0.00			
cu-sum	0.04	0.03	0.03	0.04	0.04	0.06	0.06			
H_0 boundary	−0.024	−0.009	0.006	0.021	0.036	0.051	0.066	0.081	0.096	0.111
H_1 boundary	0.054	0.069	0.084	0.099	0.114	0.129	0.144	0.159	0.174	0.189

Test 61 The sequential test for a standard deviation (mean known)

Object

To test the null hypothesis that the standard deviation σ, of a population with known mean, has the value σ_0 rather than the value σ_1.

Limitations

1. The observations can be obtained sequentially as necessary.
2. The observations are independent and come from a normal distribution with known mean μ.

Method

First the Type I and Type II errors for the test must be decided upon, say, α and β. The test consists of plotting a sequential analysis chart. As the observations are obtained the cumulative value $\sum_{i=1}^{m}(x_i - \mu)^2$ is plotted against the sample size to date, m.

On the chart are two boundary lines:

$$\sum_{i=1}^{m}(x_i - \mu)^2 = \frac{2\sigma_0^2\sigma_1^2}{\sigma_1^2 - \sigma_0^2}\log\left(\frac{1-\beta}{\alpha}\right) - m\frac{2\sigma_0^2\sigma_1^2}{\sigma_1^2 - \sigma_0^2}\log\left(\frac{\sigma_0^2}{\sigma_1^2}\right),$$

$$\sum_{i=1}^{m}(x_i - \mu)^2 = \frac{2\sigma_0^2\sigma_1^2}{\sigma_1^2 - \sigma_0^2}\log\left(\frac{\beta}{1-\alpha}\right) - m\frac{2\sigma_0^2\sigma_1^2}{\sigma_1^2 - \sigma_0^2}\log\left(\frac{\sigma_0^2}{\sigma_1^2}\right).$$

If the plot crosses the upper boundary, the null hypothesis is rejected; if the plot crosses the lower boundary, the null hypothesis is not rejected.

Example

A quality engineer wants to set up a sequential test for a standard deviation. His process has a mean specification of 2 units and variance 4 units (standard deviation 2 units). He sets his Type I error at 0.15 and his Type II error at 0.25. He calculates his cumulative sum of squared deviations from the specified standard deviation of 2 units. If this cumulative sum lies within the range 8.37 to 37.90 he continues to sample. If the sum is less than 8.37 or greater than 37.90 he respectively accepts or rejects the null hypothesis.

Numerical calculation

Consider a sample from $N(2, \sigma^2)$ and
H_0: $\sigma_0^2 = 4$ against H_1: $\sigma_1^2 = 6$.
Let $\alpha = 0.15$, $\beta = 0.25$ and $m = 10$.

Then continue sampling if

$$\frac{24\left[2\log\left(\frac{0.25}{0.85}\right)+10\log\left(\frac{4}{6}\right)\right]}{6-4}$$

$$<\sum_{i=1}^{m}(x_i-2)^2<\frac{24\left[2\log\left(\frac{0.75}{0.15}\right)+10\log\left(\frac{4}{6}\right)\right]}{6-4}$$

$$\frac{24[-1.0628+1.76]}{2}<\sum_{i=1}^{m}(x_i-2)^2<\frac{24[1.398+1.76]}{2}$$

or

$$8.37<\sum_{i=1}^{m}(x_i-2)^2<37.90$$

Hence do not reject H_0 if $\sum_{i=1}^{m}(x_i-2)^2 \leqslant 8.37$ and reject H_0 if $\sum_{i=1}^{m}(x_i-2)^2 \geqslant 37.90$.

Test 62 The sequential test for a dichotomous classification

Object

To test the null hypothesis that the parameter p of a population has the value p_0 rather than the value p_1.

Limitations

1. The observations can be obtained sequentially as necessary.
2. The observations are independent and follow a Bernoulli distribution.

Method

This test is typically used in quality control when we wish to determine if the proportion defective in a sample falls below p_0 (accept batch) or exceeds p_1 (reject batch). First we need to decide on the Type I and Type II errors for the test, say α and β.

The test consists of plotting a sequential analysis chart. As the observations are obtained the number of defective items r_m is plotted against the sample size to date, m. On the chart are two boundary lines:

$$r_m\left\{\log\left(\frac{p_1}{p_0}\right)-\log\left(\frac{1-p_1}{1-p_0}\right)\right\}+m\log\left(\frac{1-p_1}{1-p_0}\right)=\log\left(\frac{\beta}{1-\alpha}\right)$$

$$r_m\left\{\log\left(\frac{p_1}{p_0}\right)-\log\left(\frac{1-p_1}{1-p_0}\right)\right\}+m\log\left(\frac{1-p_1}{1-p_0}\right)=\log\left(\frac{1-\beta}{\alpha}\right).$$

If the plot crosses the upper boundary the null hypothesis is rejected; if the plot crosses the lower boundary the null hypothesis is not rejected.

Example

A quality control engineer sets up a sequential test for the proportion defective in a sample from a large batch. If the proportion is below 0.10 he accepts the batch, but if the proportion is above 0.20 he rejects the batch, otherwise he continues to sample. After the 21st observation the plot of the number of defective items versus the sample number crosses the upper boundary line. This suggests that he should reject the null hypothesis ($p = 0.10$) and accept the alternative hypothesis ($p = 0.20$). The whole batch is therefore rejected.

Numerical calculation

H_0: $p = p_0 = 0.10$ and H_1: $p = p_1 = 0.20$
Let $\alpha = 0.01$ and $\beta = 0.05$, and results are:
$a, a, a, r, a, r, a, a, r, a, a, a, r, r, a, r, r, a, r$
(where a = not defective and r = defective).

Then

$$\log\left(\frac{p_1}{p_0}\right) = \log\left(\frac{0.20}{0.10}\right) = 0.693$$

$$\log\left(\frac{1-p_1}{1-p_0}\right) = \log\left(\frac{0.80}{0.90}\right) = -0.118$$

$$\log\left(\frac{\beta}{1-\alpha}\right) = \log\left(\frac{0.05}{0.99}\right) = -2.986$$

$$\log\left(\frac{1-\beta}{\alpha}\right) = \log\left(\frac{0.95}{0.01}\right) = 4.554$$

Boundary lines are:
$0.811r_m - 0.118m = -2.986$
$0.811r_m - 0.118m = 4.554.$
If $m = 0$, the two boundary lines are $r_{m_1} = -3.68$ and $r_{m_2} = 5.62$.
If $m = 30$, the two boundary lines are $r_{m_1} = 0.68$ and $r_{m_2} = 9.98$.

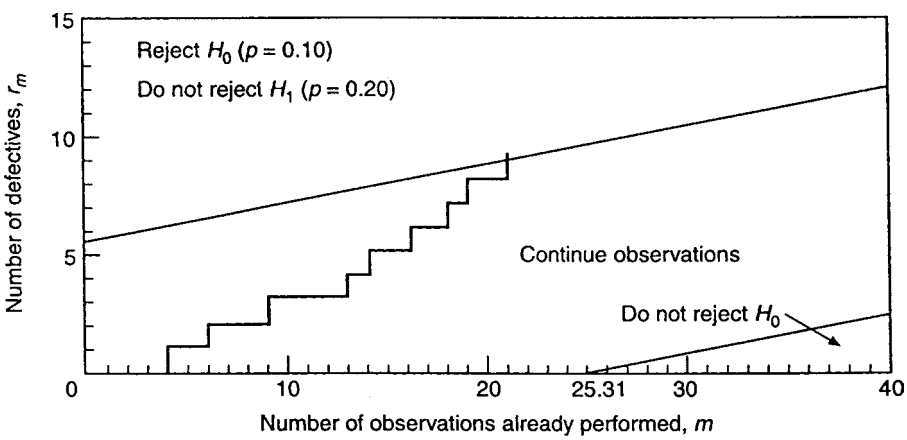

The first line intersects the m-axis at $m = 25.31$. The sequential analysis chart is now as follows:

After the 21st observation we can conclude that the alternative hypothesis H_1 may not be rejected. This means that $p \geqslant 0.20$. The percentage of defective elements is too large. The whole lot has to be rejected.

Test 63 The adjacency test for randomness of fluctuations

Object

To test the null hypothesis that the fluctuations in a series are random in nature.

Limitations

It is assumed that the observations are obtained independently of each other and under similar conditions.

Method

For a series of n terms, x_i $(i = 1, \ldots, n)$, the test statistic is defined as

$$L = 1 - \frac{\sum_{i=1}^{n-1}(x_{i+1} - x_i)^2}{2\sum_{i=1}^{n}(x_i - \bar{x})^2}.$$

For $n > 25$, this approximately follows a normal distribution with mean zero and variance

$$\sqrt{\frac{(n-2)}{(n-1)(n+1)}}.$$

For $n < 25$, critical values for

$$D = \frac{\sum_{i=1}^{n-1}(x_{i+1} - x_i)^2}{\sum_{i=1}^{n}(x_i - \bar{x})^2}$$

are available in Table 28.

In both cases the null hypothesis is rejected if L exceeds the critical values.

Example

An energy forecaster has produced a model of energy demand which she has fitted to some data for an industry sector over a standard time period. To assess the goodness of fit of the model she performs a test for randomness on the residuals from the model. If these are random then the model is a good fit to the data. She calculates the D statistic and compares it with the values from Table 28 of 1.37 and 2.63. Since D is less then the lower critical value she rejects the null hypothesis of randomness and concludes that the model is not a good fit to the data.

Numerical calculation

$$\sum x_i = 2081.94, \sum x_i^2 = 166\,736.9454$$

$$\sum_{i=1}^{n}(x_i - \bar{x})^2 = 26.4006, \sum_{i=1}^{n-1}(x_{i+1} - x_i)^2 = 31.7348, n = 25$$

$$D = \frac{\sum_{i=1}^{n-1}(x_{i+1} - x_i)^2}{\sum_{i=1}^{n}(x_i - \bar{x})^2} = \frac{31.7348}{26.4006} = 1.20$$

The critical values at $\alpha = 0.05$ are 1.37 (lower limit) and 2.63 (upper limit) [Table 28].
The calculated value is less than the lower limit.
Hence the null hypothesis is to be rejected.

Test 64 The serial correlation test for randomness of fluctuations

Object

To test the null hypothesis that the fluctuations in a series have a random nature.

Limitations

It is assumed that the observations are obtained independently of each other and under similar conditions.

Method

The first serial correlation coefficient for a series of n terms, x_i $(i = 1, \ldots, n)$, is defined as

$$r_1 = \frac{n}{n-1}\left\{\frac{\sum_{i=1}^{n-1}(x_i - \bar{x})(x_{i+1} - \bar{x})}{\sum_{i=1}^{n}(x_i - \bar{x})^2}\right\}$$

and this forms the test statistic.

For $n \leqslant 30$, critical values for r_1 can be found from Table 29. For $n > 30$, the normal distribution provides a reasonable approximation. In both cases the null hypothesis is rejected if the test statistic exceeds the critical values.

Example

A production line is tested for a systematic trend in the values of a measured characteristic of the components produced. A serial correlation test for randomness is used. If there is a significant correlation then the quality engineer will look for an assignable cause and so improve the resulting quality of components. He computes his first serial correlation as 0.585. The critical value from Table 29 is 0.276. So the correlation between successive components is significant.

Numerical calculation

x_i: 69.76, 67.88, 68.28, 68.48, 70.15, 71.25, 69.94, 71.82, 71.27, 68.79, 68.89, 69.70, 69.86, 68.35, 67.61, 67.64, 68.06, 68.72, 69.37, 68.18, 69.35, 69.72, 70.46, 70.94, 69.26, 70.20

$n = 26$, $\sum x_i = 1804.38$, $\bar{x} = 69.40$, $\sum(x_i - \bar{x})^2 = 34.169$

$\sum x_{i+1}.x_i = 125\,242.565$, $\sum x_{i+1}.x_i - \left(\sum x_i\right)^2/n = 19.981$

$$r_1 = \frac{19.981}{34.169} = 0.585$$

The critical value at $\alpha = 0.05$ is about 0.276 [Table 29].
Hence the null hypothesis is rejected; the correlation between successive observations is significant.

Test 65 The turning point test for randomness of fluctuations

Object

To test the null hypothesis that the variations in a series are independent of the order of the observations.

Limitations

It is assumed that the number of observations, n, is greater than 15, and the observations are made under similar conditions.

Method

The number of turning points, i.e. peaks and troughs, in the series is determined and this value forms the test statistic. For large n, it may be assumed to follow a normal distribution with mean $\frac{2}{3}(n-2)$ and variance $(16n-29)/90$. If the test statistic exceeds the critical value, the null hypothesis is rejected.

Example

An investment analyst wishes to examine a time series for a particular investment portfolio. She is especially keen to know if there are any turning points or if the series is effectively random in nature. She calculates her test statistic to be 1.31 which is less than the tabulated value of 1.96 [Table 1]. She concludes that the series is effectively random and no turning points can be detected.

Numerical calculation

p = peak, t = trough, $n = 19$, $\alpha = 0.05$

0.68;	0.34(t);	0.62;	0.73(p);	0.57;
0.32(t);	0.58(p);	0.34(t);	0.59(p);	0.56;
0.49;	0.17(t);	0.30;	0.39;	0.42(p);
0.41(t);	0.46;	0.50;	0.45	

$$\text{Mean} = \frac{2}{3} \times 17 = 11.3, \text{ variance} = \frac{16 \times 19 - 29}{90} = 3.05,$$

standard deviation = 1.75

$$\text{Test statistic} = \left| \frac{9 - 11.3}{1.75} \right| = 1.33$$

The critical value at $\alpha = 0.05$ is 1.96 [Table 1].
Hence the departure from randomness is not significant.

Test 66 The difference sign test for randomness in a sample

Object

To test the null hypothesis that the fluctuations of a sample are independent of the order in the sequence.

Limitations

It is assumed that the number of observations is large and that they have been obtained under similar conditions.

Method

From the sequence of observations a sequence of successive differences is formed. The number of + signs, p, in this derived sequence forms the test statistic.

Let n be the initial sample size. For large n, p may be assumed to follow a normal distribution with mean $(n-1)/2$ and variance $(n+1)/12$. When the test statistic lies in the critical region the null hypothesis is rejected.

Example

A quality engineer suspects that there is some systematic departure from randomness in machined component production lines. He uses the difference sign test for randomness to assess this. His test statistic of 4.54 is for his first sample of size 20 from production line 1. Since this value is greater than the tabulated value of 1.64 from Table 1 he concludes that there is a positive trend in this case. In the other samples from the other production lines he cannot reject the null hypothesis of randomness.

Numerical calculation

$n = 20, \alpha = 0.05$

List	S_1	S_2	S_3	S_4	S_5
p	16	11	10	9	10

$$\text{Mean} = \frac{n-1}{2} = \frac{19}{2} = 9.5, \text{ variance} = \frac{20+1}{12} = 1.75,$$

standard deviation = 1.32

$$p(S_1) = \frac{16 - 9.5 - 0.5}{1.32} = 4.54$$

The critical value at $\alpha = 0.05$ is 1.64 [Table 1].
Reject the null hypothesis in this case.
However, $p(S_2) = 0.76$, $p(S_3) = 0.0$, $p(S_4) = -0.76$, $p(S_5) = 0$.
Do not reject the null hypothesis in these cases, where a positive trend is not indicated.

Test 67 The run test on successive differences for randomness in a sample

Object

To test the null hypothesis that observations in a sample are independent of the order in the sequence.

Limitations

It is necessary that the observations in the sample be obtained under similar conditions.

Method

From the sequence of observations, a sequence of successive differences is formed, i.e. each observation has the preceding one subtracted from it. The number of runs of + and − signs in this sequence of differences, K, provides the test statistic.

Let n be the initial sample size. For $5 \leqslant n \leqslant 40$, critical values of K can be obtained from Table 30. For $n > 40$, K may be assumed to follow a normal distribution with mean $(2n-1)/3$ and variance $(16n-29)/90$. In both cases. when the test statistic lies in the critical region, the null hypothesis is rejected.

Example

A quality engineer tests five production lines for systematic effects. He uses the run test on successive differences. He calculates the number of successive plus or minus signs for each line. He then compares these with the tabulated values of 9 and 17, from Table 30. For line A his number of runs is 7 which is less than the critical value, 9, so he rejects the null hypothesis of randomness. The values of 6 and 19 for lines C and D result in a similar conclusion. The test statistics for lines B and E do not lie in the critical region so he accepts the null hypothesis for these.

Numerical calculation

Lists	A	B	C	D	E
Number (K) of runs (plus and minus)	7	12	6	19	12

$n = 20, \alpha = 0.05$
The critical values are (left) 9 and (right) 17 [Table 30].

For cases A, C and D

$K(\mathrm{A}) = 7$ and $K(\mathrm{C}) = 6$, which are less than 9, and $K(\mathrm{D}) = 19$ which is greater than 17.
Hence reject the null hypothesis.

For cases B and E

Test statistics do not lie in the critical region [Table 30].
Do not reject the null hypothesis.

Test 68 The run test for randomness of two related samples

Object

To test the null hypothesis that the two samples have been randomly selected from the same population.

Limitations

It is assumed that the two samples have been taken under similar conditions and that the observations are independent of each other.

Method

The first sample of n_1 elements are all given a + sign and the second sample of n_2 elements are all given a − sign. The two samples are then merged and arranged in increasing order of magnitude (the allocated signs are to differentiate between the two samples and do not affect their magnitudes). A succession of values with the same sign, i.e. from the same sample, is called a run. The number of runs (K) of the combined samples is found and is used to calculate the test statistic, Z. For n_1 and $n_2 \geqslant 10$,

$$Z = \frac{K - \mu_K + \frac{1}{2}}{\sigma_K}$$

can be compared with the standard normal distribution: here

$$\mu_K = \frac{2n_1n_2}{n_1 + n_2} + 1 \quad \text{and} \quad \sigma_K^2 = \frac{2n_1n_2(2n_1n_2 - n_1 - n_2)}{(n_1 + n_2)^2 \cdot (n_1 + n_2 - 1)}.$$

When the test statistic lies in the critical region, reject the null hypothesis.

Example

A maintenance programme has been conducted on a plastic forming component production line. The supervisor responsible for the line wants to ensure that the maintenance has not altered the machine settings and so she performs the run test for randomness of two related samples. She collects two samples from the line, one before the maintenance and one after. The test statistic value is 0.23 which is outside the critical value of ±1.96. She concludes that the production line is running as usual.

Numerical calculation

$n_1 = 10, n_2 = 10, K = 11, \alpha = 0.05$
Sample S_1: 26.3, 28.6, 25.4, 29.2, 27.6, 25.6, 26.4, 27.7, 28.2, 29.0
Sample S_2: 28.5, 30.0, 28.8. 25.3, 28.4, 26.5, 27.2, 29.3, 26.2, 27.5

S_1 and S_2 are merged and arranged in increasing order of magnitude, and signs are allocated to obtain the number of runs K:

$- \; + \; + \; - \; + \; + \; - \; - \; - \; + \; + \; + \; - \; - \; + \; - \; + \; + \; - \; -$

$$\mu_K = \frac{2 \times 10 \times 10}{10 + 10} + 1 = \frac{200}{20} + 1 = 11$$

$$\sigma_K^2 = \frac{2 \times 10 \times 10(2 \times 10 \times 10 - 10 - 10)}{(10 + 10)^2(10 + 10 - 1)} = 4.74, \quad \sigma_K = 2.18$$

$Z = \dfrac{11 - 11 + \frac{1}{2}}{2.18} = 0.23$. Critical value at $\alpha = 0.05$ is 1.96 [Table 1].

Hence do not reject the hypothesis.

Test 69 The run test for randomness in a sample

Object

To test the significance of the order of the observations in a sample.

Limitations

It is necessary that the observations in the sample be obtained under similar conditions.

Method

All the observations in the sample larger than the median value are given a + sign and those below the median are given a − sign. If there is an odd number of observations then the median observation is ignored. This ensures that the number of + signs (n) is equal to the number of − signs. A succession of values with the same sign is called a run and the number of runs, K, of the sample in the order of selection is found. This forms the test statistic.

For $n > 30$, this test statistic can be compared with a normal distribution with mean $n+1$ and variance $\frac{1}{2}n(2n-2)/(2n-1)$. The test may be one- or two-tailed depending on whether we wish to test if K is too high, too low or possibly both.

For $n < 30$, critical values for K are provided in Table 31. In both cases the null hypothesis that the observations in the sample occurred in a random order is rejected if the test statistic lies in the critical region.

Example

A quality control engineer has two similar processes, which produce dual threaded nuts. He suspects that there is some intermittent fault on atleast one process and so decides to test for randomness using the run test for randomness. In his first sample, from process A, he calculates the number of runs of the same sign to be 6. For his second process, B, he calculates the number of runs to be 11. The critical values are 9 and 19, from Table 31. Since for the process A, 6 is in the critical region, his suspicions for this process are well founded. Process B shows no departure from randomness.

Numerical calculation

$n_1 = n_2 = 13$

Sample A

81.02, 80.08, 80.05, 79.70, 79.13, 77.09, 80.09,
(+) (−) (−) (−) (−) (−) (−)
79.40, 80.56, 80.97, 80.17, 81.35, 79.64, 80.82, 81.26,
(−) (+) (+) (+) (+) (−) (+) (+)
80.75, 80.74, 81.59, 80.14, 80.75, 81.01, 79.09,
(+) (+) (+) (+) (+) (+) (−)
78.73, 78.45, 79.56, 79.80
(−) (−) (−) (−)

Median value = 80.12 and number of runs = 6.

Sample B

69.76,	67.88,	68.28,	68.48,	70.15,	71.25,	69.94,
(+)	(−)	(−)	(−)	(+)	(+)	(+)
71.82,	71.27,	69.70,	68.89,	69.24,	69.86,	68.35,
(+)	(+)	(+)	(−)	(−)	(+)	(−)
67.61,	67.64,	68.06,	68.72,	69.37,	68.18,	69.35,
(−)	(−)	(−)	(−)	(+)	(−)	(−)
69.72,	70.46,	70.94,	69.26,	70.20		
(+)	(+)	(+)	(−)	(+)		

Median value = 69.36 and number of runs = 11.
The critical values at $\alpha = 0.10$ are (lower) 9 and (upper) 19 [Table 31].
For Sample A number of runs $K = 6$ lies in the critical region. Hence reject the null hypothesis (i.e. the fluctuation is not random).
For Sample B number of runs $K = 11$ does not lie in the critical region.
Do not reject the null hypothesis (i.e. the fluctuation may be considered to be random).

Test 70 The Wilcoxon–Mann–Whitney rank sum test for the randomness of signs

Object

To test that the occurrence of + and − signs in a sequence is random.

Limitations

This is a distribution-free test, applicable if the observations are random and independent and the two frequency distributions are continuous.

Method

Let n_1 be the number of + or − signs, whichever is the larger, n_2 be the number of opposite signs and $N = n_1 + n_2$. From the integers describing the natural order of the signs, the rank sum R of the smallest number of signs is determined. The value $R' = n_2(N + 1) - R$ is calculated. The smaller of R and R' is used as the test statistic. If it is less than the critical value obtained from Table 21 the null hypothesis of random + and − signs is rejected.

Example

A simple fuel monitoring system has a target fuel usage level and fuel use is determined at regular intervals. If the fuel use is higher or lower than the target value then a plus or minus sign is recorded. Departures from target on either side would signal a potential problem. An energy monitoring officer has recorded some data and uses the Wilcoxon–Mann–Witney rank sum test for randomness. He obtains a minimum rank sum of 29 and, since this lies in the critical region (Table 21), he concludes that he has a fuel usage problem.

Numerical calculation

Successive observations in a sequence are coded with a plus or minus sign:

1	2	3	4	5	6	7	8	9	10	11	12	13	14
+	+	+	−	+	+	+	+	−	−	−	+	−	−

$n_1 = 8$, $n_2 = 6$ (minus signs), $N = 14$
Rank sum of minus signs $= 4 + 9 + 10 + 11 + 13 + 14 = 61$
$R' = 6(14 + 1) - 61 = 29$
The critical value at $\alpha = 0.025$ is 29 [Table 21].
Reject the null hypothesis; alternatively, the experiment could be repeated.

Test 71 The rank correlation test for randomness of a sample

Object

To test that the fluctuations in a sample have a random nature. This test may be used to test the elements of a time series for the presence of a trend.

Limitations

This is a distribution-free test, applicable if the observations occur in a natural sequence and have been obtained under similar or comparable conditions. It is sensitive to the occurrence of a positive or negative trend, and relatively insensitive to the occurrence of sudden jumps.

Method

The observations are ranked in increasing order of magnitude R_i. The correlation between these rank and the integers representing the natural order of the observations is then calculated. This can be tested using the Spearman rank correlation test (Test 58) or the Kendall rank correlation test (Test 59). If the sample is larger than the T statistic T can be compared with the critical value of the normal distribution.

Example

A merchandising manager observes the sales of a particular item of clothing across all her stores. She is looking for a discernable trend so that she can be pre-emptive of stock challenges. She produces a Spearman rank correlation between the natural order and the sorted data order of 0.771. Her T statistic is 3.36 which is in the critical region. She thus rejects the null hypothesis of randomness and is able to adjust production levels to account for this trend.

Numerical calculation

Order (x_i)	1	2	3	4	5	6	7	8	9	10
Obs.	98	101	110	105	99	106	104	109	100	102
Rank (y_i)	1	4	10	7	2	8	6	9	3	5

Order (x_i)	11	12	13	14	15	16	17	18	19	20
Obs.	119	123	118	116	122	130	115	124	127	114
Rank (y_i)	15	17	14	13	16	20	12	18	19	11

$$\sum(x_i - y_i)^2 = 304 = R$$

$$r_R = 1 - \frac{6R}{n(n^2-1)} = 0.771$$

$$T = \frac{6R - n(n^2-1)}{n(n+1)\sqrt{n-1}} = -3.36$$

The critical value at $\alpha = 0.05$ is 1.96 [Table 1].
The calculated value is greater than the critical value.
Reject the null hypothesis.

Test 72 The Wilcoxon–Wilcox test for comparison of multiple treatments of a series of subjects

Object

To compare the significance of the difference in response for K treatments applied to n subjects.

Limitations

It is assumed that a subject's response to one treatment is not affected by the same subject's response to another treatment; and that the response distribution for each subject is continuous.

Method

The data are represented by a table of n rows and K columns. The rank numbers $1, 2, \ldots, K$ are assigned to each row and then the sum of the rank numbers for each column, $R_j (j = 1, 2, \ldots, K)$ is determined. A pair of treatments, say p and q, can now be compared by using as test statistic $|R_p - R_q|$. If this exceeds the critical value obtained from Table 32 the null hypothesis of equal effects of the p and q treatments is rejected.

Example

Six different ice cream flavours are compared by six tasters who assign a score (1 to 25) to each flavour. The food technologist wishes to compare each flavour with the others and uses the Wilcoxon–Wilcox test of multiple treatments. She finds that the rank sum difference for the flavours comparisons A–E, A–F and D–F are significant.

Numerical calculation

Rank sums

	Sample					
Serial no.	A	B	C	D	E	F
1	1	5	3	2	4	6
2	1	3	6	2	4	5
3	2	3	4	1	5	6
4	1	4	3	2	6	5
5	2	5	3	1	4	6
6	1	3	6	2	4	5
Rank sum	8	23	25	10	27	33

Rank sum differences $|R_p - Rq|$

	D	B	C	E	F
A 8	2	15	17	19*	25*
D 10		13	15	17	23*
B 23			2	4	10
C 25				2	8
E 27					6

* Exceeds critical value.

$K = 6, n = 6, \alpha = 0.05$, critical value $= 18.5$ [Table 32].

Test 73 Friedman's test for multiple treatment of a series of subjects

Object

To investigate the significance of the differences in response for K treatments applied to n subjects.

Limitations

It is assumed that a subject's response to one treatment is not affected by the same subject's response to another treatment; and that the response distribution for each subject is continuous.

Method

The data can be represented by a table of n rows and K columns. In each row the rank numbers $1, 2, \ldots, K$ are assigned in order of increasing value. For each of the K columns the rank sum $R_j (j = 1, 2, \ldots, K)$ is determined.

The test statistic is

$$G = \frac{12}{nK(K+1)} \sum_{j=1}^{K} R_j^2 - 3n(K+1).$$

If this exceeds the critical χ^2 value obtained from Table 5 with $K-1$ degrees of freedom, the null hypothesis that the effects of the K treatments are all the same is rejected.

If ties occur in the ranking procedure one has to assign the average rank member for each series of equal results. In this case the test statistic becomes

$$G = \frac{12(K-1)S}{nK^3 - D}$$

where $S = \sum_{j=1}^{K} (R_j - \bar{R})^2$ and $D = \sum f_i t_i^3$.

Example

Four different newspaper advertisement styles are compared to see if they produce the same effect on a panel of viewers/consumers. The different styles relate to size and position. There are 15 panel members and they rank each advertisement. The test statistic produced by this procedure is 12.51. The critical value from Table 5 is 7.81. So we conclude that the advertisement styles are not equally effective.

Numerical calculation

t_i is the size of the ith group of equal observations.

$n = 15, K = 4, \bar{R} = \dfrac{n(K+1)}{2}$

Rank numbers (showing many ties)

Rows (n)	Columns (K) c_1	c_2	c_3	c_4
1	3.5	3.5	1.5	1.5
2	4.0	2.0	2.0	2.0
3	1.5	3.5	2.5	2.5
4	3.5	3.5	1.5	1.5
5	3.0	3.0	3.0	1.0
6	3.0	3.0	1.0	3.0
7	3.5	1.5	3.5	1.5
8	2.5	2.5	2.5	2.5
9	3.0	3.0	1.0	3.0
10	2.5	2.5	2.5	2.5
11	3.5	1.5	3.5	1.5
12	4.0	2.0	2.0	2.0
13	2.5	2.5	2.5	2.5
14	3.0	3.0	3.0	1.0
15	4.0	2.0	3.0	1.0
R_j	47	39	35	29
$\bar{R}$	37.5	37.5	37.5	37.5
$R_j - \bar{R}$	+9.5	+1.5	−2.5	−8.5

$$S = \sum (R_j - \bar{R})^2 = 171$$

Here 1, 2, 3 and 4 are the size of the groups of equal observations and $D = \sum f_i t_i^3$.

t_i	f_i	$f_i t_i$	$f_i t_i^3$
1	7	7	7
2	10	20	80
3	7	21	189
4	3	12	192
Total		60	468

Hence $D = 468$

$$G = \frac{12 \times (4-1) \times 171}{15 \times 4^3 - 468} = 12.51$$

The critical value is $\chi^2_{3;005} = 7.81$ [Table 5].
Since $G > 7.81$, reject the null hypothesis.

Test 74 The rank correlation test for agreement in multiple judgements

Object

To investigate the significance of the correlation between n series of rank numbers, assigned by n members of a committee to K subjects.

Limitations

This test can be applied if the judges decide independently and if the subjects show obvious differences in the quality being judged.

Method

Let n judges give rank numbers to K subjects.

Compute $S = nK(K^2 - 1)/12$ and $S_D =$ the sum of squares of the differences between subjects' mean ranks and the overall mean rank. Let

$$D_1 = \frac{S_D}{n_1}, \;\; D_2 = S - D_1, \;\; S_1^2 = \frac{D_1}{K-1}, \;\; S_2^2 = \frac{D_2}{K(n-1)}.$$

The test statistic is $F = S_1^2/S_2^2$ which follows the F-distribution with $(K-1, K(n-1))$ degrees of freedom. If this exceeds the critical value obtained from Table 3, the null hypothesis of agreement between the judgements is rejected.

Example

A wine tasting panel is selected by asking a number of questions and also by tasting assessment. In one assessment three judges are compared for agreement. One of the judges is an expert taster. Ten wines are taken and the judges are asked to rank them on a particular taste criterion. Are the three judges consistent? The test statistic, F is 0.60,which is less than the tabulated value of 2.39. So the new panel members can be recruited.

Numerical calculation

$n = 3, K = 10, \nu_1 = K - 1 = 9, \nu_2 = K(n-1) = 20$

	Rank number										
	A	B	C	D	E	F	G	H	I	J	Total
Judge 1	1	2	3	4	5	6	7	8	9	10	55
Judge 2	7	10	4	1	6	8	9	5	2	3	55
Judge 3	9	6	10	3	5	4	7	8	2	1	55
Total score	17	18	17	8	16	18	23	21	13	14	165
Mean	16.5	16.5	16.5	16.5	16.5	16.5	16.5	16.5	16.5	16.5	165
Difference	0.5	1.5	0.5	−8.5	−0.5	1.5	6.5	4.5	−3.5	−2.5	

$$S = \frac{3 \times 10(100-1)}{12} = 247.5, \quad S_D = 158.50,$$

$$D_1 = \frac{158.50}{3} = 52.83, \quad D_2 = S - D_1 = 247.50 - 52.83 = 194.67,$$

$$S_1^2 = \frac{52.83}{9} = 5.87, \quad S_2^2 = \frac{194.67}{10 \times 2} = \frac{194.67}{20} = 9.73$$

$$F = S_1^2/S_2^2 = \frac{5.87}{9.73} = 0.60$$

Critical value $F_{9;\,20;\,0.05} = 2.39$ [Table 3].
Do not reject the null hypothesis.

Test 75 A test for the continuous distribution of a random variable

Object

To test a model for the distribution of a random variable of the continuous type.

Limitations

This test is applicable if some known continuous distribution function is being tested. A partition of the random values into different sets must be available using the closed interval [0.1].

Method

Let $F(W)$ be the distribution function of W which we want to test. The null hypothesis is

$$H_0\colon F(W) = F_0(W)$$

where $F_0(W)$ is some known continuous distribution function.

The test is based on the χ^2 statistic. In order to use this, we must partition the set of possible values of W into k (not necessarily equal) sets. Partition the interval $[0, 1]$ into k sets such that $0 = b_0 < \cdots < b_k = 1$. Let $a_i = F_0^{-1}(b_i)$, $i = 1, 2, \ldots, k-1$, $A_1 = [-\alpha, a_1]$, $A_i = [-a_{i-1}, a_i]$, for $i = 2, 3, \ldots, k-1$ and $A_k = (a_{k-1}, \alpha)$; $p_i = P(W \in A_i)$, $i = 1, 2, \ldots, k$. Let Y_i denote the number of times the observed value of W belongs to A_i, $i = 1, 2, \ldots, k$ in n independent repetitions of the experiment. Then $Y_1, Y_2, \ldots, Y_k$ have a multinomial distribution with parameters n, $p_1, p_2, \ldots, p_k$. Let $\pi_i = P(W \in A_i)$ when the distribution function of W is $F_0(W)$.

Then we test the hypothesis:

$$H_0^*\colon p_i = \pi_i, \quad i = 1, 2, \ldots, k.$$

H_0^* is rejected if the observed value of the χ^2 statistic

$$Q_{k-1} = \sum_{i=1}^{k-1} \frac{(Y_i - n\pi_i)^2}{n\pi_i}$$

is at least as great as C, where C is selected to yield the desired significance level.

Example

A continuous distribution is tested by calculating Q_9 which follows approximately a chi-squared distribution. The value of 4.0 is compared with 16.92 from Table 5. Since the calculated value is not in the critical region, the null hypothesis that the data follows the given continuous distribution is accepted.

Numerical calculation

Let W denote the outcome of a random experiment. Let $F(W)$ denote the distribution function of W and let

$$F_0(W) = \begin{cases} 0, & W < -1 \\ \frac{1}{2}(W^3 + 1), & -1 \leqslant W < 1 \\ 1, & W \geqslant 1. \end{cases}$$

The interval $[-1, 1]$ can be partitioned into 10 sets of equal probability with the point $b_i = i/10$, $i = 0, 1, \ldots, 10$.

If $a_i = F^{-1}(b_i) = (2b_i - 1)^{\frac{1}{3}}$, $i = 1, 2, \ldots, 9$ then the sets $A_1 = [-1, a_1]$, $A_2 = [a_1, a_2], \ldots, A_{10} = [A_9, 1]$ will each have probability 0.1. If the random sample of size $n = 50$ is observed then $n\pi_i = 50 \times 0.1 = 5.0$. Let the summary of the 50 observed values be

$$A_1 = 6, A_2 = 4, A_3 = 5, A_4 = 6, A_5 = 4, A_6 = 4, A_7 = 6, A_8 = 8, A_9 = 3, A_{10} = 4.$$

Then the calculated value of Q_9 is

$$Q_9 = \frac{(6-5)^2}{5} + \frac{(4-5)^2}{5} + \cdots + \frac{(4-5)^2}{5} = 4.0.$$

Critical value $\chi^2_{9;0.05} = 16.92$ [Table 5].
Hence do not reject the null hypothesis.

Test 76 A test for the equality of multinomial distributions

Object

To test the equality of h independent multinomial distributions.

Limitations

If p_i is the probability of an item being assigned to the ith class, then this test is applicable if y_{ij} is the number of items occurring in the class associated with p_i.

Method

Let $p_{ij} = P(A_i), i = 1, 2, \ldots, k; j = 1, 2, \ldots, h$. It is required to test

$$H_0\colon p_{i1} = p_{i2} = \cdots = p_{ih} = p_i, \quad i = 1, 2, \ldots, k.$$

Carry out the jth experiment n_j times, making sure that the n_j instances are independent, and let $Y_{1j}, Y_{2j}, \ldots, Y_{kj}$ denote the frequencies of the respective events $A_1, A_2, \ldots, A_k$. Then

$$Q = \sum_{j=1}^{h} \sum_{i=1}^{k} \frac{(Y_{ij} - n_j p_{ij})^2}{n_j p_{ij}}$$

has an approximate χ^2-distribution with $h(k-1)$ degrees of freedom. Under H_0 we estimate $k-1$ probabilities from

$$\hat{p}_i = \frac{\sum_{j=1}^{h} Y_{ij}}{\sum_{j=1}^{h} n_j}, \quad i = 1, 2, \ldots, k-1;$$

the estimate of p_k then follows from $\hat{p}_k = 1 - \sum_{i=1}^{k-1} \hat{p}_i$. Then

$$Q = \sum_{j=1}^{h} \sum_{i=1}^{k} \frac{(Y_{ij} - n_j \hat{p}_i)^2}{n_j \hat{p}_i}$$

has an approximate χ^2-distribution with

$$h(k-1) - (k-1) = (h-1)(k-1)$$

degrees of freedom.

Example

An electronic allocation of visual stimuli to one of five categories, or grades ensures that the allocations are equally likely and not subject to any bias effects. An experiment to allocate 50 stimuli to 5 grades is repeated once. Are the allocations equally likely? The computed Q statistic of 5.18 is less than the tabulated value of 9.488 (Table 5) so there is no justification to suspect unequal allocation probabilities.

Numerical calculation

	Grade					
Group	A_1	A_2	A_3	A_4	A_5	Total
1	8	13	16	10	3	50
2	4	9	14	16	7	50

$n = 50$

$$P(A_1) = \frac{8+4}{100} = 0.12, P(A_2) = 0.22, P(A_3) = 0.30$$

$$P(A_4) = 0.26, P(A_5) = 0.10$$

Thus we have estimates of $n_1P_{i1} = 6$, $n_2P_{i2} = 11$, $n_3P_{i3} = 15$, $n_4P_{i4} = 13$ and $n_5P_{i5} = 5$, respectively.
Hence the computed value of Q is:

$$Q = \frac{(8-6)^2}{6} + \frac{(13-11)^2}{11} + \frac{(16-15)^2}{15} + \frac{(10-13)^2}{13} + \frac{(3-5)^2}{5}$$
$$+ \frac{(4-6)^2}{6} + \frac{(9-11)^2}{11} + \frac{(14-15)^2}{15} + \frac{(16-13)^2}{13} + \frac{(7-5)^2}{5}$$
$$= 5.18$$

The critical value is $\chi^2_{4;\,005} = 9.488$ [Table 5].
The calculated value is less than the critical value. Do not reject the null hypothesis.

Test 77 *F*-test for non-additivity

Object

To test for non-additivity in a two-way classification.

Limitations

This test is applicable if the observations are independently and normally distributed with constant variance.

Method

In the two-way classification with one observation per cell (fixed effects model), we assume additivity (absence of interaction effects). In the case of any doubt about this additivity, Tukey proposed a test under the following set-up:

$$Y_{ij} = \mu + \alpha_i + \beta_j + \lambda\alpha_i\beta_j + e_{ij}$$

subject to the conditions that

$$\sum_i \alpha_i = \sum_j \beta_j = 0$$

and that the e_{ij} are independently $N(0, \sigma^2)$. Under this set-up, the interaction effect is represented by $\lambda\alpha_i\beta_j$, where

$$\sum_{\substack{i \\ \text{all } j}} \lambda\alpha_i\beta_j = \sum_{\substack{j \\ \text{all } i}} \lambda\alpha_i\beta_j = 0.$$

A test for non-additivity is obtained by a test for H_0: $\lambda = 0$ or equivalently by a test H_0: $E(Y_{ij}) = \mu + \alpha_i + \beta_j$ under this set-up. But this set-up does not conform to the Gauss–Markov model for $E(Y_{ij})$ which are not linear in the parameter μ, α_i, β_j and λ. A set of unbiased estimators for, μ, α_i and β_j are:

$$\mu^* = Y_{00}, \quad \alpha_i^* = Y_{i0} - Y_{00}, \quad \beta_j^* = Y_{0j} - Y_{00}.$$

The least squares (unbiased) estimator of λ is obtained by minimizing

$$s_{\mathrm{E}}^2 = \sum_i \sum_j (Y_{ij} - \mu - \alpha_i - \beta_j - \lambda\alpha_i\beta_j)^2$$

with respect to λ under the assumption that α_i and β_j are known. Thus

$$\lambda^* = \frac{\sum_i \sum_j \alpha_i\beta_j Y_{ij}}{\sum_i \alpha_i^2 \sum_j \beta_j^2}.$$

Then the sum of squares due to interaction, i.e. due to λ^*, is given by

$$s^2_{\lambda^*} = \frac{\left[\sum_i \sum_j \alpha_i \beta_j Y_{ij}\right]^2}{\sum_i \alpha_i^2 \sum_j \beta_j^2}$$

with l degrees of freedom. The sum of squares due to non-additivity is given by

$$s^2_{\mathrm{N}} = \frac{\left[\sum_i \sum_j \alpha_i^* \beta_j^* Y_{ij}\right]^2}{\sum_i \alpha_i^{*2} \sum_j \beta_j^{*2}}.$$

For all given α_i^*, β_j^*, for all i,j, we have that $s^2_{\mathrm{N}}/\sigma^2$ and $(s^2_{\mathrm{E}} - s^2_{\mathrm{N}})/\sigma^2 = s^2_{\mathrm{R}}$ are independent and have χ^2-distribution with 1 and $(p-1)(q-1)-1$ degrees of freedom, respectively.

We reject H_0: $\lambda = 0$ at level α if the variance ratio for non-additivity is too large, i.e. if

$$[(p-1)(q-1)-1]\frac{s^2_{\mathrm{N}}}{s^2_{\mathrm{R}}} > F_{1,(p-1)(q-1)-1;\alpha}$$

and fail to reject otherwise.

Example

A thermal bond is tested to assess whether the resultant strength of the bond is the result of the combination of the main effects of temperature and pressure only. That is, no temperature/pressure interaction exists. There are four levels of temperature and three levels of pressure. The F test statistic for non-additivity is 0.2236 which is compared with the critical tabulated value of 6.61 [Table 3]. Since the calculated F is less than the critical value the assumption of no interaction is upheld.

Numerical calculation

i \ j	1	2	3	4	Y_{i0}	$\bar{Y}_{i0}$
1	14	2	1	2	19	4.75
2	2	0	2	2	6	1.5
3	2	1	5	0	8	2
Y_{0j}	18	3	8	4	33	
$\bar{Y}_{0j}$	6	1	2.7	1.33		

$$\mu = Y_{00} = \frac{33}{12} = 2.75$$

$$\alpha_1^* = 19 - 2.75 = 16.25, \alpha_2^* = 3.25, \alpha_3^* = 5.25$$

$$\beta_1^* = 18 - 2.75 = 15.25, \beta_2^* = 0.25, \beta_3^* = 5.25, \beta_4^* = 1.25$$

$$\lambda^* = \frac{4023.75}{79\,229.788} = 0.05079, s_{\mathrm{E}}^2 = 4568.38, s_{\mathrm{N}}^2 = 204.35$$

Let $\sigma^2 = 16$, then $\dfrac{s_{\mathrm{E}}^2}{\sigma^2} = 285.52$ and $\dfrac{s_{\mathrm{N}}^2}{\sigma^2} = 12.77$, $s_{\mathrm{R}}^2 = 272.75$.

Hence $F = \dfrac{12.77/1}{285.52/5} = 0.2236$.

Critical value $F_{1.5;\,0.52} = 6.61$ [Table 3].

We do not reject the null hypothesis $\lambda = 0$.

Test 78 *F*-test for testing main effects and interaction effects in a two-way classification

Object

To test the main effects and interaction effects for the case of a two-way classification with an equal number of observations per cell.

Limitations

This test is applicable if the error in different measurements is normally distributed; if the relative size of these errors is unrelated to any factor of the experiment; and if the different measurements themselves are independent.

Method

Suppose we have n observations per cell of the two-way table, the observations being Y_{ijk}, $i = 1, 2, \ldots, p$ (level of A); $j = 1, 2, \ldots, q$ (level of B) and $k = 1, 2, \ldots, r$. We use the model:

$$Y_{ijk} = \mu + \alpha_i + \beta_j + (\alpha\beta)_{ij} + e_{ijk}$$

subject to the conditions that

$$\sum_i \alpha_i = \sum_j \beta_j = \sum_{\substack{j \\ \text{all } j}} (\alpha\beta)_{ij} = \sum_{\substack{i \\ \text{all } i}} (\alpha\beta)_{ij} = 0$$

and that the e_{ij} are independently $N(0, \sigma^2)$. Here $(\alpha\beta)_{ij}$ is the interaction effect due to simultaneous occurrence of the ith level of A and the jth level of B. We are interested in testing:

$$\begin{aligned} &H_{AB}\text{: all } (\alpha\beta)_{ij} = 0, \\ &H_A\text{: all } \alpha_i = 0, \\ &H_B\text{: all } \beta_j = 0. \end{aligned}$$

Under the present set-up, the sum of squares due to the residual is given by

$$s_{\mathrm{E}}^2 = \sum_i \sum_j \sum_k (Y_{ijk} - Y_{ij0})^2,$$

with $rpq - pjq$ degrees of freedom, and the interaction sum of squares due to H_{AB} is

$$r \sum_i \sum_j (\widehat{\alpha\beta})_{ij}^2,$$

with $(p-1)(q-1)$ degrees of freedom, where

$$(\widehat{\alpha\beta})_{ij} = Y_{ij0} - Y_{i00} - Y_{0j0} + Y_{000}$$

and this is also called the sum of squares due to the interaction effects.

Denoting the interaction and error mean squares by $\bar{s}^2_{AB}$ and $\bar{s}^2_{\mathrm{E}}$ respectively. The null hypothesis H_{AB} is tested at the α level of significance by rejecting H_{AB} if

$$\frac{\bar{s}^2_{AB}}{\bar{s}^2_{\mathrm{E}}} > F_{(p-1)(q-1),\, pq(r-1);\alpha}$$

and failing to reject it otherwise.

For testing H_A: $a_i = \sigma$ for all i, the restricted residual sum of squares is

$$\begin{aligned} s^2_{\mathrm{I}} &= \sum_i \sum_j \sum_k (Y_{ijk} - Y_{ij0} + Y_{i00} - Y_{000})^2 \\ &= s^2_{\mathrm{E}} + rq \sum_i (Y_{i00} - Y_{000})^2, \end{aligned}$$

with $rpq - pq + p - 1$ degrees of freedom, and

$$s^2_A = rq \sum_i (Y_{i00} - Y_{000})^2,$$

with $p-1$ degrees of freedom. With notation analogous to that for the test for H_{AB}, the test for H_A is then performed at level α by rejecting H_A if

$$\frac{\bar{s}^2_A}{\bar{s}^2_{\mathrm{E}}} > F_{(p-1),\, pq(r-1);\alpha}$$

and failing to reject it otherwise. The test for H_B is similar.

Example

An experiment is conducted in which a crop yield is compared for three different levels of pesticide spray and three different levels of anti-fungal seed treatment. There are four replications of the experiment at each level combination. Do the different levels of pesticide spray and anti-fungal treatment effect crop yield and is there a significant interaction? The ANOVA table yields F ratios that are all below the appropriate F value from Table 3 so the experiment has yielded no significant effects and the experimenter needs to find more successful treatments.

Numerical calculation

		B	
A	I	II	III
1	95	60	86
	85	90	77
	74	80	75
	74	70	70
2	90	89	83
	80	90	70
	92	91	75
	82	86	72
3	70	68	74
	80	73	86
	85	78	91
	85	93	89

Table of means

	$\bar{Y}_{ij}$			$\bar{Y}_{i..}$
1	82	75	77	78.0
2	86	89	75	83.3
3	80	78	85	81.0
				$\bar{Y}_{...}$
$\bar{Y}_{.j.}$	82.7	80.7	79.0	80.8

$$s_A^2 = 3 \times 4 \times \sum_i (\bar{Y}_{i..} - \bar{Y}_{...})^2 = 3 \times 4 \times 14.13 = 169.56$$

$$s_B^2 = 3 \times 4 \times \sum_j (\bar{Y}_{.j.} - \bar{Y}_{...})^2 = 12 \times 6.86 = 82.32$$

$$s_{AB}^2 = 4 \sum_i \sum_j (\bar{Y}_{ij.} - \bar{Y}_{i..} - \bar{Y}_{.j.} + \bar{Y}_{...})^2 = 4 \times 140.45 = 561.80$$

$$s_{\mathrm{E}}^2 = \sum_i \sum_j \sum_k (Y_{ijk} - \bar{Y}_{ij.})^2 = 1830.0$$

ANOVA table

Source	SS	DF	MS	*F* ratio
A	169.56	2	84.78	1.25
B	82.32	2	41.16	0.61
AB	561.80	4	140.45	2.07
Error	1830.00	27	67.78	

Critical values $F_{2,\,27}(0.05) = 3.35$ [Table 3],
$F_{4,\,27}(0.05) = 2.73$ [Table 3].

Hence we do not reject any of the three hypotheses.

Test 79 *F*-test for testing main effects in a two-way classification

Object

To test the main effects in the case of a two-way classification with unequal numbers of observations per cell.

Limitations

This test is applicable if the error in different measurements is normally distributed; if the relative size of these errors is unrelated to any factor of the experiment; and if the different measurements themselves are independent.

Method

We consider the case of testing the null hypothesis

$$H_A\colon \alpha_i = 0 \quad \text{for all } i \quad \text{and} \quad H_B\colon \beta_j = 0 \quad \text{for all } j$$

under additivity. Under H_A, the model is:

$$Y_{ijk} = \mu + \beta_j + e_{ijk},$$

with the e_{ijk} independently $N(0, \sigma^2)$. The residual sum of squares (SS) under H_A is

$$s_2^2 = \sum_i \sum_j \sum_k Y_{ijk}^2 - \sum_j C_j^2 / n_{.j.}$$

with $n-q$ degrees of freedom, where $n_{.j.}(\mu+\beta_j) + \sum_i n_{ij}\alpha_i = C_j$ and n_{ij} is the number of observations in the (i,j)th cell and $\sum_j n_{ij} = n_{i.}$ and $\sum_i n_{ij} = n_{.j.}$ the adjusted SS due to A is

$$\mathrm{SS}_{A^*} = s_2^2 - s_1^2 = \sum_i \left(R_i - \sum_j p_{ij} C_j \right) \hat{\alpha}_i$$

with $p-1$ degrees of freedom, where $n_{i.}(\mu + \alpha_i) + \sum_j n_{ij}\beta_j = R_i, p_{ij} = n_{ij}/n_{.j}$.

Under additivity, the test statistic for H_A is

$$\frac{\mathrm{SS}_{A^*}}{s_1^2} \frac{n-p-q+1}{p-1},$$

which, under H_A, has the F-distribution with $(p-1, n-p-q+1)$ degrees of freedom. Similarly, the test statistic for H_B is

$$\frac{\mathrm{SS}_{B^*}}{s_1^2} \frac{n-p-q+1}{q-1},$$

which, under H_B, has the F-distribution with $(q-1, n-p-q+1)$ degrees of freedom; where $SS_{B*} = \sum_j (C_j - \sum_i q_{ij} R_i)\hat{\beta}_j$ is the adjusted SS due to B, with $q-1$ degrees of freedom.

Example

Three different chelating methods (A) are used on three grades of vitamin supplement (B). The availability of vitamin is tested by a standard timed-release method. Since some of the tests failed there are unequal cell numbers. An appropriate analysis of variance is conducted, so that the sums of squares are adjusted accordingly. Here chelating method produce significantly different results but no interaction is indicated. However, Grade of vitamin has indicated no differences.

Numerical calculation

	A			
B	1	2	3	Total
1	88 (172) 84 [0.2500]	22 26 (71) 23 [0.4286]	60 (126) 66 [0.2857]	369
2	108 98 (308) 102 [0.3750]	10 (34) 24 [0.2857]	82 54 (196) 60 [0.4286]	538
3	108 80 (276) 88 [0.3750]	20 (36) 16 [0.2857]	50 (82) 32 [0.2857]	394
Total	756	141	404	1301

Note

1. Values in parentheses are the totals.
2. Values in brackets are the ratio of the number of observations divided by the column total number of observations, e.g. the first column has $2/8 = 0.25$.

$T = 1301$, and $T_2 =$ observation sum of squares $= 100\,021$

$$\text{CF (correction factor)} = \frac{T^2}{N} = 76\,936.41$$

$$\text{Total SS} = T_2 - \frac{T^2}{N} = 23\,084.59$$

SS between cells $= \frac{1}{2}(172)^2 + \frac{1}{3}(71)^2 + \cdots + \frac{1}{2}(82)^2 - \text{CF} = 21\,880.59$
SS within cells (error) = total SS − SS between cells = 1204.00
SS_A unadjusted $= \frac{1}{8}(756)^2 + \frac{1}{7}(141)^2 + \frac{1}{7}(404)^2 - \text{CF} = 20\,662.30$
SS_B unadjusted $= \frac{1}{7}(369)^2 + \frac{1}{8}(538)^2 + \frac{1}{7}(394)^2 - \text{CF} = 872.23$

$$C_{11} = 7 - 2(0.2500) - 3(0.4286) - 2(0.2857) = 4.6428$$

$$C_{12} = -5.0178, Q_1 = 369 - 756(0.2500) - 141(0.4286) - 404(0.2857) = 4.145$$

$$Q_2 = 41.062, Q_3 = -45.2065, \hat{\alpha}_1 = 0.8341, \hat{\alpha}_2 = 5.4146, \hat{\alpha}_3 = -6.2487$$

$$\text{SS}_B \text{ adjusted} = Q_1\hat{\alpha}_1 + Q_2\hat{\alpha}_2 + Q_3\hat{\alpha}_3 = 508.27$$

$$\text{SS}_A \text{ adjusted} = \text{SS}_B \text{ adjusted} + \text{SS}_A \text{ unadjusted} - \text{SS}_B \text{ unadjusted} = 20\,298.34$$

$$\text{SS interaction} = \text{SS between cells} - \text{SS}_B \text{ adjusted} - \text{SS}_A \text{ unadjusted} = 710.02$$

ANOVA table

Source	DF	SS	MS	F ratio
SSA adjusted	2	20 298.34	10 149.17	109.58
SSB adjusted	2	508.27	254.14	2.744
Interaction AB	4	710.02	177.50	1.92
Error	13	1 204.00	92.62	

Critical values $F_{2,13;\,0.05} = 3.81$ [Table 3]
$F_{4,13;\,0.05} = 3.18$ [Table 3]
The main effects of A is significantly different, whereas the main effect B and interaction between A and B are not significant.

Test 80 *F*-test for nested or hierarchical classification

Object

To test for nestedness in the case of a nested or hierarchical classification.

Limitations

This test is applicable if the error in different measurements is normally distributed; if the relative size of these errors is unrelated to any factor of the experiment; and if the different measurements themselves are independent.

Method

In the case of a nested classification, the levels of factor B will be said to be nested with the levels of factor A if any level of B occurs with only a single level of A. This means that if A has p levels, then the q levels of B will be grouped into p mutually exclusive and exhaustive groups, such that the ith group of levels of B occurs only with the ith level of A in the observations. Here we shall only consider two-factor nesting, where the number of levels of B associated with the ith level of A is q_i, i.e. we consider the case where there are $\sum_i q_i$ levels of B.

For example, consider a chemical experiment where factor A stands for the method of analysing a chemical, there being p different methods. Factor B may represent the different analysts, there being q_i analysts associated with the ith method.

The jth analyst performs the n_{ij} experiments allotted to him. The corresponding fixed effects model is:

$$Y_{ijk} = \mu + \alpha_i + \beta_{ij} + e_{ijk}, \quad \begin{array}{l} i = 1, 2, \ldots, p; \;\; j = 1, 2, \ldots, q_i; \\ k = 1, 2, \ldots, n_{ij}, \end{array}$$

$$\sum_{i=l}^{p} n_i \alpha_i = \sum_{\substack{j \\ \text{all } j}} n_{ij} \beta_j = 0$$

$$n_i = \sum_j n_{ij}, \quad n = \sum_i n_i \text{ and } e_{ijk} \text{ are independently } N(0, \sigma^2).$$

We are interested in testing H_A: $\alpha_i = 0$, for all i, and H_B: $\beta_{ij} = 0$, for all i, j.

The residual sum of squares is given by

$$s_{\mathrm{E}}^2 = \sum_i \sum_j \sum_k (Y_{ijk} - Y_{ij0})^2$$

with $\sum_{ij}(n_{ij} - 1)$ degrees of freedom; the sums of squares due respectively to A and B are

$$s_A^2 = \sum_i n_i (Y_{i00} - Y_{000})^2$$

with $p - 1$ degrees of freedom, and

$$s_B^2 = \sum_i \sum_j n_{ij}(Y_{ij0} - Y_{i00})$$

with $\sum_i (q_i - 1)$ degrees of freedom.

To perform the tests for H_A and H_B we first require the mean squares, $\bar{s}_{\mathrm{E}}^2$, $\bar{s}_A^2$ and $\bar{s}_B^2$, corresponding to these sums of squares; we then calculate $\bar{s}_A^2/\bar{s}_{\mathrm{E}}^2$ to test H_A and $\bar{s}_B^2/\bar{s}_{\mathrm{E}}^2$ to test H_B, each of which, under the respective null hypothesis, follows the F-distribution with appropriate degrees of freedom.

Nested models are frequently used in sample survey investigations.

Example

An educational researcher wishes to establish the relative contribution from the teachers and schools towards pupils' reading scores. She has collected data relating to twelve teachers (three in each of four schools). The analysis of variance table produces an F ratio of 1.46 which is less than the critical value of 2.10 from Table 3. So the differences between teachers are not significant. The differences between schools are, however, significant since the calculated F ratio of 6.47 is greater than the critical value of 4.07. Why the schools should be different is another question.

Numerical calculation

Scores of pupils from three teachers in each of four schools are shown in the following table.

	Schools												
	I			II			III			IV			
	Teacher			Teacher			Teacher			Teacher			
	1	2	3	1	2	3	1	2	3	1	2	3	
	44	39	39	51	48	44	46	45	43	42	45	39	
	41	37	36	49	43	43	43	40	41	39	40	38	
	39	35	33	45	42	42	41	38	39	38	37	35	
	36	35	31	44	40	39	40	38	37	36	37	35	
	35	34	28	40	37	37	36	35	34	34	32	35	
	32	30	26	40	34	36	34	34	33	31	32	29	
Teacher total	227	210	193	269	244	241	240	230	227	220	223	211	
Mean	37.83	35.0	32.17	44.83	40.67	40.17	40.0	38.33	37.83	36.67	37.17	35.17	
School total		630			754			697			654		2735
Mean		35.00			41.89			38.72			36.34		

$T = 2735$

$$\text{CF (correction factor)} = \frac{2735^2}{72} = 103\,892.01$$

Total sum of squares $= 105\,637.00 - 103\,892.01 = 1744.99$

Between-schools sum of squares

$$= \frac{630^2}{18} + \frac{754^2}{18} + \frac{697^2}{18} + \frac{654^2}{18} - \text{CF} = 493.60$$

Between teachers (within school) sum of squares

$$= \frac{227^2}{6} + \frac{210^2}{6} + \frac{193^2}{6} + \frac{630^2}{18} + \text{similar terms for schools II, III and IV} = 203.55$$

Within-group sum of squares $= 1744.99 - 493.60 - 203.55 = 1047.84$.

ANOVA table

	DF	SS	Mean square
Schools	3	493.60	164.53
Teachers within school	8	203.55	25.44
Pupils within teachers	60	1047.84	17.46
Total	71	1744.99	

Teacher differences:

$$F = \frac{25.44}{17.46} = 1.46$$

Critical value $F_{8,60;\,0.05} = 2.10$ [Table 3].
The calculated value is less than the critical value.
Hence the differences between teachers are not significant.
School differences:

$$F = \frac{164.53}{25.44} = 6.47$$

Critical value $F_{3,8;\,0.05} = 4.07$ [Table 3].
The calculated value is greater than the critical value.
Hence the differences between schools are significant.

Test 81 *F*-test for testing regression

Object

To test the presence of regression of variable Y on the observed value X.

Limitations

For given X, the Ys are normally and independently distributed. The error terms are normally and independently distributed with mean zero.

Method

Suppose, corresponding to each value X_i $(i = 1, 2, \ldots, p)$ of the independent random variable X, we have a corresponding array of observations Y_{ij} $(j = 1, 2, \ldots, n_i)$ on the dependent variable Y. Using the model:

$$Y_{ij} = \mu_i + e_{ij}, \quad i = 1, 2, \ldots, p, \quad j = 1, 2, \ldots, n_i,$$

where the e_{ij} are independently $N(0, \sigma^2)$, we are interested in testing H_0: all μ_i are equal, against H_1: not all μ_i are equal. 'H_0 is true' implies the absence of regression of Y on X. Then the sums of squares are given by

$$s_B^2 = \sum_i n_i (Y_{i0} - Y_{00})^2, \quad s_{\mathrm{E}}^2 = \sum_i \sum_j (Y_{ij} - Y_{i0})^2.$$

Denoting the corresponding mean squares by $\bar{s}_{\mathrm{B}}^2$ and $\bar{s}_{\mathrm{E}}^2$ respectively, then, under H_0, $F = \bar{s}_{\mathrm{B}}^2 / \bar{s}_{\mathrm{E}}^2$ follows the F-distribution with $(p - 1, n - p)$ degrees of freedom.

Example

It is desired to test for the presence of regression (i.e. non-zero slope) in comparing an independent variable X, with a dependent variable Y.

A small-scale experiment is set up to measure perceptions on a simple dimension (Y) to a visual stimulus (X). The results test for the presence of a regression of Y on X. The experiment is repeated three times at two levels of X.

Since the calculated F value of 24 is larger than the critical F value from Table 3, the null hypothesis is rejected, indicating the presence of regression.

Numerical calculation

	Y_{ij}		
X_1	1	2	3
X_2	7	5	6

$$n_1 = 3, \text{ where } Y_{i0} = \sum_{j=1}^{n_i} \frac{Y_{ij}}{n_i}, \qquad i = 1, 2, \ldots, p$$

$$n_2 = 3, \text{ and } Y_{00} = \sum_i \sum_j \frac{Y_{ij}}{n}, \quad n = \sum n_i$$

Hence $Y_{10} = \dfrac{1+2+3}{3} = 2$, $Y_{20} = \dfrac{7+5+6}{3} = 6$,

$$Y_{00} = \frac{1+2+3+7+5+6}{6} = 4$$

$$s_{\mathrm{B}}^2 = 3(2-4)^2 + 3(6-4)^2 = 24$$
$$s_{\mathrm{E}}^2 = (1-2)^2 + (2-2)^2 + (3-2)^2 + (7-6)^2 + (5-6)^2 + (6-6)^2 = 4$$
$$\bar{s}_{\mathrm{B}}^2 = 24/1 = 24, \bar{s}_{\mathrm{E}}^2 = 4/4 = 1, F = 24/1 = 24$$

Critical value $F_{1,4;\,0.05} = 7.71$ [Table 3].
Hence reject the null hypothesis, indicating the presence of regression.

Test 82 *F*-test for testing linearity of regression

Object

To test the linearity of regression between an X variable and a Y variable.

Limitations

For given X, the Ys are normally and independently distributed. The error terms are normally and independently distributed with mean zero.

Method

Once the relationship between X and Y is established using Test 81, we would further like to know whether the regression is linear or not. Under the same set-up as Test 81, we are interested in testing:

$$H_0\colon \mu_i = \alpha + \beta X_i, \quad i = 1, 2, \ldots, n,$$

Under H_0,

$$s_{\mathrm{E}}^2 = \sum_i (y_i - \bar{y}) - b^2 \sum_i n_i (x_i - \bar{x})^2,$$

with $n - 2$ degrees of freedom, and the sum of squares due to regression

$$s_{\mathrm{R}}^2 = b^2 \sum_i n_i (x_i - \bar{x})^2,$$

with 1 degree of freedom. The ratio of mean squares
$F = \bar{s}_{\mathrm{R}}^2 / \bar{s}_{\mathrm{E}}^2$ is used to test H_0 with $(1, n - 2)$ degrees of freedom.

Example

In a chemical reaction the quantity of plastic polymer (Y) is measured at each of four levels of an enzyme additive (X). The experiment is repeated three times at each level of X to enable a test of linearity of regression to be performed.

The data produce an F value of 105.80 and this is compared with the critical F value of 4.96 from Table 3. Since the critical value is exceeded we conclude that there is a significant regression.

Numerical calculation

i	1	2	3	4	5	6	7	8	9	10	11	12
x_i	150	150	150	200	200	200	250	250	250	300	300	300
y_i	77.4	76.7	78.2	84.1	84.5	83.7	88.9	89.2	89.7	94.8	94.7	95.9

$n = 12, n - 2 = 10$. For $\beta = 0$, test H_0: $\beta = 0$ against H_1: $\beta \neq 0$

The total sum of squares is

$$\sum y_i^2 - \left(\sum y_i\right)^2 / n = 513.1167,$$

and

$$s_{\mathrm{R}}^2 = b \frac{\left(\sum x_i y_i - \frac{1}{n} \sum x_i y_i\right)^2}{\sum x_i^2 - \frac{1}{n}(x_i)^2} = 509.10,$$

$s_{\mathrm{E}}^2 = 4.0117$, $\bar{s}_{\mathrm{R}}^2 = 42.425$, $\bar{s}_{\mathrm{E}}^2 = 0.401$, $F = 105.80$
Critical value $F_{1,10;\,0.05} = 4.96$ [Table 3].
Hence reject the null hypothesis and conclude that $\beta \neq 0$.

Test 83 *Z*-test for the uncertainty of events

Object

To test the significance of the reduction of uncertainty of past events.

Limitations

Unlike sequential analyses, this test procedure requires a probability distribution of a variable.

Method

It is well known that the reduction of uncertainty by knowledge of past events is the basic concept of sequential analysis. The purpose here is to test the significance of this reduction of uncertainty using the statistic

$$Z = \frac{P(B_{+k}|A) - P(B)}{\sqrt{\dfrac{P(B)[1 - P(B)][1 - P(A)]}{(n - k)P(A)}}}$$

where $P(A) =$ probability of A, $P(B) =$ probability of B and $P(B_{+k}|A) = P(B|A)$ at lag k.

Example

An economic researcher wishes to test for the reduction of uncertainty of past events. He notes that following a financial market crash (event A) a particular economic index rises (event B). His test statistic of $Z = 2.20$ is greater than the tabulated value of 1.96 from Table 1. This is a significant result allowing him to claim a reduction of uncertainty for events A and B.

Numerical calculation

Consider a sequence of A and B: *AA BA BA BB AB AB*

$$n = 12, \quad k = 1, \quad P(A) = \frac{6}{12} = 0.5, \quad P(B) = \frac{6}{12} = 0.5$$

We note that A occurs six times and that of these six times B occurs immediately after A five times. Given that A just occurred we have

$$P(B|A) \text{ at lag one} = P(B_{+1}|A) = \frac{5}{6} = 0.83.$$

Therefore the test statistic is

$$Z = \frac{0.83 - 0.50}{\sqrt{\dfrac{0.50(1 - 0.50)(1 - 0.50)}{(12 - 1)(0.50)}}} = 2.20.$$

The critical value at $\alpha = 0.05$ is 1.96 [Table 1].
The calculated value is greater than the critical value.
Hence it is significant.

Test 84 *Z*-test for comparing sequential contingencies across two groups using the 'log odds ratio'

Object

To test the significance of the difference in sequential connections across groups.

Limitations

This test is applicable when a logit transformation can be used and 2×2 contingency tables are available.

Method

Consider a person's antecedent behaviour (W_t) taking one of the two values:

$$W_t = \begin{cases} 1 & \text{for negative effect} \\ 0 & \text{for positive effect.} \end{cases}$$

Let us use $H_t + 1$, a similar notation, for the spouse's consequent behaviour. A fundamental distinction may be made between measures of association in contingency tables which are either sensitive or insensitive to the marginal (row) totals. A measure that is invariant to the marginal total is provided by the so-called logit transformation. The logit is defined by:

$$\text{logit } (P) = \log_{\text{e}} \frac{P}{1-P}.$$

We can now define a statistic β as follows:

$$\beta = \text{logit } [P_r(H_{t+k} = 1|W_t = 1)] - \text{logit}[P_r(H_{t+k} = 1|W_t = 0)].$$

Hence β is known as the logarithm of the 'odds ratio' which is the cross product ratio in a 2×2 contingency table, i.e. if we have a table in which first row is (a, b) and second row is (c, d) then

$$\beta = \log \left(\frac{ad}{bc} \right).$$

In order to test whether β is different across groups we use the statistic

$$Z = \frac{\beta_1 - \beta_2}{\sqrt{\sum \left(\frac{1}{f_i} \right)}}$$

where f_i is the frequency in the ith cell and Z is the standard normal variate, i.e. $N(0, 1)$.

Example

A social researcher wishes to test a hypothesis concerning the behaviour of adult couples. She compares a man's behaviour with a consequent spouse's behaviour for couples in financial distress and for those not in financial distress. A log-odds ratio test is used. In this case the Z value of 1.493 is less than the critical value of 1.96 from Table 1. She concludes that there is insufficient evidence to suggest financial distress affects couples' behaviour in the way she hypothesizes.

Numerical calculation

	Distressed couples W_{t+1}		Non-distressed couples W_{t+1}	
H_t	1	0	1	0
1	76	100	80	63
0	79	200	43	39

$$\beta_1 = \log_e \frac{76 \times 200}{79 \times 100} = 0.654; \quad \beta_2 = \log_e \frac{80 \times 39}{43 \times 63} = 0.141$$

$$Z = \frac{0.654 - 0.141}{\sqrt{\frac{1}{76} + \frac{1}{79} + \frac{1}{100} + \frac{1}{200} + \frac{1}{80} + \frac{1}{43} + \frac{1}{63} + \frac{1}{39}}} = 1.493$$

The critical value at $\alpha = 0.05$ is 1.96 [Table 1].
The calculated value is less than the critical value.
Hence it is not significant and the null hypothesis (that β is not different across groups) cannot be rejected.

Test 85 *F*-test for testing the coefficient of multiple regression

Object

A multiple linear regression model is used in order to test whether the population value of each multiple regression coefficient is zero.

Limitations

This test is applicable if the observations are independent and the error term is normally distributed with mean zero.

Method

Let $X_1, X_2, \ldots, X_k$ be k independent variables and $X_{1i}, X_{2i}, \ldots, X_{ki}$ be their fixed values, corresponding to dependent variables Y_i. We consider the model:

$$Y_i = \beta_0 + \beta_1 X'_{1i} + \cdots + \beta_k X'_{ki} + e_i$$

where $X'_{ji} = X_{ji} - \bar{X}_j$ and the e_i are independently $N(0, \sigma^2)$.

We are interested in testing whether the population value of each multiple regression coefficient is zero. We want to test:

$$H_0\colon \beta_1 = \beta_2 = \cdots = \beta_k = 0 \quad \text{against} \quad H_1\colon \text{not all } \beta_k = 0$$

for $k = 1, 2, \ldots, p-1$, where p is the number of parameters. The error sum of squares is

$$s_{\mathrm{E}}^2 = \sum_i (Y_i - \bar{Y})^2 - \sum_j b_j \sum_i Y_i X'_{ji}$$

with $n - k - 1$ degrees of freedom, where b_j is the least-squares estimator of β_j.

The sum of squares due to H_0 is

$$s_{\mathrm{H}}^2 = \sum_j b_j \sum_i Y_i X'_{ji}$$

with k degrees of freedom. Denoting the corresponding mean squares by $\bar{s}_{\mathrm{E}}^2$ and $\bar{s}_{\mathrm{H}}^2$ respectively, then, under $H_0, F = \bar{s}_{\mathrm{H}}^2/\bar{s}_{\mathrm{E}}^2$ follows the F-distribution with $(k, n-k-1)$ degrees of freedom and can be used for testing H_0.

The appropriate decision rule is: if the calculated $F \leqslant F_{p-1,\, n-p;\, 0.05}$, do not reject H_0; if the calculated $F > F_{p-1,\, n-p;\, 0.05}$, reject H_0.

Example

In an investigation of the strength of concrete (Y), a number of variables were measured ($X_1, X_2, \ldots, X_k$) and a multiple regression analysis performed. The global F test is a

test of whether any of the X variables is significant (i.e. any of the β_i coefficients, $i = 1, \ldots, k$ are non-zero).

The calculated F value of 334.35 is greater than the tabulated F value of 3.81 [Table 3]. So at least one of the X variables is useful in the prediction of Y.

Numerical calculation

$n = 16, p = 3, \nu = p - 1, \nu_2 = n - p$
Critical value $F_{2,\ 13;\,0.05} = 3.81$ [Table 3].
From the computer output of a certain set of data
$\bar{s}_{\mathrm{H}}^2 = 96.74439, \bar{s}_{\mathrm{E}}^2 = 0.28935$
$F = 96.74439/0.28935 = 334.35$
Hence reject the null hypothesis.

Test 86 *F*-test for variance of a random effects model

Object

To test for variance in a balanced random effects model of random variables.

Limitations

This test is applicable if the random variables are independently and normally distributed with mean zero.

Method

Let the random variable $Y_{ij\cdots m}$ for a balanced case be such that:

$$Y_{ij\cdots m} = \mu + a_i + b_{ij} + c_{ijk} + \cdots + e_{ijk\cdots m}$$

where μ is a constant and the random variables $a_i, b_{ij}, c_{ijk}, \ldots, e_{ijk\cdots m}$ are completely independent and $a_i \sim N(0, \sigma_a^2), \ldots, b_{ij} \sim N(0, \sigma_b^2), c_{ijk} \sim N(0, \sigma_c^2), \ldots, e_{ijk\cdots m} \sim N(0, \sigma_e^2)$.

Then the test for $H_0 = \sigma_i^2 = \sigma_j^2 (i \neq j)$ against $H_1 = \sigma_i^2 > \sigma_j^2$ is given by s_i^2/s_j^2 which is distributed as $(\sigma_i^2/\sigma_j^2)F$ and follows the F-distribution with (f_i, f_j) degrees of freedom. Here s_i^2 and s_j^2 are the estimates of σ_i^2 and σ_j^2.

Example

An electronic engineer wishes to test for company and sample electrical static differences for a component used in a special process. He selects three companies at random and also two samples. He collects four measurements of static from selected components. Are the companies all the same with respect to electrical resistance of the particular component? His analysis of variance calculation produces an F value of 1.279. He compares this with the tabulated F value of 9.55 [Table 3] and concludes that there is no evidence to suggest company differences.

Numerical calculation

$s_1^2 = 5.69, s_2^2 = 4.45, f_1 = 2, f_2 = 3$

H_0: $\sigma_1^2 = \sigma_2^2$; H_1: $\sigma_1^2 > \sigma_2^2$

$$F = \frac{s_1^2}{s_2^2} = \frac{5.69}{4.45} = 1.279$$

Critical value $F_{2,3;0.05} = 9.55$ [Table 3]
Hence we do not reject the null hypothesis H_0.
$f_1 = n_1 - 1$ Here: $n_1 = 3, n_2 = 2$
$f_2 = 2n_2 - 1$

Test 87 *F*-test for factors *A* and *B* and an interaction effect

Object

To test for the homogeneity of factors A and B and the absence of an interaction effect.

Limitations

This test is applicable if the random variables and interaction effects are jointly normal with mean zero and the error terms are independently normally distributed with mean zero.

Method

Let the factor having fixed levels be labelled A and represented by the columns of the table and let the randomly sampled factor be B and represented by the rows. Let

$$Y_{ijk} = \mu + \alpha_i + b_k + c_{jk} + e_{ijk}$$

where
α_i is the fixed effect of the treatment indicated by the column i;
b_k = random variable associated with the kth row;
c_{jk} = random interaction effect operating on the (j, k)th cell; and
e_{ijk} = random error associated with observation i in the (j, k)th cell.

We make the following assumptions:

1. b_k and c_{jk} are jointly normal with mean zero and with variance σ_B^2 and σ_{AB}^2, respectively;
2. e_{ijk} are normally distributed with mean zero and variance σ_{E}^2;
3. e_{ijk} are independent of b_k and c_{jk};
4. e_{ijk} are independent of each other.

Denoting the column, interaction, row and error mean squares by $\bar{s}_{\mathrm{C}}^2, \bar{s}_{\mathrm{I}}^2, \bar{s}_{\mathrm{R}}^2$ and $\bar{s}_{\mathrm{E}}^2$ respectively, then $\bar{s}_{\mathrm{C}}^2/\bar{s}_{\mathrm{I}}^2 \sim F_{c-1,(r-1)(c-1)}$ provides an appropriate test for the column effects, i.e. H_0: $\sigma_A^2 = 0$; $\bar{s}_{\mathrm{R}}^2/\bar{s}_{\mathrm{E}}^2 \sim F_{r-1,\, rc(n-1)}$ provides a test for H_0: $\sigma_B^2 = 0$; and $\bar{s}_{\mathrm{I}}^2/\bar{s}_{\mathrm{E}}^2 \sim F_{(r-1)(c-1),r(n-1)}$ provides a test for H_0: $\sigma_{AB}^2 = 0$.

Example

An educational researcher has collected data on pupils' performance in relation to three tasks; six classes are compared. The analysis of variance suggests that neither classroom nor task factors is significant but their interaction is significant.

Numerical calculation

In the following table the values are a combination of classroom and task and represent the independent performance of two subjects in each cell.

	Tasks			
Classroom	I	II	III	Total
1	7.8 8.7 (16.5)	11.1 12.0 (23.1)	11.7 10.0 (21.7)	61.3
2	8.0 9.2 (17.2)	11.3 10.6 (21.9)	9.8 11.9 (21.7)	60.8
3	4.0 6.9 (10.9)	9.8 10.1 (19.9)	11.7 12.6 (24.3)	55.1
4	10.3 9.4 (19.7)	11.4 10.5 (21.9)	7.9 8.1 (16.0)	57.6
5	9.3 10.6 (19.9)	13.0 11.7 (24.7)	8.3 7.9 (16.2)	60.8
6	9.5 9.8 (19.3)	12.2 12.3 (24.5)	8.6 10.5 (19.1)	62.9
Total	103.5	136.0	119.0	358.5

CF (correction factor) $= 358.5^2/36 = 3570.0625$
TSS $= 7.8^2 + \cdots + 10.5^2 - (3570.0625) = 123.57$
The sums of squares are given by

$$s_{\mathrm{C}}^2 = \frac{(103.5)^2 + (136.0)^2 + (119.0)^2}{12} - \mathrm{CF} = 44.04$$

$$s_{\mathrm{R}}^2 = \frac{61.3^2 + \cdots + 62.9^2}{6} - \mathrm{CF} = 6.80$$

$$s_{\mathrm{E}}^2 = 7.8^2 + \cdots + 10.5^2 - \frac{16.5^2 + \cdots + 19.1^2}{2} = 14.54$$

$$s_{\mathrm{I}}^2 = 123.57 - 44.04 - 6.8 - 14.54 = 58.19$$

ANOVA table

Source	DF	SS	MS	F
Column	2	44.04	22.02	3.78
Row	5	6.80	1.36	1.68
Interaction	10	58.19	5.82	7.19
Error	18	14.54	0.81	
Total	35	123.57		

Critical values $F_{10,18;0.05} = 2.41$ [Table 3]
$F_{2,10;\,0.05} = 4.10$
$F_{5,18;\,0.05} = 2.77$

Hence H_0: $\sigma_{AB} = 0$ is rejected.
H_0: $\sigma_A^2 = 0$ is not rejected.
H_0: $\sigma_B^2 = 0$ is not rejected.

Test 88 Likelihood ratio test for the parameter of a rectangular population

Object

To test for one of the parameters of a rectangular population with probability density function

$$f_0(X) = \begin{cases} \dfrac{1}{2\beta}, & \alpha - \beta \leqslant X \leqslant \alpha + \beta \\ 0, & \text{otherwise.} \end{cases}$$

Limitations

This test is applicable if the observations are a random sample from a rectangular distribution.

Method

Let $X_1, X_2, \ldots, X_n$ be a random sample from the above rectangular population. We are interested in testing H_0: $\alpha = 0$ against H_1: $\alpha \neq 0$. Then, the likelihood ratio test criterion for testing H_0 is:

$$\lambda = \left(\frac{X_{(n)} - X_{(1)}}{2Z}\right)^n = \left(\frac{R}{2Z}\right)^n,$$

where R is the sample range and $Z = \max[-X_{(1)}, X_{(n)}]$. Then the asymptotic distribution of $2\log_e \lambda$ is χ^2_2.

Example

An electronic component test profile follows a rectangular distribution at stepped input levels. An electronic engineer wishes to test a particular component type and collects his data. He uses a likelihood ratio test. He obtains a value of his test statistic of -4.2809 and compares this with his tabulated value. He thus rejects the null hypothesis that one parameter is zero.

Numerical calculation

Consider $(-0.2,\ -0.3,\ -0.4,\ 0.4,\ 0.3,\ 0.5)$ as a random sample from a rectangular distribution. Here,

$n = 6$

$R = 0.5 - (-0.2) = 0.7, Z = \max[0.4,\ 0.5] = 0.5$

$$\lambda = \left(\frac{R}{2Z}\right)^6 = (0.7)^6 = 0.1176, \quad 2\log_e \lambda = -4.2809$$

Critical value $\chi^2_{2;\,0.05} = 5.99$ [Table 5].
Hence we reject the null hypothesis that $\alpha = 0$.

Test 89 Uniformly most powerful test for the parameter of an exponential population

Object

To test the parameter (θ) of the exponential population with probability density function

$$f(X,\theta) = \theta e^{-\theta X}, \quad X > 0.$$

Limitations

The test is applicable if the observations are a random sample from an exponential distribution.

Method

Let $X_1, X_2, \ldots, X_n$ be a random sample from an exponential distribution with parameter θ. Let our null hypothesis be H_0: $\theta = \theta_0$ against the alternative H_1: $\theta = \theta_1 (\theta_1 \neq \theta_0)$.

Case (a) $\theta_1 > \theta_0$: The most powerful critical region is given by:

$$W_0 = \left[X = \sum_i X_i \leqslant \chi^2_{2n;\,1-\alpha}/2\theta_0 \right].$$

Since W_0 is independent of θ_1, so W_0 is uniformly most powerful for testing H_0: $\theta = \theta_0$ against H_1: $\theta > \theta_0$.

Case (b) $\theta_1 < \theta_0$: The most powerful critical region is given by:

$$W_1 = \left[X = \sum X_i > \chi^2_{2n;\,\alpha}/2\theta_0 \right].$$

Again W_1 is independent of θ_1 and so it is also uniformly most powerful for testing H_0: $\theta = \theta_0$ against H_1: $\theta < \theta_0$.

Example

An electronic component is tested for an exponential failure distribution with a given parameter. The given example produces a critical region for the test of parameter equal to 1 against the alternative hypothesis that it equals 2.

Numerical calculation

Let us consider a sample of size 2 from the population $f(X_1\theta) = \theta e^{-\theta X}, X > 0$. Consider testing H_0: $\theta = 1$ against H_1: $\theta = 2$, i.e. $\theta > \theta_0$. The critical region is

$$\begin{aligned} W &= \left\{ \mathbf{X} / \sum X_i \leqslant \chi^2_{0.95,4/2} \right\} \\ &= \left\{ \mathbf{X} / \sum X_i \leqslant 0.71/2 \right\} \text{ [Table 5]} \\ &= \left\{ \mathbf{X} / \sum X_i \leqslant 0.36 \right\} \end{aligned}$$

Test 90 Sequential test for the parameter of a Bernoulli population

Object

To test the parameter of the Bernoulli population by the sequential method.

Limitations

This test is applicable if the observations are independent and identically follow the Bernoulli distribution.

Method

Let $X_1, X_2, \ldots, X_m$ be independent and identically distributed random variables having the distribution with probability density function (PDF)

$$f_0^{(x)} = \begin{cases} \theta^x (1-\theta)^{1-x}, & X = 0, 1 \\ 0, & \text{otherwise.} \end{cases}$$

where $0 < \theta < 1$. We want to test H_0: $\theta = \theta_0$ against H_1: $\theta = \theta_1$.

We fail to reject H_0 if $S_m \leqslant a_m$, and we reject H_0 if $S_m \geqslant r_m$. We continue sampling, i.e. taking observations, if $a_m < S_m < r_m$, where $S_m = \sum_{i=1}^m X_i$ and

$$a_m = \frac{\log \dfrac{\beta}{1-\alpha}}{\log\left(\dfrac{\theta_1}{\theta_0}\right) - \log\left(\dfrac{1-\theta_1}{1-\theta_0}\right)} + \frac{m \log\left(\dfrac{1-\theta_0}{1-\theta_1}\right)}{\log\left(\dfrac{\theta_1}{\theta_0}\right) - \log\left(\dfrac{1-\theta_1}{1-\theta_0}\right)}$$

$$r_m = \frac{\log \dfrac{1-\beta}{\alpha}}{\log\left(\dfrac{\theta_1}{\theta_0}\right) - \log\left(\dfrac{1-\theta_1}{1-\theta_0}\right)} + \frac{m \log\left(\dfrac{1-\theta_0}{1-\theta_1}\right)}{\log\left(\dfrac{\theta_1}{\theta_0}\right) - \log\left(\dfrac{1-\theta_1}{1-\theta_0}\right)}.$$

Example

Same as Numerical calculation.

Numerical calculation

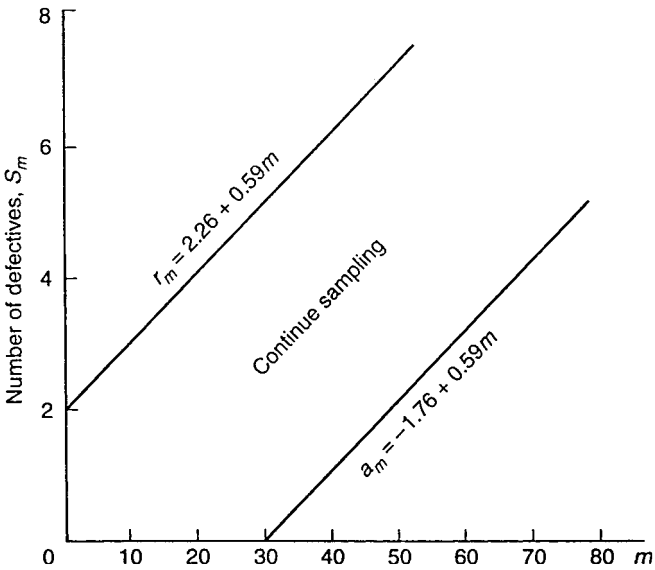

While dealing with the sampling of manufactured products, θ may be looked upon as the true proportion of defectives under a new production process. A manufacturer may be willing to adopt the new process if $\theta \leqslant \theta_0$ and will reject it if $\theta \geqslant \theta_1$ and he may not be decisive if $\theta_0 < \theta < \theta_1$. To reach a decision, he may use a sequential sampling plan, taking one item at each stage and at random. Here S_m will be the number of defectives up to the mth stage, a_m the corresponding acceptance number and r_m the

rejection number. If $\theta_0 = 0.04$ and $\theta_1 = 0.08$, $\alpha = 0.15$, $\beta = 0.25$, then the graphical representation of the sequential plan is:

As soon as (m, S_m) lies on or below the line for a_m or on or above the line for r_m, sampling is to be stopped; the new process is to be considered in the former case and rejected in the latter.

Test 91 Sequential probability ratio test

Object

A sequential test for the ratio between the mean and the standard deviation of a normal population where both are unknown.

Limitations

This test is applicable if the observations are normally distributed with unknown mean and variance.

Method

Let $X \sim N(\mu, \sigma^2)$, where both μ and σ^2 are unknown. We want to find a sequential test for testing H_0: $\mu/\sigma = r_0$ against H_1: $\mu/\sigma = r_1$. The sequential probability ratio test procedure is as follows.

1. Continue sampling if $b_n < t_n < a_n$, where

$$t_n = \frac{\sum_{i=1}^{n} X_i}{\sqrt{\sum_{i=1}^{n} X_i^2}} = \frac{\sum_{i=1}^{n} y_i}{\sqrt{\sum_{i=1}^{n} y_i^2}}$$

   where $y_i = X_i/|X_i|, i = 1, 2, \ldots, n$,

$$a_n = \log \frac{1-\beta}{\alpha} \quad \text{and} \quad b_n = \log \frac{\beta}{1-\alpha}.$$

2. Fail to reject H_0 if $t_n \leqslant b_n$ and reject H_0 if $t_n \geqslant a_n$.

Example

A useful measure is the ratio of mean divided by standard deviation since it is independent of measured units. Here we set up a sequential test for the ratio equal to 0.2 versus the alternative that it is equal to 0.4. The rule is that if the test statistic is less than log(7/15) do not reject the null hypothesis and if the test statistic is greater than log(13/5) then reject the null hypothesis; otherwise continue to sample.

Numerical calculation

Consider a sample from $N(\mu, \sigma^2)$ where μ and σ are both unknown. Then we want a sequential test for testing H_0: $\mu/\sigma = 0.2$ against H_1: $\mu/\sigma = 0.4$.
Let $\alpha = 0.25$, $\beta = 0.35$, $a_n = \log(0.65/0.25)$, $b_n = \log(0.35/0.75)$.
If $\log 7/15 < t_n < \log 13/5$ then continue sampling.
If $t_n \leqslant \log 7/15$ do not reject H_0, and if $t_n \geqslant \log 13/5$ reject H_0.

Test 92 Durbin–Watson test

Object

To test whether the error terms in a regression model are autocorrelated.

Limitations

This test is applicable if the autocorrelation parameter and error terms are independently normally distributed with mean zero and variance s^2.

Method

This test is based on the first-order autoregressive error model $\varepsilon_t = \varphi\varepsilon_{t-1} + u_t$ where φ is the autocorrelation parameter and the u_t, are independently normally distributed with zero mean and variance σ^2. When one is concerned with positive autocorrelation the alternatives are given as follows:

$$H_0\colon \varphi \leqslant 0 \quad H_1\colon \varphi > 0.$$

Here H_0 implies that error terms are uncorrelated or negatively correlated, while H_1 implies that they are positively autocorrelated. This test is based on the difference between adjacent residuals $\varepsilon_t - \varepsilon_{t-1}$ and is given by

$$d = \frac{\sum_{t=2}^{n}(e_t - e_{t-1})^2}{\sum_{t=1}^{n} e_t^2}$$

where e_t is the regression residual for period t, and n is the number of time periods used in fitting the regression model.

When the error terms are positively autocorrelated the adjacent residuals will tend to be of similar magnitude and the numerator of the test statistic d will be small. If the error terms are either not correlated or negatively correlated e_t and e_{t-1} will tend to differ and the numerator of the test statistic will be larger. The exact action limit for this test is difficult to calculate and the test is used with lower bound d_L and the upper bound d_U. When the statistic d is less than the lower bound d_L, we conclude that positive autocorrelation is present. Similarly, when the test statistic exceeds the upper bound d_U, we conclude that positive autocorrelation is not present. When $d_L < d < d_U$, the test is inconclusive.

Example

Data on the sales (£m) of a large company (Y) compared with its sector total (X) have been collected over a five-year period. In order to test the significance of the regression of Y on X, and to obtain confidence intervals on predictions, it is necessary to perform a test of serial correlation on the error term or residuals. The Durbin–Watson test statistic

(d) is equal to 0.4765 and is less than the lower d value (d_L) of 1.20 [Table 33]. So the residuals are positively autocorrelated. An appropriate adjustment to the error sum of squares is necessary.

Numerical calculation

$n = 20, \alpha = 0.05$

Quarter-t	Company sale Y_i	Industry sales X_i
1	77.044	746.512
2	78.613	762.345
3	80.124	778.179
4	–	–
–	–	–
–	–	–
–	–	–
–	–	–
20	102.481	1006.882

A computer run of a regression package provided us with the value of the test statistic $d = 0.4765$: $d_L = 1.20$ and $d_U = 1.41$ from Table 33. Since $d = 0.4765 < 1.20$, the error terms are positively autocorrelated.

Test 93 Duckworth's test for comparing the medians of two populations

Object

A quick and easy test for comparing the medians of two populations which could be used for a wide range of m and n observations.

Limitations

This is not a powerful test but it is easy to use and the table values can be easily obtained. It works only on the largest and the smallest values of the observations from different populations.

Method

Consider the smallest observation from the X population and the largest from the Y population. Then the test statistic, D, is the sum of the overlaps, the number of X observations that are smaller than the smallest Y, plus the number of Y observations that are larger than the largest X. If either $3 + 4n/3 \leqslant m \leqslant 2n$ or vice versa we subtract 1 from D. Under these circumstances, the table of critical values consists of the three numbers; 7, 10 and 13. If $D \leqslant 7$ we reject the hypothesis of equal medians at $\alpha = 0.05$.

Example

Two groups of workers are compared in terms of their daily rates of pay. Are they significantly different? We use Duckworth's test since the median is an appropriate measure of central tendency for an income variable. The test statistic is 5 which is less than 7 and so not significant. We have no reason to assume any difference in rates of pay between the two groups.

Numerical calculation

$m = n = 12$

1	2	3	4	5	6	7	8	9	10	11	12
66.3	68.3	68.5	69.2	70.0	70.1	70.4	70.9	71.1	71.2	72.1	72.1
X	*X*	*X*	*Y*	*Y*	*X*	*X*	*Y*	*X*	*X*	*Y*	*Y*

13	14	15	16	17	18	19	20	21	22	23	24
72.1	72.7	72.8	73.3	73.6	74.1	74.2	74.6	74.7	74.8	75.5	75.8
X	*X*	*Y*	*Y*	*X*	*X*	*Y*	*Y*	*Y*	*X*	*Y*	*Y*

We note that there are three X observations below all the Y observations and two Ys above all the Xs. The total is $D = 5$, which is less than 7 and so not significant.

Test 94 χ^2-test for a suitable probabilistic model

Object

Many experiments yield a set of data, say $X_1, X_2, \ldots, X_n$, and the experimenter is often interested in determining whether the data can be treated as the observed values of the random sample $X_1, X_2, \ldots, X_n$ from a given distribution. That is, would this proposed distribution be a reasonable probabilistic model for these sample items?

Limitations

This test is applicable if both distributions have the same interval classification and the same number of elements. The observed data are observed by random sampling.

Method

Let X_1 denote the number of heads that occur when coins are tossed at random, under the assumptions that the coins are independent and the probability of heads for each coin has a binomial distribution. An experiment resulted in certain observed values at Y_i corresponding to 0, 1, 2, 3 and 4 heads.

Let $A_1 = \{0\}$, $A_2 = \{1\}$, $A_3 = \{2\}$, $A_4 = \{3\}$, $A_5 = \{4\}$ be the corresponding heads and if $\pi_i = P(X \in A_i)$ when X is $B(4, \frac{1}{2})$, then we have

$$\pi_1 = \pi_5 = \binom{4}{0}\left(\frac{1}{2}\right)^4 = 0.0625$$

$$\pi_2 = \pi_4 = \binom{4}{1}\left(\frac{1}{2}\right)^4 = 0.25$$

$$\pi_3 = \binom{4}{2}\left(\frac{1}{2}\right)^4 = 0.375.$$

If $\alpha = 0.05$, then the null hypothesis

$$H_0\colon p_1 = \pi_1,\ p_2 = \pi_2,\ p_3 = \pi_3,\ p_4 = \pi_4,\ p_5 = \pi_5$$

is rejected if the calculated value is greater than the tabulated value using

$$\left[q_{k-1} = \sum_{i=1}^{k} \frac{(y_i - n\pi_i)^2}{n\pi_i}\right] \sim \chi^2_{k-1}.$$

Example

We wish to test whether a binomial distribution is a good model for an application area. A full group of prisoner trainees consists of up to five members. Each full group must have two escorts if five members turn up for training. If up to three turn up for training then only one escort is needed. Data is collected over 100 group turnouts. Is a binomial

model a good fit? The calculated chi-squared statistic of 4.47 is less than the critical value of 9.49 [Table 5] so a binomial model is an acceptable model for this data.

Numerical calculation

In this case $y_1 = 7$, $y_2 = 18$, $y_3 = 40$, $y_4 = 31$ and $y_5 = 4$. The computed value is

$$q_4 = \frac{(7-6.25)^2}{6.25} + \frac{(18-25)^2}{25} + \frac{(40-37.5)^2}{37.5} + \frac{(31-25)^2}{25} + \frac{(4-6.25)^2}{6.25} = 4.47.$$

Critical value $\chi_4^2(0.05) = 9.49$ [Table 5].

Hence the hypothesis is not rejected. Thus the data support the hypothesis that $B(4, \frac{1}{2})$ is a reasonable probabilistic model for X.

Test 95 *V*-test (modified Rayleigh)

Object

To test whether the observed angles have a tendency to cluster around a given angle indicating a lack of randomness in the distribution.

Limitations

For grouped data the length of the mean vector must be adjusted, and for axial data all angles must be doubled.

Method

Given a random sample of n angular values $\Phi_1, \Phi_2, \ldots, \Phi_n$ and a given theoretical direction determined by an angle θ_0, then the test statistic for the test of randomness is:

$$V = (2n)^{\frac{1}{2}}\vartheta$$

where $\vartheta = r\cos(\bar{\Phi} - \theta_0)$ and r is the length of the mean vector

$$r = \frac{1}{n} + \left[\left(\sum \cos\Phi_i\right)^2 + \left(\sum \sin\Phi_i\right)^2\right] = (\bar{x}^2 + \bar{y}^2)^{\frac{1}{2}}$$

$$\bar{\Phi} = \begin{cases} \arctan\left(\dfrac{\bar{y}}{\bar{x}}\right) & \text{if } \bar{x} > 0 \\ 180^\circ + \arctan\left(\dfrac{\bar{y}}{\bar{x}}\right) & \text{if } \bar{x} < 0. \end{cases}$$

If V is greater than or equal to the critical $V(\alpha)$, the null hypothesis, that the parent population is uniformly distributed (randomness), is rejected.

Example

A radar screen produces a series of traces; angles from a centre are measured. Do these cluster around a value of 265 degrees? The calculated V statistic is 3.884, which is greater than the critical value of 2.302 [Table 34]. So the angles are not random and do cluster.

Numerical calculation

$n = 15$

$\Phi_1 = 250^\circ$, $\Phi_2 = 275^\circ$, $\Phi_3 = 285^\circ$, $\Phi_4 = 285^\circ$, $\Phi_5 = 290^\circ$, $\Phi_6 = 290^\circ$,
$\Phi_7 = 295^\circ$, $\Phi_8 = 300^\circ$, $\Phi_9 = 305^\circ$, $\Phi_{10} = 310^\circ$, $\Phi_{11} = 315^\circ$, $\Phi_{12} = 320^\circ$,
$\Phi_{13} = 330^\circ$, $\Phi_{14} = 330^\circ$, $\Phi_{15} = 5^\circ$, $\theta_0 = 265^\circ$

$$\bar{x} = \frac{1}{n}(\cos\Phi_1 + \cdots + \cos\Phi_{15}) = \frac{7.287}{15} = 0.4858$$

$$\bar{y} = \frac{1}{n}(\sin \Phi_1 + \cdots + \sin \Phi_{15}) = \frac{-11.367}{15} = -0.7578$$

$$r = (\bar{x}^2 + \bar{y}^2)^{\frac{1}{2}} = (0.4858^2 + 0.7578^2)^{\frac{1}{2}} = 0.9001$$

$$\bar{\Phi} = \arctan\left(\frac{-0.7578}{0.4858}\right) = -57.3°, \text{ which is equivalent to } 303°.$$

$$\vartheta = r\cos(\bar{\Phi} - \theta_0) = 0.9001 \times \cos(303° - 265°) = 0.9001 \times 0.7880 = 0.7093$$

$$V = (2 \times 15)^{\frac{1}{2}} \times 0.7093 = 5.4772 \times 0.7092 = 3.885$$

Critical value $V_{15;0.01} = 2.302$ [Table 34].
Hence reject the null hypothesis of randomness.

Test 96 Watson's U_n^2-test

Object

To test whether the given distribution fits a random sample of angular values.

Limitations

This test is suitable for both unimodal and the multimodal cases. The test is very practical if a computer program is available. It can be used as a test for randomness.

Method

Given a random sample of n angular values $\Phi_1, \Phi_2, \ldots, \Phi_n$ rearranged in ascending order: $\Phi_1 \leqslant \Phi_2 \leqslant \cdots \leqslant \Phi_n$. Suppose $F(\Phi)$ is the distribution function of the given theoretical distribution and let

$$V_i = F(\Phi_i), \quad i = 1, 2, \ldots, n$$

$$\bar{V} = \frac{1}{n} \sum V_i \quad \text{and} \quad C_i = 2i - 1.$$

Then the test statistic is:

$$U_n^2 = \sum_{i=1}^{n} V_i^2 - \sum_{i=1}^{n} \left(\frac{C_i V_i}{n} \right) + n \left[\tfrac{1}{3} - \left(\bar{V} - \tfrac{1}{2} \right)^2 \right].$$

If the sample value of U_n^2 exceeds the critical value the null hypothesis is rejected. Otherwise the fit is satisfactory.

Example

A particle atomizer produces traces on a filter paper, which is calibrated on an angular scale. Are the particles equally spaced on an angular scale? The distribution is one of equal angles and the calculated U squared statistic is 0.1361. This is smaller than the critical value of 0.184 [Table 35] so the null hypothesis of no difference from the theoretical distribution is accepted.

Numerical calculation

$n = 13$, $F(\Phi) = \Phi/360°$, $\Phi_1 = 20°$, $\Phi_2 = 135°$, $\Phi_3 = 145°$, $\Phi_4 = 165°$, $\Phi_5 = 170°$, $\Phi_6 = 200°$, $\Phi_7 = 300°$, $\Phi_8 = 325°$, $\Phi_9 = 335°$, $\Phi_{10} = 350°$, $\Phi_{11} = 350°$, $\Phi_{12} = 350°$, $\Phi_{13} = 355°$

$V_i = \Phi_i/13, i = 1, \ldots, 13$

$\sum V_i = 8.8889$, $\sum V_i^2 = 7.2310$, $\sum C_i V_i/n = 10.9893$, $\bar{V} = 0.68376$

$U_n^2 = 7.2310 - 10.9893 + 13 \left[\frac{1}{3} - (0.18376)^2 \right] = 0.1361$

Critical value $U^2_{13;\,0.05} = 0.184$ [Table 35].

Do not reject the null hypothesis. The sample comes from the given theoretical distribution.

Test 97 Watson's U^2-test

Object

To test whether two samples from circular observations differ significantly from each other with regard to mean direction or angular variance.

Limitation

Both samples must come from a continuous distribution. In the case of grouping the class interval should not exceed 5°.

Method

Given two random samples of n and m circular observations $\Phi_1, \Phi_2, \ldots, \Phi_n$ and $\Psi_1, \Psi_2, \ldots, \Psi_m$, let $n + m = N$ and $d_1, d_2, \ldots, d_N (k = 1, 2, \ldots, N)$ be the differences between the sample distribution function, and let $\bar{d}$ denote the mean of the N differences. Then the test statistic is given by:

$$U^2 = \frac{nm}{N^2}\left[\sum_{k=1}^{N} d_k^2 - \frac{1}{N}\left(\sum_{k=1}^{N} d_k\right)^2\right].$$

If $U^2 > U^2(\alpha)$, reject the null hypothesis.

Example

Two prototype machines produce two angular displacement scales. Are they essentially the same with regard to mean direction and angular variance? The calculated U squared statistic is 0.261. Since this is greater than the critical value of 0.185 [Table 36] the null hypothesis of no difference is rejected. The two prototype machines differ.

Numerical calculation

$$n = 8, m = 10, \sum_{k=1}^{16} d_k = 6.525, \sum_{k=1}^{16} d_k^2 = 3.422$$

$$U^2 = \frac{80}{18^2}\left(3.422 - \frac{6.525 \times 6.525}{18}\right) = 0.261$$

Critical value $U^2_{8,10;\,0.05} = 0.185$ [Table 36].

The calculated value is greater than the critical value.

Reject the hypothesis. The two samples deviate significantly from each other.

Test 98 Watson–Williams test

Object

To test whether the mean angles of two independent circular observations differ significantly from each other.

Limitations

Samples are drawn from a von Mises distribution and the concentration parameter k (>2) must have the same value in each population.

Method

Given two independent random samples of n and m circular observations $\Phi_1, \Phi_2, \ldots, \Phi_n$ and $\Psi_1, \Psi_2, \ldots, \Psi_m$, for each sample, calculate the components of the resultant vectors

$$C_1 = \sum_{i=1}^{n} \cos \Phi_i \quad S_1 = \sum_{i=1}^{n} \sin \Phi_i$$

$$C_2 = \sum_{i=1}^{m} \cos \Psi_i \quad S_2 = \sum_{i=1}^{m} \sin \Psi_i$$

with the resultant lengths

$$R_1 = (C_1^2 + S_1^2)^{\frac{1}{2}} \quad R_2 = (C_2^2 + S_2^2)^{\frac{1}{2}}.$$

The directions of the resultant vectors are given by $\bar{\Phi}$ and $\bar{\Psi}$. For the combined sample, the components of the resultant vector are

$$C = C_1 + C_2 \quad \text{and} \quad S = S_1 + S_2.$$

Hence, the length of the resultant vector is

$$R = (C^2 + S^2)^{\frac{1}{2}}.$$

To test the unknown mean angles of the population use the test statistic

$$F = g(N-2)\frac{R_1 + R_2 - R}{N - (R_1 + R_2)}$$

where $N = n + m$ and $g = 1 - 3/8\hat{k}$, with k determined from

$$\bar{R} = \frac{R_1 + R_2}{N}$$

and Table 37. Reject the null hypothesis if the calculated value F is greater than the critical value $F_{1,N-2}$.

Example

A trainee-building surveyor has calibrated two angular measuring devices. Do they produce similar results? She takes ten measurements from each device and then uses the Watson–Williams test to compare them. Her F test statistic is 8.43, which is greater than the critical value of 8.29 [Table 3]. So the null hypothesis of no difference between the samples is rejected suggesting that the two devices have been calibrated differently.

Numerical calculation

$n = 10, m = 10, N = 20, \nu_1 = 1, \nu_2 = N - 2$
$C_1 = 9.833, \quad C_2 = 9.849, \quad C = 19.682$
$S_1 = -1.558, \quad S_2 = 0.342, \quad S = -1.216$
$R_1 = 9.956, \quad R_2 = 9.854, \quad R = 19.721$
$\bar{R} = 0.991$ for $\hat{k}$ greater than 10, $g = 1$
$\hat{k} = 50.241$ [Table 37]

$$F = \frac{18 \times 0.089}{0.190} = 8.432$$

Critical value $F_{1,18;0.01} = 8.29$ [Table 3].
Reject the null hypothesis.
Hence the mean directions differ significantly.

Test 99 Mardia–Watson–Wheeler test

Object

To test whether two independent random samples from circular observations differ significantly from each other regarding mean angle, angular variance or both.

Limitation

There are no ties between the samples and the populations have a continuous circular distribution.

Method

Consider two independent samples of n and m circular observations $\Phi_1, \Phi_2, \ldots, \Phi_n$ and $\Psi_1, \Psi_2, \ldots, \Psi_m$. We observe the order in which the random samples are arranged and then alter the space between successive sample points in such a way that all these spaces become the same size. Having spaced the sample points equally, the sample points are then ranked. Let $r_1, r_2, \ldots, r_n$ be the ranks of the first sample and $\beta_i = r_i\delta$ $(i = 1, \ldots, n)$ be the angles, where δ and $N = n + m$ are known as uniform scores. Then the resultant vector of the first sample has components

$$C_1 = \sum \cos \beta_i \qquad S_1 = \sum \sin \beta_i$$

and the length of the resultant vector is

$$R_1 = (C^2 + S^2)^{\frac{1}{2}}.$$

The test statistic is given by

$$B = R_1^2.$$

If $B > B_\alpha$, reject the null hypothesis. When $N > 17$, the quantity $\chi^2 = 2(N-1)R_1^2/nm$ has a χ^2-distribution with 2 degrees of freedom if H_0 is true.

Example

A new improved boat navigation system is compared with the old one. Is the way they work similar in terms of the observations taken? A sailor uses the Mardia–Watson–Wheeler test and computes a B statistic of 3.618. This is smaller than the tabulated value of 9.47 [Table 37] so he concludes that there is no difference between the two systems.

Numerical calculation

$n = 6, m = 4, N = 10, \delta = 360°/10 = 36°, \alpha = 0.05$
Here m is the smaller sample size.
For the first sample:
$r_1 = 1, r_2 = 2, r_3 = 3, r_4 = 4, r_5 = 8, r_6 = 9$

$\beta_1 = 36°$, $\beta_2 = 72°$, $\beta_3 = 108°$, $\beta_4 = 144°$, $\beta_5 = 288°$, $\beta_6 = 324°$
$C_1 = 1.118$, $S_1 = 1.539$, $R_1 = 1.902$
$B = 3.618$
Critical value $B_{N,m;\alpha} = B_{10,4;0.05} = 9.47$ [Table 38].
The calculated value B is less than the critical value B_α.
Hence there are no significant differences between the samples. (The second sample would lead to the same result.)

Test 100 Harrison–Kanji–Gadsden test (analysis of variance for angular data)

Object

To test whether the treatment effects of the q independent random samples from von Mises populations differ significantly from each other.

Limitations

1. Samples are drawn from a von Mises population.
2. The concentration parameter k has the same value for each sample.
3. k must be at least 2.

Method

Given a one-way classification situation with μ_0, β_j and e_{ij} denoting the overall mean direction, treatment effect and random error variation respectively, then

$$\Phi_{ij} = \mu_0 + \beta_j + e_{ij}, \quad i = 1, \ldots, p; \quad j = 1, 2, \ldots, q$$

where each observation Φ_{ij} is an independent observation from a von Mises distribution with mean $\mu_0 + \beta_j$ and concentration parameter k.

For the one-way situation, the components of variation are similarly

$$k\left[N - \frac{R^2}{N}\right] = k\left[\sum_{j=1}^{q}\left(\frac{R_{\cdot j}^2}{N_{\cdot j}} - \frac{R^2}{N}\right)\right] + k\left[N - \sum_{j=1}^{q}\left(\frac{R_{\cdot j}^2}{N_{\cdot j}}\right)\right]$$

$$\text{(Total variation)} = \text{(Between variation)} + \text{(Residual variation)}$$

and the test statistic for a large value of k is given by

$$F'_{q-1,N-q} = \beta\left[\frac{(N-q)\left(\sum_{j=1}^{q}\left(\frac{R_{\cdot j}^2}{N_{\cdot j}}\right) - \frac{R^2}{N}\right)}{(q-1)\left\{N - \sum_{j=1}^{q}\left(\frac{R_{\cdot j}^2}{N_{\cdot j}}\right)\right\}}\right]$$

where $\sum_{i=1}^{p}\sum_{j=1}^{q}\cos(\Phi_{ij} - \hat{\mu}_0) = R$, and $\bar{\Phi}_{\cdot j}$ are the jth mean angles with corresponding resultant length $r_{\cdot j}$.

Let $x_{\cdot i}$ and $y_{\cdot j}$ be the rectangular components of $r_{\cdot j}$. Then:

$$r_{\cdot\cdot} = \left[\left(\frac{1}{q}\sum_{j=1}^{q} r_{\cdot j}\cos\bar{\Phi}_{\cdot j}\right)^2 + \left(\frac{1}{q}\sum_{j=1}^{q} r_{\cdot j}\sin\bar{\Phi}_{\cdot j}\right)^2\right]^{\frac{1}{2}}$$

and $R = Nr_{\cdot\cdot}$, $R_{\cdot j} = \sum_{j=1}^{q} \cos(\Phi_{ij} - \bar{\Phi}_{\cdot j})$,

$$\bar{\Phi}_{\cdot j} = \arctan\left(\frac{\bar{y}}{\bar{x}}\right), \quad r_{\cdot j} = [(\bar{x}^2 + \bar{y}^2)]^{\frac{1}{2}}$$

where

$$\bar{x} = \frac{1}{q}[\cos \Phi_{1j} + \cos \Phi_{2j} + \cdots + \cos \Phi_{qj}]$$
$$\bar{y} = \frac{1}{q}[\sin \Phi_{1j} + \sin \Phi_{2j} + \cdots + \sin \Phi_{qj}]$$

$\hat{k}$ is found by calculating the resultant $\bar{R}$ and using Table 37. Here $\bar{R} = R/N$.

Example

Five different magnification systems are compared for their effect on automatic angular differentiation. A flight simulation researcher uses the Harrison–Kanji–Gadsden test and computes the F statistic as 1.628. This is less than the tabulated value of 2.37 [Table 3]. So the researcher concludes that all five magnification systems are equally effective.

Numerical calculation

Magnification	
100	82, 71, 85, 89, 78, 77, 74, 71, 68, 83, 72, 73, 81, 65, 62, 90, 92, 80, 77, 93, 75, 80, 69, 74, 77, 75, 71, 82, 84, 79, 78, 81, 89, 79, 82, 81, 85, 76, 71, 80, 94, 68, 72, 70, 59, 80, 86, 98, 82, 73
200	75, 74, 71, 63, 83, 74, 82, 78, 87, 87, 82, 71, 60, 66, 63, 85, 81, 78, 80, 89, 82, 82, 92, 80, 81, 74, 90, 78, 73, 72, 80, 59, 64, 78, 73, 70, 79, 79, 77, 81, 72, 76, 69, 73, 75, 84, 81, 51, 76, 88
400	70, 76, 79, 86, 77, 86, 77, 90, 88, 82, 84, 70, 87, 61, 71, 89,72, 90, 74, 88, 82, 68, 83, 75, 90, 79, 89, 78, 74, 73, 71, 80, 83, 89, 68, 81, 47, 88, 69, 76, 71, 67, 76, 90, 84, 70, 80, 77, 93, 89
1200	78, 90, 72, 91, 73, 79, 82, 87, 78, 83, 74, 82, 85, 75, 67, 72, 78, 88, 89, 71, 73, 77, 90, 82, 80, 81, 89, 87, 78, 73, 78, 86, 73, 84, 68, 75, 70, 89, 54, 80, 90, 88, 81, 82, 88, 82, 75, 79, 83, 82
400 × 1.3	88, 69, 64, 78, 71, 68, 54, 80, 73, 72, 65, 73, 93, 84, 80, 49, 78, 82, 95, 69, 87, 83, 52, 79, 85, 67, 82, 84, 87, 83, 88, 79, 83, 77, 78, 89, 75, 72, 88, 78, 62, 86, 89, 74, 71, 73, 84, 56, 77, 71

$q = 5, N_{.1} = N_{.2} = \cdots = N_{.q} = 50, N = 250$
$\nu_1 = q - 1 = 4, \nu_2 = N - q = 245$

$$R = 238.550, \sum_{j=1}^{q}\left[\frac{R_{\cdot j}^2}{N_{\cdot j}}\right] = 228.1931, \frac{R^2}{N} = 227.6244$$

Between variation = 0.5687, within variation = 21.8069

$$F'_{q-1,N-q} = \beta\left[\frac{0.142175}{0.089007}\right] = \beta(1.597337)$$

$$\hat{k} = 11.02,\ \frac{1}{\beta} = 1 - \frac{1}{5\hat{k}} - \frac{1}{10\hat{k}^2} \quad \text{or} \quad \beta = 1.01959,$$

where $\bar{R} = \dfrac{R}{N} = 0.954$ [Table 37]

Modified $F' = \beta \times F_{4,245} = 1.01959 \times 1.597337$ or $F'_{4,245} = 1.628$
Critical value $F_{4,\,245;\,0.05} = 2.37$ [Table 3].
Hence there are no significant differences between the treatments.

LIST OF TABLES

Table 1	The normal curve	186
Table 2	Critical values of the t-distribution	189
Table 3	Critical values of the F-distribution	190
Table 4	Fisher z-transformation	194
Table 5	Critical values for the χ^2-distribution	195
Table 6	Critical values of r for the correlation test with $\rho = 0$	196
Table 7	Critical values of g_1 and g_2 for Fisher's cumulant test	197
Table 8	Critical values for the Dixon test of outliers	198
Table 9	Critical values of the Studentized range for multiple comparison	199
Table 10	Critical values of K for the Link–Wallace test	203
Table 11	Critical values for the Dunnett test	205
Table 12	Critical values of M for the Bartlett test	206
Table 13	Critical values for the Hartley test (right-sided)	208
Table 14	Critical values of w/s for the normality test	210
Table 15	Critical values for the Cochran test for variance outliers	211
Table 16	Critical values of D for the Kolmogorov–Smirnov one-sample test	213
Table 17	Critical values of T for the sign test	214
Table 18	Critical values of r for the sign test for paired observations	215
Table 19	Critical values of T for the signed rank test for paired differences	216
Table 20	Critical values of U for the Wilcoxon inversion test	217
Table 21	Critical values of the smallest rank sum for the Wilcoxon–Mann–Whitney test	218
Table 22	The Kruskal–Wallis test	220
Table 23	Critical values for the rank sum difference test (two-sided)	221
Table 24	Critical values for the rank sum maximum test	223
Table 25	Critical values for the Steel test	224
Table 26	Critical values of r_s for the Spearman rank correlation test	226
Table 27	Critical values of S for the Kendall rank correlation test	227
Table 28	Critical values of D for the adjacency test	228
Table 29	Critical values of r for the serial correlation test	228
Table 30	Critical values for the run test on successive differences	229
Table 31	Critical values for the run test (equal sample sizes)	230
Table 32	Critical values for the Wilcoxon–Wilcox test (two-sided)	231
Table 33	Durbin–Watson test bounds	233
Table 34	Modified Rayleigh test (V-test)	235
Table 35	Watson's U_n^2 test	236
Table 36	Watson's two-sample U^2-test	237
Table 37	Maximum likelihood estimate $\hat{k}$ for given $\bar{R}$ in the von Mises case	238
Table 38	Mardia–Watson–Wheeler test	239

TABLES

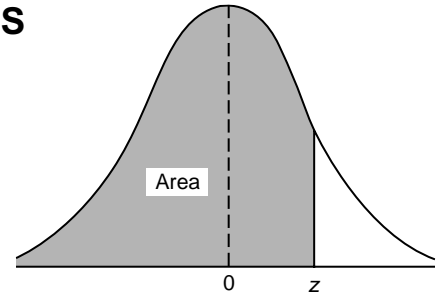

Table 1 The normal curve

(a) Area under the normal curve

z	0.00	0.01	0.02	0.03	0.04	0.05	0.06	0.07	0.08	0.09
−3.4	0.0003	0.0003	0.0003	0.0003	0.0003	0.0003	0.0003	0.0003	0.0003	0.0002
−3.3	0.0005	0.0005	0.0005	0.0004	0.0004	0.0004	0.0004	0.0004	0.0004	0.0003
−3.2	0.0007	0.0007	0.0006	0.0006	0.0006	0.0006	0.0006	0.0005	0.0005	0.0005
−3.1	0.0010	0.0009	0.0009	0.0009	0.0008	0.0008	0.0008	0.0008	0.0007	0.0007
−3.0	0.0013	0.0013	0.0013	0.0012	0.0012	0.0011	0.0011	0.0011	0.0010	0.0010
−2.9	0.0019	0.0018	0.0017	0.0017	0.0016	0.0016	0.0015	0.0015	0.0014	0.0014
−2.8	0.0026	0.0025	0.0024	0.0023	0.0023	0.0022	0.0021	0.0021	0.0020	0.0019
−2.7	0.0035	0.0034	0.0033	0.0032	0.0031	0.0030	0.0029	0.0028	0.0027	0.0026
−2.6	0.0047	0.0045	0.0044	0.0043	0.0041	0.0040	0.0039	0.0038	0.0037	0.0036
−2.5	0.0062	0.0060	0.0059	0.0057	0.0055	0.0054	0.0052	0.0051	0.0049	0.0048
−2.4	0.0082	0.0080	0.0078	0.0075	0.0073	0.0071	0.0069	0.0068	0.0066	0.0064
−2.3	0.0107	0.0104	0.0102	0.0099	0.0096	0.0094	0.0091	0.0089	0.0087	0.0084
−2.2	0.0139	0.0136	0.0132	0.0129	0.0124	0.0122	0.0119	0.0116	0.0113	0.0110
−2.1	0.0179	0.0174	0.0170	0.0166	0.0162	0.0158	0.0154	0.0150	0.0146	0.0143
−2.0	0.0228	0.0222	0.0217	0.0212	0.0207	0.0202	0.0197	0.0192	0.0188	0.0183
−1.9	0.0287	0.0281	0.0274	0.0268	0.0262	0.0256	0.0250	0.0244	0.0239	0.0233
−1.8	0.0359	0.0352	0.0344	0.0336	0.0329	0.0322	0.0314	0.0307	0.0301	0.0294
−1.7	0.0446	0.0436	0.0427	0.0418	0.0409	0.0401	0.0392	0.0384	0.0375	0.0367
−1.6	0.0548	0.0537	0.0526	0.0516	0.0505	0.0495	0.0485	0.0475	0.0465	0.0455
−1.5	0.0668	0.0655	0.0643	0.0630	0.0618	0.0606	0.0594	0.0582	0.0571	0.0559
−1.4	0.0808	0.0793	0.0778	0.0764	0.0749	0.0735	0.0722	0.0708	0.0694	0.0681
−1.3	0.0968	0.0951	0.0934	0.0918	0.0901	0.0885	0.0869	0.0853	0.0838	0.0823
−1.2	0.1151	0.1131	0.1112	0.1093	0.1075	0.1056	0.1038	0.1020	0.1003	0.0985
−1.1	0.1357	0.1335	0.1314	0.1292	0.1271	0.1251	0.1230	0.1210	0.1190	0.1170
−1.0	0.1587	0.1562	0.1539	0.1515	0.1492	0.1469	0.1446	0.1423	0.1401	0.1379
−0.9	0.1841	0.1814	0.1788	0.1762	0.1736	0.1711	0.1685	0.1660	0.1635	0.1611
−0.8	0.2119	0.2090	0.2061	0.2033	0.2005	0.1977	0.1949	0.1922	0.1894	0.1867
−0.7	0.2420	0.2389	0.2358	0.2327	0.2296	0.2266	0.2236	0.2206	0.2177	0.2148
−0.6	0.2743	0.2709	0.2676	0.2643	0.2611	0.2578	0.2546	0.2514	0.2483	0.2451
−0.5	0.3085	0.3050	0.3015	0.2981	0.2946	0.2912	0.2877	0.2843	0.2810	0.2776
−0.4	0.3446	0.3409	0.3372	0.3336	0.3300	0.3264	0.3228	0.3192	0.3156	0.3121
−0.3	0.3821	0.3783	0.3745	0.3707	0.3669	0.3632	0.3594	0.3557	0.3520	0.3483
−0.2	0.4207	0.4168	0.4129	0.4090	0.4052	0.4013	0.3974	0.3936	0.3897	0.3859
−0.1	0.4602	0.4562	0.4522	0.4483	0.4443	0.4404	0.4364	0.4325	0.4286	0.4247
−0.0	0.5000	0.4960	0.4920	0.4880	0.4840	0.4801	0.4761	0.4721	0.4681	0.4641

Table 1(a) continued

z	0.00	0.01	0.02	0.03	0.04	0.05	0.06	0.07	0.08	0.09
0.0	0.5000	0.5040	0.5080	0.5120	0.5160	0.5199	0.5239	0.5279	0.5319	0.5359
0.1	0.5398	0.5438	0.5478	0.5517	0.5557	0.5596	0.5636	0.5675	0.5714	0.5753
0.2	0.5793	0.5832	0.5871	0.5910	0.5948	0.5987	0.6026	0.6064	0.6103	0.6141
0.3	0.6179	0.6217	0.6255	0.6293	0.6331	0.6368	0.6406	0.6443	0.6480	0.6517
0.4	0.6554	0.6591	0.6628	0.6664	0.6700	0.6736	0.6772	0.6808	0.6844	0.6879
0.5	0.6915	0.6950	0.6985	0.7019	0.7054	0.7088	0.7123	0.7157	0.7190	0.7224
0.6	0.7257	0.7291	0.7324	0.7357	0.7389	0.7422	0.7454	0.7486	0.7517	0.7549
0.7	0.7580	0.7611	0.7642	0.7673	0.7704	0.7734	0.7764	0.7794	0.7823	0.7852
0.8	0.7881	0.7910	0.7939	0.7967	0.7995	0.8023	0.8051	0.8078	0.8106	0.8133
0.9	0.8159	0.8186	0.8212	0.8238	0.8264	0.8289	0.8315	0.8340	0.8365	0.8389
1.0	0.8413	0.8438	0.8461	0.8485	0.8508	0.8531	0.8554	0.8577	0.8599	0.8621
1.1	0.8643	0.8665	0.8686	0.8708	0.8729	0.8749	0.8770	0.8790	0.8810	0.8830
1.2	0.8849	0.8869	0.8888	0.8907	0.8925	0.8944	0.8962	0.8980	0.8997	0.9015
1.3	0.9032	0.9049	0.9066	0.9082	0.9099	0.9115	0.9131	0.9147	0.9162	0.9177
1.4	0.9192	0.9207	0.9222	0.9236	0.9251	0.9265	0.9278	0.9292	0.9306	0.9319
1.5	0.9332	0.9345	0.9357	0.9370	0.9382	0.9394	0.9406	0.9418	0.9429	0.9441
1.6	0.9452	0.9463	0.9474	0.9484	0.9495	0.9505	0.9515	0.9525	0.9535	0.9545
1.7	0.9554	0.9564	0.9573	0.9582	0.9591	0.9599	0.9608	0.9616	0.9625	0.9633
1.8	0.9641	0.9649	0.9656	0.9664	0.9671	0.9678	0.9686	0.9693	0.9699	0.9706
1.9	0.9713	0.9719	0.9726	0.9732	0.9738	0.9744	0.9750	0.9756	0.9761	0.9767
2.0	0.9772	0.9778	0.9783	0.9788	0.9793	0.9798	0.9803	0.9808	0.9812	0.9817
2.1	0.9821	0.9826	0.9830	0.9834	0.9838	0.9842	0.9846	0.9850	0.9854	0.9857
2.2	0.9861	0.9864	0.9868	0.9871	0.9875	0.9878	0.9881	0.9884	0.9887	0.9890
2.3	0.9893	0.9896	0.9898	0.9901	0.9904	0.9906	0.9909	0.9911	0.9913	0.9916
2.4	0.9918	0.9920	0.9922	0.9925	0.9927	0.9929	0.9931	0.9932	0.9934	0.9936
2.5	0.9938	0.9940	0.9941	0.9943	0.9945	0.9946	0.9948	0.9949	0.9951	0.9952
2.6	0.9953	0.9955	0.9956	0.9957	0.9959	0.9960	0.9961	0.9962	0.9963	0.9964
2.7	0.9965	0.9966	0.9967	0.9968	0.9969	0.9970	0.9971	0.9972	0.9973	0.9974
2.8	0.9974	0.9975	0.9976	0.9977	0.9977	0.9978	0.9979	0.9979	0.9980	0.9981
2.9	0.9981	0.9982	0.9982	0.9983	0.9984	0.9984	0.9985	0.9985	0.9986	0.9986
3.0	0.9987	0.9987	0.9987	0.9988	0.9988	0.9989	0.9989	0.9989	0.9990	0.9990
3.1	0.9990	0.9991	0.9991	0.9991	0.9992	0.9992	0.9992	0.9992	0.9993	0.9993
3.2	0.9993	0.9993	0.9994	0.9994	0.9994	0.9994	0.9994	0.9995	0.9995	0.9995
3.3	0.9995	0.9995	0.9995	0.9996	0.9996	0.9996	0.9996	0.9996	0.9996	0.9997
3.4	0.9997	0.9997	0.9997	0.9997	0.9997	0.9997	0.9997	0.9997	0.9997	0.9998

Source: Walpole and Myers, 1989

(b)

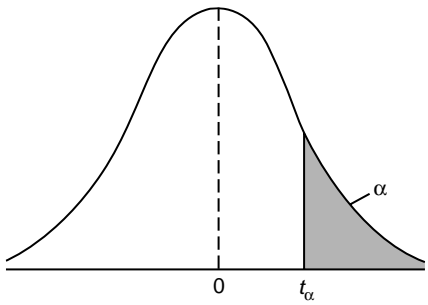

critical values for a standard normal distribution

The normal distribution is symmetrical with respect to $\mu = 0$.

Level of significance α		z
Two-sided	One-sided	
0.001	0.0005	3.29
0.002	0.001	3.09
0.0026	0.0013	3.00
0.01	0.05	2.58
0.02	0.01	2.33
0.0456	0.0228	2.00
0.05	0.025	1.96
0.10	0.05	1.64
0.20	0.10	1.28
0.318	0.159	1.00

Table 2 Critical values of the *t*-distribution

	Level of significance α				
ν	0.10	0.05	0.025	0.01	0.005
1	3.078	6.314	12.706	31.821	63.657
2	1.886	2.920	4.303	6.965	9.925
3	1.638	2.353	3.182	4.541	5.841
4	1.533	2.132	2.776	3.747	4.604
5	1.476	2.015	2.571	3.365	4.032
6	1.440	1.943	2.447	3.143	3.707
7	1.415	1.895	2.365	2.998	3.499
8	1.397	1.860	2.306	2.896	3.355
9	1.383	1.833	2.262	2.821	3.250
10	1.372	1.812	2.228	2.764	3.169
11	1.363	1.796	2.201	2.718	3.106
12	1.356	1.782	2.179	2.681	3.055
13	1.350	1.771	2.160	2.650	3.012
14	1.345	1.761	2.145	2.624	2.977
15	1.341	1.753	2.131	2.602	2.947
16	1.337	1.746	2.120	2.583	2.921
17	1.333	1.740	2.110	2.567	2.898
18	1.330	1.734	2.101	2.552	2.878
19	1.328	1.729	2.093	2.539	2.861
20	1.325	1.725	2.086	2.528	2.845
21	1.323	1.721	2.080	2.518	2.831
22	1.321	1.717	2.074	2.508	2.819
23	1.319	1.714	2.069	2.500	2.807
24	1.318	1.711	2.064	2.492	2.797
25	1.316	1.708	2.060	2.485	2.787
26	1.315	1.706	2.056	2.479	2.779
27	1.314	1.703	2.052	2.473	2.771
28	1.313	1.701	2.048	2.467	2.763
29	1.311	1.699	2.045	2.462	2.756
30	1.310	1.697	2.042	2.457	2.750
∞	1.282	1.645	1.960	2.326	2.576

Source: Fisher and Yates, 1974

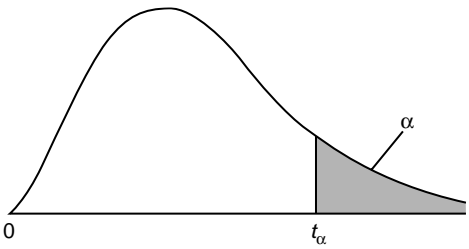

Table 3 Critical values of the *F*-distribution

Level of significance $\alpha = 0.05$

ν_2 \ ν_1	1	2	3	4	5	6	7	8	9
1	161.4	199.5	215.7	224.6	230.2	234.0	236.8	238.9	240.5
2	18.51	19.00	19.16	19.25	19.30	19.33	19.35	19.37	19.38
3	10.13	9.55	9.28	9.12	9.01	8.94	8.89	8.85	8.81
4	7.71	6.94	6.59	6.39	6.26	6.16	6.09	6.04	6.00
5	6.61	5.79	5.41	5.19	5.05	4.95	4.88	4.82	4.77
6	5.99	5.14	4.76	4.53	4.39	4.28	4.21	4.15	4.10
7	5.59	4.74	4.35	4.12	3.97	3.87	3.79	3.73	3.68
8	5.32	4.46	4.07	3.84	3.69	3.58	3.50	3.44	3.39
9	5.12	4.26	3.86	3.63	3.48	3.37	3.29	3.23	3.18
10	4.96	4.10	3.71	3.48	3.33	3.22	3.14	3.07	3.02
11	4.84	3.98	3.59	3.36	3.20	3.09	3.01	2.95	2.90
12	4.75	3.89	3.49	3.26	3.11	3.00	2.91	2.85	2.80
13	4.67	3.81	3.41	3.18	3.03	2.92	2.83	2.77	2.71
14	4.60	3.74	3.34	3.11	2.96	2.85	2.76	2.70	2.65
15	4.54	3.68	3.29	3.06	2.90	2.79	2.71	2.64	2.59
16	4.49	3.63	3.24	3.01	2.85	2.74	2.66	2.59	2.54
17	4.45	3.59	3.20	2.96	2.81	2.70	2.61	2.55	2.49
18	4.41	3.55	3.16	2.93	2.77	2.66	2.58	2.51	2.46
19	4.38	3.52	3.13	2.90	2.74	2.63	2.54	2.48	2.42
20	4.35	3.49	3.10	2.87	2.71	2.60	2.51	2.45	2.39
21	4.32	3.47	3.07	2.84	2.68	2.57	2.49	2.42	2.37
22	4.30	3.44	3.05	2.82	2.66	2.55	2.46	2.40	2.34
23	4.28	3.42	3.03	2.80	2.64	2.53	2.44	2.37	2.32
24	4.26	3.40	3.01	2.78	2.62	2.51	2.42	2.36	2.30
25	4.24	3.39	2.99	2.76	2.60	2.49	2.40	2.34	2.28
26	4.23	3.37	2.98	2.74	2.59	2.47	2.39	2.32	2.27
27	4.21	3.35	2.96	2.73	2.57	2.46	2.37	2.31	2.25
28	4.20	3.34	2.95	2.71	2.56	2.45	2.36	2.29	2.24
29	4.18	3.33	2.93	2.70	2.55	2.43	2.35	2.28	2.22
30	4.17	3.32	2.92	2.69	2.53	2.42	2.33	2.27	2.21
40	4.08	3.23	2.84	2.61	2.45	2.34	2.25	2.18	2.12
60	4.00	3.15	2.76	2.53	2.37	2.25	2.17	2.10	2.04
120	3.92	3.07	2.68	2.45	2.29	2.17	2.09	2.02	1.96
∞	3.84	3.00	2.60	2.37	2.21	2.10	2.01	1.94	1.88

Table 3 continued

Level of significance $\alpha = 0.05$

ν_2 \ ν_1	10	12	15	20	24	30	40	60	120	∞
1	241.9	243.9	245.9	248.0	249.1	250.1	251.1	252.2	253.3	254.3
2	19.40	19.41	19.43	19.45	19.45	19.46	19.47	19.48	19.49	19.50
3	8.79	8.74	8.70	8.66	8.64	8.62	8.59	8.57	8.55	8.53
4	5.96	5.91	5.86	5.80	5.77	5.75	5.72	5.69	5.66	5.63
5	4.74	4.68	4.62	4.56	4.53	4.50	4.46	4.43	4.40	4.36
6	4.06	4.00	3.94	3.87	3.84	3.81	3.77	3.74	3.70	3.67
7	3.64	3.57	3.51	3.44	3.41	3.38	3.34	3.30	3.27	3.23
8	3.35	3.28	3.22	3.15	3.12	3.08	3.04	3.01	2.97	2.93
9	3.14	3.07	3.01	2.94	2.90	2.86	2.83	2.79	2.75	2.71
10	2.98	2.91	2.85	2.77	2.74	2.70	2.66	2.62	2.58	2.54
11	2.85	2.79	2.72	2.65	2.61	2.57	2.53	2.49	2.45	2.40
12	2.75	2.69	2.62	2.54	2.51	2.47	2.43	2.38	2.34	2.30
13	2.67	2.60	2.53	2.46	2.42	2.38	2.34	2.30	2.25	2.21
14	2.60	2.53	2.46	2.39	2.35	2.31	2.27	2.22	2.18	2.13
15	2.54	2.48	2.40	2.33	2.29	2.25	2.20	2.16	2.11	2.07
16	2.49	2.42	2.35	2.28	2.24	2.19	2.15	2.11	2.06	2.01
17	2.45	2.38	2.31	2.23	2.19	2.15	2.10	2.06	2.01	1.96
18	2.41	2.34	2.27	2.19	2.15	2.11	2.06	2.02	1.97	1.92
19	2.38	2.31	2.23	2.16	2.11	2.07	2.03	1.98	1.93	1.88
20	2.35	2.28	2.20	2.12	2.08	2.04	1.99	1.95	1.90	1.84
21	2.32	2.25	2.18	2.10	2.05	2.01	1.96	1.92	1.87	1.81
22	2.30	2.23	2.15	2.07	2.03	1.98	1.94	1.89	1.84	1.78
23	2.27	2.20	2.13	2.05	2.01	1.96	1.91	1.86	1.81	1.76
24	2.25	2.18	2.11	2.03	1.98	1.94	1.89	1.84	1.79	1.73
25	2.24	2.16	2.09	2.01	1.96	1.92	1.87	1.82	1.77	1.71
26	2.22	2.15	2.07	1.99	1.95	1.90	1.85	1.80	1.75	1.69
27	2.20	2.13	2.06	1.97	1.93	1.88	1.84	1.79	1.73	1.67
28	2.19	2.12	2.04	1.96	1.91	1.87	1.82	1.77	1.71	1.65
29	2.18	2.10	2.03	1.94	1.90	1.85	1.81	1.75	1.70	1.64
30	2.16	2.09	2.01	1.93	1.89	1.84	1.79	1.74	1.68	1.62
40	2.08	2.00	1.92	1.84	1.79	1.74	1.69	1.64	1.58	1.51
60	1.99	1.92	1.84	1.75	1.70	1.65	1.59	1.53	1.47	1.39
120	1.91	1.83	1.75	1.66	1.61	1.55	1.50	1.43	1.35	1.25
∞	1.83	1.75	1.67	1.57	1.52	1.46	1.39	1.32	1.22	1.00

Table 3 continued

Level of significance $\alpha = 0.01$

ν_2 \ ν_1	1	2	3	4	5	6	7	8	9
1	4052	4999	5403	5625	5764	5859	5928	5981	6022
2	98.50	99.00	99.17	99.25	99.30	99.33	99.36	99.37	99.39
3	34.12	30.82	29.46	28.71	28.24	27.91	27.67	27.49	27.35
4	21.20	18.00	16.69	15.98	15.52	15.21	14.98	14.80	14.66
5	16.26	13.27	12.06	11.39	10.97	10.67	10.46	10.29	10.16
6	13.75	10.92	9.78	9.15	8.75	8.47	8.26	8.10	7.98
7	12.25	9.55	8.45	7.85	7.46	7.19	6.99	6.84	6.72
8	11.26	8.65	7.59	7.01	6.63	6.37	6.18	6.03	5.91
9	10.56	8.02	6.99	6.42	6.06	5.80	5.61	5.47	5.35
10	10.04	7.56	6.55	5.99	5.64	5.39	5.20	5.06	4.94
11	9.65	7.21	6.22	5.67	5.32	5.07	4.89	4.74	4.63
12	9.33	6.93	5.95	5.41	5.06	4.82	4.64	4.50	4.39
13	9.07	6.70	5.74	5.21	4.86	4.62	4.44	4.30	4.19
14	8.86	6.51	5.56	5.04	4.69	4.46	4.28	4.14	4.03
15	8.68	6.36	5.42	4.89	4.56	4.32	4.14	4.00	3.89
16	8.53	6.23	5.29	4.77	4.44	4.20	4.03	3.89	3.78
17	8.40	6.11	5.18	4.67	4.34	4.10	3.93	3.79	3.68
18	8.29	6.01	5.09	4.58	4.25	4.01	3.84	3.71	3.60
19	8.18	5.93	5.01	4.50	4.17	3.94	3.77	3.63	3.52
20	8.10	5.85	4.94	4.43	4.10	3.87	3.70	3.56	3.46
21	8.02	5.78	4.87	4.37	4.04	3.81	3.64	3.51	3.40
22	7.95	5.72	4.82	4.31	3.99	3.76	3.59	3.45	3.35
23	7.88	5.66	4.76	4.26	3.94	3.71	3.54	3.41	3.30
24	7.82	5.61	4.72	4.22	3.90	3.67	3.50	3.36	3.26
25	7.77	5.57	4.68	4.18	3.85	3.63	3.46	3.32	3.22
26	7.72	5.53	4.64	4.14	3.82	3.59	3.42	3.29	3.18
27	7.68	5.49	4.60	4.11	3.78	3.56	3.39	3.26	3.15
28	7.64	5.45	4.57	4.07	3.75	3.53	3.36	3.23	3.12
29	7.60	5.42	4.54	4.04	3.73	3.50	3.33	3.20	3.09
30	7.56	5.39	4.51	4.02	3.70	3.47	3.30	3.17	3.07
40	7.31	5.18	4.31	3.83	3.51	3.29	3.12	2.99	2.89
60	7.08	4.98	4.13	3.65	3.34	3.12	2.95	2.82	2.72
120	6.85	4.79	3.95	3.48	3.17	2.96	2.79	2.66	2.56
∞	6.63	4.61	3.78	3.32	3.02	2.80	2.64	2.51	2.41

Table 3 continued

Level of significance $\alpha = 0.01$

ν_2 \ ν_1	10	12	15	20	24	30	40	60	120	∞
1	6056	6106	6157	6209	6235	6261	6287	6313	6339	6366
2	99.40	99.42	99.43	99.45	99.46	99.47	99.47	99.48	99.49	99.50
3	27.23	27.05	26.87	26.69	26.60	26.50	26.41	26.32	26.22	26.13
4	14.55	14.37	14.20	14.02	13.39	13.84	13.75	13.65	13.56	13.46
5	10.05	9.89	9.72	9.55	9.47	9.38	9.29	9.20	9.11	9.02
6	7.87	7.72	7.56	7.40	7.31	7.23	7.14	7.06	6.97	6.88
7	6.62	6.47	6.31	6.16	6.07	5.99	5.91	5.82	5.74	5.65
8	5.81	5.67	5.52	5.36	5.28	5.20	5.12	5.03	4.95	4.86
9	5.26	5.11	4.96	4.81	4.73	4.65	4.57	4.48	4.40	4.31
10	4.85	4.71	4.56	4.41	4.33	4.25	4.17	4.08	4.00	3.91
11	4.54	4.40	4.25	4.10	4.02	3.94	3.86	3.78	3.69	3.60
12	4.30	4.16	4.01	3.86	3.78	3.70	3.62	3.54	3.45	3.36
13	4.10	3.96	3.82	3.66	3.59	3.51	3.43	3.34	3.25	3.17
14	3.94	3.80	3.66	3.51	3.43	3.35	3.27	3.18	3.09	3.00
15	3.80	3.67	3.52	3.37	3.29	3.21	3.13	3.05	2.96	2.87
16	3.69	3.55	3.41	3.26	3.18	3.10	3.02	2.93	2.84	2.75
17	3.59	3.46	3.31	3.16	3.08	3.00	2.92	2.83	2.75	2.65
18	3.51	3.37	3.23	3.08	3.00	2.92	2.84	2.75	2.66	2.57
19	3.43	3.30	3.15	3.00	2.92	2.84	2.76	2.67	2.58	2.49
20	3.37	3.23	3.09	2.94	2.86	2.78	2.69	2.61	2.52	2.42
21	3.31	3.17	3.03	2.88	2.80	2.72	2.64	2.55	2.46	2.36
22	3.26	3.12	2.98	2.83	2.75	2.67	2.58	2.50	2.40	2.31
23	3.21	3.07	2.93	2.78	2.70	2.62	2.54	2.45	2.35	2.26
24	3.17	3.03	2.89	2.74	2.66	2.58	2.49	2.40	2.31	2.21
25	3.13	2.99	2.85	2.70	2.62	2.54	2.45	2.36	2.27	2.17
26	3.09	2.96	2.81	2.66	2.58	2.50	2.42	2.33	2.23	2.13
27	3.06	2.93	2.78	2.63	2.55	2.47	2.38	2.29	2.20	2.10
28	3.03	2.90	2.75	2.60	2.52	2.44	2.35	2.26	2.17	2.06
29	3.00	2.87	2.73	2.57	2.49	2.41	2.33	2.23	2.14	2.03
30	2.98	2.84	2.70	2.55	2.47	2.39	2.30	2.21	2.11	2.01
40	2.80	2.66	2.52	2.37	2.29	2.20	2.11	2.02	1.92	1.80
60	2.63	2.50	2.35	2.20	2.12	2.03	1.94	1.84	1.73	1.60
120	2.47	2.34	2.19	2.03	1.95	1.86	1.76	1.66	1.53	1.38
∞	2.32	2.18	2.04	1.88	1.79	1.70	1.59	1.47	1.32	1.00

Source: Pearson and Hartley, 1970

Table 4 Fisher *z*-transformation

$$z(r) = \tfrac{1}{2}\log_{\mathrm{e}}\left(\frac{1+r}{1-r}\right) = \tanh^{-1} r = 1.1513\log_{10}\left(\frac{1+r}{1-r}\right)$$

z	0	1	2	3	4	5	6	7	8	9
0.0	0.0000	0.0100	0.0200	0.0300	0.0400	0.0500	0.0601	0.0701	0.0802	0.0902
0.1	0.1003	0.1104	0.1206	0.1307	0.1409	0.1511	0.1614	0.1717	0.1820	0.1923
0.2	0.2027	0.2132	0.2237	0.2341	0.2448	0.2554	0.2661	0.2769	0.2877	0.2986
0.3	0.3095	0.3205	0.3316	0.3428	0.3541	0.3654	0.3769	0.3884	0.4001	0.4118
0.4	0.4236	0.4356	0.4477	0.4599	0.4722	0.4847	0.4973	0.5101	0.5230	0.5361
0.5	0.5493	0.5627	0.5763	0.5901	0.6042	0.6184	0.6328	0.6475	0.6625	0.6777
0.6	0.6931	0.7089	0.7250	0.7414	0.7582	0.7753	0.7928	0.8107	0.8291	0.8480
0.7	0.8673	0.8872	0.9076	0.9287	0.9505	0.9730	0.9962	1.0203	1.0454	1.0714
0.8	1.0986	1.1270	1.1568	1.1881	1.2212	1.2562	1.2933	1.3331	1.3758	1.4219
0.90	1.4722	1.4775	1.4828	1.4882	1.4937	1.4992	1.5047	1.5103	1.5160	1.5217
0.91	1.5275	1.5334	1.5393	1.5453	1.5513	1.5574	1.5636	1.5698	1.5762	1.5826
0.92	1.5890	1.5956	1.6022	1.6089	1.6157	1.6226	1.6296	1.6366	1.6438	1.6510
0.93	1.6584	1.6658	1.6734	1.6811	1.6888	1.6967	1.7047	1.7129	1.7211	1.7295
0.94	1.7380	1.7467	1.7555	1.7645	1.7736	1.7828	1.7923	1.8019	1.8117	1.8216
0.95	1.8318	1.8421	1.8527	1.8635	1.8745	1.8857	1.8972	1.9090	1.9210	1.9333
0.96	1.9459	1.9588	1.9721	1.9857	1.9996	2.0139	2.0287	2.0439	2.0595	2.0756
0.97	2.0923	2.1095	2.1273	2.1457	2.1649	2.1847	2.2054	2.2269	2.2494	2.2729
0.98	2.2976	2.3235	2.3507	2.3796	2.4101	2.4427	2.4774	2.5147	2.5550	2.5987
0.99	2.6467	2.6995	2.7587	2.8257	2.9031	2.9945	3.1063	3.2504	3.4534	3.8002

Source: Neave, 1978

Table 5 Critical values for the χ^2-distribution

Columns *a* denote the lower boundaries or the left-sided critical values.
Columns *b* denote the upper boundaries or the right-sided critical values.

	Level of significance α							
Two-sided	0.20		0.10		0.05		0.01	
One-sided	0.10		0.05		0.025		0.005	
ν	*a*	*b*	*a*	*b*	*a*	*b*	*a*	*b*
1	0.016	2.71	39.10^{-4}	3.84	98.10^{-5}	5.02	16.10^{-5}	6.63
2	0.21	4.61	0.10	5.99	0.05	7.38	0.02	9.21
3	0.58	6.25	0.35	7.81	0.22	9.35	0.11	11.34
4	1.06	7.78	0.71	9.49	0.48	11.14	0.30	13.28
5	1.61	9.24	1.15	11.07	0.83	12.83	0.55	15.09
6	2.20	10.64	1.64	12.59	1.24	14.45	0.87	16.81
7	2.83	12.02	2.17	14.07	1.69	16.01	1.24	18.48
8	3.49	13.36	2.73	15.51	2.18	17.53	1.65	20.09
9	4.17	14.68	3.33	16.92	2.70	19.02	2.09	21.67
10	4.87	15.99	3.94	18.31	3.25	20.48	2.56	23.21
11	5.58	17.28	4.57	19.68	3.82	21.92	3.05	24.73
12	6.30	18.55	5.23	21.03	4.40	23.34	3.57	26.22
13	7.04	19.81	5.89	22.36	5.01	24.74	4.11	27.69
14	7.79	21.06	6.57	23.68	5.63	26.12	4.66	29.14
15	8.55	22.31	7.26	25.00	6.26	27.49	5.23	30.58
16	9.31	23.54	7.96	26.30	6.91	28.85	5.81	32.00
17	10.09	24.77	8.67	27.59	7.56	30.19	6.41	33.41
18	10.86	25.99	9.39	28.87	8.23	31.53	7.01	34.81
19	11.65	27.20	10.12	30.14	8.91	32.85	7.63	36.19
20	12.44	28.41	10.85	31.41	9.59	34.17	8.26	37.57
21	13.24	29.62	11.59	32.67	10.28	35.48	8.90	38.93
22	14.04	30.81	12.34	33.92	10.98	36.78	9.54	40.29
23	14.85	32.01	13.09	35.17	11.69	38.08	10.20	41.64
24	15.66	33.20	13.85	36.42	12.40	39.36	10.86	42.98
25	16.47	34.38	14.61	37.65	13.12	40.65	11.52	44.31
26	17.29	35.56	15.38	38.89	13.84	41.92	12.20	45.64
27	18.11	36.74	16.15	40.11	14.57	43.19	12.88	46.96
28	18.94	37.92	16.93	41.34	15.31	44.46	13.56	48.28
29	19.77	39.09	17.71	42.56	16.05	45.72	14.26	49.59
30	20.60	40.26	18.49	43.77	16.79	46.98	14.95	50.89
40	29.05	51.81	26.51	55.76	24.43	59.34	22.16	63.69
50	37.69	63.17	34.76	67.50	32.36	71.42	29.71	76.15
60	46.46	74.40	43.19	79.08	40.48	83.30	37.48	88.38
70	55.33	85.53	51.74	90.53	48.76	95.02	45.44	100.43
80	64.28	96.58	60.39	101.88	57.15	106.63	53.54	112.33
90	73.29	107.57	69.13	113.15	65.65	118.14	61.75	124.12
100	82.36	118.50	77.93	124.34	74.22	129.56	70.06	135.81

Table 6 Critical values of r for the correlation test with $\rho = 0$

The distribution is symmetrical with respect to $\rho = 0$.

	Level of significance α				
Two-sided	0.10	0.05	0.02	0.01	0.001
One-sided	0.05	0.025	0.01	0.005	0.0005
$\nu = n - 2$					
1	0.988	0.997	0.9995	0.9999	1.000
2	0.900	0.950	0.980	0.990	0.999
3	0.805	0.878	0.934	0.959	0.991
4	0.729	0.811	0.882	0.917	0.974
5	0.669	0.754	0.833	0.874	0.951
6	0.622	0.707	0.789	0.834	0.925
7	0.582	0.666	0.750	0.798	0.898
8	0.549	0.632	0.716	0.765	0.872
9	0.521	0.602	0.685	0.735	0.847
10	0.497	0.576	0.658	0.708	0.823
11	0.476	0.553	0.634	0.684	0.801
12	0.458	0.532	0.612	0.661	0.780
13	0.441	0.514	0.592	0.641	0.760
14	0.426	0.497	0.574	0.623	0.742
15	0.412	0.482	0.558	0.606	0.725
16	0.400	0.468	0.542	0.590	0.708
17	0.389	0.456	0.528	0.575	0.693
18	0.378	0.444	0.516	0.561	0.679
19	0.369	0.433	0.503	0.549	0.665
20	0.360	0.423	0.492	0.537	0.652
22	0.344	0.404	0.472	0.515	0.629
24	0.330	0.388	0.453	0.496	0.607
25	0.323	0.381	0.445	0.487	0.597
30	0.296	0.349	0.409	0.449	0.554
35	0.275	0.325	0.381	0.418	0.519
40	0.257	0.304	0.358	0.372	0.490
45	0.243	0.288	0.338	0.372	0.415
50	0.231	0.273	0.322	0.354	0.443
55	0.220	0.261	0.307	0.338	0.424
60	0.211	0.250	0.295	0.325	0.408
65	0.203	0.240	0.284	0.312	0.393
70	0.195	0.232	0.274	0.302	0.380
75	0.189	0.224	0.264	0.292	0.368
80	0.183	0.217	0.256	0.283	0.357
85	0.178	0.211	0.249	0.275	0.347
90	0.173	0.205	0.242	0.267	0.338
95	0.168	0.200	0.236	0.260	0.329
100	0.164	0.195	0.230	0.254	0.321
125	0.147	0.174	0.206	0.228	0.288
150	0.134	0.159	0.189	0.208	0.264
175	0.124	0.148	0.174	0.194	0.248
200	0.116	0.138	0.164	0.181	0.235
300	0.095	0.113	0.134	0.148	0.188
500	0.074	0.088	0.104	0.115	0.148
1000	0.052	0.062	0.073	0.081	0.104
2000	0.037	0.044	0.056	0.058	0.074

Source: De Jonge, 1963–4

Table 7 Critical values of g_1 and g_2 for Fisher's cumulant test

The g_1 distribution may be considered as symmetrical with respect to 0;
the g_2 distribution has to be considered as asymmetrical.
The columns a denote the lower boundaries or left-sided critical values.
The columns b denote the upper boundaries or right-sided critical values.

	g_1		g_2			
	Level of significance α					
Two-sided One-sided	0.10 0.05	0.02 0.01	0.10 0.05		0.02 0.01	
n			a	b	a	b
50	0.550	0.812	–	–	–	–
75	0.454	0.664	–	–	–	–
100	0.395	0.576	−0.62	1.53	−0.80	1.53
125	0.354	0.514	−0.57	1.34	−0.74	1.34
150	0.324	0.469	−0.53	1.22	−0.69	1.22
175	0.301	0.434	−0.50	1.11	−0.66	1.11
200	0.282	0.406	−0.47	1.04	−0.62	1.04
250	0.253	0.362	−0.44	0.91	−0.57	0.91
300	0.231	0.331	−0.40	0.82	−0.53	0.82
350	0.214	0.306	−0.37	0.75	−0.49	0.75
400	0.201	0.286	−0.35	0.69	−0.48	0.69
450	0.189	0.270	−0.33	0.65	−0.44	0.65
500	0.180	0.256	−0.32	0.62	−0.42	0.62
550	0.171	0.244	−0.30	0.59	−0.41	0.59
600	0.163	0.234	−0.29	0.55	−0.39	0.55
650	0.157	0.225	−0.28	0.53	−0.38	0.53
700	0.151	0.215	−0.27	0.51	−0.37	0.51
750	0.146	0.208	−0.26	0.49	−0.35	0.49
800	0.142	0.202	−0.25	0.47	−0.34	0.47
850	0.138	0.196	−0.25	0.46	−0.33	0.46
900	0.134	0.190	−0.24	0.44	−0.33	0.44
950	0.130	0.185	−0.23	0.43	−0.32	0.43
1000	0.127	0.180	−0.23	0.42	−0.31	0.42

Source: Geary and Pearson, n.d.; Bennett and Franklin, 1961

Table 8 Critical values for the Dixon test of outliers

Test Statistic	n	Level of significance α						
		0.30	0.20	0.10	0.05	0.02	0.01	0.005
$r_{10} = \dfrac{x_2 - x_1}{x_n - x_1}$	3	0.684	0.781	0.886	0.941	0.976	0.988	0.994
	4	0.471	0.560	0.679	0.765	0.846	0.889	0.926
	5	0.373	0.451	0.557	0.642	0.729	0.780	0.821
	6	0.318	0.386	0.482	0.560	0.644	0.698	0.740
	7	0.281	0.344	0.434	0.507	0.586	0.637	0.680
$r_{11} = \dfrac{x_2 - x_1}{x_{n-1} - x_1}$	8	0.318	0.385	0.479	0.554	0.631	0.683	0.725
	9	0.288	0.352	0.441	0.512	0.587	0.635	0.677
	10	0.265	0.325	0.409	0.477	0.551	0.597	0.639
$r_{21} = \dfrac{x_3 - x_1}{x_{n-1} - x_1}$	11	0.391	0.442	0.517	0.576	0.638	0.679	0.713
	12	0.370	0.419	0.490	0.546	0.605	0.642	0.675
	13	0.351	0.399	0.467	0.521	0.578	0.615	0.649
$r_{22} = \dfrac{x_3 - x_1}{x_{n-2} - x_1}$	14	0.370	0.421	0.492	0.546	0.602	0.641	0.674
	15	0.353	0.402	0.472	0.525	0.579	0.616	0.647
	16	0.338	0.386	0.454	0.507	0.559	0.595	0.624
	17	0.325	0.373	0.438	0.490	0.542	0.577	0.605
	18	0.314	0.361	0.424	0.475	0.527	0.561	0.589
	19	0.304	0.350	0.412	0.462	0.514	0.547	0.575
	20	0.295	0.340	0.401	0.450	0.502	0.535	0.562
	21	0.287	0.331	0.391	0.440	0.491	0.524	0.551
	22	0.280	0.323	0.382	0.430	0.481	0.514	0.541
	23	0.274	0.316	0.374	0.421	0.472	0.505	0.532
	24	0.268	0.310	0.367	0.413	0.464	0.497	0.524
	25	0.262	0.304	0.360	0.406	0.457	0.489	0.516

Source: Dixon and Massey, 1957

Table 9 Critical values of the Studentized range for multiple comparison

Level of significance $\alpha = 0.05$

ν_2 \ K	2	3	4	5	6	7	8	9	10	11	12	13	14	15	16	17	18	19	20
1	17.969	26.98	32.82	37.08	40.41	43.12	45.40	47.36	49.07	50.59	51.96	53.20	54.33	55.36	56.32	57.22	58.04	58.83	59.56
2	6.085	8.33	9.80	10.88	11.74	12.44	13.03	13.54	13.99	14.39	14.75	15.08	15.38	15.65	15.91	16.14	16.37	16.57	16.77
3	4.501	5.91	6.82	7.50	8.04	8.48	8.85	9.18	9.46	9.72	9.95	10.15	10.35	10.52	10.69	10.84	10.98	11.11	11.24
4	3.926	5.04	5.76	6.29	6.71	7.05	7.35	7.60	7.83	8.03	8.21	8.37	8.52	8.66	8.79	8.91	9.03	9.13	9.23
5	3.635	4.60	5.22	5.67	6.03	6.33	6.58	6.80	6.99	7.17	7.32	7.47	7.60	7.72	7.83	7.93	8.03	8.12	8.21
6	3.460	4.34	4.90	5.30	5.63	5.90	6.12	6.32	6.49	6.65	6.79	6.92	7.03	7.14	7.24	7.34	7.43	7.51	7.59
7	3.344	4.16	4.68	5.06	5.36	5.61	5.82	6.00	6.16	6.30	6.43	6.55	6.66	6.76	6.85	6.94	7.02	7.10	7.17
8	3.261	4.04	4.53	4.89	5.17	5.40	5.60	5.77	5.92	6.05	6.18	6.29	6.39	6.48	6.57	6.65	6.73	6.80	6.87
9	3.199	3.95	4.41	4.76	5.02	5.24	5.43	5.59	5.74	5.87	5.98	6.09	6.19	6.28	6.36	6.44	6.51	6.58	6.64
10	3.151	3.88	4.33	4.65	4.91	5.12	5.30	5.46	5.60	5.72	5.83	5.93	6.03	6.11	6.19	6.27	6.34	6.40	6.47
11	3.113	3.82	4.26	4.57	4.82	5.03	5.20	5.35	5.49	5.61	5.71	5.81	5.90	5.98	6.06	6.13	6.20	6.27	6.33
12	3.081	3.77	4.20	4.51	4.75	4.95	5.12	5.27	5.39	5.51	5.61	5.71	5.80	5.88	5.95	6.02	6.09	6.15	6.21
13	3.055	3.73	4.15	4.45	4.69	4.88	5.05	5.19	5.32	5.43	5.53	5.63	5.71	5.79	5.85	5.93	5.99	6.05	6.11
14	3.033	3.70	4.11	4.41	4.64	4.83	4.99	5.13	5.25	5.36	5.46	5.55	5.64	5.71	5.79	5.85	5.91	5.97	6.03
15	3.014	3.67	4.08	4.37	4.59	4.78	4.94	5.08	5.20	5.31	5.40	5.49	5.57	5.65	5.72	5.78	5.85	5.90	5.96
16	2.998	3.65	4.05	4.33	4.56	4.74	4.90	5.03	5.15	5.26	5.35	5.44	5.52	5.59	5.66	5.73	5.79	5.84	5.90
17	2.984	3.63	4.02	4.30	4.52	4.70	4.86	4.99	5.11	5.21	5.31	5.39	5.47	5.54	5.61	5.67	5.73	5.79	5.84
18	2.971	3.61	4.00	4.28	4.49	4.67	4.82	4.96	5.07	5.17	5.27	5.35	5.43	5.50	5.57	5.63	5.69	5.74	5.79
19	2.960	3.59	3.98	4.25	4.47	4.65	4.79	4.92	5.04	5.14	5.23	5.31	5.39	5.46	5.53	5.59	5.65	5.70	5.75
20	2.950	3.58	3.96	4.23	4.45	4.62	4.77	4.90	5.01	5.11	5.20	5.28	5.36	5.43	5.49	5.55	5.61	5.66	5.71
21	2.941	3.56	3.94	4.21	4.43	4.60	4.74	4.87	4.98	5.08	5.17	5.25	5.33	5.40	5.46	5.52	5.58	5.62	5.67
22	2.933	3.55	3.93	4.20	4.41	4.58	4.72	4.85	4.96	5.05	5.15	5.23	5.30	5.37	5.43	5.49	5.55	5.59	5.64
23	2.926	3.54	3.91	4.18	4.39	4.56	4.70	4.83	4.94	5.03	5.12	5.20	5.27	5.34	5.40	5.46	5.52	5.57	5.62
24	2.919	3.53	3.90	4.17	4.37	4.54	4.68	4.81	4.92	5.01	5.10	5.18	5.25	5.32	5.38	5.44	5.49	5.55	5.59

Table 9 continued

ν_2 \ K	2	3	4	5	6	7	8	9	10	11	12	13	14	15	16	17	18	19	20
25	2.913	3.52	3.89	4.16	4.36	4.52	4.66	4.79	4.90	4.99	5.08	5.16	5.23	5.30	5.36	5.42	5.48	5.52	5.57
26	2.907	3.51	3.88	4.14	4.34	4.51	4.65	4.78	4.89	4.97	5.06	5.14	5.21	5.28	5.34	5.40	5.46	5.50	5.55
27	2.902	3.51	3.87	4.13	4.33	4.50	4.63	4.76	4.87	4.96	5.04	5.12	5.19	5.26	5.32	5.38	5.43	5.48	5.53
28	2.897	3.50	3.86	4.12	4.32	4.48	4.62	4.75	4.86	4.94	5.03	5.11	5.18	5.24	5.30	5.36	5.42	5.46	5.51
29	2.892	3.49	3.85	4.11	4.31	4.47	4.61	4.73	4.84	4.93	5.01	5.09	5.16	5.23	5.29	5.35	5.40	5.44	5.49
30	2.888	3.49	3.85	4.10	4.30	4.46	4.60	4.72	4.82	4.92	5.00	5.08	5.15	5.21	5.27	5.33	5.38	5.43	5.47
31	2.884	3.48	3.83	4.09	4.29	4.45	4.59	4.71	4.82	4.91	4.99	5.07	5.14	5.20	5.26	5.32	5.37	5.41	5.46
32	2.881	3.48	3.83	4.09	4.28	4.44	4.58	4.70	4.81	4.89	4.98	5.06	5.13	5.19	5.24	5.30	5.35	5.40	5.45
33	2.877	3.47	3.82	4.08	4.27	4.44	4.57	4.69	4.80	4.88	4.97	5.04	5.11	5.17	5.23	5.29	5.34	5.39	5.44
34	2.874	3.47	3.82	4.07	4.27	4.43	4.56	4.68	4.79	4.87	4.96	5.03	5.10	5.16	5.22	5.28	5.33	5.37	5.42
35	2.871	3.46	3.81	4.07	4.26	4.42	4.55	4.67	4.78	4.86	4.95	5.02	5.09	5.15	5.21	5.27	5.32	5.36	5.41
36	2.868	3.46	3.81	4.06	4.25	4.41	4.55	4.66	4.77	4.85	4.94	5.01	5.08	5.14	5.20	5.26	5.31	5.35	5.40
37	2.865	3.45	3.80	4.05	5.25	4.41	4.54	4.65	4.76	4.84	4.93	5.00	5.08	5.14	5.19	5.25	5.30	5.34	5.39
38	2.863	3.45	3.80	4.05	4.24	4.40	4.53	4.64	4.75	4.84	4.92	5.00	5.07	5.13	5.18	5.24	5.29	5.33	5.38
39	2.861	3.44	3.79	4.04	4.24	4.40	4.53	4.64	4.75	4.83	4.92	4.99	5.06	5.12	5.17	5.23	5.28	5.32	5.37
40	2.858	3.44	3.79	4.04	4.23	4.39	4.52	4.63	4.73	4.82	4.90	4.98	5.04	5.11	5.16	5.22	5.27	5.22	5.36
50	2.841	3.41	3.76	4.00	4.19	4.34	4.47	4.58	4.69	4.76	4.85	4.92	4.99	5.05	5.10	5.15	5.20	5.24	5.29
60	2.829	3.40	3.74	3.98	4.16	4.31	4.44	4.55	4.65	4.73	4.81	4.88	4.94	5.00	5.06	5.11	5.15	5.20	5.24
120	2.800	3.36	3.68	3.92	4.10	4.24	4.36	4.47	4.56	4.64	4.71	4.78	4.84	4.90	4.95	5.00	5.04	5.09	5.13
∞	2.772	3.31	3.63	3.86	4.03	4.17	4.29	4.39	4.47	4.55	4.62	4.68	4.74	4.80	4.85	4.89	4.93	4.97	5.01

Table 9 continued

Level of significance $\alpha = 0.01$

ν_2 \ K	2	3	4	5	6	7	8	9	10	11	12	13	14	15	16	17	18	19	20
1	90.025	135.0	164.3	185.6	202.2	215.8	227.2	237.0	245.6	253.2	260.0	266.2	271.8	277.0	281.8	286.3	290.4	294.3	298.0
2	14.036	19.02	22.29	24.72	26.63	28.20	29.53	30.68	31.69	32.59	33.40	34.13	34.81	35.43	36.00	36.53	37.03	37.50	37.95
3	8.260	10.62	12.17	13.33	14.24	15.00	15.64	16.20	16.69	17.13	17.53	17.89	18.22	18.52	18.81	19.07	19.32	19.55	19.77
4	6.511	8.12	9.17	9.96	10.58	11.10	11.55	11.93	12.27	12.57	12.84	13.09	13.32	13.53	13.73	13.91	14.08	14.24	14.40
5	5.702	6.98	7.80	8.42	8.91	9.32	9.67	9.97	10.24	10.48	10.70	10.89	11.08	11.24	11.40	11.55	11.68	11.81	11.93
6	5.243	6.33	7.08	7.56	7.97	8.32	8.61	8.87	9.10	9.30	9.48	9.65	9.81	9.95	10.08	10.21	10.32	10.43	10.54
7	4.949	5.92	6.54	7.01	7.37	7.68	7.94	8.17	8.37	8.55	8.71	8.86	9.00	9.12	9.24	9.35	9.46	9.55	9.65
8	4.745	5.64	6.20	6.62	6.96	7.24	7.47	7.68	7.86	8.03	8.18	8.31	8.44	8.55	8.66	8.76	8.85	8.94	9.03
9	4.596	5.43	5.96	6.35	6.66	6.91	7.13	7.33	7.49	7.65	7.78	7.91	8.03	8.13	8.23	8.33	8.41	8.49	8.57
10	4.482	5.27	5.77	6.14	6.43	6.67	6.87	7.05	7.21	7.36	7.49	7.60	7.71	7.81	7.91	7.99	8.08	8.15	8.23
11	4.392	5.15	5.62	5.97	6.25	6.48	6.67	6.84	6.99	7.13	7.25	7.36	7.46	7.56	7.65	7.73	7.81	7.88	7.95
12	4.320	5.05	5.50	5.84	6.10	6.32	6.51	6.67	6.81	6.94	7.06	7.17	7.26	7.36	7.44	7.52	7.59	7.66	7.73
13	4.260	4.96	5.40	5.73	5.98	6.19	6.37	6.53	6.67	6.79	6.90	7.01	7.10	7.19	7.27	7.35	7.42	7.48	7.55
14	4.210	4.89	5.32	5.63	5.88	6.08	6.26	6.41	6.54	6.66	6.77	6.87	6.96	7.05	7.13	7.20	7.27	7.33	7.39
15	4.167	4.84	5.25	5.56	5.80	5.99	6.16	6.31	6.44	6.55	6.66	6.76	6.84	6.93	7.00	7.07	7.14	7.20	7.26
16	4.131	4.79	5.19	5.49	5.72	5.92	6.08	6.22	6.35	6.46	6.56	6.66	6.74	6.82	6.90	6.97	7.03	7.09	7.15
17	4.099	4.74	5.14	5.43	5.66	5.85	6.01	6.15	6.27	6.38	6.48	6.57	6.66	6.73	6.81	6.87	6.94	7.00	7.05
18	4.071	4.70	5.09	5.38	5.60	5.79	5.94	6.08	6.20	6.31	6.41	6.50	6.58	6.65	6.73	6.79	6.85	6.91	6.97
19	4.045	4.67	5.05	5.33	5.55	5.73	5.89	6.02	6.14	6.25	6.34	6.43	6.51	6.58	6.65	6.72	6.78	6.84	6.89
20	4.024	4.64	5.02	5.29	5.51	5.69	5.84	5.97	6.09	6.19	6.28	6.37	6.45	6.52	6.59	6.65	6.71	6.77	6.82
21	4.004	4.61	4.99	5.26	5.47	5.65	5.80	5.92	6.04	6.14	6.24	6.32	6.39	6.47	6.53	6.59	6.65	6.70	6.76
22	3.986	4.58	4.96	5.22	5.43	5.61	5.76	5.88	6.00	6.10	6.19	6.27	6.35	6.42	6.48	6.54	6.60	6.65	6.70
23	3.970	4.56	4.93	5.20	5.40	5.57	5.72	5.84	5.96	6.06	6.15	6.23	6.30	6.37	6.43	6.49	6.55	6.60	6.65
24	3.955	4.55	4.91	5.17	5.37	5.54	5.69	5.81	5.92	6.02	6.11	6.19	6.26	6.33	6.39	6.45	6.51	6.56	6.61

Table 9 continued

ν_2 \ K	2	3	4	5	6	7	8	9	10	11	12	13	14	15	16	17	18	19	20
25	3.942	4.52	4.89	5.15	5.34	5.51	5.66	5.78	5.89	5.99	6.07	6.15	6.22	6.29	6.35	6.41	6.47	6.52	6.57
26	3.930	4.50	4.87	5.12	5.32	5.49	5.63	5.75	5.86	5.95	6.04	6.12	6.19	6.26	6.32	6.38	6.43	6.48	6.53
27	3.918	4.49	4.85	5.10	5.30	5.46	5.61	5.72	5.83	5.93	6.01	6.09	6.16	6.22	6.28	6.34	6.40	6.45	6.50
28	3.908	4.47	4.83	5.08	5.28	5.44	5.58	5.70	5.80	5.90	5.98	6.06	6.13	6.19	6.25	6.31	6.37	6.42	6.47
29	3.889	4.45	4.80	5.05	5.24	5.40	5.54	5.65	5.76	5.85	5.93	6.01	6.08	6.14	6.20	6.26	6.31	6.36	6.41
30	3.889	4.45	4.80	5.05	5.24	5.40	5.54	5.65	5.76	5.85	5.93	6.01	6.08	6.14	6.20	6.26	6.31	6.36	6.41
31	3.881	4.44	4.79	5.03	5.22	5.38	5.52	5.63	5.74	5.83	5.91	5.99	6.06	6.12	6.18	6.23	6.29	6.34	6.38
32	3.873	4.43	4.78	5.02	5.21	5.37	5.50	5.61	5.72	5.81	5.89	5.97	6.03	6.09	6.16	6.21	6.26	6.31	6.36
33	3.865	4.42	4.76	5.01	5.19	5.35	5.48	5.59	5.70	5.79	5.87	5.95	6.01	6.07	6.13	6.19	6.24	6.29	6.34
34	3.859	4.41	4.75	4.99	5.18	5.34	5.47	5.58	5.68	5.77	5.86	5.93	5.99	6.05	6.12	6.17	6.22	6.27	6.31
35	3.852	4.41	4.74	4.98	5.16	5.33	5.45	5.56	5.67	5.76	5.84	5.91	5.98	6.04	6.10	6.15	6.20	6.25	6.29
36	3.846	4.40	4.73	4.97	5.15	5.31	5.44	5.55	5.65	5.74	5.82	5.90	5.96	6.02	6.08	6.13	6.18	6.23	6.28
37	3.841	4.39	4.72	4.96	5.14	5.30	5.43	5.54	5.64	5.73	5.81	5.88	5.94	6.00	6.06	6.12	6.17	6.22	6.26
38	3.835	4.38	4.72	4.95	5.13	5.29	5.41	5.52	5.62	5.72	5.80	5.87	5.93	5.99	6.05	6.10	6.15	6.20	6.24
39	3.830	4.38	4.71	4.94	5.12	5.28	5.40	5.51	5.62	5.70	5.78	5.85	5.91	5.97	6.03	6.08	6.13	6.18	6.23
40	3.825	4.37	4.70	4.93	5.11	5.26	5.39	5.50	5.60	5.69	5.76	5.83	5.90	5.96	6.02	6.07	6.12	6.16	6.21
50	3.787	4.32	4.64	4.86	5.04	5.19	5.30	5.41	5.51	5.59	5.67	5.74	5.80	5.86	5.91	5.96	6.01	6.06	6.09
60	3.762	4.28	4.59	4.82	4.99	5.13	5.25	5.36	5.45	5.53	5.60	5.67	5.73	5.78	5.84	5.89	5.93	5.97	6.01
120	3.702	4.20	4.50	4.71	4.87	5.01	5.12	5.21	5.30	5.37	5.44	5.50	5.56	5.61	5.66	5.71	5.75	5.79	5.83
∞	3.643	4.12	4.40	4.60	4.76	4.88	4.99	5.08	5.16	5.23	5.29	5.35	5.40	5.45	5.49	5.54	5.57	5.61	5.65

Source: Sachs, 1972

Table 10 Critical values of K for the Link–Wallace test

Level of significance $\alpha = 0.05$

n \ K	2	3	4	5	6	7	8	9	10	11	12	13	14	15	16	17	18	19	20	30	40	50
2	3.43	2.35	1.74	1.39	1.15	0.99	0.87	0.77	0.70	0.63	0.58	0.54	0.50	0.47	0.443	0.418	0.396	0.376	0.158	0.245	0.187	0.151
3	1.90	1.44	1.14	0.94	0.80	0.70	0.62	0.56	0.51	0.47	0.43	0.40	0.38	0.35	0.335	0.317	0.301	0.287	0.274	0.189	0.146	0.119
4	1.62	1.25	1.01	0.84	0.72	0.63	0.57	0.51	0.47	1.43	0.40	0.37	0.35	0.33	0.310	0.294	0.279	0.266	0.254	0.177	0.136	0.112
5	1.53	1.19	0.96	0.81	0.70	0.61	0.55	0.50	0.45	0.42	0.39	0.36	0.34	0.32	0.303	0.287	0.273	0.260	0.249	0.173	0.134	0.110
6	1.50	1.17	0.95	0.80	0.69	0.61	0.55	0.49	0.45	0.42	0.39	0.36	0.34	0.32	0.302	0.287	0.273	0.260	0.249	0.174	0.135	0.110
7	1.49	1.17	0.95	0.80	0.69	0.61	0.55	0.50	0.45	0.42	0.39	0.36	0.34	0.32	0.304	0.289	0.275	0.262	0.251	0.175	0.136	0.111
8	1.49	1.18	0.96	0.81	0.70	0.62	0.55	0.50	0.46	0.42	0.39	0.37	0.35	0.33	0.308	0.292	0.278	0.265	0.254	0.178	0.138	0.113
9	1.50	1.19	0.97	0.82	0.71	0.62	0.56	0.51	0.47	0.43	0.40	0.37	0.35	0.33	0.312	0.297	0.282	0.269	0.258	0.180	0.140	0.115
10	1.52	1.20	0.98	0.83	0.72	0.63	0.57	0.52	0.47	0.44	0.41	0.38	0.36	0.34	0.317	0.301	0.287	0.274	0.262	0.183	0.142	0.117
11	1.54	1.22	0.99	0.84	0.73	0.64	0.58	0.52	0.48	0.44	0.41	0.38	0.36	0.34	0.322	0.306	0.291	0.278	0.266	0.186	0.145	0.119
12	1.56	1.23	1.01	0.85	0.74	0.65	0.58	0.53	0.49	0.45	0.42	0.39	0.37	0.35	0.327	0.311	0.296	0.282	0.270	0.189	0.147	0.121
13	1.58	1.25	1.02	0.86	0.75	0.66	0.59	0.54	0.49	0.46	0.42	0.40	0.37	0.35	0.332	0.316	0.300	0.287	0.274	0.192	0.149	0.122
14	1.60	1.26	1.03	0.87	0.76	0.67	0.60	0.55	0.50	0.46	0.43	0.40	0.38	0.36	0.337	0.320	0.305	0.291	0.279	0.195	0.152	0.124
15	1.62	1.28	1.05	0.89	0.77	0.68	0.61	0.55	0.51	0.47	0.44	0.41	0.38	0.36	0.342	0.325	0.310	0.295	0.283	0.198	0.154	0.126
16	1.64	1.30	1.06	0.90	0.78	0.69	0.62	0.56	0.52	0.48	0.44	0.41	0.39	0.37	0.348	0.330	0.314	0.300	0.287	0.201	0.156	0.128
17	1.66	1.32	1.08	0.91	0.79	0.70	0.63	0.57	0.52	0.48	0.45	0.42	0.39	0.37	0.352	0.335	0.319	0.304	0.291	0.204	0.158	0.130
18	1.68	1.33	1.09	0.92	0.80	0.71	0.64	0.58	0.53	0.49	0.46	0.43	0.40	0.38	0.357	0.339	0.323	0.308	0.295	0.207	0.161	0.132
19	1.70	1.35	1.10	0.93	0.81	0.72	0.64	0.59	0.54	0.50	0.46	0.43	0.41	0.38	0.362	0.344	0.327	0.312	0.299	0.210	0.163	0.134
20	1.72	1.36	1.12	0.95	0.82	0.73	0.65	0.59	0.54	0.50	0.47	0.44	0.41	0.39	0.367	0.348	0.3.32	0.317	0.303	0.212	0.165	0.135
30	1.92	1.52	1.24	1.05	0.91	0.81	0.73	0.66	0.60	0.56	0.52	0.49	0.46	0.43	0.408	0.387	0.369	0.352	0.337	0.237	0.184	0.151
40	2.08	1.66	1.35	1.14	0.99	0.88	0.79	0.72	0.66	0.61	0.57	0.53	0.50	0.47	0.444	0.422	0.402	0.384	0.367	0.258	0.201	0.165
50	2.23	1.77	1.45	1.22	1.06	0.94	0.85	0.77	0.71	0.65	0.61	0.57	0.53	0.50	0.476	0.453	0.431	0.412	0.394	0.277	0.216	0.177
100	2.81	2.23	1.83	1.55	1.34	1.19	1.07	0.97	0.89	0.83	0.77	0.72	0.67	0.64	0.60	0.573	0.546	0.521	0.499	0.351	0.273	0.224
200	3.61	2.88	2.35	1.99	1.73	1.53	1.38	1.25	1.15	1.06	0.99	0.93	0.87	0.82	0.78	0.74	0.70	0.67	0.64	0.454	0.353	0.290
500	5.15	4.10	3.35	2.84	2.47	2.19	1.97	1.79	1.64	1.52	1.42	1.32	1.24	1.17	1.11	1.06	1.01	0.96	0.92	0.65	0.504	0.414
1000	6.81	5.43	4.44	3.77	3.28	2.90	2.61	2.37	2.18	2.22	1.88	1.76	1.65	1.56	1.47	1.40	1.33	1.27	1.22	0.86	0.669	0.549

Table 10 continued

Level of significance $\alpha = 0.01$

V_2 \ K	2	3	4	5	6	7	8	9	10	11	12	13	14	15	16	17	18	19	20	30	40	50
2	7.92	4.32	2.84	2.10	1.66	1.38	1.17	1.02	0.91	0.82	0.74	0.68	0.63	0.58	0.54	0.51	0.480	0.454	0.430	0.285	0.214	0.172
3	3.14	2.12	1.57	1.25	1.04	0.89	0.78	0.69	0.62	1.57	0.52	0.48	0.45	0.42	0.39	0.37	0.352	0.334	0.318	0.217	0.165	0.134
4	2.48	1.74	1.33	1.08	0.91	0.78	0.69	0.62	0.56	0.51	0.47	0.44	0.41	0.38	0.36	0.34	0.323	0.307	0.293	0.200	0.153	0.125
5	2.24	1.60	1.24	1.02	0.86	0.75	0.66	0.59	0.54	0.49	0.46	0.42	0.40	0.37	0.35	0.33	0.314	0.299	0.285	0.196	0.151	0.123
6	2.14	1.55	1.21	0.99	0.85	0.74	0.65	0.59	0.53	0.49	0.45	0.42	0.39	0.37	0.35	0.33	0.313	0.298	0.284	0.196	0.151	0.123
7	2.10	1.53	1.20	0.99	0.84	0.73	0.65	0.59	0.53	0.49	0.45	0.42	0.39	0.37	0.35	0.33	0.314	0.299	0.286	0.198	0.152	0.124
8	2.09	1.53	1.20	0.99	0.85	0.74	0.66	0.59	0.54	0.49	0.46	0.43	0.40	0.37	0.35	0.33	0.318	0.303	0.289	0.200	0.154	0.126
9	2.09	1.54	1.21	1.00	0.85	0.75	0.66	0.60	0.54	0.50	0.46	0.43	0.40	0.38	0.36	0.34	0.322	0.307	0.293	0.200	0.156	0.127
10	2.10	1.55	1.22	1.01	0.86	0.76	0.67	0.61	0.55	0.51	0.47	0.44	0.41	0.38	0.36	0.34	0.327	0.311	0.297	0.206	0.159	0.129
11	2.11	1.56	1.23	1.02	0.87	0.76	0.68	0.61	0.56	0.51	0.48	0.44	0.42	0.39	0.37	0.35	0.332	0.316	0.302	0.209	0.161	0.132
12	2.13	1.58	1.25	1.04	0.89	0.78	0.69	0.62	0.57	0.52	0.48	0.45	0.42	0.40	0.37	0.35	0.337	0.321	0.306	0.213	0.164	0.134
13	2.15	1.60	1.26	1.05	0.90	0.79	0.70	0.63	0.58	0.53	0.49	0.46	0.43	0.40	0.38	0.36	0.342	0.326	0.311	0.216	0.166	0.136
14	2.18	1.62	1.28	1.06	0.91	0.80	0.71	0.64	0.58	0.54	0.50	0.46	0.43	0.41	0.39	0.36	0.347	0.330	0.316	0.219	0.169	0.138
15	2.20	1.63	1.30	1.08	0.92	0.81	0.72	0.65	0.59	0.54	0.50	0.47	0.44	0.41	0.39	0.37	0.352	0.335	0.320	0.222	0.171	0.140
16	2.22	1.65	1.31	1.09	0.93	0.82	0.73	0.66	0.60	0.55	0.51	0.48	0.45	0.42	0.40	0.38	0.357	0.340	0.325	0.226	0.174	0.142
17	2.25	1.67	1.33	1.10	0.95	0.83	0.74	0.67	0.61	0.56	0.52	0.48	0.45	0.43	0.40	0.38	0.362	0.345	0.329	0.229	0.176	0.144
18	2.27	1.69	1.34	1.12	0.96	0.84	0.75	0.68	0.62	0.57	0.53	0.49	0.46	0.43	0.41	0.39	0.367	0.350	0.334	0.232	0.179	0.146
19	2.30	1.71	1.36	1.13	0.97	0.85	0.76	0.68	0.62	0.57	0.53	0.50	0.46	0.44	0.41	0.39	0.372	0.354	0.338	0.235	0.181	0.148
20	2.32	1.73	1.38	1.14	0.98	0.86	0.77	0.69	0.63	0.58	0.54	0.50	0.47	0.44	0.42	0.40	0.376	0.359	0.343	0.238	0.184	0.150
30	2.59	1.95	1.54	1.27	1.09	0.96	0.85	0.77	0.70	0.65	0.60	0.56	0.52	0.49	0.46	0.44	0.419	0.399	0.381	0.266	0.205	0.168
40	2.80	2.11	1.66	1.38	1.18	1.04	0.93	0.84	0.76	0.70	0.65	0.61	0.57	0.54	0.51	0.48	0.456	0.435	0.415	0.289	0.223	0.183
50	2.99	2.25	1.78	1.48	1.27	1.11	0.99	0.90	0.82	0.75	0.70	0.65	0.61	0.57	0.54	0.51	0.489	0.466	0.446	0.310	0.240	0.196
100	3.74	2.83	2.24	1.86	1.60	1.40	1.25	1.13	1.03	0.95	0.88	0.82	0.77	0.73	0.69	0.65	0.62	0.590	0.564	0.393	0.304	0.248
200	4.79	3.63	2.88	2.39	2.06	1.81	1.61	1.46	1.33	1.23	1.14	1.06	0.99	0.94	0.88	0.84	0.80	0.76	0.73	0.507	0.392	0.320
500	6.81	5.16	4.10	3.41	2.93	2.58	2.30	2.08	1.90	1.75	1.62	1.52	1.42	1.34	1.26	1.20	1.14	1.09	1.04	0.73	0.560	0.458
1000	9.01	6.83	5.42	4.52	3.88	3.41	3.05	2.76	2.52	2.32	2.15	2.01	1.88	1.77	1.68	1.59	1.51	1.44	1.38	0.96	0.743	0.608

Source: Sachs, 1972

Table 11 Critical values for the Dunnett test

Level of significance $\alpha = 0.01$

ν \ K	2	3	4	5	6	7	8	9
5	3.90	4.21	4.43	4.60	4.73	4.85	4.94	5.03
6	3.61	3.88	4.07	4.21	4.33	4.43	4.51	4.59
7	3.42	3.66	3.83	3.96	4.07	4.15	4.23	4.30
8	3.29	3.51	3.67	3.79	3.88	3.96	4.03	4.09
9	3.19	3.40	3.55	3.66	3.75	3.82	3.89	3.94
10	3.11	3.31	3.45	3.56	3.64	3.71	3.78	3.83
11	3.06	3.25	3.38	3.48	3.56	3.63	3.69	3.74
12	3.01	3.19	3.32	3.42	3.50	3.56	3.62	3.67
13	2.97	3.15	3.27	3.37	3.44	3.51	3.56	3.61
14	2.94	3.11	3.23	3.32	3.40	3.46	3.51	3.56
15	2.91	3.08	3.20	3.29	3.36	3.42	3.47	3.52
16	2.88	3.05	3.17	3.26	3.33	3.39	3.44	3.48
17	2.86	3.03	3.14	3.23	3.30	3.36	3.41	3.43
18	2.84	3.01	3.12	3.21	3.27	3.33	3.38	3.42
20	2.81	2.97	3.08	3.17	3.23	3.29	3.34	3.38
24	2.77	2.92	3.03	3.11	3.17	3.22	3.27	3.31
30	2.72	2.87	2.97	3.05	3.11	3.16	3.21	3.24
40	2.68	2.82	2.92	2.99	3.05	3.10	3.14	3.18
60	2.64	2.78	2.87	2.94	3.00	3.04	3.08	3.12
120	2.60	2.73	2.82	2.89	2.94	2.99	3.03	3.06
∞	2.56	2.68	2.77	2.84	2.89	2.93	2.97	3.00

Level of significance $\alpha = 0.05$

ν \ K	2	3	4	5	6	7	8	9
5	2.44	2.68	2.85	2.98	3.08	3.16	3.24	3.30
6	2.34	2.56	2.71	2.83	2.92	3.00	3.07	3.12
7	2.27	2.48	2.62	2.73	2.82	2.89	2.95	3.01
8	2.22	2.42	2.55	2.66	2.74	2.81	2.87	2.92
9	2.18	2.37	2.50	2.60	2.68	2.75	2.81	2.86
10	2.15	2.34	2.47	2.56	2.64	2.70	2.76	2.81
11	2.13	2.31	2.44	2.53	2.60	2.67	2.72	2.77
12	2.11	2.29	2.41	2.50	2.58	2.64	2.69	2.74
13	2.09	2.27	2.39	2.48	2.55	2.61	2.66	2.71
14	2.08	2.25	2.37	2.46	2.53	2.59	2.64	2.69
15	2.07	2.24	2.36	2.44	2.51	2.57	2.62	2.67
16	2.06	2.23	2.34	2.43	2.50	2.56	2.61	2.65
17	2.05	2.22	2.33	2.42	2.49	2.54	2.59	2.64
18	2.04	2.21	2.32	2.41	2.48	2.53	2.58	2.62
20	2.03	2.19	2.30	2.39	2.46	2.51	2.56	2.60
24	2.01	2.17	2.28	2.36	2.43	2.48	2.53	2.57
30	1.99	2.15	2.25	2.33	2.40	2.45	2.50	2.54
40	1.97	2.13	2.23	2.31	2.37	2.42	2.47	2.51
60	1.95	2.10	2.21	2.28	2.35	2.39	2.44	2.48
120	1.93	2.08	2.18	2.26	2.32	2.37	2.41	2.45
∞	1.92	2.06	2.16	2.23	2.29	2.34	2.38	2.46

Source: De Jonge, 1963–4

Table 12 Critical values of *M* for the Bartlett test

C = constant values.

Level of significance $\alpha = 0.01$

K \ C_i	0.0	0.5	1.0	1.5	2.0	2.5	3.0	3.5	4.0	4.5	5.0	6.0	7.0	8.0	9.0	10.0
3	9.21	9.92	10.47	10.78	10.81	10.50	9.83	–	–	–	–	–	–	–	–	–
4	11.34	11.95	12.46	12.86	13.11	13.18	13.03	12.65	12.03	–	–	–	–	–	–	–
5	13.28	13.81	14.30	14.71	15.03	15.25	15.34	15.28	15.06	14.66	14.07	–	–	–	–	–
6	15.09	15.58	16.03	16.44	16.79	17.07	17.27	17.37	17.37	17.24	16.98	16.03	–	–	–	–
7	16.81	17.27	17.70	18.10	18.46	18.77	19.02	19.21	19.32	19.35	19.28	18.84	17.92	–	–	–
8	18.48	18.91	19.32	19.71	20.07	20.39	20.67	20.90	21.08	21.20	21.35	21.13	20.64	19.76	–	–
9	20.09	20.50	20.90	21.28	21.64	21.97	22.26	22.52	22.74	22.91	23.03	23.10	22.91	22.41	21.56	–
10	21.67	22.06	22.45	22.82	23.17	23.50	23.80	24.08	24.32	24.52	24.69	24.90	24.90	24.66	24.15	23.33
11	23.21	23.59	23.97	24.33	24.67	25.00	25.31	25.59	25.85	26.08	26.28	26.57	26.70	26.65	26.38	25.86
12	24.72	25.10	25.46	25.81	26.15	26.48	26.79	27.08	27.35	27.59	27.81	28.16	28.39	28.46	28.37	28.07
13	26.22	26.58	26.93	27.28	27.62	27.94	28.25	28.54	28.81	29.07	29.30	29.70	29.99	30.16	30.19	30.06
14	27.69	28.04	28.39	28.73	29.06	29.38	29.69	29.98	30.26	30.52	30.77	31.19	31.53	31.77	31.89	31.88
15	29.14	29.39	29.83	30.16	30.49	30.80	30.11	31.40	31.68	31.95	32.20	32.66	33.03	33.32	33.51	33.59

Table 12 continued

Level of significance $\alpha = 0.05$

K \ C_i	0.0	0.5	1.0	1.5	2.0	2.5	3.0	3.5	4.0	4.5	5.0	6.0	7.0	8.0	9.0	10.0
3	5.99	6.47	5.89	7.20	7.38	7.39	7.22	–	–	–	–	–	–	–	–	–
4	7.81	8.24	8.63	8.96	9.21	9.38	9.43	9.37	9.18	–	–	–	–	–	–	–
5	9.49	9.88	10.24	10.57	10.86	11.08	11.24	11.32	11.31	11.21	11.02	–	–	–	–	–
6	11.07	11.43	11.78	12.11	12.40	12.65	12.86	13.01	13.11	13.14	13.10	12.78	–	–	–	–
7	12.59	12.94	13.27	13.59	13.88	14.15	14.38	14.58	14.73	14.83	14.88	14.81	14.49	–	–	–
8	14.07	14.40	14.72	15.03	15.32	15.60	15.84	16.06	16.25	16.40	16.51	16.60	16.49	16.16	–	–
9	15.51	15.83	16.14	16.44	16.73	17.01	17.26	17.49	17.70	17.88	18.03	16.22	18.26	18.12	17.79	–
10	16.92	17.23	17.54	17.83	18.12	18.39	18.65	18.89	19.11	19.31	19.48	19.75	19.89	19.89	19.73	19.40
11	18.31	18.61	18.91	19.20	19.48	19.76	20.02	20.26	20.49	20.70	20.89	21.21	21.42	21.52	21.49	21.32
12	19.68	19.97	20.26	20.55	20.83	21.10	21.36	21.61	21.84	22.06	22.27	22.62	22.88	23.06	23.12	23.07
13	21.03	21.32	21.60	21.89	22.16	22.43	22.69	22.94	23.18	23.40	23.62	23.99	24.30	24.53	24.66	24.70
14	22.36	22.65	22.93	23.21	23.48	23.75	24.01	24.26	24.50	24.73	24.95	25.34	25.68	25.95	26.14	26.25
15	23.68	23.97	24.24	24.52	24.79	25.05	25.31	25.56	25.80	26.04	26.26	26.67	27.03	27.33	27.56	27.73

Source: Merrington and Thompson, 1946

Table 13 Critical values for the Hartley test (right-sided)

Level of significance $\alpha = 0.01$

$n-1$ \ K	2	3	4	5	6	7	8	9	10	11	12
2	199	448	729	1036	1362	1705	2063	2432	2813	3204	3605
3	47.5	85	120	151	184	216*	249*	281*	310*	337*	361*
4	23.2	37	49	59	69	79	89	97	106	113	120
5	14.9	22	28	33	38	42	46	50	54	57	60
6	11.1	15.5	19.1	22	25	27	30	32	34	36	37
7	8.89	12.1	14.5	16.5	18.4	20	22	23	24	26	27
8	7.50	9.9	11.7	13.2	14.5	15.8	16.9	17.9	18.9	19.8	21
9	6.54	8.5	9.9	11.1	12.1	13.1	13.9	14.7	15.3	16.0	16.6
10	5.85	7.4	8.6	9.6	10.4	11.1	11.8	12.4	12.9	13.4	13.9
12	4.91	6.1	6.9	7.6	8.2	8.7	9.1	9.5	9.9	10.2	10.6
15	4.07	4.9	5.5	6.0	6.4	6.7	7.1	7.3	7.5	7.8	8.0
20	3.32	3.8	4.3	4.6	4.9	5.1	5.3	5.5	5.6	5.8	5.9
30	2.63	3.0	3.3	3.4	3.6	3.7	3.8	3.9	4.0	4.1	4.2
60	1.96	2.2	2.3	2.4	2.4	2.5	2.5	2.6	2.6	2.7	2.7
∞	1.0	1.0	1.0	1.0	1.0	1.0	1.0	1.0	1.0	1.0	1.0

* The unit digit is uncertain.

Table 13 continued

Level of significance $\alpha = 0.05$

$n-1$ \ K	2	3	4	5	6	7	8	9	10	11	12
2	39.0	87.5	142	202	266	333	403	475	550	626	704
3	15.4	27.8	39.2	50.7	62.0	72.9	83.5	93.9	104	114	124
4	9.60	15.5	20.6	25.2	29.5	33.6	37.5	41.1	44.6	48.0	51.4
5	7.15	10.8	13.7	16.3	18.7	20.8	22.9	24.7	26.5	28.2	29.9
6	5.82	8.38	10.4	12.1	13.7	15.0	16.3	17.5	18.6	19.7	20.7
7	4.99	6.94	8.44	9.70	10.8	11.8	12.7	13.5	14.3	15.1	15.8
8	4.43	6.00	7.18	8.12	9.03	9.78	10.5	11.1	11.7	12.2	12.7
9	4.03	5.34	6.31	7.11	7.80	8.41	8.95	9.45	9.91	10.3	10.7
10	3.72	4.85	5.67	6.34	6.92	7.42	7.87	8.28	8.66	9.01	9.34
12	3.28	4.16	4.79	5.30	5.72	6.09	6.42	6.72	7.00	7.25	7.48
15	2.86	3.54	4.01	4.37	4.68	4.95	5.19	5.40	5.59	5.77	5.93
20	2.46	2.95	3.29	3.54	3.76	3.94	4.10	4.24	4.37	4.49	4.59
30	2.07	2.40	2.61	2.78	2.91	3.02	3.12	3.21	3.29	3.36	3.39
60	1.67	1.85	1.96	2.04	2.11	2.17	2.22	2.26	2.30	2.33	2.36
∞	1.00	1.00	1.00	1.00	1.00	1.00	1.00	1.00	1.00	1.00	1.00

Source: De Jonge, 1963–4

Table 14 Critical values of w/s for the normality test

Columns *a* denote the lower boundaries or the left-sided critical values.
Columns *b* denote the upper boundaries or the right-sided critical values.

n	Level of significance α											
	0.000		0.005		0.01		0.025		0.05		0.10	
	a	*b*	*a*	*b*	*a*	*b*	*a*	*b*	*a*	*b*	*a*	*b*
3	1.732	2.000	1.735	2.000	1.737	2.000	1.745	2.000	1.758	1.999	1.782	1.997
4	1.732	2.449	1.82	2.447	1.87	2.445	1.93	2.439	1.98	2.429	2.04	2.409
5	1.826	2.828	1.98	2.813	2.02	2.803	2.09	2.782	2.15	2.753	2.22	2.712
6	1.826	3.162	2.11	3.115	2.15	3.095	2.22	3.056	2.28	3.012	2.37	2.949
7	1.871	3.464	2.22	3.369	2.26	3.338	2.33	3.282	2.40	3.222	2.49	3.143
8	1.871	3.742	2.31	3.585	2.35	3.543	2.43	3.471	2.50	3.399	2.59	3.308
9	1.897	4.000	2.39	3.772	2.44	3.720	2.51	3.634	2.59	3.552	2.68	3.449
10	1.897	4.243	2.46	3.935	2.51	3.875	2.59	3.777	2.67	3.685	2.76	3.57
11	1.915	4.472	2.53	4.079	2.58	4.012	2.66	3.903	2.74	3.80	2.84	3.68
12	1.915	4.690	2.59	4.208	2.64	4.134	2.72	4.02	2.80	3.91	2.90	3.78
13	1.927	4.899	2.64	4.325	2.70	4.244	2.78	4.12	2.86	4.00	2.96	3.87
14	1.927	5.099	2.70	4.431	2.75	4.34	2.83	4.21	2.92	4.09	3.02	3.95
15	1.936	5.292	2.74	4.53	2.80	4.44	2.88	4.29	2.97	4.17	3.07	4.02
16	1.936	5.477	2.79	4.62	2.84	4.52	2.93	4.37	3.01	4.24	3.12	4.09
17	1.944	5.657	2.83	4.70	2.88	4.60	2.97	4.44	3.06	4.31	3.17	4.15
18	1.944	5.831	2.87	4.78	2.92	4.67	3.01	4.51	3.10	4.37	3.21	4.21
19	1.949	6.000	2.90	4.85	2.96	4.74	3.05	4.56	3.14	4.43	3.25	4.27
20	1.949	6.164	2.94	4.91	2.99	4.80	3.09	4.63	3.18	4.49	3.29	4.32
25	1.961	6.93	3.09	5.19	3.15	5.06	3.24	4.87	3.34	4.71	3.45	4.53
30	1.966	7.62	3.21	5.40	3.27	5.26	3.37	5.06	3.47	4.89	3.59	4.70
35	1.972	8.25	3.32	5.57	3.38	5.42	3.48	5.21	3.58	5.04	3.70	4.84
40	1.975	8.83	3.41	5.71	3.47	5.56	3.57	5.34	3.67	5.16	3.79	4.96
45	1.978	9.38	3.49	5.83	3.55	5.67	3.66	5.45	3.75	5.26	3.88	5.06
50	1.980	9.90	3.56	5.93	3.62	5.77	3.73	5.54	3.83	5.35	3.95	5.14
55	1.982	10.39	3.62	6.02	3.69	5.86	3.80	5.63	3.90	5.43	4.02	5.22
60	1.983	10.86	3.68	6.10	3.75	5.94	3.86	5.70	3.96	5.51	4.08	5.29
65	1.985	11.31	3.74	6.17	3.80	6.01	3.91	5.77	4.01	5.57	4.14	5.35
70	1.986	11.75	3.79	6.24	3.85	6.07	3.96	5.83	4.06	5.63	4.19	5.41
75	1.987	12.17	3.83	6.30	3.90	6.13	4.01	5.88	4.11	5.68	4.24	5.46
80	1.987	12.57	3.88	6.35	3.94	6.18	4.05	5.93	4.16	5.73	4.28	5.51
85	1.988	12.96	3.92	6.40	3.99	6.23	4.09	5.98	4.20	5.78	4.33	5.56
90	1.989	13.34	3.96	6.45	4.02	6.27	4.13	6.03	4.24	5.82	4.36	5.60
95	1.990	13.71	3.99	6.49	4.06	6.32	4.17	6.07	4.27	5.86	4.40	5.64
100	1.990	14.07	4.03	6.53	4.10	6.36	4.21	6.11	4.31	5.90	4.44	5.68
150	1.993	17.26	4.32	6.82	4.38	6.64	4.48	6.39	4.59	6.18	4.72	5.96
200	1.995	19.95	4.53	7.01	4.59	6.84	4.68	6.60	4.78	6.39	4.90	6.15
500	1.998	31.59	5.06	7.60	5.13	7.42	5.25	7.15	5.47	6.94	5.49	6.72
1000	1.999	44.70	5.50	7.99	5.57	7.80	5.68	7.54	5.79	7.33	5.92	7.11

Source: Sachs, 1972

Table 15 Critical values for the Cochran test for variance outliers

Degrees of freedom $\nu = n - 1$.

Level of significance $\alpha = 0.01$

K \ ν_x	1	2	3	4	5	6	7	8	9	10	16	36	144	∞
2	0.9999	0.9950	0.9794	0.9586	0.9373	0.9172	0.8988	0.8823	0.8674	0.8539	0.7949	0.7067	0.6062	0.5000
3	0.9933	0.9423	0.8831	0.8335	0.7933	0.7606	0.7335	0.7107	0.6912	0.6743	0.6059	0.5153	0.4230	0.3333
4	0.9676	0.8643	0.7814	0.7212	0.6761	0.6410	0.6129	0.5897	0.5702	0.5536	0.4884	0.4057	0.3251	0.2500
5	0.9279	0.7885	0.6957	0.6329	0.5875	0.5531	0.5259	0.5037	0.4854	0.4697	0.4094	0.3351	0.2644	0.2000
6	0.8828	0.7218	0.6258	0.5635	0.5195	0.4866	0.4608	0.4401	0.4229	0.4084	0.3529	0.2858	0.2229	0.1667
7	0.8376	0.6644	0.5685	0.5080	0.4659	0.4347	0.4105	0.3911	0.3751	0.3616	0.3105	0.2494	0.1929	0.1429
8	0.7945	0.6152	0.5209	0.4627	0.4226	0.3932	0.3704	0.3522	0.3373	0.3248	0.2779	0.2214	0.1700	0.1250
9	0.7544	0.5727	0.4810	0.4251	0.3870	0.3592	0.3378	0.3207	0.3067	0.2950	0.2514	0.1992	0.1521	0.1111
10	0.7175	0.5358	0.4469	0.3934	0.3572	0.3308	0.3106	0.2945	0.2813	0.2704	0.2297	0.1811	0.1376	0.1000
12	0.6528	0.4751	0.3919	0.3428	0.3099	0.2861	0.2680	0.2535	0.2419	0.2320	0.1961	0.1535	0.1157	0.0833
15	0.5747	0.4069	0.3317	0.2882	0.2593	0.2386	0.2228	0.2104	0.2002	0.1918	0.1612	0.1251	0.0934	0.0667
20	0.4799	0.3297	0.2654	0.2288	0.2048	0.1877	0.1748	0.1646	0.1567	0.1501	0.1248	0.0960	0.0709	0.0500
24	0.4247	0.2871	0.2295	0.1970	0.1759	0.1608	0.1495	0.1406	0.1338	0.1283	0.1060	0.0810	0.0595	0.0417
30	0.3632	0.2412	0.1913	0.1635	0.1454	0.1327	0.1232	0.1157	0.1100	0.1054	0.0867	0.0658	0.0480	0.0333
40	0.2940	0.1915	0.1508	0.1281	0.1135	0.1033	0.0957	0.0898	0.0853	0.0816	0.0668	0.0503	0.0363	0.0250
60	0.2151	0.1371	0.1069	0.0902	0.0796	0.0722	0.0668	0.0625	0.0594	0.0567	0.0461	0.0344	0.0245	0.0167
120	0.1225	0.0759	0.0585	0.0489	0.0429	0.0387	0.0357	0.0334	0.0316	0.0302	0.0242	0.0178	0.0125	0.0083
∞	0	0	0	0	0	0	0	0	0	0	0	0	0	0

Table 15 continued

Level of significance $\alpha = 0.05$

K \ ν_x	1	2	3	4	5	6	7	8	9	10	16	36	144	∞
2	0.9985	0.9750	0.9392	0.9057	0.8772	0.8534	0.8332	0.8159	0.8010	0.7880	0.7341	0.6602	0.5813	0.5000
3	0.9669	0.8709	0.7977	0.7457	0.7071	0.6771	0.6530	0.6333	0.6167	0.6025	0.5466	0.4748	0.4031	0.3333
4	0.9065	0.7679	0.6841	0.6287	0.5895	0.5598	0.5365	0.5175	0.5017	0.4884	0.4366	0.3720	0.3093	0.2500
5	0.8412	0.6838	0.5981	0.5441	0.5065	0.4783	0.4564	0.4387	0.4241	0.4118	0.3645	0.3066	0.2513	0.2000
6	0.7808	0.6161	0.5321	0.4803	0.4447	0.4184	0.3980	0.3817	0.3682	0.3568	0.3135	0.2612	0.2119	0.1667
7	0.7271	0.5612	0.4800	0.4307	0.3974	0.3726	0.3535	0.3384	0.3259	0.3154	0.2756	0.2278	0.1833	0.1429
8	0.6798	0.5157	0.4377	0.3910	0.3595	0.3362	0.3185	0.3043	0.2926	0.2829	0.2462	0.2022	0.1616	0.1250
9	0.6385	0.4775	0.4027	0.3584	0.3286	0.3067	0.2901	0.2768	0.2659	0.2568	0.2226	0.1820	0.1446	0.1111
10	0.6020	0.4450	0.3733	0.3311	0.3029	0.2823	0.2666	0.2541	0.2439	0.2353	0.2032	0.1655	0.1308	0.1000
12	0.5410	0.3924	0.3264	0.2880	0.2624	0.2439	0.2299	0.2187	0.2098	0.2020	0.1737	0.1403	0.1100	0.0833
15	0.4709	0.3346	0.2758	0.2419	0.2195	0.2034	0.1911	0.1815	0.1736	0.1671	0.1429	0.1144	0.0889	0.0667
20	0.3894	0.2705	0.2205	0.1921	0.1735	O.1602	0.1501	0.1422	0.1357	0.1303	0.1108	0.0879	0.0675	0.0500
24	0.3434	0.2354	0.1907	0.1656	0.1493	0.1374	0.1286	0.1216	0.1160	0.1113	0.0942	0.0743	0.0567	0.0417
30	0.2929	0.1980	0.1593	0.1377	0.1237	0.1137	0.1061	0.1002	0.0958	0.0921	0.0771	0.0604	0.0457	0.0333
40	0.2370	0.1576	0.1259	0.1082	0.0968	0.0887	0.0827	0.0780	0.0745	0.0713	0.0595	0.0462	0.0347	0.0250
60	0.1737	0.1131	0.0895	0.0765	0.0682	0.0623	0.0583	0.0552	0.0520	0.0497	0.0411	0.0316	0.0234	0.0167
120	0.0998	0.0632	0.0495	0.0419	0.0371	0.0337	0.0312	0.0292	0.0279	0.0266	0.0218	0.0165	0.0120	0.0083
∞	0	0	0	0	0	0	0	0	0	0	0	0	0	0

Source: Dixon and Massey, 1957

Table 16 Critical values of *D* for the Kolmogorov–Smirnov one-sample test

D = maximum values of the differences.

n	Level of significance α				
	0.20	0.15	0.10	0.05	0.01
1	0.900	0.925	0.950	0.975	0.995
2	0.684	0.726	0.776	0.842	0.929
3	0.565	0.597	0.642	0.708	0.823
4	0.494	0.525	0.564	0.624	0.733
5	0.446	0.474	0.510	0.565	0.669
6	0.410	0.436	0.470	0.521	0.618
7	0.381	0.405	0.438	0.486	0.577
8	0.358	0.381	0.411	0.457	0.543
9	0.339	0.360	0.388	0.432	0.514
10	0.322	0.342	0.368	0.410	0.490
11	0.307	0.326	0.352	0.391	0.468
12	0.295	0.313	0.338	0.375	0.450
13	0.284	0.302	0.325	0.361	0.433
14	0.274	0.292	0.314	0.349	0.418
15	0.266	0.283	0.304	0.338	0.404
16	0.258	0.274	0.295	0.328	0.392
17	0.250	0.266	0.286	0.318	0.381
18	0.244	0.259	0.278	0.309	0.371
19	0.237	0.252	0.272	0.301	0.363
20	0.231	0.246	0.264	0.294	0.356
25	0.21	0.22	0.24	0.27	0.32
30	0.19	0.20	0.22	0.24	0.29
35	0.18	0.19	0.21	0.23	0.27
Over 35	$\frac{1.07}{\sqrt{n}}$	$\frac{1.14}{\sqrt{n}}$	$\frac{1.22}{\sqrt{n}}$	$\frac{1.36}{\sqrt{n}}$	$\frac{1.63}{\sqrt{n}}$

Source: Massey, 1951

Table 17 Critical values of *T* for the sign test

Level of significance α					Level of significance α				
Two-sided One-sided	0.10 0.05	0.05 0.025	0.02 0.01	0.01 0.005	Two-sided One-sided	0.10 0.05	0.05 0.025	0.02 0.01	0.01 0.005
n					n				
1	–	–	–	–	31	11	13	15	17
2	–	–	–	–	32	12	14	16	16
3	–	–	–	–	33	11	13	15	17
4	–	–	–	–	34	12	14	16	16
5	5	–	–	–	35	11	13	15	17
6	6	6	–	–	36	12	14	16	18
7	7	7	7	–	37	11	13	17	17
8	6	8	8	8	38	12	14	16	18
9	7	7	9	9	39	13	15	17	17
10	8	8	10	10	40	12	14	16	18
11	7	9	9	11	45	13	15	17	19
12	8	8	10	10	46	14	16	18	20
13	7	9	11	11	49	13	15	19	19
14	8	10	10	12	50	14	16	18	20
15	9	9	11	11	55	15	17	19	21
16	8	10	12	12	56	14	16	18	20
17	9	9	11	13	59	15	17	19	21
18	8	10	12	12	60	14	18	20	22
19	9	11	11	13	65	15	17	21	23
20	10	10	12	14	66	16	18	20	22
21	9	11	13	13	69	15	19	23	25
22	10	12	12	14	70	16	18	22	24
23	9	11	13	15	75	17	19	23	25
24	10	12	14	14	76	16	20	22	24
25	11	11	13	15	79	17	19	23	25
26	10	12	14	14	80	16	20	22	24
27	11	13	13	15	89	17	21	23	27
28	10	12	14	16	90	18	20	24	26
29	11	13	15	15	99	19	21	25	27
30	10	12	14	16	100	18	22	26	28

Source: Wijvekate, 1962

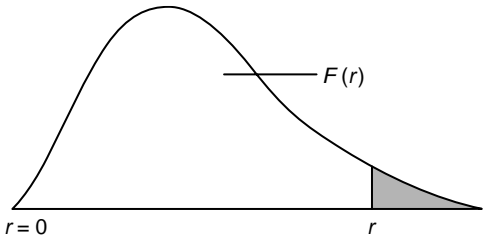

Table 18 Critical values of *r* for the sign test for paired observations

N is the total number of equally probable dichotomous events, r the smaller of the number of events of either kind. If $r \leq r_{N;\alpha}$ then there are too few events of one kind at the $1 - \alpha$ confidence level. For large values of N, r is approximately distributed as z. Use $\mu = N/2$, $\sigma = \sqrt{N}/2$ and $Z_\alpha = (\mu - r_{N;\alpha})/\sigma$.

N	$r_{N;0.10}$	$r_{N;0.05}$	$r_{N;0.01}$	$r_{N;0.005}$	$r_{N;0.001}$
8	1	0	0		
10	1	1	0	0	
12	2	2	1	0	0
14	3	2	1	0	0
16	4	3	1	0	0
18	5	4	3	2	1
20	5	5	3	3	2
22	6	5	4	4	3
25	7	7	5	5	4
30	10	9	7	6	5
35	12	11	9	8	7
40	14	13	11	10	9
45	16	15	13	12	11
50	18	17	15	15	13
55	20	19	17	17	15

Source: Dixon and Massey, 1957

Table 19 Critical values of *T* for the signed rank test for paired differences

n is the number of pairs of observations.

n	Level of significance α					*n*	Level of significance α				
	Two-sided			One-sided			Two-sided			One-sided	
	0.05	0.01	0.001	0.05	0.01		0.05	0.01	0.001	0.05	0.01
6	0			2		36	208	171	130	227	185
7	2			3	0	37	221	182	140	241	198
8	3	0		5	1	38	235	194	150	256	211
9	5	1		8	3	39	249	207	161	271	224
10	8	3		10	5	40	264	220	172	286	238
11	10	5	0	13	7	41	279	233	183	302	252
12	13	7	1	17	9	42	294	247	195	319	266
13	17	9	2	21	12	43	310	261	207	336	281
14	21	12	4	25	15	44	327	276	220	353	296
15	25	15	6	30	19	45	343	291	233	371	312
16	29	19	8	35	23	46	361	307	246	389	328
17	34	23	11	41	27	47	378	322	260	407	345
18	40	27	14	47	32	48	396	339	274	426	362
19	46	32	18	53	37	49	415	355	289	446	379
20	52	37	21	60	43	50	434	373	304	466	397
21	58	42	25	67	49	51	453	390	319	486	416
22	65	48	30	75	55	52	473	408	335	507	434
23	73	54	35	83	62	53	494	427	351	429	454
24	81	61	40	91	69	54	514	445	368	550	473
25	89	68	45	100	76	55	536	465	385	573	493
26	98	75	51	110	84	56	557	484	402	595	514
27	107	83	57	119	92	57	579	504	420	618	535
28	116	91	64	130	101	58	602	525	438	642	556
29	126	100	71	140	110	59	625	546	457	666	578
30	137	109	78	151	120	60	648	567	476	690	600
31	147	118	86	163	130	61	672	589	495	715	623
32	159	128	94	175	140	62	697	611	515	741	646
33	170	138	102	187	151	63	721	634	535	767	669
34	182	148	111	200	162	64	747	657	556	793	693
35	195	159	120	213	173	65	772	681	577	820	718

Source: Sachs, 1972

Table 20 Critical values of *U* for the Wilcoxon inversion test

n_1 = number of elements in the largest sample;
n_2 = number of elements in the smallest sample.

		Level of significance α						Level of significance α			
Two-sided One-sided		0.10 0.05	0.05 0.025	0.02 0.01	0.01 0.005	Two-sided One-sided		0.10 0.05	0.05 0.025	0.02 0.01	0.01 0.005
n_1	n_2					n_1	n_2				
3	3	0	–	–	–	9	2	1	0	–	–
4	3	0	–	–	–	9	3	4	2	1	0
4	4	1	0	–	–	9	4	6	4	3	1
						9	5	9	7	5	3
5	2	0	–	–	–	9	6	12	10	7	5
5	3	1	0	–	–	9	7	15	12	9	7
5	4	2	1	0	–	9	8	18	15	12	9
5	5	4	2	1	0	9	9	21	17	14	11
6	2	0	–	–	–	10	2	1	0		
6	3	2	1	–	–	10	3	4	3	1	0
6	4	3	2	1	0	10	4	7	5	3	2
6	5	5	3	2	1	10	5	11	8	6	4
6	6	7	5	3	2	10	6	14	11	8	6
						10	7	17	14	11	9
7	2	0	–	–	–	10	8	20	17	13	11
7	3	2	1	0	–	10	9	24	20	16	13
7	4	4	3	1	0	10	10	27	23	19	16
7	5	6	5	3	1						
7	6	8	6	4	3						
7	7	11	8	6	4						
8	2	1	0	–	–						
8	3	3	2	0	–						
8	4	5	4	2	1						
8	5	8	6	4	2						
8	6	10	8	6	4						
8	7	13	10	7	6						
8	8	15	13	9	7						

Source: Wijvekate, 1962

Table 21 Critical values of the smallest rank sum for the Wilcoxon–Mann–Whitney test

n_1 = number of elements in the largest sample;
n_2 = number of elements in the smallest sample.

		Level of significance α						Level of significance α			
Two-sided		0.20	0.10	0.05	0.01	Two-sided		0.20	0.10	0.05	0.01
One-sided		0.10	0.05	0.025	0.005	One-sided		0.10	0.05	0.025	0.005
n_1	n_2					n_1	n_2				
3	2	3	–	–	–	10	6	38	35	32	27
3	3	7	6	–	–	10	7	49	45	42	37
4	2	3	–	–	–	10	8	60	56	53	47
4	3	7	6	–	–	10	9	73	69	65	58
4	4	13	11	10	–	10	10	87	82	78	71
5	2	4	3	–	–	11	1	1	–	–	–
5	3	8	7	6	–	11	2	6	4	3	–
5	4	14	12	11	–	11	3	13	11	9	6
5	5	20	19	17	15	11	4	21	18	16	12
						11	5	30	27	24	20
6	2	4	3	–	–	11	6	40	37	34	28
6	3	9	8	7	–	11	7	51	47	44	38
6	4	15	13	12	10	11	8	63	59	55	49
6	5	22	20	18	16	11	9	76	72	68	61
6	6	30	28	26	13	11	10	91	86	81	73
						11	11	106	100	96	87
7	2	4	3	–	–						
7	3	10	8	7	–	12	1	1	–	–	–
7	4	16	14	13	10	12	2	7	5	4	–
7	5	23	21	20	16	12	3	14	11	10	7
7	6	32	29	27	24	12	4	22	19	17	13
7	7	41	39	36	32	12	5	32	28	26	21
						12	6	42	38	35	30
8	2	5	4	3	–	12	7	54	49	46	40
8	3	11	9	8	–	12	8	66	62	58	51
8	4	17	15	14	11	12	9	80	75	71	63
8	5	25	23	21	17	12	10	94	89	84	76
8	6	34	31	29	25	12	11	110	104	99	90
8	7	44	41	38	34	12	12	127	120	115	105
8	8	55	51	49	43						
						13	1	–	–	–	–
9	1	1	–	–	–	13	2	7	5	4	–
9	2	5	4	3	–	13	3	15	12	10	7
9	3	11	9	8	6	13	4	23	20	18	14
9	4	19	16	14	11	13	5	33	30	27	22
9	5	27	24	22	18	13	6	44	40	37	31
9	6	36	33	31	26	13	7	56	52	48	44
9	7	46	43	40	35	13	8	69	64	60	53
9	8	58	54	51	45	13	9	83	78	73	65
9	9	70	66	62	56	13	10	98	92	88	79
						13	11	114	108	103	93
10	1	1	–	–	–	13	12	131	125	119	109
10	2	6	4	3	–	13	13	149	142	136	125
10	3	12	10	9	6						
10	4	20	17	15	12						
10	5	28	26	23	19						

Table 21 continued

		Level of significance α						Level of significance α			
Two-sided		0.20	0.10	0.05	0.01	Two-sided		0.20	0.10	0.05	0.01
One-sided		0.10	0.05	0.025	0.005	One-sided		0.10	0.05	0.025	0.005
n_1	n_2					n_1	n_2				
14	1	1	–	–	–	17	4	28	25	21	16
14	2	7	5	4	–	17	5	40	35	32	25
14	3	16	13	11	7	17	6	52	47	43	36
14	4	25	21	19	14	17	7	66	61	56	47
14	5	35	31	28	22	17	8	81	75	70	60
14	6	46	42	38	32	17	9	97	90	84	74
14	7	59	54	50	43	17	10	113	106	100	89
14	8	72	67	62	54	17	11	131	123	117	105
14	9	86	81	76	67	17	12	150	142	135	122
14	10	102	96	91	81	17	13	170	161	154	140
14	11	118	112	106	96	17	14	190	182	174	159
14	12	136	129	123	112	17	15	212	203	195	180
14	13	154	147	141	129	17	16	235	225	217	201
14	14	174	166	160	147	17	17	259	249	240	223
15	1	1	–	–	–	18	1	1	–	–	–
15	2	8	6	4	–	18	2	9	7	5	–
15	3	16	13	11	8	18	3	19	15	13	8
15	4	26	22	20	15	18	4	30	26	22	16
15	5	37	33	29	23	18	5	42	37	33	26
15	6	48	44	40	33	18	6	55	49	45	37
15	7	61	56	52	44	18	7	69	63	58	49
15	8	75	69	65	56	18	8	84	77	72	62
15	9	90	84	79	69	18	9	100	93	87	76
15	10	106	99	94	84	18	10	117	110	103	92
15	11	123	116	110	99	18	11	135	127	121	108
15	12	141	133	127	115	18	12	155	146	139	125
15	13	159	152	145	133	18	13	175	166	158	144
15	14	179	171	164	151	18	14	196	187	179	163
15	15	200	192	184	171	18	15	218	208	200	184
						18	16	242	231	222	206
16	1	1	–	–	–	18	17	266	255	246	228
16	2	8	6	4	–	18	18	291	280	270	252
16	3	17	14	12	8						
16	4	27	24	21	15	19	1	2	1	–	–
16	5	38	34	30	24	19	2	10	7	5	3
16	6	50	46	42	34	19	3	20	16	13	9
16	7	64	58	54	46	19	4	31	27	23	17
16	8	78	72	67	58	19	5	43	38	34	27
16	9	93	87	82	72	19	6	57	51	46	38
16	10	109	103	97	86	19	7	71	65	60	50
16	11	127	120	113	102	19	8	87	80	74	64
16	12	145	138	131	119	19	9	103	96	90	78
16	13	165	156	150	130	19	10	121	113	107	94
16	14	185	176	169	155	19	11	139	131	124	111
16	15	206	197	190	175	19	12	159	150	143	129
16	16	229	219	211	196	19	13	180	171	163	147
						19	14	202	192	182	168
17	1	1	–	–	–	19	15	224	214	205	189
17	2	9	6	5	–	19	16	248	237	228	210
17	3	18	15	12	8						

Source: Natrella, 1963

Table 22 The Kruskal–Wallis test

Critical region: $H \geq$ tabulated value.

$K = 3$		
Sample sizes	$\alpha = 0.05$	$\alpha = 0.01$
2 2 2	–	–
3 2 1	–	–
3 2 2	4.714	–
3 3 1	5.143	–
3 3 2	5.361	–
3 3 3	5.600	7.200
4 2 1	–	–
4 2 2	5.333	–
4 3 1	5.208	–
4 3 2	5.444	6.444
4 3 3	5.791	6.745
4 4 1	4.967	6.667
4 4 2	5.455	7.036
4 4 3	5.598	7.144
4 4 4	5.692	7.654
5 2 1	5.000	–
5 2 2	5.160	6.533
5 3 1	4.960	–
5 3 2	5.251	6.909
5 3 3	5.648	7.079
5 4 1	4.985	6.955
5 4 2	5.273	7.205
5 4 3	5.656	7.445
5 4 4	5.657	7.760
5 5 1	5.127	7.309
5 5 2	5.338	7.338
5 5 3	5.705	7.578
5 5 4	5.666	7.823
5 5 5	5.780	8.000
6 1 1	–	–
6 2 1	4.822	–
6 2 2	5.345	6.655
6 3 1	4.855	6.873
6 3 2	5.348	6.970
6 3 3	5.615	7.410
6 4 1	4.947	7.106
6 4 2	5.340	7.340
6 4 3	5.610	7.500
6 4 4	5.681	7.795
6 5 1	4.990	7.182
6 5 2	5.338	7.376
6 5 3	5.602	7.590
6 5 4	5.661	7.936
6 5 5	5.729	8.028
6 6 1	4.945	7.121
6 6 2	5.410	7.467
6 6 3	5.625	7.725
6 6 4	5.724	8.000
6 6 5	5.765	8.124
6 6 6	5.801	8.222
7 7 7	5.819	8.378
8 8 8	5.805	8.465

$K = 4$		
Sample sizes	$\alpha = 0.05$	$\alpha = 0.01$
2 2 1 1	–	–
2 2 2 1	5.679	–
2 2 2 2	6.167	6.667
3 1 1 1	–	–
3 2 1 1	–	–
3 2 2 1	5.833	–
3 2 2 2	6.333	7.133
3 3 1 1	6.333	–
3 3 2 1	6.244	7.200
3 3 2 2	6.527	7.636
3 3 3 1	6.600	7.400
3 3 3 2	6.727	8.015
3 3 3 3	7.000	8.538
4 1 1 1	–	–
4 2 1 1	5.833	–
4 2 2 1	6.133	7.000
4 2 2 2	6.545	7.391
4 3 1 1	6.178	7.067
4 3 2 1	6.309	7.455
4 3 2 2	6.621	7.871
4 3 3 1	6.545	7.758
4 3 3 2	6.795	8.333
4 3 3 3	6.984	8.659
4 4 1 1	5.945	7.909
4 4 2 1	6.386	7.909
4 4 2 2	6.731	8.346
4 4 3 1	6.635	8.231
4 4 3 2	6.874	8.621
4 4 3 3	7.038	8.876
4 4 4 1	6.725	8.588
4 4 4 2	6.957	8.871
4 4 4 3	7.142	9.075
4 4 4 4	7.235	9.287

$K = 5$		
Sample sizes	$\alpha = 0.05$	$\alpha = 0.01$
2 2 1 1 1	–	–
2 2 2 1 1	6.750	–
2 2 2 2 1	7.133	7.533
2 2 2 2 2	7.418	8.291
3 1 1 1 1	–	–
3 2 1 1 1	6.583	–
3 2 2 1 1	6.800	7.600
3 2 2 2 1	7.309	8.127
3 2 2 2 2	7.682	8.682
3 3 1 1 1	7.111	–
3 3 2 1 1	7.200	8.073
3 3 2 2 1	7.591	8.576
3 3 2 2 2	7.910	9.115
3 3 3 1 1	7.576	8.424
3 3 3 2 1	7.769	9.051
3 3 3 2 2	8.044	9.505
3 3 3 3 1	8.000	9.451
3 3 3 3 2	8.200	9.876
3 3 3 3 3	8.333	10.20

Source: Neave, 1978

Table 23 Critical values for the rank sum difference test (two-sided)

Level of significance $\alpha = 0.01$

n \ K	3	4	5	6	7	8	9	10
1	4.1	5.7	7.3	8.9	10.5	12.2	13.9	15.6
2	10.9	15.3	19.7	24.3	28.9	33.6	38.3	43.1
3	19.5	27.5	35.7	44.0	52.5	61.1	69.8	78.6
4	29.7	41.9	54.5	67.3	80.3	93.6	107.0	120.6
5	41.2	58.2	75.8	93.6	111.9	130.4	149.1	168.1
6	53.9	76.3	99.3	122.8	146.7	171.0	195.7	220.6
7	67.6	95.8	124.8	154.4	184.6	215.2	246.3	277.7
8	82.4	116.8	152.2	188.4	225.2	262.6	300.6	339.0
9	98.1	139.2	181.4	224.5	268.5	313.1	358.4	404.2
10	114.7	162.8	212.2	262.7	314.2	366.5	419.5	473.1
11	132.1	187.6	244.6	302.9	362.2	422.6	483.7	545.6
12	150.4	213.5	278.5	344.9	412.5	481.2	551.0	621.4
13	169.4	240.6	313.8	388.7	464.9	542.4	621.0	700.5
14	189.1	268.7	350.5	434.2	519.4	606.0	693.8	782.6
15	209.6	297.8	388.5	481.3	575.8	671.9	769.3	867.7
16	230.7	327.9	427.9	530.1	634.2	740.0	847.3	955.7
17	252.5	359.0	468.4	580.3	694.4	810.2	927.8	1046.5
18	275.0	391.0	510.2	632.1	756.4	882.6	1010.6	1140.0
19	298.1	423.8	553.1	685.4	820.1	957.0	1095.8	1236.2
20	321.8	457.6	597.2	740.0	885.5	1033.3	1183.3	1334.9
21	346.1	492.2	642.4	796.0	952.6	1111.6	1273.0	1436.0
22	371.0	527.6	688.7	853.4	1021.3	1191.8	1364.8	1539.7
23	396.4	563.8	736.0	912.1	1091.5	1273.8	1458.8	1645.7
24	422.4	600.9	784.4	972.1	1163.4	1357.6	1554.8	1754.0
25	449.0	638.7	833.8	1033.3	1236.7	1443.2	1652.8	1864.6

Level of significance $\alpha = 0.05$

n \ K	3	4	5	6	7	8	9	10
1	3.3	4.7	6.1	7.5	9.0	10.5	12.0	13.5
2	8.8	12.6	16.5	20.5	24.7	28.9	33.1	37.4
3	15.7	22.7	29.9	37.3	44.8	52.5	60.3	68.2
4	23.9	34.6	45.6	57.0	68.6	80.4	92.4	104.6
5	33.1	48.1	63.5	79.3	95.5	112.0	128.8	145.8
6	43.3	62.9	83.2	104.0	125.3	147.0	169.1	191.4
7	54.4	79.1	104.6	130.8	157.6	184.9	212.8	240.9
8	66.3	96.4	127.6	159.6	192.4	225.7	259.7	294.1
9	7.89	114.8	152.0	190.2	229.3	269.1	309.6	350.6
10	92.3	134.3	177.8	222.6	268.4	315.0	362.4	410.5
11	106.3	154.8	205.0	256.6	309.4	363.2	417.9	473.3
12	120.9	176.2	233.4	292.2	352.4	413.6	476.0	539.1
13	136.2	198.5	263.0	329.3	397.1	466.2	536.5	607.7

Table 23 continued

Level of significance $\alpha = 0.05$

n \ K	3	4	5	6	7	8	9	10
14	152.1	221.7	293.8	367.8	443.6	520.8	599.4	679.0
15	168.6	245.7	325.7	407.8	491.9	577.4	664.6	752.8
16	185.6	270.6	358.6	449.1	541.7	635.9	732.0	829.2
17	203.1	296.2	392.6	491.7	593.1	696.3	801.5	907.9
18	221.2	322.6	427.6	535.5	646.1	758.5	873.1	989.0
19	239.8	349.7	463.6	580.6	700.5	822.4	946.7	1072.4
20	258.8	377.6	500.5	626.9	756.4	888.1	1022.3	1158.1
21	278.4	406.1	538.4	674.4	813.7	955.4	1099.8	1245.9
22	298.4	435.3	577.2	723.0	872.3	1024.3	1179.1	1335.7
23	318.9	464.2	616.9	772.7	932.4	1094.8	1260.3	1427.7
24	339.8	495.8	657.4	823.5	993.7	1166.8	1343.2	1521.7
25	361.1	527.0	698.8	875.4	1056.3	1240.4	1427.9	1616.6

Level of significance $\alpha = 0.10$

n \ K	3	4	5	6	7	8	9	10
1	2.9	4.2	5.5	6.8	8.2	9.6	11.1	12.5
2	7.6	11.2	14.9	18.7	22.5	26.5	30.5	34.5
3	13.8	20.2	26.9	33.9	40.9	48.1	55.5	63.0
4	20.9	30.9	41.2	51.8	62.6	73.8	85.1	96.5
5	29.0	42.9	57.2	72.1	87.3	102.8	118.6	134.6
6	37.9	56.1	75.0	94.5	114.4	134.8	155.6	176.6
7	47.6	70.5	94.3	118.8	144.0	169.6	195.8	222.3
8	58.0	86.0	115.0	145.0	175.7	207.0	239.0	271.4
9	69.1	102.4	137.0	172.8	209.4	246.8	284.9	323.6
10	80.8	119.8	160.3	202.2	245.1	288.9	333.5	378.8
11	93.1	138.0	184.8	233.1	282.6	333.1	384.6	436.8
12	105.9	157.1	210.4	265.4	321.8	379.3	438.0	497.5
13	119.3	177.0	237.1	299.1	362.7	427.6	493.7	560.8
14	133.2	197.7	264.8	334.1	405.1	477.7	551.6	626.6
15	147.6	219.1	293.6	370.4	449.2	529.6	611.6	694.8
16	162.5	241.3	323.3	407.9	494.7	583.3	673.6	765.2
17	177.9	264.2	353.9	446.6	541.6	638.7	737.6	837.9
18	193.7	287.7	385.5	486.5	590.0	695.7	803.4	912.8
19	210.0	311.9	417.9	527.5	639.7	754.3	871.2	989.7
20	226.7	336.7	451.2	569.5	690.7	814.5	940.7	1068.8
21	243.8	362.2	485.4	612.6	743.0	876.2	1012.0	1149.8
22	261.3	388.2	520.4	656.8	796.6	939.4	1085.0	1232.7
23	279.2	414.9	556.1	702.0	851.4	1004.1	1159.7	1317.6
24	297.5	442.2	592.7	748.1	907.4	1070.2	1236.0	1404.3
25	316.2	470.0	630.0	795.3	964.6	1137.6	1314.0	1492.9

Source: Sachs, 1972

Table 24 Critical values for the rank sum maximum test

n	K	Level of significance α			
		0.10	0.05	0.01	0.001
3	3	22	23		
	4	30	31		
	5	38	39		
	6	46	48	50	
4	2	24	25		
	3	37	38	41	
	4	50	52	55	
	5	63	66	70	73
	6	77	80	85	89
5	2	35	37	39	
	3	55	57	61	64
	4	75	78	83	87
	5	95	98	105	111
	6	115	119	127	134
6	2	49	51	54	
	3	77	79	85	90
	4	104	108	115	122
	5	133	138	149	161
	6	161	167	180	196
7	2	65	68	72	76
	3	102	105	112	119
	4	138	144	154	167
	5	176	182	196	212
	6	213	221	237	257
8	2	84	87	92	97
	3	130	135	144	156
	4	177	183	197	212
	5	225	233	249	269
	6	273	282	302	326

Source: Sachs, 1970

Table 25 Critical values for the Steel test

One-sided testing

		Number of samples K							
n	α	2	3	4	5	6	7	8	9
4	0.05	11	10	10	10	10	–	–	–
	0.01	–	–	–	–	–	–	–	
5	0.05	18	17	17	16	16	16	16	15
	0.01	15	–	–	–	–	–	–	–
6	0.05	27	26	25	25	24	24	24	23
	0.01	23	22	21	21	–	–	–	–
7	0.05	37	36	35	35	34	34	33	33
	0.01	32	31	30	30	29	29	29	29
8	0.05	49	48	47	46	46	45	45	44
	0.01	43	42	41	40	40	40	39	39
9	0.05	63	62	61	60	59	59	58	58
	0.01	56	55	54	53	52	52	51	51
10	0.05	79	77	76	75	74	74	73	72
	0.01	71	69	68	67	66	66	65	65
11	0.05	97	95	93	92	91	90	90	89
	0.01	87	85	84	83	82	81	81	80
12	0.05	116	114	112	111	110	109	108	108
	0.01	105	103	102	100	99	99	98	98
13	0.05	138	135	133	132	130	129	129	128
	0.01	125	123	121	120	119	118	117	117
14	0.05	161	158	155	154	153	152	151	150
	0.01	147	144	142	141	140	139	138	137
15	0.05	186	182	180	178	177	176	175	174
	0.01	170	167	165	164	162	161	160	160
16	0.05	213	209	206	204	203	201	200	199
	0.01	196	192	190	188	187	186	185	184
17	0.05	241	237	234	232	231	229	228	227
	0.01	223	219	217	215	213	212	211	210
18	0.05	272	267	264	262	260	259	257	256
	0.01	252	248	245	243	241	240	239	238
19	0.05	304	299	296	294	292	290	288	287
	0.01	282	278	275	273	271	270	268	267
20	0.05	339	333	330	327	325	323	322	320
	0.01	315	310	307	305	303	301	300	299

Table 25 continued

Two-sided testing

n	α	Number of samples K							
		2	3	4	5	6	7	8	9
4	0.05	10	–	–	–	–	–	–	–
	0.01	–	–	–	–	–	–	–	–
5	0.05	16	16	16	15	–	–	–	–
	0.01	–	–	–	–	–	–	–	–
6	0.05	25	24	23	23	22	22	22	21
	0.01	21	–	–	–	–	–	–	–
7	0.05	35	33	33	32	32	31	31	30
	0.01	30	29	28	28	–	–	–	–
8	0.05	46	45	44	43	43	42	42	41
	0.01	41	40	39	38	38	37	37	37
9	0.05	60	58	57	56	55	55	54	54
	0.01	53	52	51	50	49	49	49	48
10	0.05	75	73	72	71	70	69	69	68
	0.01	68	66	65	64	63	62	62	62
11	0.05	92	90	88	87	86	85	85	84
	0.01	84	82	80	79	78	78	77	77
12	0.05	111	108	107	105	104	103	103	102
	0.01	101	99	97	96	95	94	94	93
13	0.05	132	129	127	125	124	123	122	121
	0.01	121	118	116	115	114	113	112	112
14	0.05	154	151	149	147	145	144	144	143
	0.01	142	139	137	135	134	133	132	132
15	0.05	179	175	172	171	169	168	167	166
	0.01	165	162	159	158	156	155	154	154
16	0.05	205	201	196	196	194	193	192	191
	0.01	189	186	184	182	180	179	178	177
17	0.05	233	228	225	223	221	219	218	217
	0.01	216	212	210	208	206	205	204	203
18	0.05	263	258	254	252	250	248	247	246
	0.01	244	240	237	235	233	232	231	230
19	0.05	294	289	285	283	280	279	277	276
	0.01	274	270	267	265	262	261	260	259
20	0.05	328	322	318	315	313	311	309	308
	0.01	306	302	298	296	293	292	290	289

Source: De Jonge, 1963–4

Table 26 Critical values of r_s for the Spearman rank correlation test

n	Level of significance α					
	0.001	0.005	0.010	0.025	0.050	0.100
4	–	–	–	–	0.8000	0.8000
5	–	–	0.9000	0.9000	0.8000	0.7000
6	–	0.9429	0.8857	0.8286	0.7714	0.6000
7	0.9643	0.8929	0.8571	0.7450	0.6786	0.5357
8	0.9286	0.8571	0.8095	0.6905	0.5952	0.4762
9	0.9000	0.8167	0.7667	0.6833	0.5833	0.4667
10	0.8667	0.7818	0.7333	0.6364	0.5515	0.4424
11	0.8455	0.7545	0.7000	0.6091	0.5273	0.4182
12	0.8182	0.7273	0.6713	0.5804	0.4965	0.3986
13	0.7912	0.6978	0.6429	0.5549	0.4780	0.3791
14	0.7670	0.6747	0.6220	0.5341	0.4593	0.3626
15	0.7464	0.6536	0.6000	0.5179	0.4429	0.3500
16	0.7265	0.6324	0.5824	0.5000	0.4265	0.3382
17	0.7083	0.6152	0.5637	0.4853	0.4118	0.3260
18	0.6904	0.5975	0.5480	0.4716	0.3994	0.3148
19	0.6737	0.5825	0.5333	0.4579	0.3895	0.3070
20	0.6586	0.5684	0.5203	0.4451	0.3789	0.2977
21	0.6455	0.5545	0.5078	0.4351	0.3688	0.2909
22	0.6318	0.5426	0.4963	0.4241	0.3597	0.2829
23	0.6186	0.5306	0.4852	0.4150	0.3518	0.2767
24	0.6070	0.5200	0.4748	0.4061	0.3435	0.2704
25	0.5962	0.5100	0.4654	0.3977	0.3362	0.2646
26	0.5856	0.5002	0.4564	0.3894	0.3299	0.2588
27	0.5757	0.4915	0.4481	0.3822	0.3236	0.2540
28	0.5660	0.4828	0.4401	0.3749	0.3175	0.2490
29	0.5567	0.4744	0.4320	0.3685	0.3113	0.2443
30	0.5479	0.4665	0.4251	0.3620	0.3059	0.2400

Source: Sachs, 1972

Table 27 Critical values of *S* for the Kendall rank correlation test

	Level of significance α			
Two-sided One-sided	0.10 0.05	0.05 0.025	0.02 0.01	0.05 0.005
n				
4	6	–		–
5	8	10	10	–
6	11	13	13	15
7	13	15	17	19
8	16	18	20	22
9	18	20	24	26
10	21	23	27	29
11	23	27	31	33
12	26	30	36	38
13	28	34	40	44
14	33	37	43	47
15	35	41	49	53
16	38	46	52	58
17	42	50	58	64
18	45	53	63	69
19	49	57	67	75
20	52	62	72	80
21	56	66	78	86
22	61	71	83	91
23	65	75	89	99
24	68	80	94	104
25	72	86	100	110
26	77	91	107	117
27	81	95	113	125
28	86	100	118	130
29	90	106	126	138
30	95	111	131	145
31	99	117	137	151
32	104	122	144	160
33	108	128	152	166
34	113	133	157	175
35	117	139	165	181
36	122	146	172	190
37	128	152	178	198
38	133	157	185	205
39	139	163	193	213
40	144	170	200	222

Source: De Jonge, 1963–4

Table 28 Critical values of *D* for the adjacency test

Columns *a* denote the lower boundaries or the left-sided critical values.
Columns *b* denote the upper boundaries or the right-sided critical values.

	Level of significance α			
Two-sided	0.10		0.02	
One-sided	0.05		0.01	
n	*a*	*b*	*a*	*b*
4	0.78	3.22	0.63	3.37
5	0.82	3.18	0.54	3.46
6	0.89	3.11	0.56	3.44
7	0.94	3.06	0.61	3.39
8	0.98	3.02	0.66	3.34
9	1.02	2.98	0.71	3.29
10	1.06	2.94	0.75	3.25
11	1.10	2.90	0.79	3.21
12	1.13	2.87	0.83	3.17
15	1.21	2.79	0.92	3.08
20	1.30	2.70	1.04	2.96
25	1.37	2.63	1.13	2.87

Source: Hart, 1942

Table 29 Critical values of *r* for the serial correlation test

Columns *a* denote the lower boundaries or the left-sided critical values.
Columns *b* denote the upper boundaries or the right-sided critical values.

	Level of significance α			
Two-sided	0.10		0.02	
One-sided	0.05		0.01	
n	*a*	*b*	*a*	*b*
5	−0.753	0.253	−0.798	0.297
6	−0.708	0.345	−0.863	0.447
7	−0.674	0.370	−0.799	0.510
8	−0.625	0.371	−0.764	0.531
9	−0.593	0.366	−0.737	0.533
10	−0.564	0.360	−0.705	0.525
11	−0.539	0.353	−0.679	0.515
12	−0.516	0.348	−0.655	0.505
13	−0.497	0.341	−0.634	0.495
14	−0.479	0.335	−0.615	0.485
15	−0.462	0.328	−0.597	0.475
20	−0.399	0.328	−0.524	0.432
25	−0.356	0.276	−0.473	0.398
30	−0.325	0.257	−0.433	0.370

Source: Anderson, 1942

Table 30 Critical values for the run test on successive differences

Columns *a* denote the lower boundaries or the left-sided critical values.
Columns *b* denote the upper boundaries or the right-sided critical values.

	Level of significance α			
Two-sided	0.02		0.10	
One-sided	0.01		0.05	
n	*a*	*b*	*a*	*b*
5	–	–	1	–
6	1	–	1	–
7	1	–	2	–
8	2	–	2	–
9	2	–	3	8
10	3	–	3	9
11	3	–	4	10
12	4	–	4	11
13	4	–	5	12
14	5	13	6	12
15	5	14	6	13
16	6	15	7	14
17	6	16	7	15
18	7	17	8	15
19	7	17	8	16
20	8	18	9	17
21	8	19	10	18
22	9	20	10	18
23	10	21	11	19
24	10	21	11	20
25	11	22	12	21
26	11	23	13	21
27	12	24	13	22
28	12	24	14	23
29	13	25	14	24
30	13	26	15	24
31	14	27	16	25
32	15	27	16	26
33	15	28	17	27
34	16	29	17	27
35	16	30	18	28
36	17	30	19	29
37	18	31	19	29
38	18	32	20	30
39	19	33	20	31
40	19	33	21	32

Source: De Jonge, 1963–4

Table 31 Critical values for the run test (equal sample sizes)

Columns *a* denote the lower boundaries or the left-sided critical values.
Columns *b* denote the upper boundaries or the right-sided critical values.

	Level of significance α							
Two-sided	0.10		0.05		0.02		0.01	
One-sided	0.05		0.025		0.01		0.005	
$n_1 = n_2$	*a*	*b*	*a*	*b*	*a*	*b*	*a*	*b*
5	3	9			2	10		
6	3	11			2	12		
7	4	12			3	13		
8	5	13			4	14		
9	6	14			4	16		
10	6	16			5	17		
11	7	17	7	16	6	18	5	18
12	8	18	7	18	7	19	6	19
13	9	19	8	19	7	21	7	20
14	10	20	9	20	8	22	7	22
15	11	21	10	21	9	23	8	23
16	11	23	11	22	10	24	9	24
17	12	24	11	24	10	26	10	25
18	13	25	12	25	11	27	10	27
19	14	26	13	26	12	28	11	28
20	15	27	14	27	13	29	12	29
21	16	28			14	30		
22	17	29			14	32		
23	17	31			15	33		
24	18	32			16	34		
25	19	33	18	33	17	35	16	35
26	20	34			18	36		
27	21	35			19	37		
28	22	36			19	39		
29	23	37			20	40		
30	24	38	22	39	21	41	20	41
35	28	43	27	44	25	46	24	47
40	33	48	31	50	30	51	29	52
45	37	54	36	55	34	57	33	58
50	42	59	40	61	38	63	37	64
55	46	65	45	66	43	68	42	69
60	51	70	49	72	47	74	46	75
65	56	75	54	77	52	79	50	81
70	60	81	58	83	56	85	55	86
75	65	86	63	88	61	90	59	92
80	70	91	68	93	65	96	64	97
85	74	97	72	99	70	101	68	103
90	79	102	77	104	74	107	73	108
95	84	107	82	109	79	112	77	114
100	88	117	80	115	84	113	82	119

Source: Dixon and Massey, 1957

Table 32 Critical values for the Wilcoxon–Wilcox test (two-sided)

Level of significance $\alpha = 0.01$

n \ K	3	4	5	6	7	8	9	10
1	4.1	5.7	7.3	8.9	10.5	12.2	13.9	15.6
2	5.8	8.0	10.3	12.6	14.9	17.3	19.7	22.1
3	7.1	9.8	12.6	15.4	18.3	21.2	24.1	27.0
4	8.2	11.4	14.6	17.8	21.1	24.4	27.8	31.2
5	9.2	12.7	16.3	19.9	23.6	27.3	31.1	34.9
6	10.1	13.9	17.8	21.8	25.8	29.9	34.1	38.2
7	10.9	15.0	19.3	23.5	27.9	32.3	36.8	41.3
8	11.7	16.1	20.6	25.2	29.8	34.6	39.3	44.2
9	12.4	17.1	21.8	26.7	31.6	36.6	41.7	46.8
10	13.0	18.0	23.0	28.1	33.4	38.6	44.0	49.4
11	13.7	18.9	24.1	29.5	35.0	40.5	46.1	51.8
12	14.3	19.7	25.2	30.8	36.5	42.3	48.2	54.1
13	14.9	20.5	26.2	32.1	38.0	44.0	50.1	56.3
14	15.4	21.3	27.2	33.3	39.5	45.7	52.0	58.4
15	16.0	22.0	28.2	34.5	40.8	47.3	53.9	60.5
16	16.5	22.7	29.1	35.6	42.2	48.9	55.6	62.5
17	17.0	23.4	30.0	36.7	43.5	50.4	57.3	64.4
18	17.5	24.1	30.9	37.8	44.7	51.8	59.0	66.2
19	18.0	24.8	31.7	38.8	46.0	53.2	60.6	68.1
20	18.4	25.4	32.5	39.8	47.2	54.6	62.2	69.8
21	18.9	26.0	33.4	40.9	48.3	56.0	63.7	71.6
22	19.3	26.7	34.1	41.7	49.5	57.3	65.2	73.2
23	19.8	27.3	34.9	42.7	50.6	58.6	66.7	74.9
24	20.2	27.8	35.7	43.6	51.7	59.8	68.1	76.5
25	20.6	28.4	36.4	44.5	52.7	61.1	69.5	78.1

Level of significance $\alpha = 0.05$

n \ K	3	4	5	6	7	8	9	10
1	3.3	4.7	6.1	7.5	9.0	10.5	12.0	13.5
2	4.7	6.6	8.6	10.7	12.7	14.8	17.0	19.2
3	5.7	8.1	10.6	13.1	15.6	18.2	20.8	23.5
4	6.6	9.4	12.2	15.1	18.0	21.0	24.0	27.1
5	7.4	10.5	13.6	16.9	20.1	23.5	26.9	30.3
6	8.1	11.5	14.9	18.5	22.1	25.7	29.4	33.2
7	8.8	12.4	16.1	19.9	23.9	27.8	31.8	35.8
8	9.4	13.3	17.3	21.3	25.5	29.7	34.0	38.3
9	9.9	14.1	18.3	22.6	27.0	31.5	36.0	40.6
10	10.5	14.8	19.3	23.8	28.5	33.2	38.0	42.8
11	11.0	15.6	20.2	25.0	29.9	34.8	39.8	44.9
12	11.5	16.2	21.1	26.1	31.2	36.4	41.6	46.9
13	11.9	16.9	22.0	27.2	32.5	37.9	43.3	48.8
14	12.4	17.5	22.8	28.2	33.7	39.3	45.0	50.7
15	12.8	18.2	23.6	29.2	34.9	40.7	46.5	52.5

Table 32 continued

Level of significance $\alpha = 0.05$

n \ K	3	4	5	6	7	8	9	10
16	13.3	18.8	24.4	30.2	36.0	42.0	48.1	54.2
17	13.7	19.3	25.2	31.1	37.1	43.3	49.5	55.9
18	14.1	19.9	25.9	32.0	38.2	44.5	51.0	57.5
19	14.4	20.4	26.6	32.9	39.3	45.8	52.4	59.0
20	14.8	21.0	27.3	33.7	40.3	47.0	53.7	60.6
21	15.2	21.5	28.0	34.6	41.3	48.1	55.1	62.1
22	15.5	22.0	28.6	35.4	42.3	49.2	56.4	63.5
23	15.9	22.5	29.3	36.2	43.2	50.3	57.6	65.0
24	16.2	23.0	29.9	36.9	44.1	51.4	58.9	66.4
25	16.6	23.5	30.5	37.7	45.0	52.5	60.1	67.7

Level of significance $\alpha = 0.10$

n \ K	3	4	5	6	7	8	9	10
1	2.9	4.2	5.5	6.8	8.2	9.6	11.1	12.5
2	4.1	5.9	7.8	9.7	11.6	13.6	15.6	17.7
3	5.0	7.2	9.5	11.9	14.2	16.7	19.1	21.7
4	5.8	8.4	11.0	13.7	16.5	19.3	22.1	25.0
5	6.5	9.4	12.3	15.3	18.4	21.5	24.7	28.0
6	7.1	10.2	13.5	16.8	20.2	23.6	27.1	30.6
7	7.7	11.1	14.5	18.1	21.8	25.5	29.3	33.1
8	8.2	11.8	15.6	19.4	23.3	27.2	31.3	35.4
9	8.7	12.5	16.5	20.5	24.7	28.9	33.2	37.5
10	9.2	13.2	17.4	21.7	26.0	30.4	35.0	39.5
11	9.6	13.9	18.2	22.7	27.3	31.9	36.7	41.5
12	10.1	14.5	19.0	23.7	28.5	33.4	38.3	43.3
13	10.5	15.1	19.8	24.7	29.7	34.7	39.9	45.1
14	10.9	15.7	20.6	25.6	30.8	36.0	41.4	46.8
15	11.2	16.2	21.3	26.5	31.9	37.3	42.8	48.4
16	11.6	16.7	22.0	27.4	32.9	38.5	44.2	50.0
17	12.0	17.2	22.7	28.2	33.9	39.7	45.6	51.5
18	12.3	17.7	23.3	29.1	34.9	40.9	46.9	53.0
19	12.6	18.2	24.0	29.9	35.9	42.0	48.2	54.5
20	13.0	18.7	24.6	30.6	36.8	43.1	49.4	55.9
21	13.3	19.2	25.2	31.4	37.7	44.1	50.7	57.3
22	13.6	19.6	25.8	32.1	38.6	45.2	51.9	58.6
23	13.9	20.1	26.4	32.8	39.5	46.2	53.0	60.0
24	14.2	20.5	26.9	33.6	40.3	47.2	54.2	61.2
25	14.5	20.9	27.5	34.2	41.1	48.1	55.3	62.5

Source: Sachs, 1972

Table 33 Durbin–Watson test bounds

d_L denotes the lower boundary or left-sided critical values.
d_U denotes the upper boundary or right-sided critical values.
Example: for $n = 20$, $\alpha = 0.01$, and two independent variables, $d_L = 0.86$ and $d_U = 1.27$.

Level of significance $\alpha = 0.05$

	Number of independent variables ($p - 1$)									
	1		2		3		4		5	
n	d_L	d_U	d_L	d_U	d_L	d_U	d_L	d_U	d_L	d_U
15	1.08	1.36	0.95	1.54	0.82	1.75	0.69	1.97	0.56	2.21
16	1.10	1.37	0.98	1.54	0.86	1.73	0.74	1.93	0.62	2.15
17	1.13	1.38	1.02	1.54	0.90	1.71	0.78	1.90	0.67	2.10
18	1.16	1.39	1.05	1.53	0.93	1.69	0.82	1.87	0.71	2.06
19	1.18	1.40	1.08	1.53	0.97	1.68	0.86	1.85	0.75	2.02
20	1.20	1.41	1.10	1.54	1.00	1.68	0.90	1.83	0.79	1.99
21	1.22	1.42	1.13	1.54	1.03	1.67	0.93	1.81	0.83	1.96
22	1.24	1.43	1.15	1.54	1.05	1.66	0.96	1.80	0.86	1.94
23	1.26	1.44	1.17	1.54	1.08	1.66	0.99	1.79	0.90	1.92
24	1.27	1.45	1.19	1.55	1.10	1.66	1.01	1.78	0.93	1.90
25	1.29	1.45	1.21	1.55	1.12	1.66	1.04	1.77	0.95	1.89
26	1.30	1.46	1.22	1.55	1.14	1.65	1.06	1.76	0.98	1.88
27	1.32	1.47	1.24	1.56	1.16	1.65	1.08	1.76	1.01	1.86
28	1.33	1.48	1.26	1.56	1.18	1.65	1.10	1.75	1.03	1.85
29	1.34	1.48	1.27	1.56	1.20	1.65	1.12	1.74	1.05	1.84
30	1.35	1.49	1.28	1.57	1.21	1.65	1.14	1.74	1.07	1.83
31	1.36	1.50	1.30	1.57	1.23	1.65	1.16	1.74	1.09	1.83
32	1.37	1.50	1.31	1.57	1.24	1.65	1.18	1.73	1.11	1.82
33	1.38	1.51	1.32	1.58	1.26	1.65	1.19	1.73	1.13	1.81
34	1.39	1.51	1.33	1.58	1.27	1.65	1.21	1.73	1.15	1.81
35	1.40	1.52	1.34	1.58	1.28	1.65	1.22	1.73	1.16	1.80
36	1.41	1.52	1.35	1.59	1.29	1.65	1.24	1.73	1.18	1.80
37	1.42	1.53	1.36	1.59	1.31	1.66	1.25	1.72	1.19	1.80
38	1.43	1.54	1.37	1.59	1.32	1.66	1.26	1.72	1.21	1.79
39	1.43	1.54	1.38	1.60	1.33	1.66	1.27	1.72	1.22	1.79
40	1.44	1.54	1.39	1.60	1.34	1.66	1.27	1.72	1.23	1.79
45	1.48	1.57	1.43	1.62	1.38	1.67	1.34	1.72	1.29	1.78
50	1.50	1.59	1.46	1.63	1.42	1.67	1.38	1.72	1.34	1.77
55	1.53	1.60	1.49	1.64	1.45	1.68	1.41	1.72	1.38	1.77
60	1.55	1.62	1.51	1.65	1.48	1.69	1.44	1.73	1.41	1.77
65	1.57	1.63	1.54	1.66	1.50	1.70	1.47	1.73	1.44	1.77
70	1.58	1.64	1.55	1.67	1.52	1.70	1.49	1.74	1.46	1.77
75	1.60	1.65	1.57	1.68	1.54	1.71	1.51	1.74	1.49	1.77
80	1.61	1.66	1.59	1.69	1.56	1.72	1.53	1.74	1.51	1.77
85	1.62	1.67	1.60	1.70	1.57	1.72	1.55	1.75	1.52	1.77
90	1.63	1.68	1.61	1.70	1.59	1.73	1.57	1.75	1.54	1.78
95	1.64	1.69	1.62	1.71	1.60	1.73	1.58	1.75	1.56	1.78
100	1.65	1.69	1.63	1.72	1.61	1.74	1.59	1.76	1.57	1.78

Table 33 continued

Level of significance $\alpha = 0.01$

	Number of independent variables ($p - 1$)									
	1		2		3		4		5	
n	d_L	d_U	d_L	d_U	d_L	d_U	d_L	d_U	d_L	d_U
15	0.81	1.07	0.70	1.25	0.59	1.46	0.49	1.70	0.39	1.96
16	0.84	1.09	0.74	1.25	0.63	1.44	0.53	1.66	0.44	1.90
17	0.87	1.10	0.77	1.25	0.67	1.43	0.57	1.63	0.48	1.85
18	0.90	1.12	0.80	1.26	0.71	1.42	0.61	1.60	0.52	1.80
19	0.93	1.13	0.83	1.26	0.74	1.41	0.65	1.58	0.56	1.77
20	0.95	1.15	0.86	1.27	0.77	1.41	0.68	1.57	0.60	1.74
21	0.97	1.16	0.89	1.27	0.80	1.41	0.72	1.55	0.63	1.71
22	1.00	1.17	0.91	1.28	0.83	1.40	0.75	1.54	0.66	1.69
23	1.02	1.19	0.94	1.29	0.86	1.40	0.77	1.53	0.70	1.67
24	1.04	1.20	0.96	1.30	0.88	1.41	0.80	1.53	0.72	1.66
25	1.05	1.21	0.98	1.30	0.90	1.41	0.83	1.52	0.75	1.65
26	1.07	1.22	1.00	1.31	0.93	1.41	0.85	1.52	0.78	1.64
27	1.09	1.23	1.02	1.32	0.95	1.41	0.88	1.51	0.81	1.63
28	1.10	1.24	1.04	1.32	0.97	1.41	0.90	1.51	0.83	1.62
29	1.12	1.25	1.05	1.33	0.99	1.42	0.92	1.51	0.85	1.61
30	1.13	1.26	1.07	1.34	1.01	1.42	0.94	1.51	0.88	1.61
31	1.15	1.27	1.08	1.34	1.02	1.42	0.96	1.51	0.90	1.60
32	1.16	1.28	1.10	1.35	1.04	1.43	0.98	1.51	0.92	1.60
33	1.17	1.29	1.11	1.36	1.05	1.43	1.00	1.51	0.94	1.59
34	1.18	1.30	1.13	1.36	1.07	1.43	1.01	1.51	0.95	1.59
35	1.19	1.31	1.14	1.37	1.08	1.44	1.03	1.51	0.97	1.59
36	1.21	1.32	1.15	1.38	1.10	1.44	1.04	1.51	0.99	1.59
37	1.22	1.32	1.16	1.38	1.11	1.45	1.06	1.51	1.00	1.59
38	1.23	1.33	1.18	1.39	1.12	1.45	1.07	1.52	1.02	1.58
39	1.24	1.34	1.19	1.39	1.14	1.45	1.09	1.52	1.03	1.58
40	1.25	1.34	1.20	1.40	1.15	1.46	1.10	1.52	1.05	1.58
45	1.29	1.38	1.24	1.42	1.20	1.48	1.16	1.53	1.11	1.58
50	1.32	1.40	1.28	1.45	1.24	1.49	1.20	1.54	1.16	1.59
55	1.36	1.43	1.32	1.47	1.28	1.51	1.25	1.55	1.21	1.59
60	1.38	1.45	1.35	1.48	1.32	1.52	1.28	1.56	1.25	1.60
65	1.41	1.47	1.38	1.50	1.35	1.53	1.31	1.57	1.28	1.61
70	1.43	1.49	1.40	1.52	1.37	1.55	1.34	1.58	1.31	1.61
75	1.45	1.50	1.42	1.53	1.39	1.56	1.37	1.59	1.34	1.62
80	1.47	1.52	1.44	1.54	1.42	1.57	1.39	1.60	1.36	1.62
85	1.48	1.53	1.46	1.55	1.43	1.58	1.41	1.60	1.39	1.63
90	1.50	1.54	1.47	1.56	1.45	1.59	1.43	1.61	1.41	1.64
95	1.51	1.55	1.49	1.57	1.47	1.60	1.45	1.62	1.42	1.64
100	1.52	1.56	1.50	1.58	1.48	1.60	1.46	1.63	1.44	1.65

Source: Durbin and Watson, 1951

Table 34 Modified Rayleigh test (*V*-test)

	Level of significance α					
n	0.10	0.05	0.01	0.005	0.001	0.0001
5	1.3051	1.6524	2.2505	2.4459	2.7938	3.0825
6	1.3009	1.6509	2.2640	2.4695	2.8502	3.2114
7	1.2980	1.6499	2.2734	2.4858	2.8886	3.2970
8	1.2958	1.6492	2.2803	2.4978	2.9164	3.3578
9	1.2942	1.6484	2.2856	2.5070	2.9375	3.4034
10	1.2929	1.6482	2.2899	2.5143	2.9540	3.4387
11	1.2918	1.6479	2.2933	2.5201	2.9672	3.4669
12	1.2909	1.6476	2.2961	2.5250	2.9782	3.4899
13	1.2902	1.6474	2.2985	2.5290	2.9873	3.5091
14	1.2895	1.6472	2.3006	2.5325	2.9950	3.5253
15	1.2890	1.6470	2.3023	2.5355	3.0017	3.5392
16	1.2885	1.6469	2.3039	2.5381	3.0075	3.5512
17	1.2881	1.6467	2.3052	2.5404	3.0126	3.5617
18	1.2877	1.6466	2.3064	2.5424	3.0171	3.5710
19	1.2874	1.6465	2.3075	2.5442	3.0211	3.5792
20	1.2871	1.6464	2.3085	2.5458	3.0247	3.5866
21	1.2868	1.6464	2.3093	2.5473	3.0279	3.5932
22	1.2866	1.6463	2.3101	2.5486	3.0308	3.5992
23	1.2864	1.6462	2.3108	2.5498	3.0335	3.6047
24	1.2862	1.6462	2.3115	2.5509	3.0359	3.6096
25	1.2860	1.6461	2.3121	2.5519	3.0382	3.6142
26	1.2858	1.6461	2.3127	2.5529	3.0402	3.6184
27	1.2856	1.6460	2.3132	2.5538	3.0421	3.6223
28	1.2855	1.6460	2.3136	2.5546	3.0439	3.6258
29	1.2853	1.6459	2.3141	2.5553	3.0455	3.6292
30	1.2852	1.6459	2.3145	2.5560	3.0471	3.6323
40	1.2843	1.6456	2.3175	2.5610	3.0580	3.6545
50	1.2837	1.6455	2.3193	2.5640	3.0646	3.6677
60	1.2834	1.6454	2.3205	2.5660	3.0689	3.6764
70	1.2831	1.6453	2.3213	2.5674	3.0720	3.6826
100	1.2826	1.6452	2.3228	2.5699	3.0775	3.6936
500	1.2818	1.6449	2.3256	2.5747	3.0877	3.7140
1000	1.2817	1.6449	2.3260	2.5752	3.0890	3.7165

Source: Batschelet, 1981; original provided by W.T. Keeton

Table 35 Watson's U_n^2-test

	Level of significance α				
n	0.10	0.05	0.025	0.01	0.005
2	0.143	O.155	0.161	0.164	0.165
3	0.145	0.173	0.194	0.213	0.224
4	0.146	0.176	0.202	0.233	0.252
5	0.148	0.177	0.205	0.238	0.262
6	0.149	0.179	0.208	0.243	0.269
7	0.149	0.180	0.210	0.247	0.274
8	0.150	0.181	0.211	0.250	0.278
9	0.150	0.182	0.212	0.252	0.281
10	0.150	0.182	0.213	0.254	0.283
12	0.150	0.183	0.215	0.256	0.287
14	0.151	0.184	0.216	0.258	0.290
16	0.151	0.184	0.216	0.259	0.291
18	0.151	0.184	0.217	0.259	0.292
20	0.151	0.185	0.217	0.261	0.293
30	0.152	0.185	0.219	0.263	0.296
40	0.152	0.186	0.219	0.264	0.298
50	0.152	0.186	0.220	0.265	0.299
100	0.152	0.186	0.221	0.266	0.301
∞	0.152	0.187	0.221	0.267	0.302

Source: Batschelet, 1981; adapted from Stephens, 1964

Table 36 Watson's two-sample U^2-test

n and m are sample sizes.

		Level of significance α								
n	m	0.50	0.20	0.10	0.05	0.02	0.01	0.005	0.002	0.001
5	5	0.089	0.161	0.225	0.225					
5	6	0.085	0.133	0.182	0.242					
5	7	0.086	0.128	0.171	0.200	0.257				
5	8	0.085	0.131	0.165	0.215	0.269				
5	9	0.080	0.124	0.159	0.191	0.280	0.280			
5	10	0.084	0.124	0.161	0.196	0.241	0.289	0.289		
5	11	0.081	0.124	0.156	0.190	0.229	0.297	0.297		
5	12	0.078	0.124	0.155	0.186	0.226	0.261	0.304		
6	6	0.088	0.132	0.171	0.206	0.264				
6	7	0.081	0.121	0.154	0.194	0.282	0.282			
6	8	0.083	0.127	0.161	0.196	0.246	0.298	0.298		
6	9	0.082	0.126	0.156	0.193	0.232	0.262	0.311		
6	10	0.077	0.126	0.156	0.190	0.231	0.248	0.323	0.323	
6	11	0.078	0.121	0.157	0.187	0.225	0.262	0.289	0.333	
6	12	0.080	0.124	0.155	0.183	0.226	0.259	0.275	0.343	0.343
7	7	0.079	0.135	0.158	0.199	0.251	0.304	0.304		
7	8	0.079	0.120	0.156	0.182	0.225	0.272	0.322		
7	9	0.079	0.122	0.156	0.182	0.222	0.255	0.291	0.339	
7	10	0.077	0.123	0.155	0.187	0.227	0.262	0.277	0.353	0.353
7	11	0.077	0.122	0.155	0.184	0.221	0.253	0.281	0.323	0.366
7	12	0.076	0.122	0.154	0.186	0.226	0.252	0.276	0.308	0.377
8	8	0.078	0.125	0.156	0.184	0.226	0.250	0.296	0.344	
8	9	0.078	0.123	0.155	0.186	0.226	0.258	0.283	0.363	0.363
8	10	0.078	0.122	0.155	0.185	0.222	0.249	0.280	0.336	0.380
8	11	0.077	0.122	0.154	0.184	0.225	0.252	0.280	0.319	0.353
8	12	0.077	0.121	0.156	0.185	0.223	0.252	0.281	0.317	0.340
9	9	0.077	0.125	0.155	0.187	0.225	0.266	0.286	0.340	0.384
9	10	0.076	0.122	0.154	0.186	0.226	0.254	0.287	0.321	0.361
9	11	0.076	0.121	0.154	0.185	0.225	0.255	0.281	0.317	0.341
9	12	0.077	0.122	0.154	0.185	0.226	0.254	0.280	0.316	0.340
10	10	0.075	0.123	0.155	0.185	0.225	0.255	0.283	0.317	0.345
10	11	0.076	0.122	0.154	0.186	0.224	0.255	0.279	0.317	0.341
10	12	0.076	0.121	0.153	0.185	0.225	0.255	0.282	0.316	0.341
∞	∞	0.071	0.117	0.152	0.187	0.233	0.268	0.304	0.350	0.385

Source: Batschelet, 1981: adapted from Zar, 1974

Table 37 Maximum likelihood estimate $\hat{k}$ for given $\bar{R}$ in the von Mises case

For the solution $k = A^{-1}(\rho)$, replace $\hat{k}$ by k, $\bar{R}$ by ρ.

$\bar{R}$	$\hat{k}$	$\bar{R}$	$\hat{k}$	$\bar{R}$	$\hat{k}$
0.00	0.00000	0.35	0.74783	0.70	2.01363
0.01	0.02000	0.36	0.77241	0.71	2.07685
0.02	0.04001	0.37	0.79730	0.72	2.14359
0.03	0.06003	0.38	0.82253	0.73	2.21425
0.04	0.08006	0.39	0.84812	0.74	2.28930
0.05	0.10013	0.40	0.87408	0.75	2.36930
0.06	0.12022	0.41	0.90043	0.76	2.45490
0.07	0.14034	0.42	0.92720	0.77	2.54686
0.08	0.16051	0.43	0.95440	0.78	2.64613
0.09	0.18073	0.44	0.98207	0.79	2.75382
0.10	0.20101	0.45	1.01022	0.80	2.87129
0.11	0.22134	0.46	1.03889	0.81	3.00020
0.12	0.24175	0.47	1.06810	0.82	3.14262
0.13	0.26223	0.48	1.09788	0.83	3.30114
0.14	0.28279	0.49	1.12828	0.84	3.47901
0.15	0.30344	0.50	1.15932	0.85	3.68041
0.16	0.32419	0.51	1.19105	0.86	3.91072
0.17	0.34503	0.52	1.22350	0.87	4.17703
0.18	0.36599	0.53	1.25672	0.88	4.48876
0.19	0.38707	0.54	1.29077	0.89	4.85871
0.20	0.40828	0.55	1.32570	0.90	5.3047
0.21	0.42962	0.56	1.36156	0.91	5.8522
0.22	0.45110	0.57	1.39842	0.92	6.5394
0.23	0.47273	0.58	1.43635	0.93	7.4257
0.24	0.49453	0.59	1.47543	0.94	8.6104
0.25	0.51649	0.60	1.51574	0.95	10.2716
0.26	0.53863	0.61	1.55738	0.96	12.7661
0.27	0.56097	0.62	1.60044	0.97	16.9266
0.28	0.58350	0.63	1.64506	0.98	25.2522
0.29	0.60625	0.64	1.69134	0.99	50.2421
0.30	0.62922	0.65	1.73945	1.00	∞
0.31	0.65242	0.66	1.78953		
0.32	0.67587	0.67	1.84177		
0.33	0.69958	0.68	1.89637		
0.34	0.72356	0.69	1.95357		

Source: Mardia, 1972

Table 38 Mardia–Watson–Wheeler test

n_1 = smaller of the two sample sizes n_1, n_2; $n = n_1 + n_2$.

		Level of significance α			
n	n_1	0.001	0.01	0.05	0.10
8	4				6.83
9	3				6.41
	4			8.29	4.88
10	3				6.85
	4			9.47	6.24
	5			10.47	6.85
11	3			7.20	5.23
	4			10.42	7.43
	5		12.34	8.74	6.60
12	3			7.46	5.73
	4		11.20	8.46	7.46
	5		13.93	10.46	7.46
	6		14.93	11.20	7.46
13	3			7.68	6.15
	4		11.83	9.35	7.03
	5		15.26	10.15	7.39
	6		17.31	10.42	8.04
14	3			7.85	6.49
	4		12.34	9.30	7.60
	5		16.39	10.30	7.85
	6	19.20	15.59	12.21	7.94
	7	20.20	16.39	11.65	8.85
15	3			7.99	6.78
	4		12.78	8.74	7.91
	5	17.35	14.52	10.36	7.91
	6	20.92	17.48	11.61	9.12
	7	22.88	16.14	11.57	9.06
16	3			8.11	5.83
	4		13.14	9.44	7.38
	5	18.16	15.55	10.44	9.03
	6	22.43	16.98	11.54	9.11
	7	25.27	18.16	12.66	9.78
17	3		8.21	7.23	6.14
	4	13.44	11.76	9.74	7.64
	5	18.86	16.44	11.03	8.76
	6	23.73	17.76	12.21	9.41
	7	27.40	17.98	12.63	10.11
	8	29.37	19.11	13.36	10.15

Source: Mardia, 1972

REFERENCES

Anderson, R.L. (1942) 'Distribution of the serial correlation coefficient', *Annals of Mathematical Statistics*, 13: 1–13.

Batschelet, E. (1972) 'Recent statistical methods for orientation data', in S.R. Galler *et al*. (eds), *Symposium on Animal Orientation and Navigation*. Washington, DC: US Government Printing Office.

Batschelet, E. (1981) *Circular Statistics in Biology*. London: Academic Press.

Bennett, C. and Franklin, N.L. (1961) *Statistical Analysis in Chemistry and the Chemical Industry*. New York: Wiley.

De Jonge, H. (1963–4) *Inleiding tot de Medrische Statistick*. Vol. 1: *Fundamentele Begrippen en Technieken: Verdelingsvrije Methoden*. Vol. II: *Klassieke Methoden*. 3rd edn. Leiden: TNO Health Research.

Dixon, W.J. and Massey, F.J. Jr (1957) *Introduction to Statistical Analysis*. New York: McGraw-Hill.

Durbin, J. and Watson, G.S. (1951) 'Testing for serial correlation in least squares regression II', *Biometrika*, 38: 159–78.

Fisher, R.A. (1958) *Statistical Methods for Research Workers*. Edinburgh: Oliver and Boyd.

Fisher, R.A. and Yates, F. (1974) *Statistical Tables for Biological, Agricultural and Medical Research*. 6th edn. Edinburgh: Oliver and Boyd.

Geary, R.E. and Pearson, E.S. (n.d.) 'Tests of normality', *Biometrika* Office, University College, London.

Hart, B.I. (1942) 'Significance levels for the ratio of the mean square successive difference to the variance', *Annals of Mathematical Statistics*, 13: 445–7.

Mardia, K.V. (1972) *Statistics of Directional Data*. London: Academic Press.

Massey, F.J. Jr (1951) 'The Kolmogorov–Smirnov test for goodness of fit', *Journal of the American Statistical Association*, 4(6): 1990.

Merrington, M. and Thompson, C.M. (1946) 'Tables for testing the homogeneity of a set of estimated variances', *Biometrika*, 33: 296–304.

Natrella, M.G. (1963) *Experimental Statistics*. National Bureau of Standards Handbook 91. Washington, DC: US Government Printing Office.

Neave, H.R. (1976a) 'The teaching of hypothesis testing', *Bulletin in Applied Statistics*, 3(1): 55–63.

Neave, H.R. (1976b) 'Non-parametric testing – why and how', *Bulletin in Applied Statistics*, 3(2): 49–58.

Neave, H.R. (1978) *Statistical Tables*. London: George Allen & Unwin.

Pearson, E.S. and Hartley, H.O. (1970) *Biometrika Tables for Statisticians*, Vol. 1. Cambridge: Cambridge University Press.

Pearson, E.S. and Hartley, H.O. (1976) *Biometrika Tables for Statisticians*, Vol. 2. London: Charles Griffin.

Sachs, L. (1970) *Statistische Methoden: ein Soforthelfer*. Berlin: Springer-Verlag.

Sachs, L. (1972) *Statistische Auswertungsmethoden*. 3rd edn. Berlin: Springer-Verlag.

Stephens, M.A. (1964) 'The distribution of the goodness of fit statistic U_n^2 II', *Biometrika*, 51: 393–7.

Walpole, R.E. and Myers, R.H. (1989) *Probability and Statistics for Engineers and Scientists*. 4th edn. New York: Macmillan.

Wijvekate, M.L. (1962) *Verklarende Statistiek*. Utrecht: Aula.

Zar, J.H. (1974) *Biostatistical Analysis*. Englewood Cliffs, NJ: Prentice Hall.

INDEX

adjacency test 118
alternative hypothesis 2
analysis of variance 55, 61, 182
angular values 174, 176, 182
angular variance 18, 177

Bartlett's test 71
Bernoulli population 166
binomial distribution 26, 27

chi-square (χ^2) distribution 44, 59
chi-square (χ^2) test 10, 44, 59, 81, 85, 86, 89, 91, 173
circular observations 18, 177, 178
Cochran's test 75, 88
consistency 83, 85, 86, 88, 89
contingency tables 13, 83
contrast 63
control group 69, 108
correlated proportions 57
correlation coefficient 39, 40, 42
correlations 46
counts 81
critical region 2, 3
critical value 40, 42, 44, 45, 57
cumulant test 51
cumulative distribution 76

degrees of freedom 7, 8, 9, 10, 11
delta test, see Kolmogorov–Smirnov test 76, 78
dichotomous classification 16, 83, 86, 116
difference sign test 122
discriminant test 50
distribution-free test 19
Dixon test 54
Duckworth's test 171
Dunnett's test 69
Durbin–Watson test 169

equality of variances 71, 73
exponential population 18, 165

F-test 11, 45, 46, 55, 60, 61, 63, 139, 142, 145, 148, 151, 153, 158, 160, 161

Fisher's combined test 52
Fisher's cumulant test 51
Fisher's exact test 83
Fisher's Z-transformation 194
Friedman's test 131

goodness of fit test 12, 76, 79

H-test 104
Harrison–Kanji–Gadsden test 182
Hartley's test 73
Hotelling's T^2 test 48
hypothesis testing 2

independence test 91
interaction effect 142, 161
inversion test 97

judgement 133

K-statistics 51
Kendall rank correlation test 110
Kolmogorov–Smirnov test 76, 78
Kruskall–Wallis rank sum test 104
kurtosis 51, 53

level of significance 3
likelihood ratio test 18, 164
Link–Wallace test 67
log odds ratio 156

Mardia–Watson–Wheeler test 180
mean 55, 61, 95, 96
mean angles 18, 178
median test 93, 94, 98, 99, 171
modified Rayleigh test 174
multinomial distribution 137
multiple comparison 65, 67, 106
multiple regression 18, 158

Neave 2
nested classification 148

non-additivity 17, 139
normal distribution 16, 25, 44
normality 74
null hypothesis 1, 4, 17

outliers 54, 75

paired observations 9, 35, 46, 96, 109, 110
Poisson distribution 28, 60
probabilistic model 18, 172

q-test 65
Q-test 88

random effects model 18, 160
randomness 118, 120, 121, 122, 123, 124, 126, 128, 129, 174
rank correlation test 109, 110, 129, 133
rank sum difference test 106
rank sum maximum test 107
rectangular population 18, 164
regression 37, 151, 153
run test 123, 124, 126

sequential contingencies 156
sequential probability ratio test 168
sequential test 18, 112, 114, 116, 166
serial correlation test 120
Siegel–Tukey rank sum dispersion test 102
sign test 93, 94
signed rank test 95, 96
significance level 2
skewness 51, 53
Spearman rank correlation test 109
standard deviation 114
Steel test 108
Studentized range 65, 74
Student's t distribution 29, 31, 33, 35, 37

t-test 7, 8, 29, 31, 33, 35, 37, 39
Tukey's test 65, 139
turning point test 121
two-way classification 139, 142, 145

U-test 97
UMP test 165
uncertainty of events 155

V-test 174
variance 59
variance ratio test 45
von Mises population 18, 182

w/s-test 74
Watson–Williams test 178
Watson's U^2 test 177
Watson's U_n^2 test 176
Wilcoxon inversion test 97
Wilcoxon–Wilcox test 130
Wilcoxons–Mann–Whitney rank sum test 101, 128

Yates correction 85

Z-test 5, 6, 21, 23, 25, 26, 27, 28, 40, 42, 57, 155, 156
Z-transformation 194